INDEX

S. No.	Chapter	Page No.
1	**Syllabus**	1 – 4
2	**Real Numbers**	
	MCQ Worksheets – I to V	5 – 10
	Practice Questions	11 – 15
3	**Polynomials**	
	MCQ Worksheets – I to IV	16 – 20
	Practice Questions	21 – 25
4	**Coordinate Geometry**	
	MCQ Worksheets – I to III	26 – 29
	Practice Questions	30 – 36
5	**Linear Equations in two variables**	
	MCQ Worksheets – I to III	37 – 39
	Practice Questions	40 – 44
6	**Introduction to Euclid's Geometry**	
	MCQ Worksheets – I to III	45 – 48
	Practice Questions	49 – 50
7	**Lines And Angles**	
	MCQ Worksheets – I – IV	51 – 57
	Practice Questions	58 – 66
8	**Triangles**	
	MCQ Worksheets – I to V	66 – 72
	Practice Questions	73 – 79
9	**Quadrilaterals**	
	MCQ Worksheets – I to V	80 – 87
	Practice Questions	88 – 94
10	**Areas of Triangles and Parallelogram**	
	MCQ Worksheets – I to III	95 – 101
	Practice Questions	102 – 109
11	**Circles**	
	MCQ Worksheets – I to IV	110 – 115
	Practice Questions	116 – 123
12	**Constructions**	
	MCQ Worksheets – I	124
	Practice Questions	125
13	**Heron's Formula**	
	MCQ Worksheets – I – IV	126 – 130
	Practice Questions	131 – 136

14	**Surface Areas and Volumes**	
	MCQ Worksheets – I to VI	137 – 143
	Practice Questions	144 – 148
15	**Statistics**	
	MCQ Worksheets – I to IV	149 – 153
	Practice Questions	154 – 159
16	**Probability**	
	MCQ Worksheets – I to IV	160 – 166
	Practice Questions	167 – 169

SYLLABUS
Course Structure
Class IX

First Term		Marks : 80
UNITS		**MARKS**
I	NUMBER SYSTEM	08
II	ALGEBRA	17
III	CO-ORDINATE GEOMETRY	04
IV	GEOMETRY	28
V	MENSURATION	13
VI	STATISTICS AND PROBABILITY	10
	TOTAL THEORY	**80**

UNIT I : NUMBER SYSTEMS

1. REAL NUMBERS **(16) Periods**

Review of representation of natural numbers, integers, rational numbers on the number line. Representation of terminating / non-terminating recurring decimals, on the number line through successive magnification.

Rational numbers as recurring/terminating decimals. Examples of nonrecurring / non terminating decimals such as $\sqrt{2}, \sqrt{3}, \sqrt{5}$ etc. Existence of non-rational numbers (irrational numbers) such as $\sqrt{2}, \sqrt{3}, \sqrt{5}$ and their representation on the number line. Explaining that every real number is represented by a unique point on the number line and conversely, every point on the number line represents a unique real number.

Definition of *n*th root of a real number. Rationalization (with precise meaning) of real numbers of the type (& their combinations) $\frac{1}{a+b\sqrt{x}}$ & $\frac{1}{\sqrt{x}+\sqrt{y}}$ where x and y are natural number and a, b are integers.

Recall of laws of exponents with integral powers. Rational exponents with positive real bases (to be done by particular cases, allowing learner to arrive at the general laws.)

UNIT II : ALGEBRA

1. **POLYNOMIALS** **(23) Periods**

Definition of a polynomial in one variable, its coefficients, with examples and counter examples, its terms, zero polynomial. Degree of a polynomial. Constant, linear, quadratic, cubic polynomials; monomials, binomials, trinomials. Factors and multiples. Zeros/roots of a polynomial / equation. State and motivate the Remainder Theorem with examples and analogy to integers. Statement and proof of the Factor Theorem. Factorization of $ax^2 + bx + c$, $a \neq 0$ where a, b, c are real numbers, and of cubic polynomials using the Factor Theorem. Recall of algebraic expressions and identities. Further identities of the type $(x + y + z)^2 = x^2 + y^2 + z^2 + 2xy + 2yz + 2zx$,
$(x + y)^3 = x^3 + y^3 + 3xy\,(x + y)$, $x^3 + y^3 + z^3 - 3xyz = (x + y + z)\,(x^2 + y^2 + z^2 - xy - yz - zx)$ and their use in factorization of polymonials. Simple expressions reducible to these polynomials.

2. LINEAR EQUATIONS IN TWO VARIABLES (14) Periods

Recall of linear equations in one variable. Introduction to the equation in two variables. Prove that a linear equation in two variables has infinitely many solutions and justify their being written as ordered pairs of real numbers, plotting them and showing that they seem to lie on a line. Examples, problems from real life, including problems on Ratio and Proportion and with algebraic and graphical solutions being done simultaneously

.

UNIT III : COORDINATE GEOMETRY

1. COORDINATE GEOMETRY (6) Periods

The Cartesian plane, coordinates of a point, names and terms associated with the coordinate plane, notations, plotting points in the plane, graph of linear equations as examples; focus on linear equations of the type $ax + by + c = 0$ by writing it as $y = mx + c$ and linking with the chapter on linear equations in two variables.

UNIT IV : GEOMETRY

1. INTRODUCTION TO EUCLID'S GEOMETRY (6) Periods

History - Euclid and geometry in India. Euclid's method of formalizing observed phenomenon into rigorous mathematics with definitions, common/obvious notions, axioms/postulates and theorems. The five postulates of Euclid. Equivalent versions of the fifth postulate. Showing the relationship between axiom and theorem.

1. Given two distinct points, there exists one and only one line through them.
2. (Prove) two distinct lines cannot have more than one point in common.

2. LINES AND ANGLES (13) Periods

1. (Motivate) If a ray stands on a line, then the sum of the two adjacent angles so formed is 180_0 and the converse.
2. (Prove) If two lines intersect, the vertically opposite angles are equal.
3. (Motivate) Results on corresponding angles, alternate angles, interior angles when a transversal intersects two parallel lines.
4. (Motivate) Lines, which are parallel to a given line, are parallel.
5. (Prove) The sum of the angles of a triangle is 180_0.
6. (Motivate) If a side of a triangle is produced, the exterior angle so formed is equal to the sum of the two interiors opposite angles.

3. TRIANGLES (20) Periods

1. (Motivate) Two triangles are congruent if any two sides and the included angle of one triangle is equal to any two sides and the included angle of the other triangle (SAS Congruence).
2. (Prove) Two triangles are congruent if any two angles and the included side of one triangle is equal to any two angles and the included side of the other triangle (ASA Congruence).
3. (Motivate) Two triangles are congruent if the three sides of one triangle are equal to three sides of the other triangle (SSS Congruene).
4. (Motivate) Two right triangles are congruent if the hypotenuse and a side of one triangle are equal (respectively) to the hypotenuse and a side of the other triangle.
5. (Prove) The angles opposite to equal sides of a triangle are equal.
6. (Motivate) The sides opposite to equal angles of a triangle are equal.
7. (Motivate) Triangle inequalities and relation between 'angle and facing side' inequalities in triangles.

4. QUADRILATERALS (10) Periods

1. (Prove) The diagonal divides a parallelogram into two congruent triangles.
2. (Motivate) In a parallelogram opposite sides are equal, and conversely.
3. (Motivate) In a parallelogram opposite angles are equal, and conversely.

4. (Motivate) A quadrilateral is a parallelogram if a pair of its opposite sides is parallel and equal.
5. (Motivate) In a parallelogram, the diagonals bisect each other and conversely.
6. (Motivate) In a triangle, the line segment joining the mid points of any two sides is parallel to the third side and (motivate) its converse.

5. AREA **(7) Periods**

Review concept of area, recall area of a rectangle.
1. (Prove) Parallelograms on the same base and between the same parallels have the same area.
2. (Motivate) Triangles on the same base and between the same parallels are equal in area and its converse.

6. CIRCLES **(15) Periods**

Through examples, arrive at definitions of circle related concepts, radius, circumference, diameter, chord, arc, subtended angle.
1. (Prove) Equal chords of a circle subtend equal angles at the center and (motivate) its converse.
2. (Motivate) The perpendicular from the center of a circle to a chord bisects the chord and conversely, the line drawn through the center of a circle to bisect a chord is perpendicular to the chord.
3. (Motivate) There is one and only one circle passing through three given non-collinear points.
4. (Motivate) Equal chords of a circle (or of congruent circles) are equidistant from the center(s) and conversely.
5. (Prove) The angle subtended by an arc at the center is double the angle subtended by it at any point on the remaining part of the circle.
6. (Motivate) Angles in the same segment of a circle are equal.
7. (Motivate) If a line segment joining two points subtendes equal angle at two other points lying on the same side of the line containing the segment, the four points lie on a circle.
8. (Motivate) The sum of the either pair of the opposite angles of a cyclic quadrilateral is 180_o and its converse

7. CONSTRUCTIONS **(10) Periods**

1. Construction of bisectors of line segments & angles, 60_o, 90_o, 45_o angles etc., equilateral triangles.
2. Construction of a triangle given its base, sum/difference of the other two sides and one base angle.
3. Construction of a triangle of given perimeter and base angles.

UNIT V : MENSURATION

1. AREAS **(4) Periods**

Area of a triangle using Hero's formula (without proof) and its application in finding the area of a quadrilateral.

2. SURFACE AREAS AND VOLUMES **(12) Periods**

Surface areas and volumes of cubes, cuboids, spheres (including hemispheres) and right circular cylinders/cones.

UNIT VI : STATISTICS AND PROBABILITY

1. STATISTICS **(13) Periods**

Introduction to Statistics : Collection of data, presentation of data — tabular form, ungrouped / grouped, bar graphs, histograms (with varying base lengths), frequency polygons, qualitative analysis of data to choose the correct form of presentation for the collected data. Mean, median, mode of ungrouped data.

2. PROBABILITY **(9) Periods**

History, Repeated experiments and observed frequency approach to probability. Focus is on empirical probability. (A large amount of time to be devoted to group and to individual activities to motivate the concept; the experiments to be drawn from real - life situations, and from examples used in the chapter on statistics).

INTERNAL ASSESSMENT	**20 Marks**
• Pen Paper Test and Multiple Assessment (5+5)	10 Marks
• Portfolio	05 Marks
• Lab Practical (Lab activities to be done from the prescribed books)	05 Marks

MCQ WORKSHEET-I
CLASS IX : CHAPTER - 1
NUMBER SYSTEM

1. Rational number $\frac{3}{40}$ is equal to:

(a) 0.75 (b) 0.12 (c) 0.012 (d) 0.075

2. A rational number between 3 and 4 is:

(a) $\frac{3}{2}$ (b) $\frac{4}{3}$ (c) $\frac{7}{2}$ (d) $\frac{7}{4}$

3. A rational number between $\frac{3}{5}$ and $\frac{4}{5}$ is:

(a) $\frac{7}{5}$ (b) $\frac{7}{10}$ (c) $\frac{3}{10}$ (d) $\frac{4}{10}$

4. A rational number between $\frac{1}{2}$ and $\frac{3}{4}$ is:

(a) $\frac{2}{5}$ (b) $\frac{5}{8}$ (c) $\frac{4}{3}$ (d) $\frac{1}{4}$

5. Which one of the following is not a rational number:

(a) $\sqrt{2}$ (b) 0 (c) $\sqrt{4}$ (d) $\sqrt{-16}$

6. Which one of the following is an irrational number:

(a) $\sqrt{4}$ (b) $3\sqrt{8}$ (c) $\sqrt{100}$ (d) $-\sqrt{0.64}$

7. Decimal representation of $\frac{1}{5}$ is :

(a) 0.2 (b) 0.5 (c) 0.02 (d) 0.002

8. $3\frac{3}{8}$ in decimal form is:

(a) 3.35 (b) 3.375 (c) 33.75 (d) 337.5

9. $\frac{5}{6}$ in the decimal form is:

(a) $0.8\overline{3}$ (b) $0.8\overline{33}$ (c) $0.6\overline{3}$ (d) $0.6\overline{33}$

10. Decimal representation of rational number $\frac{8}{27}$ is:

(a) $0.\overline{296}$ (b) $0.29\overline{6}$ (c) $0.2\overline{96}$ (d) 0.296

MCQ WORKSHEET-II
CLASS IX : CHAPTER - 1
NUMBER SYSTEM

1. Which one of the following is a rational number:
(a) $\sqrt{3}$ (b) $\sqrt{2}$ (c) 0 (d) $\sqrt{5}$

2. 0.6666 in $\frac{p}{q}$ form is:
(a) $\frac{6}{99}$ (b) $\frac{2}{3}$ (c) $\frac{3}{5}$ (d) $\frac{1}{66}$

3. $4\frac{1}{8}$ in decimal form is:
(a) 4.125 (b) $4.\overline{15}$ (c) $4.1\overline{5}$ (d) $0.\overline{415}$

4. The value of $\left(3+\sqrt{3}\right)\left(3-\sqrt{3}\right)$ is:
(a) 0 (b) 6 (c) 9 (d) 3

5. The value of $\left(\sqrt{5}+\sqrt{2}\right)^2$ is:
(a) $7+2\sqrt{5}$ (b) $1+5\sqrt{2}$ (c) $7+2\sqrt{10}$ (d) $7-2\sqrt{10}$

6. The value of $\left(\sqrt{5}+\sqrt{2}\right)\left(\sqrt{5}-\sqrt{2}\right)$ is:
(a) 10 (b) 7 (c) 3 (d) $\sqrt{3}$

7. The value of $\left(3+\sqrt{3}\right)\left(2+\sqrt{2}\right)$ is:
$(a) 6+3\sqrt{2}+2\sqrt{3}+\sqrt{6}$
$(b) 3+3\sqrt{2}+3\sqrt{3}+6$
$(c) 6-3\sqrt{2}-2\sqrt{3}-\sqrt{6}$
$(d) 6-3\sqrt{2}+2\sqrt{3}-\sqrt{6}$

8. The value of $\left(\sqrt{11}+\sqrt{7}\right)\left(\sqrt{11}-\sqrt{7}\right)$ is:
(a) 4 (b) – 4 (c) 18 (d) – 18

9. The value of $\left(5+\sqrt{5}\right)\left(5-\sqrt{5}\right)$ is :
(a) 0 (b) 25 (c) 20 (d) – 20

10. On rationalizing the denominator of $\frac{1}{\sqrt{7}}$, we get
(a) 7 (b) $\frac{\sqrt{7}}{7}$ (c) $\frac{-\sqrt{7}}{7}$ (d) $\sqrt{7}$

MCQ WORKSHEET-III
CLASS IX : CHAPTER - 1
NUMBER SYSTEM

1. On rationalizing the denominator of $\frac{1}{\sqrt{7}-\sqrt{6}}$, we get

(a) $\frac{\sqrt{7}+\sqrt{6}}{\sqrt{7}-\sqrt{6}}$ (b) $\frac{\sqrt{7}-\sqrt{6}}{\sqrt{7}+\sqrt{6}}$ (c) $\sqrt{7}+\sqrt{6}$ (d) $\sqrt{7}-\sqrt{6}$

2. On rationalizing the denominator of $\frac{1}{\sqrt{5}+\sqrt{2}}$, we get

(a) $\sqrt{5}-\sqrt{2}$ (b) $\sqrt{2}-\sqrt{5}$ (c) $\frac{\sqrt{5}-\sqrt{2}}{3}$ (d) $\frac{\sqrt{2}-\sqrt{5}}{3}$

3. On rationalizing the denominator of $\frac{1}{\sqrt{7}-2}$, we get

(a) $\sqrt{7}-2$ (b) $\sqrt{7}+2$ (c) $\frac{\sqrt{7}+2}{3}$ (d) $\frac{\sqrt{7}-2}{3}$

4. On rationalizing the denominator of $\frac{1}{\sqrt{2}}$, we get

(a) 2 (b) $\sqrt{2}$ (c) $\frac{2}{\sqrt{2}}$ (d) $\frac{\sqrt{2}}{2}$

5. On rationalizing the denominator of $\frac{1}{2+\sqrt{3}}$, we get

(a) $2-\sqrt{3}$ (b) $\sqrt{3}-2$ (c) $2+\sqrt{3}$ (d) $-\sqrt{3}-2$

6. On rationalizing the denominator of $\frac{1}{\sqrt{3}-\sqrt{2}}$, we get

(a) $\frac{1}{\sqrt{3}+\sqrt{2}}$ (b) $\sqrt{3}+\sqrt{2}$ (c) $\sqrt{2}-\sqrt{3}$ (d) $-\sqrt{3}-\sqrt{2}$

7. The value of $64^{\frac{1}{2}}$ is :

(a) 8 (b) 4 (c) 16 (d) 32

8. The value of $32^{\frac{1}{5}}$ is :

(a) 16 (b) 160 (c) 2 (d) 18

9. The value of $(125)^{\frac{1}{3}}$ is :

(a) 5 (b) 25 (c) 45 (d) 35

10. The value of $9^{\frac{3}{2}}$ is :

(a) 18 (b) 27 (c) – 18 (d) $\frac{1}{27}$

MCQ WORKSHEET-IV
CLASS IX : CHAPTER - 1
NUMBER SYSTEM

1. The value of $32^{2/5}$ is :
(a) 2 (b) 4 (c) 16 (d) 14

2. The value of $16^{3/4}$ is :
(a) 4 (b) 12 (c) 8 (d) 48

3. The value of $125^{\frac{-1}{3}}$ is :
(a) $\frac{1}{5}$ (b) $\frac{1}{25}$ (c) $\frac{1}{15}$ (d) $\frac{1}{125}$

4. The value of $11^{1/2} \div 11^{1/4}$ is :
(a) $11^{1/4}$ (b) $11^{3/4}$ (c) $11^{1/8}$ (d) $11^{1/2}$

5. The value of $64^{-3/2}$ is :
(a) $\frac{1}{96}$ (b) $\frac{1}{64}$ (c) 512 (d) $\frac{1}{512}$

6. The value of $(125)^{\frac{2}{3}}$ is :
(a) 5 (b) 25 (c) 45 (d) 35

7. The value of $25^{3/2}$ is :
(a) 5 (b) 25 (c) 125 (d) 625

8. The value of $\frac{1}{11}$ in decimal form is:
(a) $0.0\overline{99}$ (b) $0.\overline{909}$ (c) $0.\overline{09}$ (d) $0.00\overline{9}$

9. Decimal expansion of a rational number is terminating if in its denominator there is:
(a) 2 or 5 (b) 3 or 5 (c) 9 or 11 (d) 3 or 7

10. The exponent form of $\sqrt[3]{7}$ is:
(a) 7^3 (b) 3^7 (c) $7^{1/3}$ (d) $3^{1/7}$

MCQ WORKSHEET-V
CLASS IX : CHAPTER - 1
NUMBER SYSTEM

1. Which of the following is true?
(a) Every whole number is a natural number (b) Every integer is a rational number
(c) Every rational number is an integer (d) Every integer is a whole number

2. For Positive real numbers a and b, which is not true?
(a) $\sqrt{ab}=\sqrt{a}\sqrt{b}$ (b) $\left(a+\sqrt{b}\right)\left(a-\sqrt{b}\right)=a^2-b$
(c) $\sqrt{\frac{a}{b}}=\frac{\sqrt{a}}{\sqrt{b}}$ (d) $\left(\sqrt{a}+\sqrt{b}\right)\left(\sqrt{a}-\sqrt{b}\right)=a+b$

3. Out of the following, the irrational number is
(a) $1.\overline{5}$ (b) $2.4\overline{77}$ (c) $1.2\overline{77}$ (d) π

4. To rationalize the denominator of $\frac{1}{\sqrt{a}+b}$,we multiply this by
(a) $\frac{1}{\sqrt{a}+b}$ (b) $\frac{1}{\sqrt{a}-b}$ (c) $\frac{\sqrt{a}+b}{\sqrt{a}+b}$ (d) $\frac{\sqrt{a}-b}{\sqrt{a}-b}$

5. The number of rational numbers between $\sqrt{3}$ and $\sqrt{5}$ is
(a) One (b) 3 (c) none (d) infinitely many

6. If we add two irrational numbers, the resulting number
(a) is always an irrational number (b) is always a rational number
(c) may be a rational or an irrational number (d) always an integer

7. The rationalizing factor of $7-2\sqrt{3}$ is
(a) $7-2\sqrt{3}$ (b) $7+2\sqrt{3}$ (c) $5+2\sqrt{3}$ (d) $4+2\sqrt{3}$

8. If $\frac{1}{7}=0.\overline{142857}$, then $\frac{4}{7}$ equals
(a) $0.\overline{428571}$ (b) $0.\overline{571428}$ (c) $0.\overline{857142}$ (d) $0.\overline{285718}$

9. The value of n for which $\sqrt{n}$ be a rational number is
(a) 2 (b) 4 (c) 3 (d) 5

10. $\frac{3\sqrt{12}}{6\sqrt{27}}$ equals
(a) $\frac{1}{2}$ (b) $\sqrt{2}$ (c) $\sqrt{3}$ (d) $\frac{1}{3}$

11. $\left(3+\sqrt{3}\right)\left(3-\sqrt{2}\right)$ equals
(a) $9-5\sqrt{2}-\sqrt{6}$ (b) $9-\sqrt{6}$ (c) $3+\sqrt{2}$ (d) $9-3\sqrt{2}+3\sqrt{3}-\sqrt{6}$

12. The arrangement of $\sqrt{2}, \sqrt{5}, \sqrt{3}$ in ascending order is

(a) $\sqrt{2}, \sqrt{3}, \sqrt{5}$ (b) $\sqrt{2}, \sqrt{5}, \sqrt{3}$ (c) $\sqrt{5}, \sqrt{3}, \sqrt{2}$ (d) $\sqrt{3}, \sqrt{2}, \sqrt{5}$

13. If m and n are two natural numbers and $m^n = 32$, then n^{mn} is

(a) 5^2 (b) 5^3 (c) 5^{10} (d) 5^{12}

14. If $\sqrt{10} = 3.162$, then the value of $\frac{1}{\sqrt{10}}$ is

(a) 0.3162 (b) 3.162 (c) 31.62 (d) 316.2

15. If $\left(\frac{3}{4}\right)^6 \times \left(\frac{16}{9}\right)^5 = \left(\frac{4}{3}\right)^{x+2}$, then the value of x is

(a) 2 (b) 4 (c) -2 (d) 6

PRACTICE QUESTIONS
CLASS IX : CHAPTER - 1
NUMBER SYSTEM

1. Prove that $\sqrt{5}-\sqrt{3}$ is not a rational number.

2. Arrange the following in descending order of magnitude: $\sqrt[8]{90}, \sqrt[4]{10}, \sqrt{6}$

3. Simplify the following:

$(i)\left(4\sqrt{3}-2\sqrt{2}\right)\left(3\sqrt{2}+4\sqrt{3}\right)$

$(ii)\left(2+\sqrt{3}\right)\left(3+\sqrt{5}\right)$

$(iii)\left(\sqrt{3}+\sqrt{2}\right)^2$

$(iv)\left(\frac{2}{3}\sqrt{7}-\frac{1}{2}\sqrt{2}+6\sqrt{11}\right)+\left(\frac{1}{3}\sqrt{7}+\frac{3}{2}\sqrt{2}-\sqrt{11}\right)$

4. Rationalize the denominator of the following:

$(i)\ \frac{2}{\sqrt{3}-\sqrt{5}}$ $(ii)\ \frac{\sqrt{3}+\sqrt{2}}{\sqrt{3}-\sqrt{2}}$ $(iii)\frac{6}{\sqrt{5}+\sqrt{2}}$ $(iv)\frac{1}{8+5\sqrt{2}}$

$(v)\frac{3-2\sqrt{2}}{3+2\sqrt{2}}$ $(vi)\frac{\sqrt{3}-1}{\sqrt{3}+1}$ $(vii)\frac{4}{\sqrt{7}+\sqrt{3}}$ $(viii)\frac{1}{5+3\sqrt{2}}$

5. Rationalise the denominator of the following:

$(i)\frac{2}{3\sqrt{3}}$ $(ii)\frac{16}{\sqrt{41}-5}$ $(iii)\frac{\sqrt{5}+\sqrt{2}}{\sqrt{5}-\sqrt{2}}$

$(iv)\frac{\sqrt{40}}{\sqrt{3}}$ $(v)\frac{3+\sqrt{2}}{4\sqrt{2}}$ $(vi)\frac{2+\sqrt{3}}{2-\sqrt{3}}$

$(vii)\frac{\sqrt{6}}{\sqrt{2}+\sqrt{3}}$ $(viii)\frac{3\sqrt{5}+\sqrt{3}}{\sqrt{5}-\sqrt{3}}$ $(ix)\frac{4\sqrt{3}+5\sqrt{2}}{\sqrt{48}+\sqrt{18}}$

6. If $a=6-\sqrt{35}$, find the value of $a^2+\frac{1}{a^2}$.

7. If $x=3+\sqrt{8}$, find the value of (i) $x^2+\frac{1}{x^2}$ and (ii) $x^4+\frac{1}{x^4}$

8. Simplify, by rationalizing the denominator $\frac{2\sqrt{6}}{\sqrt{2}+\sqrt{3}}+\frac{6\sqrt{2}}{\sqrt{6}+\sqrt{3}}-\frac{8\sqrt{3}}{\sqrt{6}+\sqrt{2}}$

9. Simplify, by rationalizing the denominator

$$\frac{1}{3-\sqrt{8}}-\frac{1}{\sqrt{8}-\sqrt{7}}+\frac{1}{\sqrt{7}-\sqrt{6}}-\frac{1}{\sqrt{6}-\sqrt{5}}+\frac{1}{\sqrt{5}-2}$$

10. If $x=\frac{\sqrt{2}+1}{\sqrt{2}-1}$ and $y=\frac{\sqrt{2}-1}{\sqrt{2}+1}$, find the value of x^2+y^2+xy.

11. If $x=\frac{\sqrt{3}+\sqrt{2}}{\sqrt{3}-\sqrt{2}}$ and $y=\frac{\sqrt{3}-\sqrt{2}}{\sqrt{3}+\sqrt{2}}$, find the value of x^2+y^2.

12. If $x=\frac{\sqrt{5}+\sqrt{3}}{\sqrt{5}-\sqrt{3}}$ and $y=\frac{\sqrt{5}-\sqrt{3}}{\sqrt{5}+\sqrt{3}}$, find the value of $x+y+xy$.

13. If $x=\frac{2-\sqrt{5}}{2+\sqrt{5}}$ and $y=\frac{2+\sqrt{5}}{2-\sqrt{5}}$, find the value of x^2-y^2.

14. If $\frac{5+2\sqrt{3}}{7+\sqrt{3}}=a-\sqrt{3}b$, find a and b where a and b are rational numbers.

15. If a and b are rational numbers and $\frac{4+3\sqrt{5}}{4-3\sqrt{5}}=a+b\sqrt{5}$, find the values of a and b.

16. If a and b are rational numbers and $\frac{2+\sqrt{3}}{2-\sqrt{3}}=a+b\sqrt{3}$, find the values of a and b.

17. If a and b are rational numbers and $\frac{\sqrt{11}-\sqrt{7}}{\sqrt{11}+\sqrt{7}}=a-b\sqrt{77}$, find the values of a and b.

18. Evaluate: $\frac{1}{\sqrt{2}+1}+\frac{1}{\sqrt{3}+\sqrt{2}}+\frac{1}{\sqrt{4}+\sqrt{3}}+.....+\frac{1}{\sqrt{9}+\sqrt{8}}$

19. If $x=\frac{1}{2+\sqrt{3}}$, find the value of $2x^3-7x^2-2x+1$.

20. If $x=\frac{1}{2-\sqrt{3}}$, find the value of x^3-2x^2-7x+5.

21. If $\sqrt{2}=1.414$ and $\sqrt{5}=2.236$, find the value of $\frac{\sqrt{10}-\sqrt{5}}{2\sqrt{2}}$ upto three places of decimals.

22. Find six rational numbers between 3 and 4.

23. Find five rational numbers between $\frac{3}{5}$ and $\frac{4}{5}$

24. Find the value of a and b in $\frac{\sqrt{3}-1}{\sqrt{3}+1}=a+b\sqrt{3}$.

25. Find the value of a and b in $\frac{5+2\sqrt{3}}{7+4\sqrt{3}}=a+b\sqrt{3}$

26. Find the value of a and b in $\frac{5-\sqrt{6}}{5+\sqrt{6}}=a-b\sqrt{6}$

27. Simplify $\frac{4+\sqrt{5}}{4-\sqrt{5}}+\frac{4-\sqrt{5}}{4+\sqrt{5}}$ by rationalizing the denominator.

28. Simplify $\frac{\sqrt{5}-1}{\sqrt{5}+1}+\frac{\sqrt{5}+1}{\sqrt{5}-1}$ by rationalizing the denominator.

29. Simplify $\frac{\sqrt{3}-\sqrt{2}}{\sqrt{3}+\sqrt{2}}+\frac{\sqrt{3}+\sqrt{2}}{\sqrt{3}-\sqrt{2}}$ by rationalizing the denominator.

30. If x = $\frac{\sqrt{3}+\sqrt{2}}{\sqrt{3}-\sqrt{2}}$, find (i) $x^2+\frac{1}{x^2}$ (ii) $x^4+\frac{1}{x^4}$.

31. If x = $4-\sqrt{15}$, find (i) $x^2+\frac{1}{x^2}$ (ii) $x^4+\frac{1}{x^4}$.

32. If x = $2+\sqrt{3}$, find (i) $x^2+\frac{1}{x^2}$ (ii) $x^4+\frac{1}{x^4}$.

33. Represent the real number $\sqrt{10}$ on the number line.

34. Represent the real number $\sqrt{13}$ on the number line.

35. Represent the real number $\sqrt{7}$ on the number line.

36. Represent the real number $\sqrt{2}, \sqrt{3}, \sqrt{5}$ on a single number line.

37. Find two rational number and two irrational number between $\sqrt{2}$ and $\sqrt{3}$.

38. Find the decimal expansions of $\frac{10}{3}, \frac{7}{8}$ and $\frac{1}{7}$.

39. Show that 3.142678 is a rational number. In other words, express 3.142678 in the form of $\frac{p}{q}$, where p and q are integers and $q \neq 0$.

40. Show that 0.3333……. can be expressed in the form of $\frac{p}{q}$, where p and q are integers and $q \neq 0$.

41. Show that 1.27272727……. can be expressed in the form of $\frac{p}{q}$, where p and q are integers and $q \neq 0$.

42. Show that 0.23535353……. can be expressed in the form of $\frac{p}{q}$, where p and q are integers and $q \neq 0$.

43. Express the following in the form of $\frac{p}{q}$, where p and q are integers and $q \neq 0$.

$(i) 0.\overline{6}$ $\quad (ii) 0.4\overline{7}$ $\quad (iii) 0.\overline{001}$ $\quad (iv) 0.2\overline{6}$

44. Find three different irrational numbers between the rational numbers $\frac{5}{7}$ and $\frac{9}{11}$.

45. Visualize the representation of $5.3\overline{7}$ using successive magnification

46. Visualize $4.\overline{26}$ on the number line, using successive magnification upto 4 decimal places.

47. Visualize 3.765 on the number line, using successive magnification.

48. Find the value of a and b in each of the following:

$(i) \frac{3+\sqrt{2}}{3-\sqrt{2}} = a + b\sqrt{2}$ $\quad (ii) \frac{3+\sqrt{7}}{3-\sqrt{7}} = a + b\sqrt{7}$ $\quad (iii) \frac{7+\sqrt{5}}{7-\sqrt{5}} = a + b\sqrt{5}$

49. Simplify each of the following by rationalizing the denominator.

$(i) \frac{6-4\sqrt{2}}{6+4\sqrt{2}}$ $\quad (ii) \frac{\sqrt{5}-2}{\sqrt{5}+2} - \frac{\sqrt{5}+2}{\sqrt{5}-2}$

50. Evaluate the following expressions:

$(i) \left(\frac{256}{6561}\right)^{\frac{3}{8}}$ $\quad (ii) (15625)^{\frac{1}{6}}$ $\quad (iii) \left(\frac{343}{1331}\right)^{\frac{1}{3}}$

$(iv) \sqrt[8]{\frac{6561}{65536}}$ $\quad (v) 343^{-\frac{1}{3}}$

51. Simplify: $\frac{\sqrt{32}+\sqrt{48}}{\sqrt{8}+\sqrt{12}}$

52. Simplify: $\frac{7}{3\sqrt{3}-2\sqrt{2}}$

53. Simplify: $(i)\ \sqrt[4]{\sqrt[3]{2^2}}$ $\quad (ii)\sqrt[3]{2}.\sqrt[4]{2}.\sqrt[12]{32}$

54. If $\sqrt{2}=1.4142$, then find the value of $\sqrt{\dfrac{\sqrt{2}+1}{\sqrt{2}-1}}$.

55. If $\sqrt{3}=1.732$, then find the value of $\sqrt{\dfrac{\sqrt{3}+1}{\sqrt{3}-1}}$.

56. Find the value of a if $\dfrac{6}{3\sqrt{2}-2\sqrt{3}}=3\sqrt{2}-a\sqrt{3}$

57. Evaluate the following expressions:

$(i)\left(\dfrac{625}{81}\right)^{-\frac{1}{4}}$ $\quad (ii)27^{\frac{2}{3}}\times 27^{\frac{1}{3}}\times 27^{-\frac{4}{3}}$ $\quad (iii)\left(6.25\right)^{\frac{3}{2}}$

$(iv)\left(0.000064\right)^{\frac{5}{6}}$ $\quad (v)\left(17^2-8^2\right)^{\frac{1}{2}}$

58. Express $0.6+0.\overline{7}+0.4\overline{7}$ in the form of $\dfrac{p}{q}$, where p and q are integers and $q\neq 0$.

59. Simplify: $\dfrac{7\sqrt{3}}{\sqrt{10}+\sqrt{3}}-\dfrac{2\sqrt{5}}{\sqrt{6}+\sqrt{5}}-\dfrac{3\sqrt{2}}{\sqrt{15}+3\sqrt{2}}$

60. If $\sqrt{2}=1.414, \sqrt{3}=1.732$, then find the value of $\dfrac{4}{3\sqrt{3}-2\sqrt{2}}+\dfrac{3}{3\sqrt{3}+2\sqrt{2}}$.

61. Simplify:

$(i)\left[5\left(8^{\frac{1}{3}}+27^{\frac{1}{3}}\right)^3\right]^{\frac{1}{4}}$ $\quad (ii)\sqrt{45}-3\sqrt{20}+4\sqrt{5}$ $\quad (iii)\dfrac{\sqrt{24}}{8}+\dfrac{\sqrt{54}}{9}$

$(iv)\sqrt[4]{12}\times\sqrt[6]{7}$ $\quad (v)\sqrt[4]{28}\div\sqrt[3]{7}$ $\quad (vi)\sqrt[3]{3}+2\sqrt{27}+\dfrac{1}{\sqrt{3}}$

$(vii)\left(\sqrt{3}-\sqrt{5}\right)^2$ $\quad (viii)\sqrt[4]{81}-8\sqrt[3]{216}+15\sqrt[5]{32}+\sqrt{225}$

$(ix)\dfrac{3}{\sqrt{8}}+\dfrac{1}{\sqrt{2}}$ $\quad (x)\dfrac{\sqrt[2]{3}}{3}-\dfrac{\sqrt{3}}{6}$

62. If $a=\dfrac{3+\sqrt{5}}{2}$ then find the value of $a^2+\dfrac{1}{a^2}$.

63. Simplify: $\left(256\right)^{\left(-4^{\frac{-3}{2}}\right)}$

64. Find the value of $\dfrac{4}{(216)^{\frac{-2}{3}}}+\dfrac{1}{(256)^{\frac{-3}{4}}}+\dfrac{2}{(243)^{\frac{-1}{5}}}$

65. If $a=5+2\sqrt{6}$ and $b=\dfrac{1}{a}$ then what will be the value of a^2+b^2?

66. Find the value of a and b in each of the following:

$$(i)\frac{3-\sqrt{5}}{3+2\sqrt{5}}=a\sqrt{5}-\frac{19}{11}$$

$$(ii)\frac{\sqrt{2}+\sqrt{3}}{3\sqrt{2}-2\sqrt{3}}=2-b\sqrt{6}$$

$$(iii)\frac{7+\sqrt{5}}{7-\sqrt{5}}-\frac{7-\sqrt{5}}{7+\sqrt{5}}=a+\frac{7}{11}b\sqrt{5}$$

67. If $a=2+\sqrt{3}$, then find the value of $a-\frac{1}{a}$.

68. Rationalise the denominator in each of the following and hence evaluate by taking $\sqrt{2}=1.414, \sqrt{3}=1.732$ and $\sqrt{5}=2.236$, upto three places of decimal.

$$(i)\frac{4}{\sqrt{3}} \quad (ii)\frac{6}{\sqrt{6}} \quad (iii)\frac{\sqrt{10}-\sqrt{5}}{2} \quad (iv)\frac{\sqrt{2}}{2+\sqrt{2}} \quad (v)\frac{1}{\sqrt{3}+\sqrt{2}}$$

69. Simplify:

$$(i)\left(1^3+2^3+3^3\right)^{\frac{1}{2}} \quad (ii)\left(\frac{3}{5}\right)^4\left(\frac{8}{5}\right)^{-12}\left(\frac{32}{5}\right)^6 \quad (iii)\left(-\frac{1}{27}\right)^{\frac{-2}{3}}$$

$$(iv)\left[\left(\left(625\right)^{\frac{-1}{2}}\right)^{\frac{-1}{4}}\right]^2 \quad (v)\frac{8^{\frac{1}{3}}\times 16^{\frac{1}{3}}}{32^{\frac{-1}{3}}} \quad (vi)64^{\frac{-1}{3}}\left[64^{\frac{1}{3}}-64^{\frac{2}{3}}\right]$$

70. Simplify: $\dfrac{9^{\frac{1}{3}}\times 27^{\frac{-1}{2}}}{3^{\frac{1}{6}}\times 3^{\frac{-2}{3}}}$

MCQ WORKSHEET-I
CLASS IX : CHAPTER - 2
POLYNOMIALS

1. In $2 + x + x^2$ the coefficient of x^2 is:
(a) 2 (b) 1 (c) – 2 (d) –1

2. In $2 – x^2 + x^3$ the coefficient of x^2 is:
(a) 2 (b) 1 (c) – 2 (d) –1

3. In $\frac{\pi x^2}{2} + x + 10$, the coefficient of x^2 is:
(a) $\frac{\pi}{2}$ (b) 1 (c) $-\frac{\pi}{2}$ (d) –1

4. The degree of 5t – 7 is:
1. 0 (b) 1 (c) 2 (d) 3

5. The degree of $4 – y^2$ is:
(a) 0 (b) 1 (c) 2 (d) 3

6. The degree of 3 is:
(a) 0 (b) 1 (c) 2 (d) 3

7. The value of $p(x) = 5x – 4x^2 + 3$ for x = 0 is:
(a) 3 (b) 2 (c) – 3 (d) – 2

8. The value of $p(x) = 5x – 4x^2 + 3$ for x = – 1 is:
(a) 6 (b) –6 (c) 3 (d) – 3

9. The value of p(x) = (x – 1)(x + 1) for p(1) is:
(a) 1 (b) 0 (c) 2 (d) – 2

10. The value of $p(t) = 2 + t + 2t^2 – t^3$ for p(0) is:
(a) 1 (b) 2 (c) – 1 (d) 3

11. The value of $p(t) = 2 + t + 2t^2 – t^3$ for p(2) is:
(a) 4 (b) –4 (c) 6 (d) 7

12. The value of $p(y) = y^2 – y +1$ for p(0) is:
(a) –1 (b) 3 (c) –2 (d) 1

MCQ WORKSHEET-ii
CLASS IX : CHAPTER - 2
POLYNOMIALS

1. The zero of p(x) = 2x – 7 is:
(a) $\frac{7}{2}$ (b) $\frac{2}{7}$ (c) $\frac{-2}{7}$ (d) $\frac{-7}{2}$

2. The zero of p(x) = 9x + 4 is:
(a) $\frac{4}{9}$ (b) $\frac{9}{4}$ (c) $\frac{-4}{9}$ (d) $\frac{-9}{4}$

3. Which are the zeroes of p(x) = x^2 – 1:
(a) 1, –1 (b) – 1, 2 (c) –2, 2 (d) –3, 3

4. Which are the zeroes of p(x) = (x – 1)(x – 2):
(a) 1, –2 (b) – 1, 2 (c) 1, 2 (d) –1, –2

5. Which one of the following is the zero of p(x) = lx + m
(a) $\frac{m}{l}$ (b) $\frac{l}{m}$ (c) $-\frac{m}{l}$ (d) $-\frac{l}{m}$

6. Which one of the following is the zero of p(x) = $5x-\pi$:
(a) $-\frac{4}{5}\pi$ (b) $\frac{1}{5}\pi$ (c) $\frac{4}{5}\pi$ (d) none of these

7. On dividing $x^3 + 3x^2 + 3x + 1$ by x we get remainder:
(a) 1 (b) 0 (c) – 1 (d) 2

8. On dividing $x^3 + 3x^2 + 3x + 1$ by $x+\pi$ we get remainder:
$(a)-\pi^3+3\pi^2-3\pi+1$
$(b)\pi^3-3\pi^2+3\pi+1$
$(c)-\pi^3-3\pi^2-3\pi-1$
$(d)-\pi^3+3\pi^2-3\pi-1$

9. On dividing $x^3 + 3x^2 + 3x + 1$ by 5 + 2x we get remainder:
(a) $\frac{8}{27}$ (b) $\frac{27}{8}$ (c) $-\frac{27}{8}$ (d) $-\frac{8}{27}$

10. If x – 2 is a factor of $x^3 - 3x + 5a$ then the value of a is:
(a) 1 (b) –1 (c) $\frac{2}{5}$ (d) $\frac{-2}{5}$

MCQ WORKSHEET-III
CLASS IX : CHAPTER - 2
POLYNOMIALS

1. $(x + 8)(x - 10)$ in the expanded form is:
(a) $x^2 - 8x - 80$ (b) $x^2 - 2x - 80$ (c) $x^2 + 2x + 80$ (d) $x^2 - 2x + 80$

2. The value of 95 x 96 is:
(a) 9020 (b) 9120 (c) 9320 (d) 9340

3. The value of 104 x 96 is:
(a) 9984 (b) 9624 (c) 9980 (d) 9986

4. Without actual calculating the cubes the value of $28^3 + (-15)^3 + (-13)^3$ is:
(a) 16380 (b) –16380 (c) 15380 (d) –15380

5. If $x - 2$ is a factor of $x^3 - 2ax^2 + ax - 1$ then the value of a is:
(a) $\frac{7}{6}$ (b) $\frac{-7}{6}$ (c) $\frac{6}{7}$ (d) $\frac{-6}{7}$

6. If $x + 2$ is a factor of $x^3 + 2ax^2 + ax - 1$ then the value of a is:
(a) $\frac{2}{3}$ (b) $\frac{3}{5}$ (c) $\frac{3}{2}$ (d) $\frac{1}{2}$

7. If $x + y + z = 0$ then $x^3 + y^3 + z^3$ is equal to
(a) 3xyz (b) – 3xyz (c) xy (d) –2xy

8. The factors of $2x^2 - 7x + 3$ are:
(a) $(x - 3)(2x - 1)$ (b) $(x + 3)(2x + 1)$
(c) $(x - 3)(2x + 1)$ (d) $(x + 3)(2x - 1)$

9. The factors of $6x^2 + 5x - 6$ are:
(a) $(2x - 3)(3x - 2)$ (b) $(2x - 3)(3x + 2)$
(c) $(2x + 3)(3x - 2)$ (d) $(2x + 3)(3x + 2)$

10. The factors of $3x^2 - x - 4$ are:
(a) $(3x - 4)(x - 1)$ (b) $(3x - 4)(x + 1)$
(c) $(3x + 4)(x - 1)$ (d) $(3x + 4)(x + 1)$

11. The factors of $12x^2 - 7x + 1$ are:
(a) $(4x - 1)(3x - 1)$ (b) $(4x - 1)(3x + 1)$
(c) $(4x + 1)(3x - 1)$ (d) $(4x + 1)(3x + 1)$

12. The factors of $x^3 - 2x^2 - x + 2$ are:
(a) $(x - 1)(x - 1)(x - 5)$ (b) $(x + 1)(x + 1)(x + 5)$
(c) $(x + 1)(x - 1)(x + 5)$ (d) $(x + 1)(x + 1)(x - 5)$

MCQ WORKSHEET-Iv
CLASS IX : CHAPTER - 2
POLYNOMIALS

1. Which of the following is not a polynomial?
(a) $x^2+\sqrt{2}x+3$ (b) $x^2+\sqrt{2x}+6$ (c) x^3+3x^2-3 (d) $6x+4$

2. The degree of the polynomial $3x^3 - x^4 + 5x + 3$ is
(a) –4 (b) 4 (c) 1 (d) 3

3. Zero of the polynomial $p(x) = a^2x$, $a \neq 0$ is
(a) x = 0 (b) x = 1 (c) x = –1 (d) a = 0

4. Which of the following is a term of a polynomial?
(a) 2x (b) $\frac{3}{x}$ (c) $x^{\sqrt{x}}$ (d) $\sqrt{x}$

5. If $p(x) = 5x^2 - 3x + 7$, then p(1) equals
(a) –10 (b) 9 (c) –9 (d) 10

6. Factorisation of $x^3 + 1$ is
(a) $(x + 1)(x^2 - x + 1)$ (b) $(x + 1)(x^2 + x + 1)$
(c) $(x + 1)(x^2 - x - 1)$ (d) $(x + 1)(x^2 + 1)$

7. If x + y + 2 = 0, then $x^3 + y^3 + 8$ equals
(a) $(x + y + 2)^3$ (b) 0 (c) 6xy (d) –6xy

8. If x = 2 is a zero of the polynomial $2x^2 + 3x - p$, then the value of p is
(a) –4 (b) 0 (c) 8 (d) 14

9. $x+\frac{1}{x}$ is
(a) a polynomial of degree 1 (b) a polynomial of degree 2
(c) a polynomial of degree 3 (d) not a polynomial

10. Integral zeroes of the polynomial (x + 3)(x – 7) are
(a) –3, –7 (b) 3, 7 (c) –3, 7 (d) 3, –7

11. The remainder when $p(x) = 2x^2 - x - 6$ is divided by (x – 2) is
(a) p(– 2) (b) p(2) (c) p(3) (d) p(–3)

12. If $2\left(a^2+b^2\right)=\left(a+b\right)^2$, then
(a) a + b = 0 (b) a = b (c) 2a = b (d) ab = 0

13. If $x^3 + 3x^2 + 3x + 1$ is divided by (x + 1), then the remainder is
(a) –8 (b) 0 (c) 8 (d) $\frac{1}{8}$

14. The value of $(525)^2 - (475)^2$ is
(a) 100 (b) 1000 (c) 100000 (d) –100

15. If a + b = –1, then the value of $a^3 + b^3 - 3ab$ is

(a) –1 (b) 1 (c) 26 (d) –26

16. The value of $(2-a)^3 + (2-b)^3 + (2-c)^3 - 3(2-a)(2-b)(2-c)$ when a + b + c = 6 is

(a) –3 (b) 3 (c) 0 (d) –1

17. If $\frac{a}{b} + \frac{b}{a} = 1, (a \neq 0, b \neq 0)$, then the value of $a^3 - b^3$ is

(a) –1 (b) 0 (c) 1 (d) $\frac{1}{2}$

18. If $x = \frac{1}{2-\sqrt{3}}$, then the value of $(x^2 - 4x + 1)$ is

(a) –1 (b) 0 (c) 1 (d) 3

19. The number of zeroes of the polynomial $x^3 + x - 3 - 3x^2$ is

(a) 1 (b) 2 (c) 0 (d) 3

20. If (x + 2) and (x – 2) are factors of $ax^4 + 2x - 3x^2 + bx - 4$, then the value of a + b is

(a) –7 (b) 7 (c) 14 (d) –8

PRACTICE QUESTIONS
CLASS IX : CHAPTER - 2
POLYNOMIALS

1. Factorize the following: $9x^2 + 6x + 1 - 25y^2$.

2. Factorize the following: $a^2 + b^2 + 2ab + 2bc + 2ca$

3. Show that $p(x) = x^3 - 3x^2 + 2x - 6$ has only one real zero.

4. Find the value of a if $x + 6$ is a factor of $x^3 + 3x^2 + 4x + a$.

5. If polynomials $ax^3 + 3x^2 - 3$ and $2x^3 - 5x + a$ leaves the same remainder when each is divided by $x - 4$, find the value of a..

6. The polynomial $f(x)= x^4 - 2x^3 +3x^2 - ax + b$ when divided by $(x - 1)$ and $(x + 1)$ leaves the remainders 5 and 19 respectively. Find the values of a and b. Hence, find the remainder when f(x) is divided by $(x - 2)$.

7. If the polynomials $2x^3 +ax^2 + 3x - 5$ and $x^3 + x^2 - 2x + a$ leave the same remainder when divided by $(x - 2)$, find the value of a. Also, find the remainder in each case.

8. If the polynomials $az^3 + 4z^2 + 3z - 4$ and $z^3 - 4z + a$ leave the same remainder when divided by $z - 3$, find the value of a.

9. The polynomial $p(x) = x^4 - 2x^3 + 3x^2 - ax + 3a - 7$ when divided by $x + 1$ leaves the remainder 19. Find the values of a. Also find the remainder when $p(x)$ is divided by $x + 2$.

10. If both $x - 2$ and $x - \frac{1}{2}$ are factors of $px^2 + 5x + r$, show that $p = r$.

11. Without actual division, prove that $2x^4 - 5x^3 + 2x^2 - x + 2$ is divisible by $x^2 - 3x + 2$.

12. Simplify $(2x - 5y)^3 - (2x + 5y)^3$.

13. Multiply $x^2 + 4y^2 + z^2 + 2xy + xz - 2yz$ by $(- z + x - 2y)$.

14. If a, b, c are all non-zero and $a + b + c = 0$, prove that $\frac{a^2}{bc}+\frac{b^2}{ca}+\frac{c^2}{ab}=3$

15. If $a + b + c = 5$ and $ab + bc + ca = 10$, then prove that $a^3 + b^3 + c^3 -3abc = - 25$.

16. Without actual division, prove that $2x^4 - 6x^3 +3x^2 +3x - 2$ is exactly divisible by $x^2 - 3x + 2$.

17. Without actual division, prove that $x^3 - 3x^2 - 13x + 15$ is exactly divisible by $x^2 + 2x - 3$.

18. Find the values of a and b so that the polynomial $x^3 - 10x^2 +ax + b$ is exactly divisible by $(x - 1)$ as well as $(x - 2)$.

19. Find the integral zeroes of the polynomial $2x^3 + 5x^2 - 5x - 2$.

20. If $(x - 3)$ and $\left(x-\frac{1}{3}\right)$ are both factors of $ax^2 + 5x + b$, then show that $a = b$.

21. Find the values of a and b so that the polynomial $x^4 + ax^3 - 7x^2 +8x + b$ is exactly divisible by $(x + 2)$ as well as $(x + 3)$.

22. If $x^3 + ax^2 + bx + 6$ has $(x - 2)$ as a factor and leaves a remainder 3 when divided by $(x - 3)$, find the values of a and b.

23. Find the value of $x^3 + y^3 + 15xy - 125$ if $x + y = 5$.

24. Without actually calculating, find the value of $(25)^3 - (75)^3 + (50)^3$.

25. Factorise each of the following cubic expressions:

(i) $8x^3 - y^3 - 12x^2y + 6xy^2$
(ii) $27q^3 - 125p^3 - 135q^2p + 225qp^2$
(iii) $8x^3 + 729 + 108x^2 + 486x$
(iv) $27x^3 - \frac{1}{216} - \frac{9}{2}x^2 + \frac{1}{4}x$

26. Factorise:

(i) $x^3 + 216y^3 + 8z^3 - 36xyz$
(ii) $a^3 - 64b^3 - 27c^3 - 36abc$

27. Factorise: $\left(\frac{1}{2}x - 3y\right)^3 + \left(3y - \sqrt{3}z\right)^3 + \left(\sqrt{3}z - \frac{1}{2}x\right)^3$

28. Give one example each of a binomial of degree 35, and of a monomial of degree 100.

29. Find a zero of the polynomial $p(x) = 2x + 1$.

30. Verify whether 2 and 0 are zeroes of the polynomial $x^2 - 2x$.

31. Find the zero of the polynomial in each of the following cases:

(i) $p(x) = x + 5$ (ii) $p(x) = x - 5$ (iii) $p(x) = 2x + 5$
(iv) $p(x) = 3x - 2$ (v) $p(x) = 3x$ (vi) $p(x) = ax$, $a \neq 0$

32. Find the value of each of the following polynomials at the indicated value of variables:

(i) $p(x) = 5x^2 - 3x + 7$ at $x = 1$.
(ii) $q(y) = 3y^3 - 4y + \sqrt{11}$ at $y = 2$.
(iii) $p(t) = 4t^4 + 5t^3 - t^2 + 6$ at $t = a$.

33. Divide $p(x)$ by $g(x)$, where $p(x) = x + 3x^2 - 1$ and $g(x) = 1 + x$.

34. Divide the polynomial $3x^4 - 4x^3 - 3x - 1$ by $x - 1$.

35. Find the remainder obtained on dividing $p(x) = x^3 + 1$ by $x + 1$.

36. Find the remainder when $x^4 + x^3 - 2x^2 + x + 1$ is divided by $x - 1$.

37. Check whether the polynomial $q(t) = 4t^3 + 4t^2 - t - 1$ is a multiple of $2t + 1$.

38. Check whether p(x) is a multiple of g(x) or not, where $p(x) = x^3 - x + 1$, $g(x) = 2 - 3x$.

39. Check whether g(x) is a factor of p(x) or not, where $p(x) = 8x^3 - 6x^2 - 4x + 3$, $g(x) = \frac{x}{3} - \frac{1}{4}$.

40. Find the remainder when $x^3 - ax^2 + 6x - a$ is divided by $x - a$.

41. Examine whether $x + 2$ is a factor of $x^3 + 3x^2 + 5x + 6$ and of $2x + 4$.

42. Find the value of k, if $x - 1$ is a factor of $4x^3 + 3x^2 - 4x + k$.

43. Find the value of a, if $x - a$ is a factor of $x^3 - ax^2 + 2x + a - 1$.

44. Factorise $6x^2 + 17x + 5$

45. Factorise $y^2 - 5y + 6$

46. Factorise $x^3 - 23x^2 + 142x - 120$.

47. Factorise :
(i) $x^3 - 2x^2 - x + 2$ (ii) $x^3 - 3x^2 - 9x - 5$
(iii) $x^3 + 13x^2 + 32x + 20$ (iv) $2y^3 + y^2 - 2y - 1$

48. Factorise : $4x^2 + 9y^2 + 16z^2 + 12xy - 24yz - 16xz$

49. Expand $(4a - 2b - 3c)^2$.

50. Factorise $4x^2 + y^2 + z^2 - 4xy - 2yz + 4xz$.

51. If $x + 1$ is a factor of $ax3 + x2 - 2x + 4a - 9$, find the value of a.

52. By actual division, find the quotient and the remainder when the first polynomial is divided by the second polynomial : $x^4 + 1$; $x - 1$

53. Find the zeroes of the polynomial : $p(x) = (x - 2)^2 - (x + 2)^2$

54. Factorise :
(i) $x^2 + 9x + 18$ (ii) $6x^2 + 7x - 3$
(iii) $2x^2 - 7x - 15$ (iv) $84 - 2r - 2r^2$

55. Factorise :
(i) $2x^3 - 3x^2 - 17x + 30$ (ii) $x^3 - 6x^2 + 11x - 6$
(iii) $x^3 + x^2 - 4x - 4$ (iv) $3x^3 - x^2 - 3x + 1$

56. Using suitable identity, evaluate the following:
(i) 103^3 (ii) 101×102 (iii) 999^2

57. Factorise the following:
(i) $4x^2 + 20x + 25$
(ii) $9y^2 - 66yz + 121z^2$
(iii) $\left(2x + \frac{1}{3}\right)^2 - \left(x - \frac{1}{2}\right)^2$

58. Factorise the following :
(i) $9x^2 - 12x + 3$ (ii) $9x^2 - 12x + 4$

59. If $a + b + c = 9$ and $ab + bc + ca = 26$, find $a^2 + b^2 + c^2$.

60. Expand the following :
(i) $(4a - b + 2c)^2$
(ii) $(3a - 5b - c)^2$

(iii) $(-x + 2y - 3z)^2$

61. Find the value of
(i) $x^3 + y^3 - 12xy + 64$, when $x + y = -4$
(ii) $x^3 - 8y^3 - 36xy - 216$, when $x = 2y + 6$

62. Factorise the following :
(i) $9x^2 + 4y^2 + 16z^2 + 12xy - 16yz - 24xz$
(ii) $25x^2 + 16y^2 + 4z^2 - 40xy + 16yz - 20xz$
(iii) $16x^2 + 4y^2 + 9z^2 - 16xy - 12yz + 24\,xz$

63. Expand the following :
(i) $(3a - 2b)^3$ (ii) $\left(\frac{1}{x}+\frac{y}{3}\right)^3$ (iii) $\left(4-\frac{1}{3x}\right)^3$

64. Find the following products:
(i) $\left(\frac{x}{2}+2y\right)\left(\frac{x^2}{4}-xy+4y^2\right)$ (ii) $(x^2-1)(x^4+x^2+1)$

65. Factorise the following :
(i) $8p^3+\frac{12}{5}p^2+\frac{6}{25}p+\frac{1}{125}$
(ii) $1 - 64a^3 - 12a + 48a^2$

66. Without finding the cubes, factorise $(x - 2y)^3 + (2y - 3z)^3 + (3z - x)^3$

67. Give possible expressions for the length and breadth of the rectangle whose area is given by $4a^2 + 4a - 3$.

68. Factorise: (i) $1+64x^3$ (ii) $a^3-2\sqrt{2}b^3$

69. Evaluate each of the following using suitable identities:
(i) $(104)^3$ (ii) $(999)^3$

70. Factorise : $8x^3 + 27y^3 + 36x^2y + 54xy^2$

71. Factorise : $8x^3 + y^3 + 27z^3 - 18xyz$

72. Verify : (i) $x^3 + y^3 = (x + y)(x^2 - xy + y^2)$ (ii) $x^3 - y^3 = (x - y)(x^2 + xy + y^2)$

73. Factorise each of the following:
(i) $27y^3 + 125z^3$ (ii) $64m^3 - 343n^3$

74. Factorise : $27x^3 + y^3 + z^3 - 9xyz$

75. Without actually calculating the cubes, find the value of each of the following:
(i) $(-12)^3 + (7)^3 + (5)^3$
(ii) $(28)^3 + (-15)^3 + (-13)^3$

76. Find the following product :$(2x - y + 3z)(4x^2 + y^2 + 9z^2 + 2xy + 3yz - 6xz)$

77. Factorise :
(i) $a^3 - 8b^3 - 64c^3 - 24abc$ (ii) $2\sqrt{2}\,a^3 + 8b^3 - 27c^3 + 18\sqrt{2}\,abc$.

78. Give possible expressions for the length and breadth of rectangles, in which its areas is given by $35y^2 + 13y - 12$

79. Without actually calculating the cubes, find the value of :

$(i)\left(\frac{1}{2}\right)^3 + \left(\frac{1}{3}\right)^3 - \left(\frac{5}{6}\right)^3$ $\qquad$ $(ii)\left(0.2\right)^3 - \left(0.3\right)^3 + \left(0.1\right)^3$

80. By Remainder Theorem find the remainder, when $p(x)$ is divided by $g(x)$, where
(i) $p(x) = x^3 - 2x^2 - 4x - 1$, $g(x) = x + 1$
(ii) $p(x) = x^3 - 3x^2 + 4x + 50$, $g(x) = x - 3$
(iii) $p(x) = 4x^3 - 12x^2 + 14x - 3$, $g(x) = 2x - 1$
(iv) $p(x) = x^3 - 6x^2 + 2x - 4$, $g(x) = 1 - \frac{3}{2}x$

81. Check whether $p(x)$ is a multiple of $g(x)$ or not :
(i) $p(x) = x^3 - 5x^2 + 4x - 3$, $g(x) = x - 2$
(ii) $p(x) = 2x^3 - 11x^2 - 4x + 5$, $g(x) = 2x + 1$

82. Show that $p - 1$ is a factor of $p^{10} - 1$ and also of $p^{11} - 1$.

83. For what value of m is $x^3 - 2mx^2 + 16$ divisible by $x + 2$?

84. If $x + 2a$ is a factor of $x^5 - 4a^2x^3 + 2x + 2a + 3$, find a.

85. Find the value of m so that $2x - 1$ be a factor of $8x^4 + 4x^3 - 16x^2 + 10x + m$.

86. Show that :
(i) $x + 3$ is a factor of $69 + 11x - x^2 + x^3$.
(ii) $2x - 3$ is a factor of $x + 2x^3 - 9x^2 + 12$.

87. If $x + y = 12$ and $xy = 27$, find the value of $x^3 + y^3$.

88. Without actually calculating the cubes, find the value of $48^3 - 30^3 - 18^3$.

89. Without finding the cubes, factorise $(2x - 5y)^3 + (5y - 3z)^3 + (3z - 2x)^3$.

90. Without finding the cubes, factorise $(x - y)^3 + (y - z)^3 + (z - x)^3$.

MCQ WORKSHEET-I
CLASS IX : CHAPTER - 3
COORDINATE GEOMETRY

1. Point (–3, –2) lies in the quadrant:
(a) I (b) II (c) III (d) IV

2. Point (5, –4) lies in the quadrant:
(a) I (b) II (c) III (d) IV

3. Point (1, 7) lies in the quadrant:
(a) I (b) II (c) III (d) IV

4. Point (–6, 4) lies in the quadrant:
(a) I (b) II (c) III (d) IV

5. The point (–4, –3) means:
(a) x = –4, y = –3 (b) x = –3, y = –4 (c) x = 4, y = 3 (d) None of these

6. Point (0, 4) lies on the:
(a) I quadrant (b) II quadrant (c) x – axis (d) y – axis

7. Point (5, 0) lies on the:
(a) I quadrant (b) II quadrant (c) x – axis (d) y – axis

8. On joining points (0, 0), (0, 2), (2,2) and (2, 0) we obtain a:
(a) Square (b) Rectangle (c) Rhombus (d) Parallelogram

9. Point (–2, 3) lies in the:
(a) I quadrant (b) II quadrant (c) III quadrant (d) IV quadrant

10. Point (0, –2) lies:
(a) on the x-axis (b) in the II quadrant (c) on the y-axis (d) in the IV quadrant

11. Signs of the abscissa and ordinate of a point in the first quadrant are respectively:
(a) +, + (b) –, + (c) +, – (d) –, –

12. Signs of the abscissa and ordinate of a point in the second quadrant are respectively:
(a) +, + (b) –, + (c) +, – (d) –, –

13. Signs of the abscissa and ordinate of a point in the third quadrant are respectively:
(a) +, + (b) –, + (c) +, – (d) –, –

14. Signs of the abscissa and ordinate of a point in the fourth quadrant are respectively:
(a) +, + (b) –, + (c) +, – (d) –, –

15. Point (–1, 0) lies in the:
(a) on the negative direction of x – axis (b) on the negative direction of y – axis
(c) in the III quadrant (d) in the IV quadrant

MCQ WORKSHEET-II
CLASS IX : CHAPTER - 3
COORDINATE GEOMETRY

1. Point (0, –2) lies in the:
(a) on the negative direction of x – axis (b) on the negative direction of y – axis
(c) in the I quadrant (d) in the II quadrant

2. Abscissa of the all the points on x – axis is:
(a) 0 (b) 1 (c) –1 (d) any number

3. Ordinate of the all the points on x – axis is:
(a) 0 (b) 1 (c) –1 (d) any number

4. Abscissa of the all the points on y – axis is:
(a) 0 (b) 1 (c) –1 (d) any number

5. Ordinate of the all the points on y – axis is:
(a) 0 (b) 1 (c) –1 (d) any number

6. A point both of whose coordinates are negative will lie in:
(a) I quadrant (b) II quadrant (c) x – axis (d) y – axis

7. A point both of whose coordinates are positive will lie in:
(a) I quadrant (b) II quadrant (c) x – axis (d) y – axis

8. If y – coordinate of a point is zero, then this point always lies:
(a) I quadrant (b) II quadrant (c) x – axis (d) y – axis

9. If x – coordinate of a point is zero, then this point always lies:
(a) I quadrant (b) II quadrant (c) x – axis (d) y – axis

10. The point (1, –1), (2, –2), (4, –5), (–3,–4) lies in:
(a) II quadrant (b) III quadrant (c) IV quadrant
(d) do not lie in the same quadrant

11. The point (1, –2), (2, –3), (4, –6), (2,–7) lies in:
(a) II quadrant (b) III quadrant (c) IV quadrant
(d) do not lie in the same quadrant

12. The point (–5, 2) and (2,–5) lies in:
(a) same quadrant (b) II and III quadrant, respectively
(c) II and IV quadrant, , respectively (d) IV and II quadrant, respectively

13. The point whose ordinate is 4 and which lies on y – axis is:
(a) (4, 0) (b) (0, 4) (c) (1, 4) (d) (4, 2)

14. Abscissa of a point is positive in:
(a) I and II quadrant (b) I and IV quadrant
(c) I quadrant only (d) II quadrant only

15. The perpendicular distance of the point P(3,4) from the y – axis is:
(a) 3 (b) 4 (c) 5 (d) 7

MCQ WORKSHEET-III
CLASS IX : CHAPTER - 3
COORDINATE GEOMETRY

1. The point (–2, –5) lies in the
(a) I quadrant (b) II quadrant (c) III quadrant (d) IV quadrant

2. The sign of x-coordinate of a point lying in third quadrant is
(a) + (b) – (c) ± (d) IV quadrant

3. The signs of respective x-coordinate and y-coordinates of a point lying 2nd quadrant are
(a) –, + (b) –, – (c) +, – (d) +, +

4. The point (0, 4) lies on
(a) I quadrant (b) negative x – axis (c) positive x – axis (d) y – axis

5. The y-coordinate of any point lying on x-axis is
(a) 0 (b) 1 (c) –1 (d) any number

6. The point where the two axes meet, is called
(a) x-coordinate (b) y- coordinate (c) quadrant (d) origin

7. The point (–5, 4) and (4, –5) are situated in
(a) same quadrant (b) I and III quadrant, respectively
(c) Different quadrants (d) IV and II quadrant, respectively

8. The figure obtained by plotting the points (2, 3), (–2, 3),(–2, –3) and (2, –3) is a
(a) trapezium (b) rectangle (c) square (d) rhombus

9.

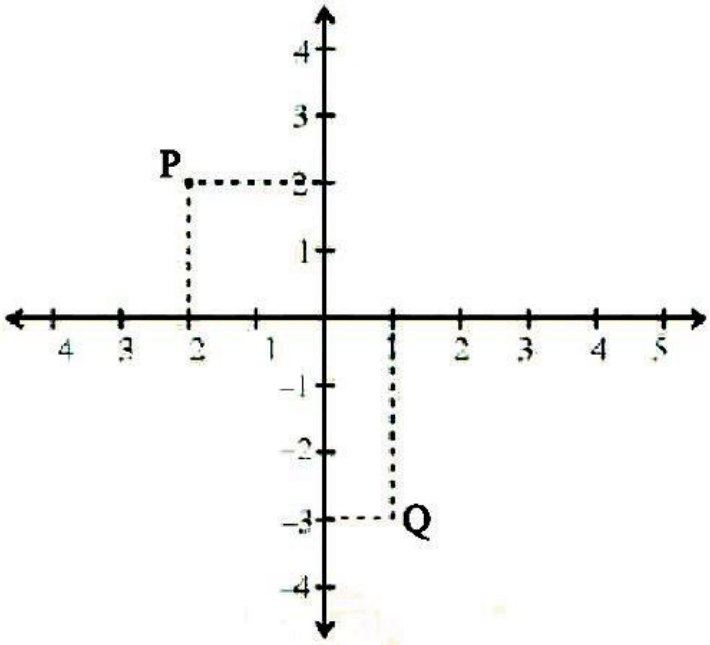

In the given figure, on the sides the respective coordinates of points P and Q respectively are:
(a) (–2, –2), (1, 3) (b) (–2, –2), (–1, 3) (c) (–2, 2), (1, –3) (d) (–2, 2), (1, 3)

10. The point (0, –3) lies on
(a) negative side of y – axis (b) negative side of x – axis
(c) positive side of x – axis (d) positive side of y – axis

11. If the coordinates of two points P and Q are (2, –3) and (–6, 5), then the value of (x-coordinate of P) – (x-coordinate of Q) is
(a) 2 (b) –6 (c) –8 (d) 8

12.

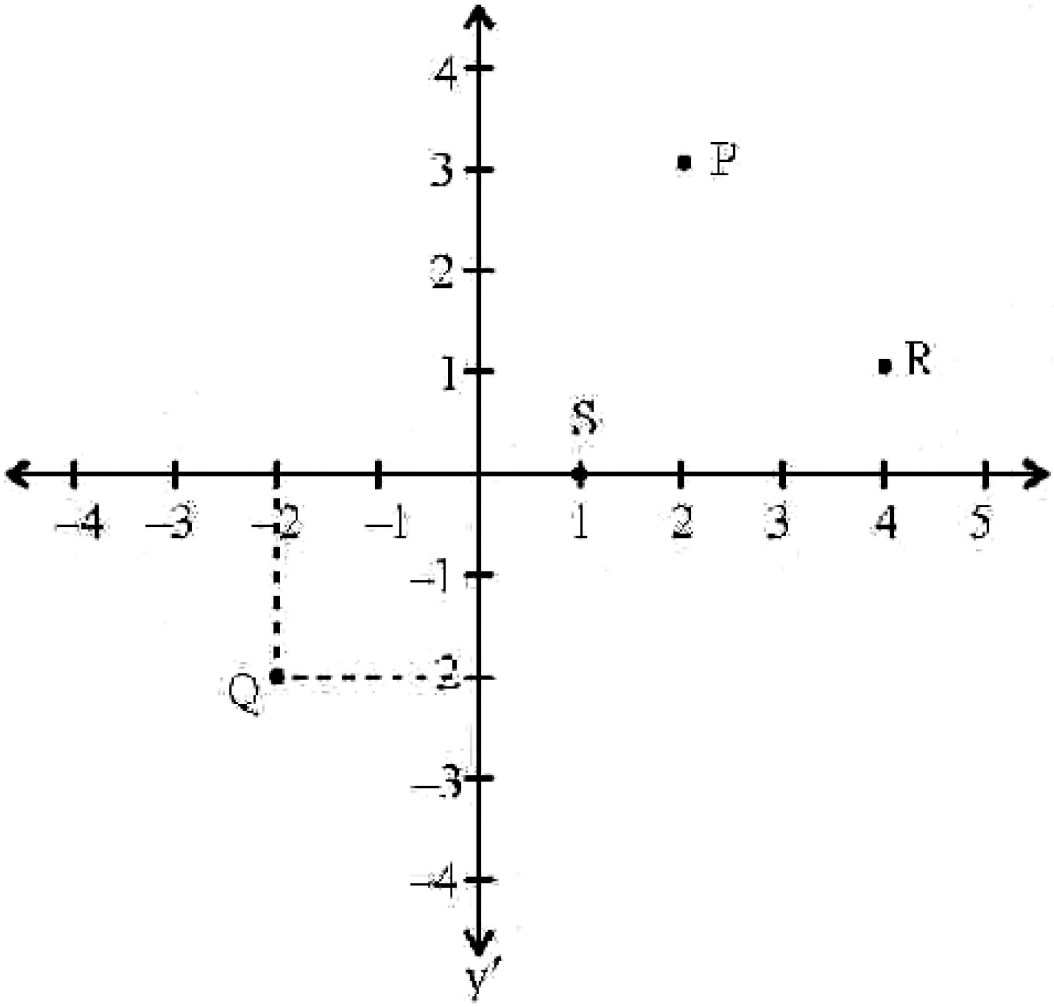

The point whose y-coordinate is 3 in the given figure is
(a) P (b) Q (c) R (d) S

13. The coordinates of the point lying on the negative side of x-axis at a distance of 5 units from origin are
(a) (0, 5) (b) (0, –5) (c) (–5, 0) (d) (5, 0)

14. The distance of the (4, –3) from x – axis is
(a) 3 units (b) –3 units (c) 4 units (d) 5 units

15. The origin lies on
(a) x-axis only (b) both axes (c) y-axis only (d) none of the axes

PRACTICE QUESTIONS
CLASS IX : CHAPTER - 3
COORDINATE GEOMETRY

1. Which of the following points lie in I and II quadrants?
(1, 1), (2, –3), (–2, 3), (-1, 1), (–3, –2), (4, 3)

2. Which of the following points lie on (a) x-axis (b) y-axis?
(5, 1), (8, 0), (0, 4), (–3, 0), (0, –3), (0, 5), (0, 0)

3. If the x-coordinate of a point is negative, it can lie in which quadrants?

4.

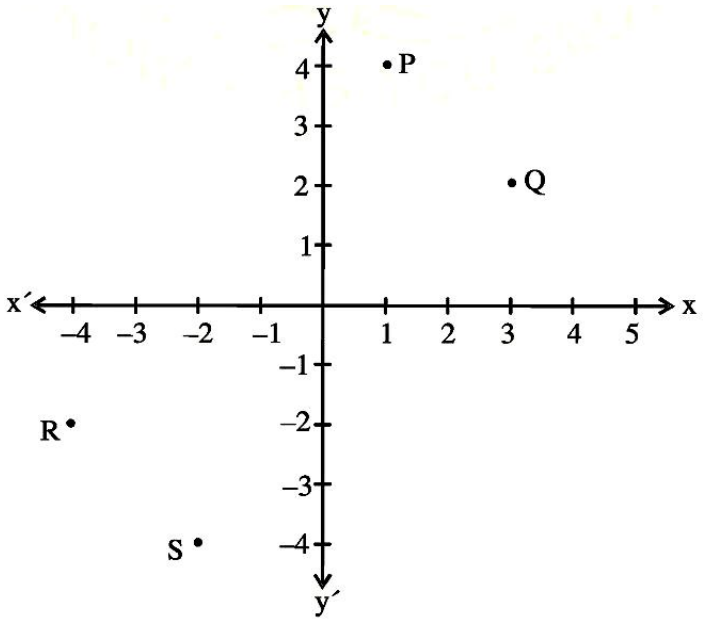

From the figure, write the coordinates of the point P, Q, R and S. Does the line joining P and Q pass through origin?

5. Write the coordinates of the following points:
(i) lying on both axes
(ii) lying on x-axis and with x-coordinate 4
(iii) lying on y-axis with y-coordinate –3.

6. The coordinates of the three vertices of a rectangle ABCD are A(3, 2), B(–4, 2), C(–4, 5). Plot these points and write the coordinates of D.

7.

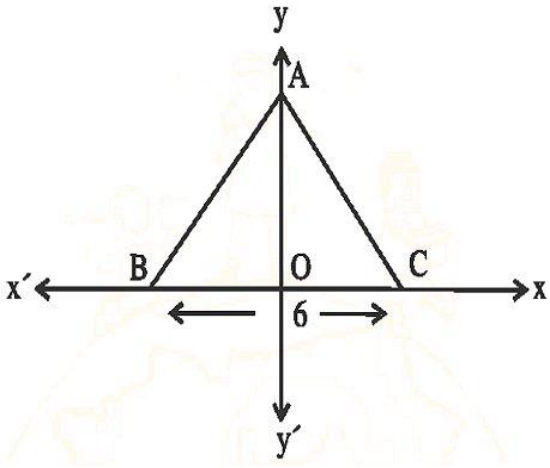

ABC is an equilateral triangle as shown in the figure. Find the coordinates of its vertices.

8. Plot the following points on a graph paper:

x	1	2	3	4	5
y	5	8	11	14	17

Join these points. What do you observe?

9. What is the name of horizontal and the vertical lines drawn to determine the position of any point in the Cartesian plane?

10. What is the name of each part of the plane formed by these two lines?

11. Write the name of the point where these two lines intersect.

12. Locate the points (5, 0), (0, 5), (2, 5), (5, 2), (–3, 5), (–3, –5), (5, –3) and (6, 1) in the Cartesian plane.

13. Draw the line passing through (2, 3) and (3, 2). Find the coordinates of the points at which this line meets the *x*-axis and *y*-axis.

14.

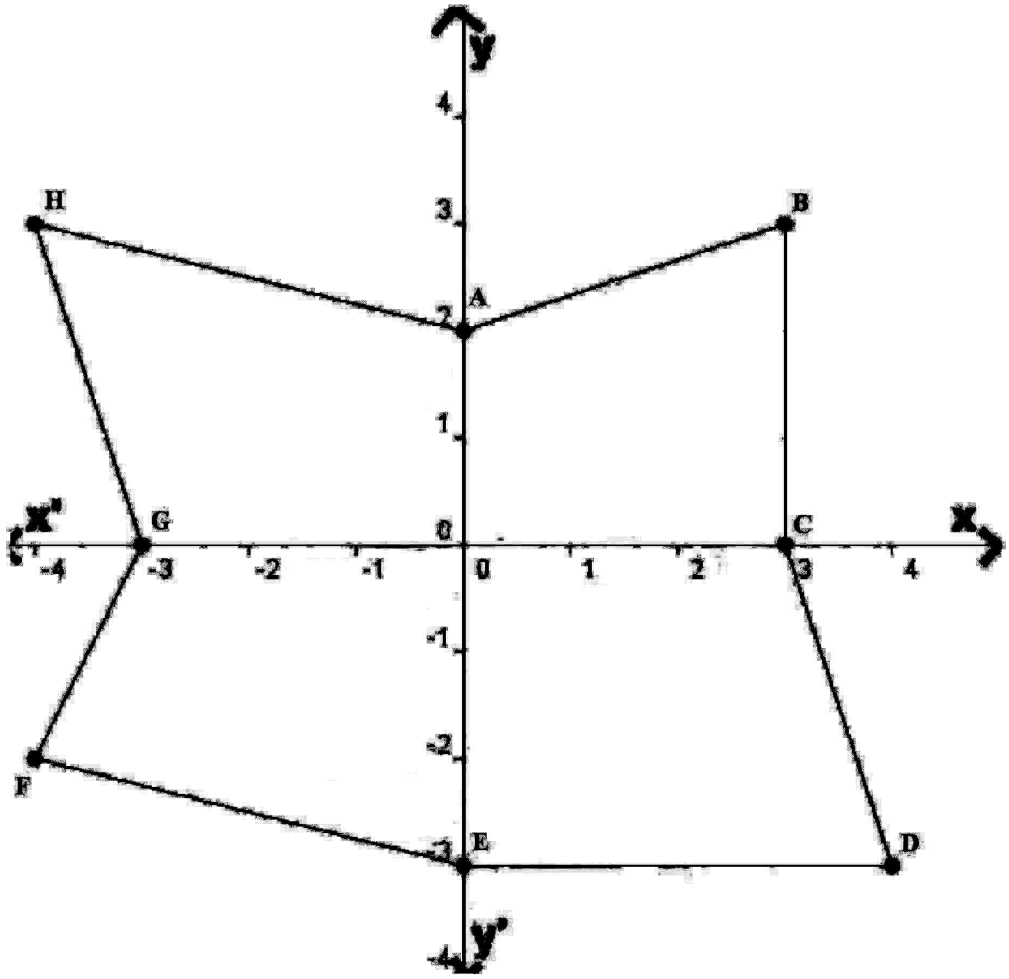

Locate the coordinates of labelled points A, B, C, D, E, F, G and H in the following diagram:

15. Plot the following ordered pairs of number (*x*, *y*) as points in the Cartesian plane. Use the scale 1cm = 1 unit on the axes.

x	–3	0	–1	4	2
y	7	–3.5	–3	4	–3

16. In which quadrant or on which axis do each of the points (– 2, 4), (3, – 1), (– 1, 0), (1, 2) and (– 3, – 5) lie? Verify your answer by locating them on the Cartesian plane.

17.

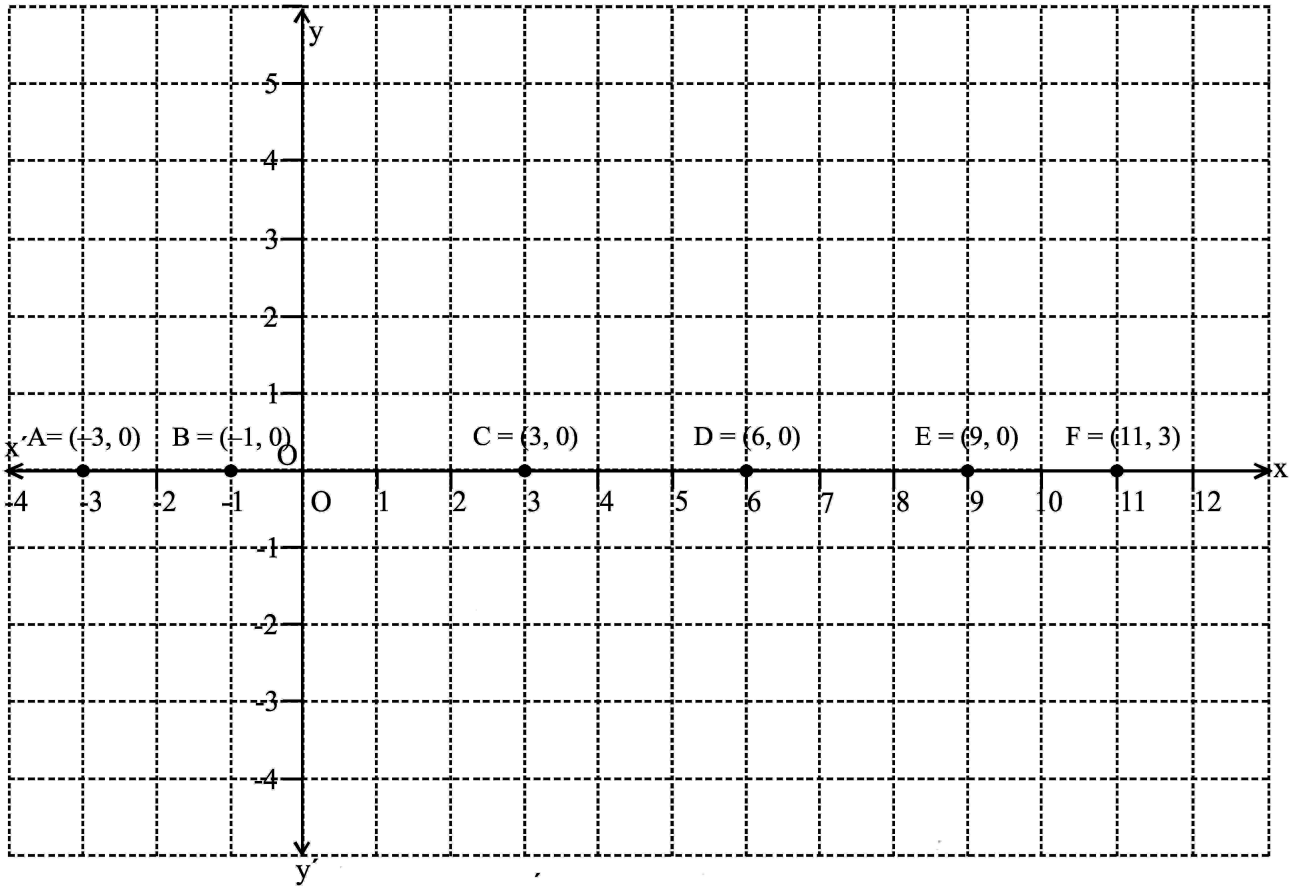

Read the given graph and answer the following questions:

(a) Complete the table given below

Point	Location	Coordinates	Abscissa	Ordinates
A				
B				
C				
D				
E				
F				

(b) What are the coordinates of a general point on the x-axis?

18. Plot the points (x, y) given in the following table on the plane, choosing suitable units of distance on the axes.

x	–1	2	–4	2	–3
y	0	–5	2	1	2

19. Plot the following points and verify if they lie on a line. If they lie on a line, name it.

(i) (0, 2), (0, 5), (0, 6), (0, 3.5)

(ii) A (1, 1), B (1, 2), C (1, 3), D (1, 4)

(iii) K (1, 3), L (2, 3), M (3, 3), N (4, 3)

(iv) W (2, 6), X (3, 5), Y (5, 3), Z (6, 2)

20. Plot the following points on a graph sheet. Verify if they lie on a line

(a) A(4, 0), B(4, 2), C(4, 6), D(4, 2.5)

(b) P(1, 1), Q(2, 2), R(3, 3), S(4, 4)

(c) K(2, 3), L(5, 3), M(5, 5), N(2, 5)

21. In which quadrant or on which axis do each of the points (5, 0), (0, 5), (2, 5), (5, 2), (–3, 5), (–3, –5), (5, –3) and (6, 1) in the Cartesian plane.

22. Plot the points A (4, 4) and (–4, 4) on a graph sheet. Join the lines OA, OB and BA. What figure do you obtain.

23.

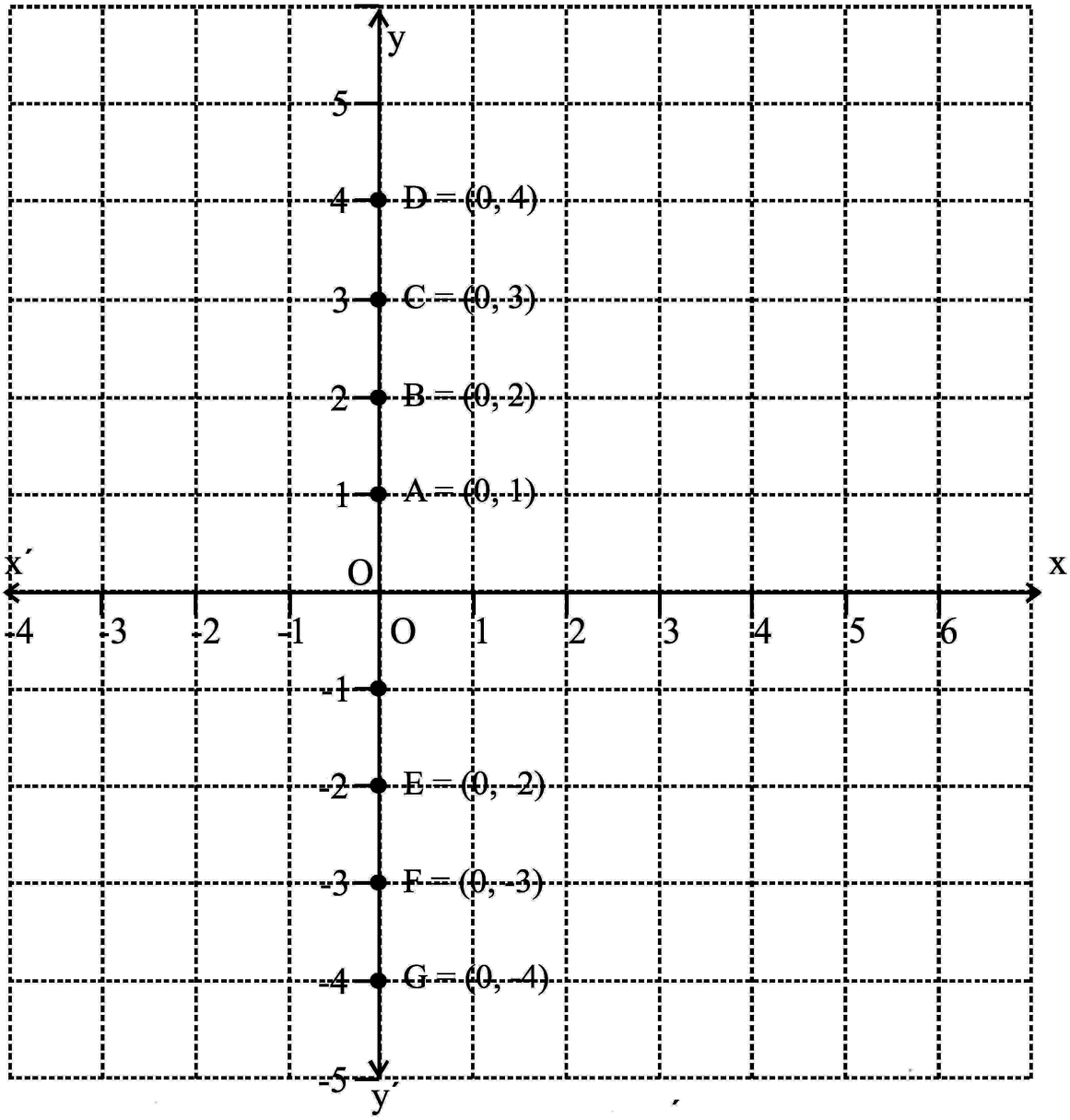

Read the given graph and answer the following questions:

(a) Complete the table given below

Point	Location	Coordinates	Abscissa	Ordinates
A				
B				
C				
D				
E				
F				

(b) What are the coordinates of a general point on the y-axis?

24. Plot the point P (– 6, 2) and from it draw PM and PN as perpendiculars to *x*-axis and *y*-axis, respectively. Write the coordinates of the points M and N.

25. Plot the following points and write the name of the figure thus obtained : P(–3, 2), Q (–7, –3), R (6, –3), S (2, 2)

26. Plot the following points and check whether they are collinear or not :

(i) (1, 3), (– 1, – 1), (– 2, – 3)
(ii) (1, 1), (2, – 3), (– 1, – 2)
(iii) (0, 0), (2, 2), (5, 5)

27.

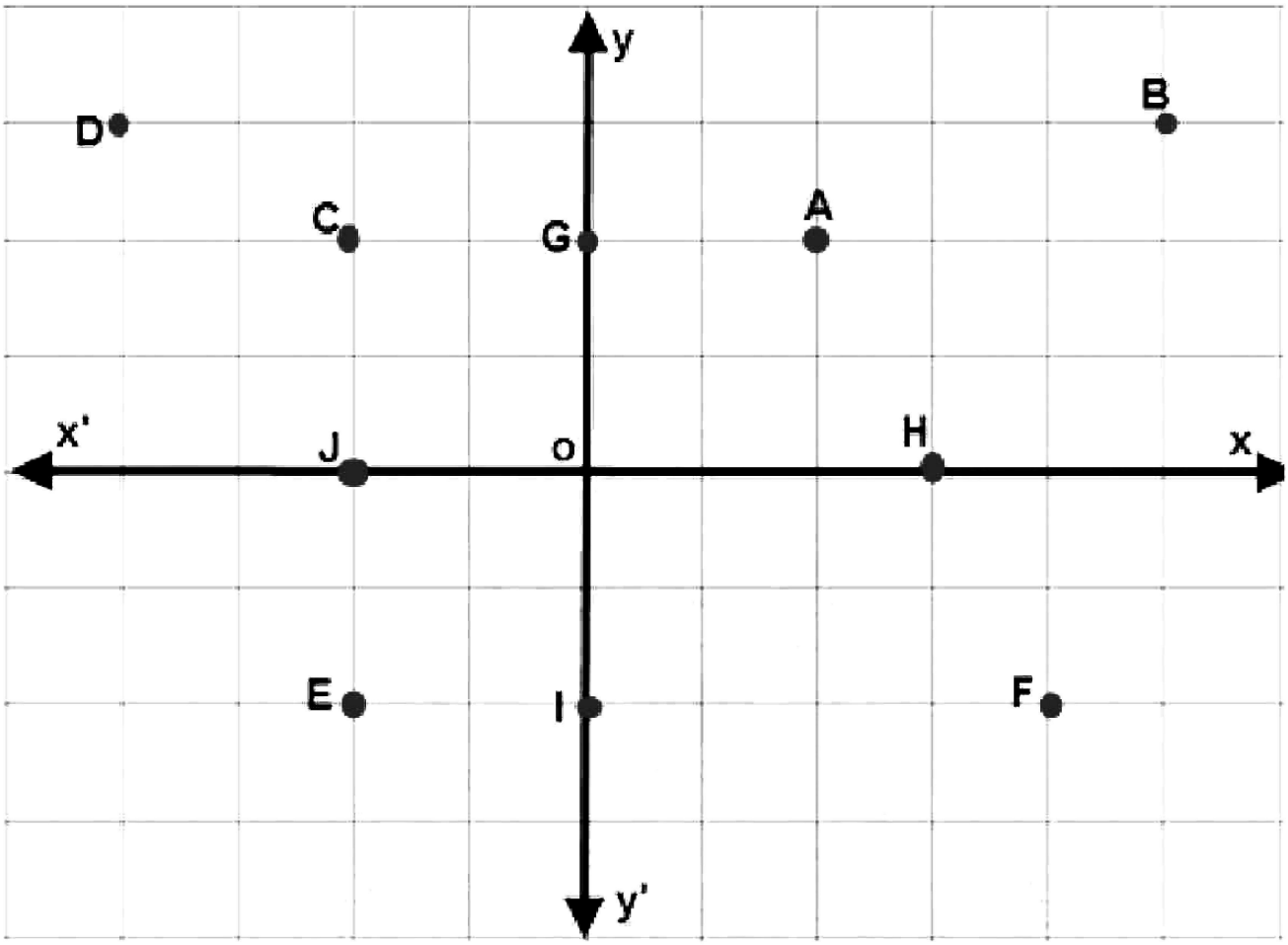

Locate the position of marked points.

28. Complete the following table by putting a tick or a cross for the given points and their location.

Point	I quadrant	II quadrant	III quadrant	IV quadrant	x-axis	y-axis
(0, 0)						
(1, 2)						
(1, –2)						
(–2, 1)						
(–1, –2)						
(0, –2)						
(–2, 0)						
(7, 9)						

29. Plot the points (x, y) given by the following table:

x	2	4	–3	–2	3	0
y	4	2	0	5	–3	0

30. Without plotting the points indicate the quadrant in which they will lie, if
(i) ordinate is 5 and abscissa is – 3
(ii) abscissa is – 5 and ordinate is – 3
(iii) abscissa is – 5 and ordinate is 3
(iv) ordinate is 5 and abscissa is 3

31. In which quadrant or on which axis each of the following points lie?
(– 3, 5), (4, – 1), (2, 0), (2, 2), (– 3, – 6)

32.

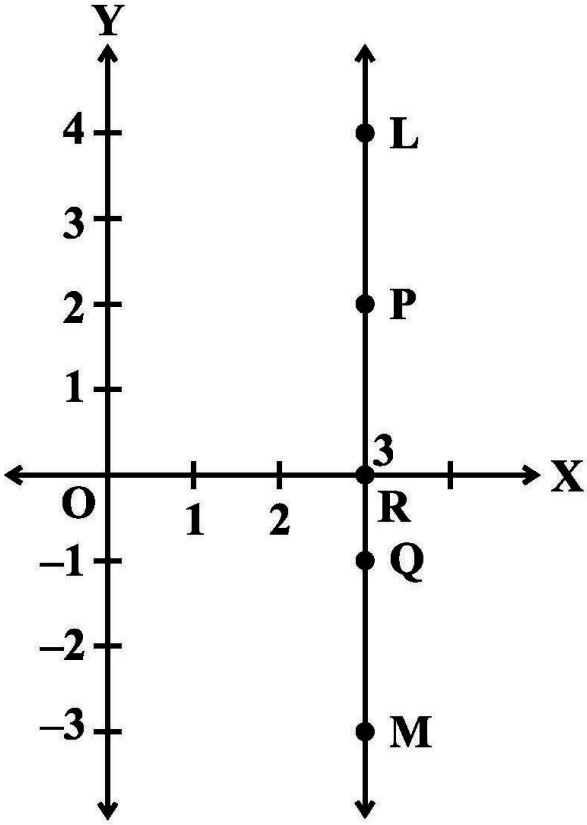

In the below Figure, LM is a line parallel to the *y*-axis at a distance of 3 units.
(i) What are the coordinates of the points P, R and Q?
(ii) What is the difference between the abscissa of the points L and M?

33. Which of the following points lie on *y*-axis?
A (1, 1), B (1, 0), C (0, 1), D (0, 0), E (0, – 1), F (– 1, 0), G (0, 5), H (–7, 0), I (3, 3).

34. Plot the points (*x*, *y*) given by the following table. Use scale 1 cm = 0.25 units

x	1.25	0.25	1.5	–1.75
y	–0.5	1	1.5	–0.25

35. A point lies on the *x*-axis at a distance of 7 units from the *y*-axis. What are its coordinates? What will be the coordinates if it lies on *y*-axis at a distance of –7 units from *x*-axis?

36. Find the coordinates of the point
(i) which lies on *x* and *y* axes both.
(ii) whose ordinate is – 4 and which lies on *y*-axis.
(iii) whose abscissa is 5 and which lies on *x*-axis.

37. Taking 0.5 cm as 1 unit, plot the following points on the graph paper : A (1, 3), B (– 3, – 1), C (1, – 4), D (– 2, 3), E (0, – 8), F (1, 0)

38. Plot the points P (1, 0), Q (4, 0) and S (1, 3). Find the coordinates of the point R such that PQRS is a square.

39. Three vertices of a rectangle are (3, 2), (– 4, 2) and (– 4, 5). Plot these points and find the coordinates of the fourth vertex.

40. Three vertices of a rectangle are (4, 2), (– 3, 2) and (– 3, 7). Plot these points and find the coordinates of the fourth vertex.

41. Points A (5, 3), B (– 2, 3) and D (5, – 4) are three vertices of a square ABCD. Plot these points on a graph paper and hence find the coordinates of the vertex C.

42. Write the coordinates of the vertices of a rectangle whose length and breadth are 5 and 3 units respectively, one vertex at the origin, the longer side lies on the *x*-axis and one of the vertices lies in the third quadrant.

43. Plot the points A (1, – 1) and B (4, 5) (i) Draw a line segment joining these points. Write the coordinates of a point on this line segment between the points A and B. (ii) Extend this line segment and write the coordinates of a point on this line which lies outside the line segment AB.

44. Plot the points P (0, –3), Q (0, 3) and R (6, 3). Find the coordinates of the point S such that PQRS is a square.

45.

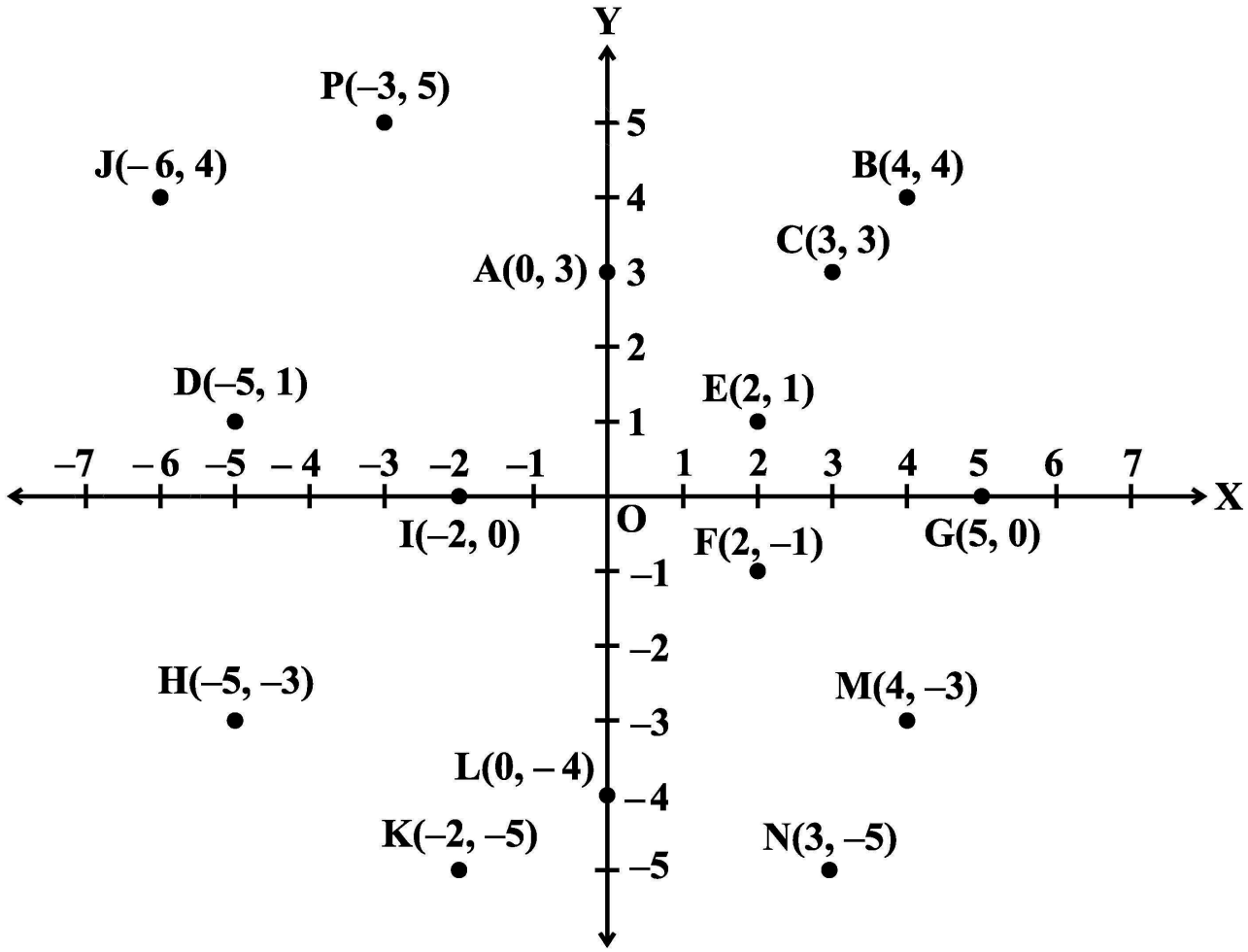

From the below graph, answer the following : (i) Write the points whose abscissa is 0. (ii) Write the points whose ordinate is 0. (iii) Write the points whose abscissa is – 5.

MCQ WORKSHEET-I
CLASS IX: CHAPTER – 4
LINEAR EQUATION IN TWO VARIABLES

1. The solution of the equation $x - 2y = 4$ is:
(a) (0, 2) (b) (4, 0) (c) (1, 1) (d) (2, 0)

2. In graphical representation of $y = -4$, line is:
(a) parallel to x – axis (b) parallel to y – axis
(c) passes through origin (d) None of these.

3. Solution of the equation $2x + 1 = x + 3$ is:
(a) 3 (b) 1 (c) 2 (d) 4

4. The graph of line $x - y = 0$ passes through:
(a) (2, 3) (b) (3, 4) (c) (5, 6) (d) (0, 0)

5. The graph of line $x + y = 7$ intersect the x-axis at:
(a) (7, 0) (b) (0, 7) (c) (–7, 0) (d) (0, –7)

6. Point (4, 1) lies on the line:
(a) $x + 2y = 5$ (b) $x + 2y = -6$ (c) $x + 2y = 6$ (d) $x + 2y = 16$

7. Graph of $x = 2$ is a line:
(a) parallel to x – axis (b) parallel to y – axis
(c) passes through origin (d) None of these.

8. The linear equation $2x - 5y = 7$ has
(a) a unique solution (b) two solutions
(c) infinitely many solutions (d) no solutions.

9. The equation $2x + 5y = 7$ has a unique solution, if x, y are:
(a) natural numbers (b) positive numbers
(c) real numbers (d) rational numbers.

10. If (2, 0) is a solution of the linear equation $2x + 3y = k$, then the value of k is
(a) 4 (b) 6 (c) 5 (d) 2

11. Any solution of the linear equation $2x + 0y + 9 = 0$ in two variables is of the form
(a) $(-\frac{9}{2}, m)$ (b) $(n, -\frac{9}{2})$ (c) $(0, -\frac{9}{2})$ (d) (–9, 0)

12. The graph of the linear equation $2x + 3y = 6$ cuts the y-axis at the point
(a) (2, 0) (b) (0, 3) (c) (3, 0) (d) (0, 2)

13. The equation $x = 7$, in two variables, can be written as
(a) $x + 0y = 7$ (b) $0x + y = 7$ (c) $0x + 0y = 7$ (d) $x + y = 7$

14. Any point on the x – axis is of the form
(a) (x, y) (b) (0, y) (c) (x, 0) (d) (x, x)

MCQ WORKSHEET-II
CLASS IX: CHAPTER – 4
LINEAR EQUATION IN TWO VARIABLES

1. Any point on the y = x is of the form
(a) (a, a) (b) (0, a) (c) (a, 0) (d) (a, –a)

2. The equation of x –axis is of the form
(a) x = 0 (b) y = 0 (c) x + y = 0 (d) x = y

3. Graph of y = 6 is a line:
(a) parallel to x – axis at a distance 6 units from the origin
(b) parallel to y – axis at a distance 6 units from the origin
(c) making an intercept 6 on the x –axis.
(d) making an intercept 6 on both the axes.

4. x=5, y=2 is a solution of the linear equation
(a) x + 2y = 7 (b) 5x + 2y = 7 (c) x + y = 7 (d) 5x + y = 7

5. If a linear equation has solutions (–2, 2), (0, 0) and (2, –2), then its is of the form
(a) y – x = 0 (b) x + y = 0 (c) –2x + y = 0 (d) –x + 2y = 0

6. The positive solutions of the equation is ax + by + c = 0 always lie in the
(a) 1st quadrant (b) 2nd quadrant (c) 3rd quadrant (d)4th quadrant

7. The graph of the linear equation 2x + 3y = 6 is a line which meets the x axis at the point
(a) (2, 0) (b) (0, 3) (c) (3, 0) (d) (0, 2)

8. The graph of the y = x passes through the point
(a) $\left(\frac{3}{2},-\frac{3}{2}\right)$ (b) $\left(0,\frac{3}{2}\right)$ (c) (1, 1) (d) $\left(\frac{-1}{2},\frac{1}{2}\right)$

9. If we multiply or divide both sides of a linear equation with a non-zero number, then the solution of the linear equation:
(a) changes (b) remains the same
(c) changes in case of multiplication only (d) changes in case of division only

10. How many linear equation in x and y can be satisfied by x = 1 and y = 2?
(a) only one (b) two (c) infinitely many (d) three

11. The point of the form (a, a) always lies on:
(a) x – axis (b) y – axis (c) on the line y = x (d) on the x + y =0

12. The point of the form (a, –a) always lies on:
(a) x = a (b) y = –a (c) y = x (d) x + y =0

MCQ WORKSHEET-III
CLASS IX: CHAPTER – 4
LINEAR EQUATION IN TWO VARIABLES

1. Which of the following is not a linear equation in two variables?
(a) $ax + by = c$ (b) $ax^2 + by = c$ (c) $2x + 3y = 5$ (d) $3x + 2y = 6$

2. The graph of $ax + by + c = 0$ is
(a) a straight line parallel to x–axis (b) a straight line parallel to y–axis
(c) a general straight line (d) a line in the 2nd and 3rd quadant

3. The solution of a linear equation in two variables is
(a) a number which satisfies the given equation
(b) an ordered pair which satisfies the given equation
(c) an ordered pair, whose respective values when substituted for x and y in the given equation, satisfies it
(d) none of these

4. One of the solution of a linear equation in two variables is
(a) (3, 2) (b) (3, –2) (c) (2, 3) (d) (–2, –3)

5. The ordered pair (m, n) satisfies the equation $ax + by + c = 0$ if
(a) $am + bn = 0$ (b) $c = 0$ (c) $am + bn + c = 0$ (d) $am + bn – c = 0$

6. The equation of x – axis is
(a) $a = 0$ (b) $y = 0$ (c) $x = 0$ (d) $y = k$

7. From the graph of a line, we can find the coordinates of
(a) only two point lying on the line
(b) only two points only lying on the line.
(c) only finite number of points lying on the line.
(d) only infinite number of points lying on the line.

8. A linear equation in two variables has
(a) no solution (b) only one solution (c) only two solutions (d) infinitely many solutions

9. An equation of the form $ax + by + c = 0$ represents a linear equation in two variables, if
(a) $a = 0, b \neq 0$ (b) $a \neq 0, b = 0$ (c) $a = 0, b = 0$ (d) $a = 0, b \neq 0$

10. The graph of the linear equation in two variables $y = mx$ is
(a) a line parallel to x – axis (b) a line parallel to y – axis
(c) a line passing through the origin (d) not a straight line

PRACTICE QUESTIONS
CLASS IX: CHAPTER – 4
LINEAR EQUATION IN TWO VARIABLES

1. Find the value of k, if $x = 2$, $y = 1$ is a solution of the equation $2x + 3y = k$.

2. Find the points where the graph of the equation $3x + 4y = 12$ cuts the x-axis and the y-axis.

3. At what point does the graph of the linear equation $x + y = 5$ meet a line which is parallel to the y-axis, at a distance 2 units from the origin and in the positive direction of x-axis.

4. Determine the point on the graph of the equation $2x + 5y = 20$ whose x-coordinate is $\frac{5}{2}$ times its ordinate.

5. Draw the graph of the equation represented by the straight line which is parallel to the x-axis and is 4 units above it.

6. Draw the graphs of linear equations $y = x$ and $y = -x$ on the same cartesian plane. What do you observe?

7. Determine the point on the graph of the linear equation $2x + 5y = 19$, whose ordinate is $1\frac{1}{2}$ times its abscissa.

8. Draw the graph of the equation represented by a straight line which is parallel to the x-axis and at a distance 3 units below it.

9. Draw the graph of the linear equation whose solutions are represented by the points having the sum of the coordinates as 10 units.

10. Write the linear equation such that each point on its graph has an ordinate 3 times its abscissa.

11. If the point (3, 4) lies on the graph of $3y = ax + 7$, then find the value of a.

12. How many solution(s) of the equation $2x + 1 = x - 3$ are there on the : (i) Number line (ii) Cartesian plane

13. Find the solution of the linear equation $x + 2y = 8$ which represents a point on (i) x-axis (ii) y-axis

14. For what value of c, the linear equation $2x + cy = 8$ has equal values of x and y for its solution.

15. Let y varies directly as x. If $y = 12$ when $x = 4$, then write a linear equation. What is the value of y when $x = 5$?

16. Draw the graph of the linear equation $2x + 3y = 12$. At what points, the graph of the equation cuts the x-axis and the y-axis?

17. Show that the points A (1, 2), B (– 1, – 16) and C (0, – 7) lie on the graph of the linear equation $y = 9x - 7$.

18. The following values of x and y are thought to satisfy a linear equation :

x	1	2
y	1	3

Draw the graph, using the values of x, y as given in the above table. At what point the graph of the linear equation (i) cuts the x-axis. (ii) cuts the y-axis.

19. The Autorikshaw fare in a city is charged Rs 10 for the first kilometer and @ Rs 4 per kilometer for subsequent distance covered. Write the linear equation to express the above statement. Draw the graph of the linear equation.

20. The work done by a body on application of a constant force is the product of the constant force and the distance travelled by the body in the direction of force. Express this in the form of a linear equation in two variables and draw its graph by taking the constant force as 3 units. What is the work done when the distance travelled is 2 units. Verify it by plotting the graph.

21. The following values of x and y are thought to satisfy a linear equation, Write the linear equation.

x	6	–6
y	–6	6

Draw the graph, using the values of x, y as given in the above table. At what point the graph of the linear equation (i) cuts the x-axis. (ii) cuts the y-axis.

22. Draw the graph of the linear equation $3x + 4y = 6$. At what points, the graph cuts the x-axis and the y-axis.

23. The force exerted to pull a cart is directly proportional to the acceleration produced in the body. Express the statement as a linear equation of two variables and draw the graph of the same by taking the constant mass equal to 6 kg. Read from the graph, the force required when the acceleration produced is (i) 5 m/sec^2, (ii) 6 m/sec^2.

24. If the temperature of a liquid can be measured in Kelvin units as x°K or in Fahrenheit units as y°F, the relation between the two systems of measurement of temperature is given by the linear equation $y = \frac{9}{5}(x - 273) + 32$

(i) Find the temperature of the liquid in Fahrenheit if the temperature of the liquid is 313°K.
(ii) If the temperature is 158° F, then find the temperature in Kelvin.

25. The linear equation that converts Fahrenheit (F) to Celsius (C) is given by the relation

$$C = \frac{5F - 160}{9}$$

(i) If the temperature is 86°F, what is the temperature in Celsius?
(ii) If the temperature is 35°C, what is the temperature in Fahrenheit?
(iii) If the temperature is 0°C what is the temperature in Fahrenheit and if the temperature is 0°F, what is the temperature in Celsius?
(iv) What is the numerical value of the temperature which is same in both the scales?

26. Draw the graph of $x + y = 7$ and $x - y = 2$ on the same graph.

27. If the point (3, 4) lies on the graph of the equation $3y = ax + 7$, find the value of a.

28. The taxi fare in a city is as follows: For the first kilometre, the fare is Rs 8 and for the subsequent distance it is Rs 5 per km. Taking the distance covered as x km and total fare as Rs y, write a linear equation for this information, and draw its graph.

29. Solve the equation $2x + 1 = x - 3$, and represent the solution(s) on
(i) the number line,
(ii) the Cartesian plane.

30. Give the geometric representations of $y = 3$ as an equation
(i) in one variable (ii) in two variables

31. Give the geometric representations of $2x + 9 = 0$ as an equation
(i) in one variable (ii) in two variables

32. The force applied on a body is directly proportional to the acceleration produced in the body. Write an equation to express this situation and plot the graph of the equation.

33. Draw the graphs of the equations $x - y + 1 = 0$ and $3x + 2y - 12 = 0$. Determine the coordinates of the vertices of the triangle formed by these lines and the x-axis, and shade the triangular region.

34. Draw the graphs of the equations y = x and $y = -x$ in the same graph paper. Find the coordinates of the point where two lines intersect.

35. Draw the graphs of the equations $3x - 2y = 4$ and $x + y - 3 = 0$ in the same graph paper. Find the coordinates of the point where two lines intersect.

36. Draw the graphs of the equations $3x - 2y + 6 = 0$ and $x + 2y - 6 = 0$ in the same graph paper. Find the area of triangle formed by the two lines and x – axis.

37. If the number of hours for which a labourer works is x and y are his wages (in rupees) and y = 2x – 1, draw the graph of work – wages equation. From the graph, find the wages of the labourer if he works for 6 hours.

38. A and B are friends. A is elder to B by 5 years. B's sister C is half the age of B while A's father D is 8 years older than twice the age of B. If the present age of D is 48 years, find the present ages of A, B and C.

39. A three-wheeler scoter charges Rs. 10 for the first km and Rs. 4.50 each for every subsequent km. For a distance of x km, an amount of Rs. Y is paid. Write the linear equation representing the above information.

40. Solve: $5x + \frac{7}{2} = \frac{3}{2}x - 14$

41. Solve: $\frac{6x+1}{3} + 1 = \frac{x-3}{6}$

42. Solve: $5x - 2(2x - 7) = 2(3x - 1) + \frac{7}{2}$

43. Solve: $\frac{3x-2}{4} - \frac{2x+3}{3} = \frac{2}{3} - x$

44. Solve: $\frac{3x+2}{7} + \frac{4(x+1)}{5} = \frac{2}{3}(2x+1)$

45. Solve: $x-\frac{x-1}{2}=1-\frac{x-2}{3}$

46. Solve: $\frac{x}{2}-\frac{1}{5}=\frac{x}{3}+\frac{1}{4}$

47. Solve: $\frac{x}{2}-\frac{3x}{4}+\frac{5x}{6}=21$

48. Solve: $x+7-\frac{8x}{3}=\frac{17}{6}-\frac{5x}{2}$

49. Solve: $\frac{3x+4}{2-6x}=\frac{-2}{5}$

50. Solve: $\frac{7x+4}{x+2}=\frac{-4}{3}$

51. The ages of Rahul and Haroon are in the ratio 5:7. Four years later the sum of their ages will be 56 years. What are their present ages?

52. Baichung's father is 26 years younger than Baichung's grandfather and 29 years older than Baichung. The sum of the ages of all the three is 135 years. What is the age of each one of them?

53. Lakshmi is a cashier in a bank. She has currency notes of denominations Rs 100, Rs 50 and Rs 10, respectively. The ratio of the number of these notes is 2:3:5. The total cash with Lakshmi is Rs 4,00,000. How many notes of each denomination does she have?

54. I have a total of Rs 300 in coins of denomination Re 1, Rs 2 and Rs 5. The number of Rs 2 coins is 3 times the number of Rs 5 coins. The total number of coins is 160. How many coins of each denomination are with me?

55. The organisers of an essay competition decide that a winner in the competition gets a prize of Rs 100 and a participant who does not win gets a prize of Rs 25. The total prize money distributed is Rs 3,000. Find the number of winners, if the total number of participants is 63.

56. The digits of a two-digit number differ by 3. If the digits are interchanged, and the resulting number is added to the original number, we get 143. What can be the original number?

57. Arjun is twice as old as Shriya. Five years ago his age was three times Shriya's age. Find their present ages.

58. A positive number is 5 times another number. If 21 is added to both the numbers, then one of the new numbers becomes twice the other new number. What are the numbers?

59. Sum of the digits of a two-digit number is 9. When we interchange the digits, it is found that the resulting new number is greater than the original number by 27. What is the two-digit number?

60. One of the two digits of a two digit number is three times the other digit. If you interchange the digits of this two-digit number and add the resulting number to the original number, you get 88. What is the original number?

61. Shobo's mother's present age is six times Shobo's present age. Shobo's age five years from now will be one third of his mother's present age. What are their present ages?

62. There is a narrow rectangular plot, reserved for a school, in Mahuli village. The length and breadth of the plot are in the ratio 11:4. At the rate Rs100 per metre it will cost the village panchayat Rs 75000 to fence the plot. What are the dimensions of the plot?

63. A grandfather is ten times older than his granddaughter. He is also 54 years older than her. Find their present ages.

64. A man's age is three times his son's age. Ten years ago he was five times his son's age. Find their present ages.

65. Present ages of Anu and Raj are in the ratio 4:5. Eight years from now the ratio of their ages will be 5:6. Find their present ages.

MCQ WORKSHEET-I
CLASS IX: CHAPTER - 5
INTRODUCTION TO EUCLID'S GEOMETRY

1. The number of dimensions, a solid has:
(a) 1 (b) 2 (c) 3 (d) 0

2. The number of dimensions, a surface has:
(a) 1 (b) 2 (c) 3 (d) 0

3. The number of dimensions, a point has:
(a) 1 (b) 2 (c) 3 (d) 0

4. The three steps from solids to points are:
(a) solids – surfaces – lines – points
(b) solids – lines – surfaces – points
(c) lines – points – surfaces - solids
(d) lines – surface – points – solids

5. Euclid's division his famous treatise "The Elements" into _____ chapters:
(a) 13 (b) 12 (c) 11 (d) 9

6. The total number of propositions in the Elements are:
(a) 465 (b) 460 (c) 13 (d) 55

7. Boundaries of solids are:
(a) surfaces (b) curves (c) lines (d) points

8. Boundaries of surfaces are:
(a) surfaces (b) curves (c) lines (d) points

9. A pyramid is solid figure, the base of which is:
(a) only a triangle (b) only a square
(c) only a rectangle (d) any polygon

10. In Indus valley civilization (about 300 B. C.) the bricks used for construction work were having dimensions in the ratio :
(a) 1 : 3 : 4 (b) 4 : 2 : 1 (c) 4 : 4 : 1 (d) 4 : 3 : 2

11. The side faces of a pyramid are
(a) triangles (b) squares (c) polygons (d) trapeziums

12. Thales belongs to the country:
(a) Bablyonia (b) Egypt (c) Greece (d) Rome.

MCQ WORKSHEET-II
CLASS IX: CHAPTER - 5
INTRODUCTION TO EUCLID'S GEOMETRY

1. Pythagoras was a student of:
(a) Thales (b) Euclid (c) Both (a) and (b) (d) Archimedes.

2. Euclid belongs to the country:
(a) Bablyonia (b) Egypt (c) Greece (d) Rome.

3. It is known that if $x + y = 10$ then $x + y + z = 10 + z$. The Euclid's axiom that illustrates this statement is:
(a) 1st Axiom (b) 2nd Axiom (c) 3rd Axiom (d) 4th Axiom

4. In ancient India, the shapes of altrars used for house hold rituals were:
(a) Squares and circles
(b) Triangles and rectangles
(c) Trapeziums and pyramids
(d) Rectangles and squares

5. The number of interwoven isosceles triangles in Sriyantras (in the Atharvaveda) is:
(a) 7 (b) 8 (c) 9 (d) 11

6. Greek's emphasized on:
(a) Inductive reasoning (b) Deductive reasoning
(c) Both (a) and (b) (d) Practical use of geometry

7. In ancient India, Altrars with combination of shapes like rectangles, triangles and trapeziums were used for:
(a) Public worship (b) Household rituals
(c) Both (a) and (b) (d) None of these

8. Which of the following needs a proof?
(a) Theorem (b) Axiom (c) Definition (d) Postulate

9. Two distinct lines cannot have more than ____ point in common
(a) 1 (b) 2 (c) 3 (d) infinite

10. A _____ may be drawn from any one point to any other point
(a) solid (b) plane surface
(c) straight line (d) none of these

MCQ WORKSHEET-III
CLASS IX: CHAPTER - 5
INTRODUCTION TO EUCLID'S GEOMETRY

1. According to Euclid's definition, the ends of a line are
(a) breadthless (b)points (c)lengthless (d) none of these

2. According to listing in the class IX book of NCERT, the first axiom is
(a) Things which are equal to the same thing, are equal to each other

(b) If equal are added to equals, the result are equal

(c) If equals are subtracted from equals, the results are equal

(d) The whole is greater than its part.

3. Things which are three times of the same thing are
(a) equal to each other (b) not equal to each other
(c) half of the same thing (d) double of the same thing

4. A solid has
(a) no dimension (b) one dimension
(c)two dimension (d) three dimension

5.

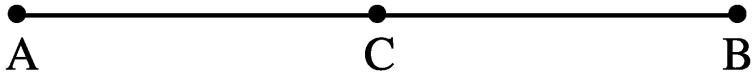

If a point C lies between two points A and B such that AC = BC, then

(a) AC = AB (b) AC = $\frac{1}{2}$AB (c) AB = $\frac{1}{2}$AC (d) AC= $\frac{1}{3}$AB

6. $\angle A = \angle B$ and $\angle B = \angle C$. According to which axiom of Euclid the relation between $\angle A$ and $\angle C$ is established?
(a) I (b) II (c) III (d) IV

7. Two distinct two points
(a) any point in common (b) one point in common
(c)two points in common (d) none of the these

8. Through two points
(a) no line can be drawn (b) a unique line can be drawn
(c) more than one line can be drawn (d) none of these

9.

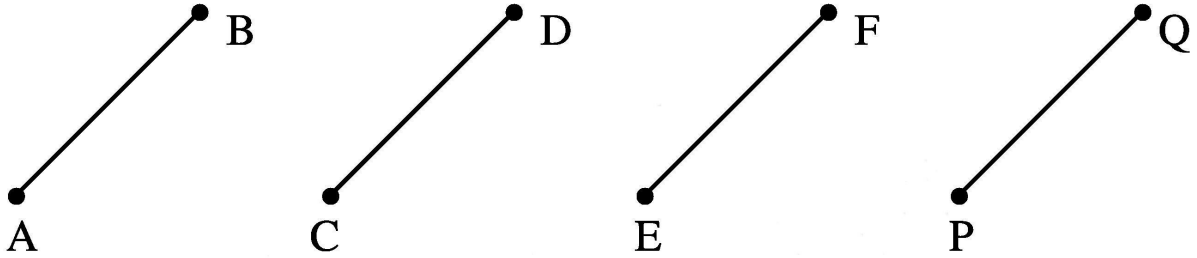

If AB = CD, CD = EF and EF = PQ, then which one of the following is not true

(a)AB = PQ (b)CD = PQ (c) AB = EF (d) AB ≠ CD

10. For every line l and for every point P (not on l), there does not exist a unique line through P.
(a) which is || to l (b)which is ⊥ to l (c) which is coincident with l (d) none of these

11. Euclid stated that all right angles are equal to each other in the form of
(a) a theorem (b) an axiom (c) a definition (d) a postulate

12. Lines are parallel if they do not intersect is stated in the form of
(a) a proof (b) an axiom (c) a definition (d) a postulate

13. Euclid stated that all right angles are equal to each other in the form of
(a) an axiom (b) a definition (c) a postulate (d) a proof

14. 'Lines are parallel if they do not intersect' is stated in the form of
(a) an axiom (b) a definition (c) a postulate (d) a proof

PRACTICE QUESTIONS
CLASS IX: CHAPTER - 5
INTRODUCTION TO EUCLID'S GEOMETRY

1. What was name of the famous book of Euclid? How many chapters it had?

2. It is known that x + y =10. Is it true to say that x + y + p = 10 + p ?

3. If AB = CD, can you say that AC = BD? Give reasons for your answer.

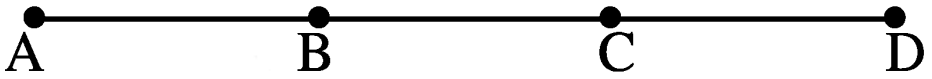

4. If ∠1 = ∠2, ∠3 = ∠4 and ∠2 = ∠4, what is the relation between ∠1 and ∠2. Give reasons for your answer.

5. If AB = 4 cm, CD = 8cm and PQ = 2 times AB. Are CD and Pq equal? Which axiom is used for proving this?

6.

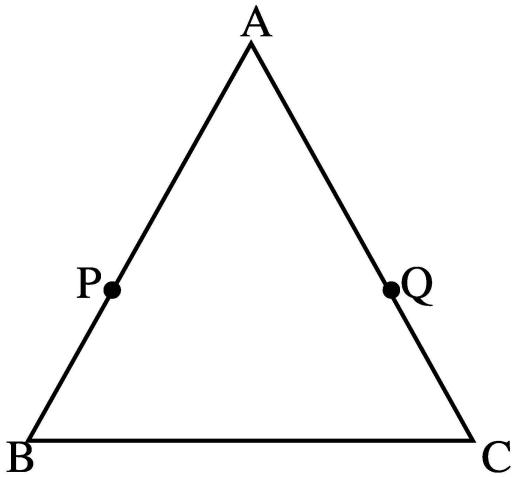

AB = AC and AP = AQ. Can you say that BP = CQ? Which axioms are you using for this?

7. l = 3 cm long and lengths of lines m and n are three-fourth the length of l. Are m and n equal?

8. How would you rewrite Euclid's fifth postulate so that it would be easier to understand?

9. Does Euclid's fifth postulate imply the existence of parallel lines? Explain.

10. Consider the following statement : There exists a pair of straight lines that are everywhere equidistant from one another. Is this statement a direct consequence of Euclid's fifth postulate? Explain.

11. If A, B and C are three points on a line, and B lies between A and C, then prove that AB + BC = AC.

12. Prove that an equilateral triangle can be constructed on any given line segment.

13. If a point C lies between two points A and B such that AC = BC, then prove that AC = $\frac{1}{2}$ AB.

Explain by drawing the figure.

14.

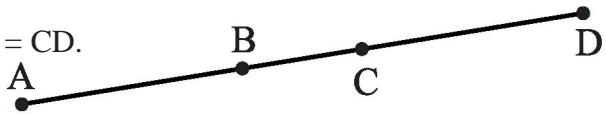

In adjoining figure, if AC = BD, then prove that AB = CD.

15. If a point C is called a mid-point of line segment AB. Prove that every line segment has one and only one mid-point.

16. Ram and Ravi have the same weight. If they each gain weight by 2 kg, how will their new weights be compared?

17. Solve the equation $a - 15 = 25$ and state which axiom do you use here.

18.

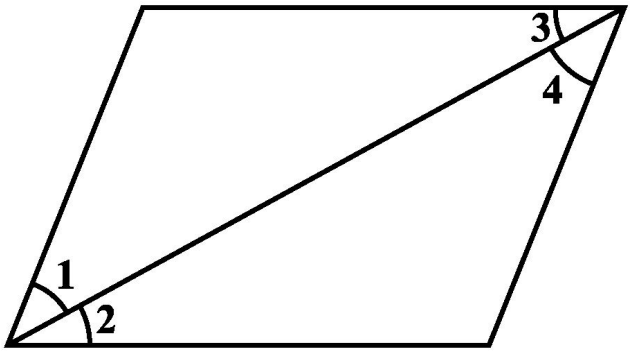

In the Fig., if $\angle 1 = \angle 3$, $\angle 2 = \angle 4$ and $\angle 3 = \angle 4$, write the relation between $\angle 1$ and $\angle 2$, using an Euclid's axiom.

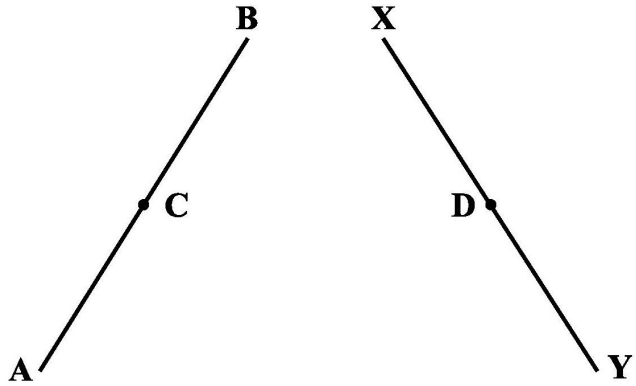

19. In the above right sided Figure, we have : AC = XD, C is the mid-point of AB and D is the mid-point of XY. Using an Euclid's axiom, show that AB = XY.

20. Solve using appropriate Euclid's axiom: "Two salesmen make equal sales during the month of August. In September, each salesman doubles his sale of the month of August. Compare their sales in September."

21. Solve using appropriate Euclid's axiom: It is known that $x + y = 10$ and that $x = z$. Show that $z + y = 10$?

22.

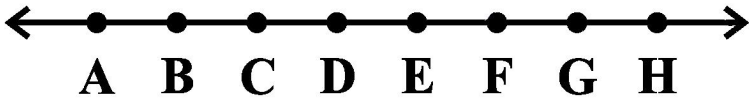

Solve using appropriate Euclid's axiom: Look at the below Figure. Show that length AH > sum of lengths of AB + BC + CD.

23.

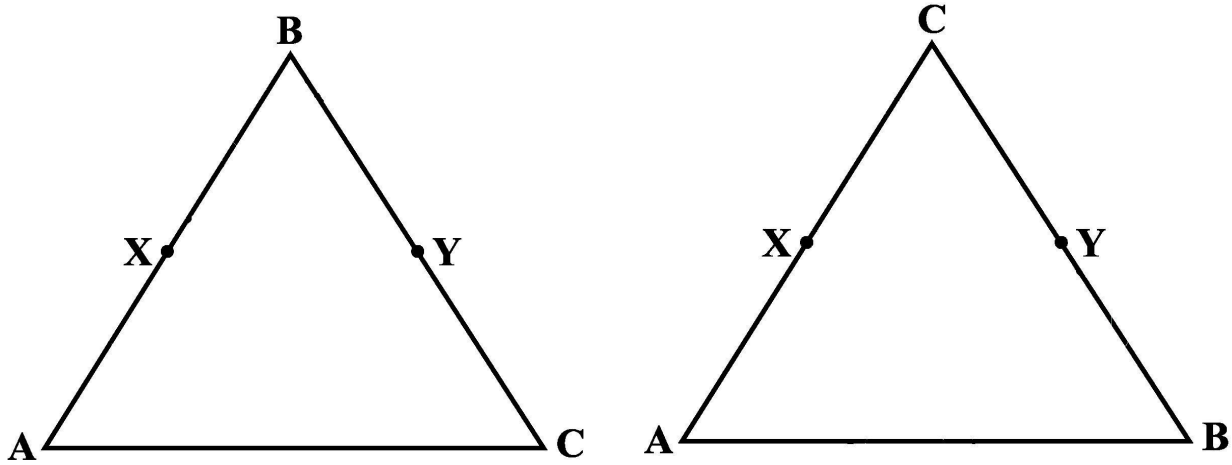

Solve using appropriate Euclid's axiom : In the below Figure, we have AB = BC, BX = BY. Show that AX = CY.

24. Solve using appropriate Euclid's axiom : In the above right sided Figure, we have X and Y are the mid-points of AC and BC and AX = CY. Show that AC = BC.

MCQ WORKSHEET-I
CLASS IX: CHAPTER - 6
LINES AND ANGLES

1. If a ray stands on a line then the sum of the adjacent angles so formed is
(a) 100^0 (b) 180^0 c) 90^0 (d) 360^0

2. The sum of all the angles around a point is
(a) 100^0 (b) 180^0 c) 90^0 (d) 360^0

3. The sum of all the angles formed on the same side of a line at a given point on the line is
(a) 100^0 (b) 180^0 c) 90^0 (d) 360^0

4. The angle which is four times its complement is
(a) 60^0 (b) 30^0 c) 45^0 (d) 72^0

5. The angle which is five times its supplement is
(a) 150^0 (b) 180^0 c) 90^0 (d) 360^0

6. The measure of an angle which is equal to its complement is
(a) 60^0 (b) 30^0 c) 45^0 (d) 15^0

7. The measure of an angle which is equal to its supplement is
(a) 100^0 (b) 75^0 c) 90^0 (d) 60^0

8. If two parallel lines are intersected by a transversal, then the bisectors of the two pairs of interior angles enclose
(a) a square (b) a rectangle c) a parallelogram (d) a trapezium

9. Two adjacent angles on a straight line are in the ratio 5 : 4. then the measure of each one of these angles are
(a) 100^0 and 80^0 (b) 75^0 and 105^0 c) 90^0 and 90^0 (d) 60^0 and 120^0

10.

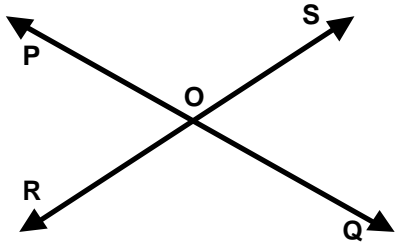

Two lines PQ and RS intersect at O. If $\angle POR = 50^0$, then value of $\angle ROQ$ is
(a) 120^0 (b) 130^0 c) 90^0 (d) 150^0

11.

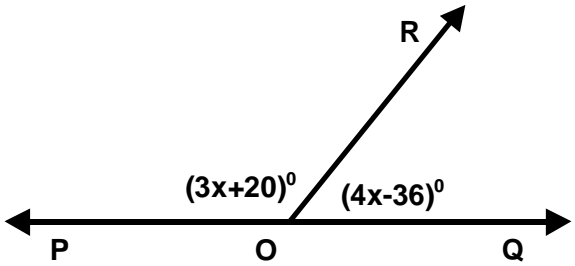

In the adjoining figure the value of x is
(a) 25^0 (b) 28^0 c) 30^0 (d) 60^0

12. If two straight lines intersect each other in such a way that one of the angles so formed measure 90^0, then each of the remaining angles measures is
(a) 50^0 (b) 75^0 c) 90^0 (d) 60^0

MCQ WORKSHEET-II
CLASS IX: CHAPTER - 6
LINES AND ANGLES

1.

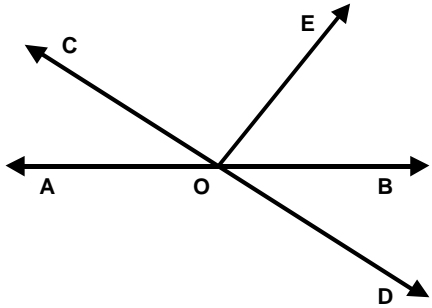

In fig. AB and CD intersect each other at O. If $\angle AOC + \angle BOE = 70^0$ and $\angle BOD = 40^0$ then the value of $\angle BOE$ is

(a) 30^0 (b) 110^0 c) 120^0 (d) 150^0

2.

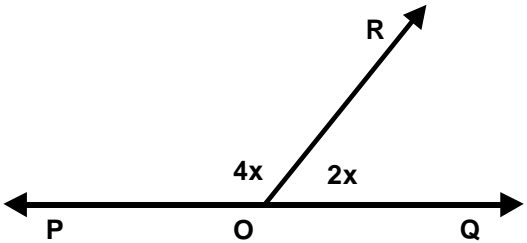

In fig. POQ is a line, $\angle POR = 4x$ and $\angle QOR = 2x$ then the value of x is

(a) 50^0 (b) 20^0 c) 30^0 (d) 90^0

3.

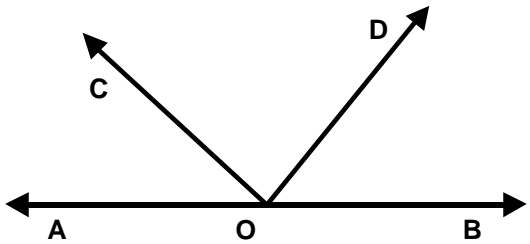

In the given fig. $\angle AOC + \angle BOD = 75^0$, then the value of $\angle COD$ is

(a) 130^0 (b) 105 c) 120^0 (d) 75^0

4.

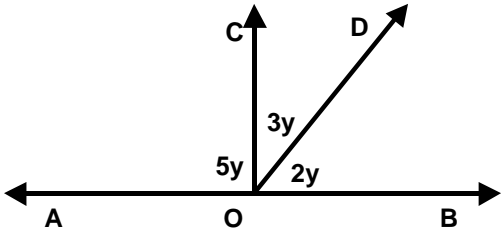

In the fig. the value of y is:

(a) 60^0 (b) 18^0 c) 30^0 (d) 90^0

5.

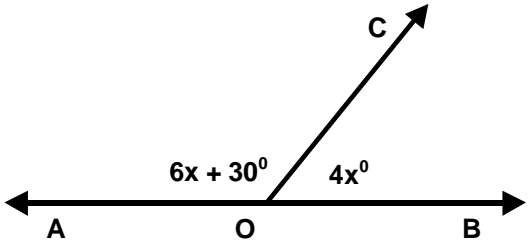

In fig., the value of x is:

(a) 60^0 (b) 15^0 c) 30^0 (d) 45^0

6.

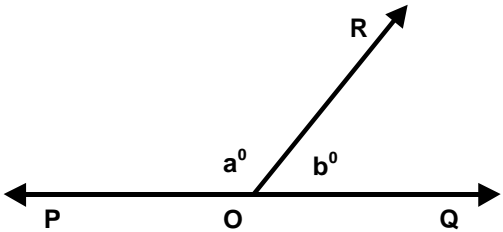

In fig. $\angle POR$ and $\angle QOR$ form a linear pair if $a - b = 80^0$ then values of a and b respectively are:

(a) 130^0 and 50^0 (b) 50^0 and 130^0 c) 60^0 and 120^0 (d) 40^0 and 140^0

7. For two parallel lines sum of interior angles on the same side of a transversal line is
(a) 100^0 (b) 180^0 c) 90^0 (d) 360^0

8.

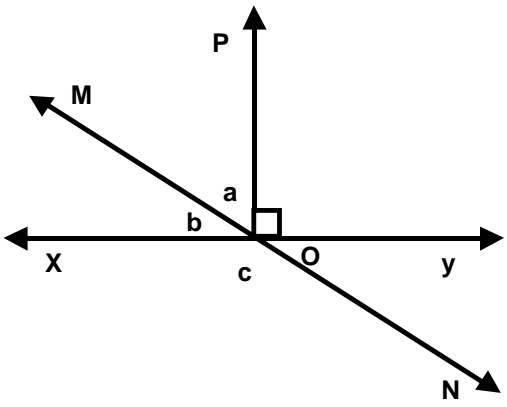

In fig., lines XY and MN intersect each other at point O. If $\angle POY = 90^0$ and a : b = 2 : 3 then the value of $\angle C$ is

(a) 140^0 (b) 120^0 c) 80^0 (d) 95^0

9.

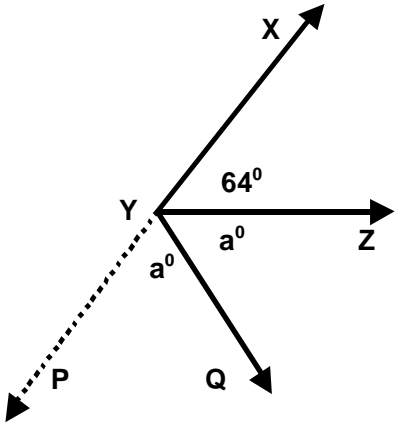

In fig. $\angle XYZ = 640$ and XY is produced to point P. If ray YQ bisect $\angle ZYP$ then the value of $\angle XYQ$ is

(a) 122^0 (b) 126^0 c) 302^0 (d) 258^0

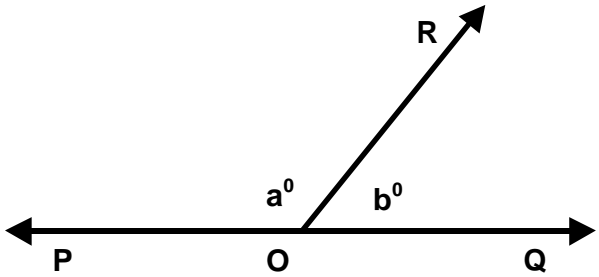

10. In fig., b is more than one-third of a right angle than a. The values of a and b are:

(a) 95^0 and 85^0 (b) 105^0 and 75^0 c) 60^0 and 120^0 (d) 65^0 and 115^0

11.

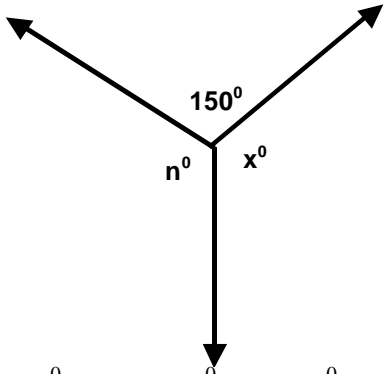

In fig., $n - x = 3^0$ then values of x and n are:

(a) 126^0 and 129^0 (b) 125^0 and 128^0 c) 150^0 and 153^0 (d) none of these

12.

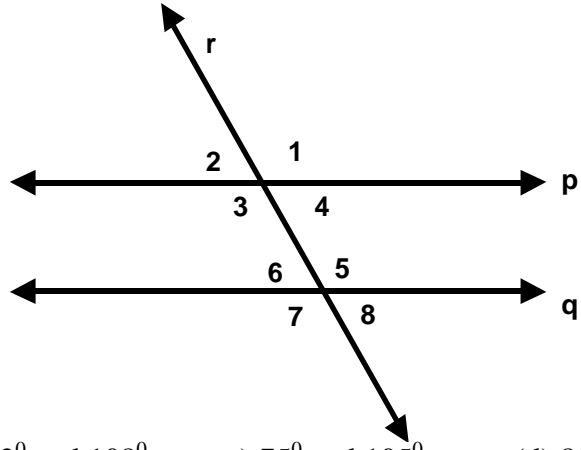

In fig., q || r and p is transversal. If $\angle 1$ and $\angle 2$, 3 : 2 then the values of $\angle 3$ and $\angle 4$ are:

(a) 108^0 and 72^0 (b) 72^0 and 108^0 c) 75^0 and 105^0 (d) 85^0 and 95^0

MCQ WORKSHEET-III
CLASS IX: CHAPTER - 6
LINES AND ANGLES

1.

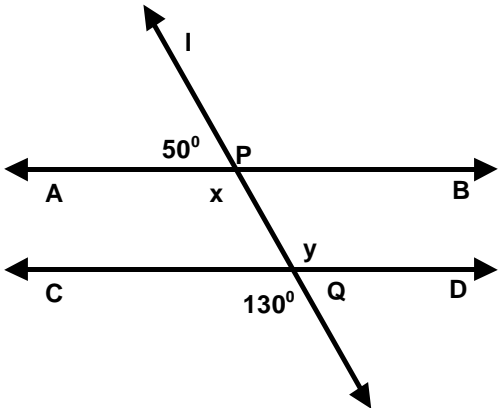

In fig. the values of x and y are equal to:

(a) 130^0 (b) 150^0 c) 160^0 (d) 135^0

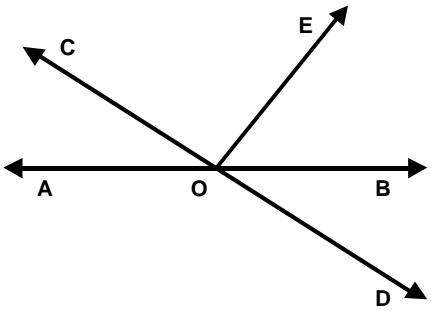

2. In fig. AB and CD intersect each other at O. If $\angle AOC + \angle BOE = 70^0$ and $\angle BOD = 40^0$ then the value of $\angle COE$ is
(a) 250^0 (b) 70^0 c) 30^0 (d) 50^0

3.

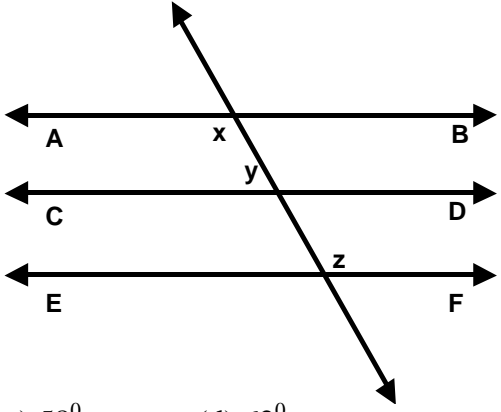

In fig, if AB || CD, CD || EF and y : z = 3 : 7 then value of x is:

(a) 126^0 (b) 120^0 c) 58^0 (d) 62^0

4.

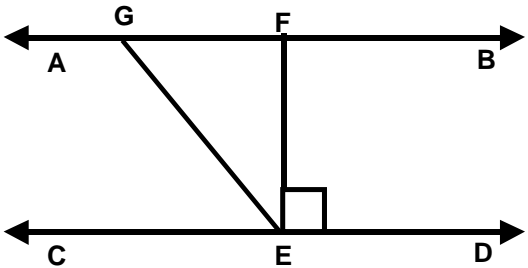

In fig, if AB || CD, EF ⊥ CD and $\angle GED = 126^0$ then the value of $\angle AGE$ is

(a) 126^0 (b) 120^0 c) 128^0 (d) 54^0

5.

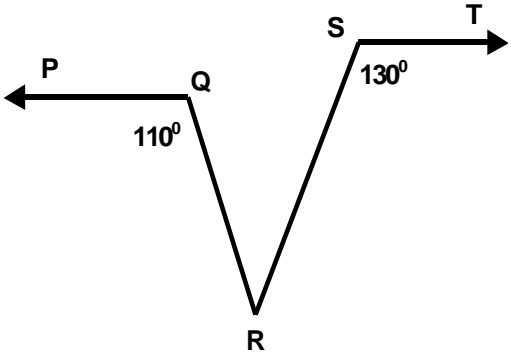

In fig, if PQ || ST, $\angle PQR = 110^0$ and $\angle RST = 130^0$ then the value of $\angle QRS$ is
(a) 60^0 (b) 120^0 c) 80^0 (d) 90^0

6.

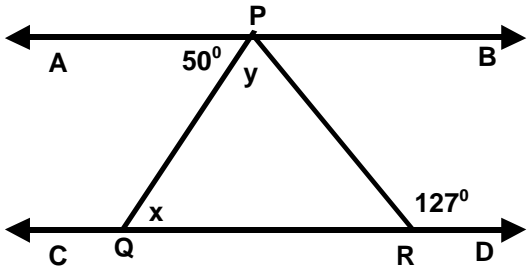

In fig., AB || CD, $\angle APQ = 50^0$, $\angle PRD = 127^0$, then the value of x and y respectively are
(a) 50^0 and 77^0 (b) 40^0 and 85^0 c) 60^0 and 90^0 (d) 85^0 and 75^0

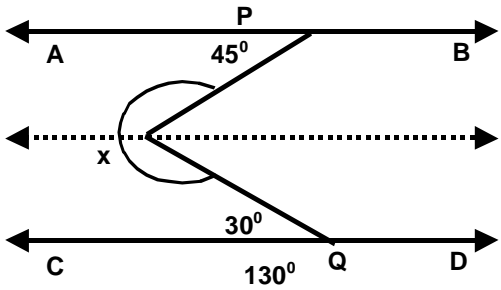

7. In fig, AB || CD, the value of x is:
(a) 185^0 (b) 280^0 c) 285^0 (d) 195^0

8.

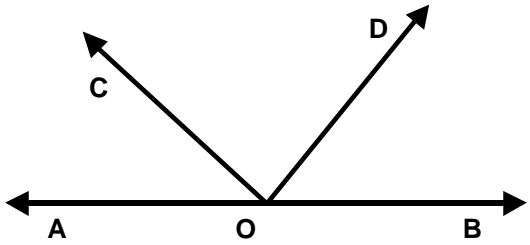

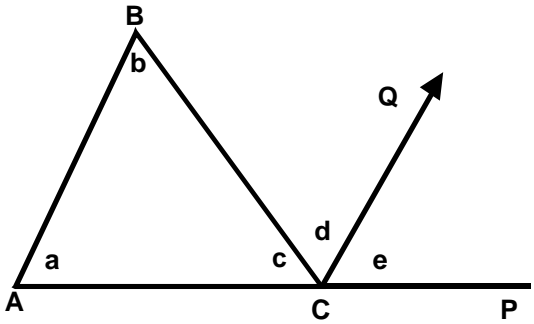

In fig, if $\angle AOC$, $\angle COD$ are equal and $\angle BOD$ is a right angle, then the values of $\angle AOC$ and $\angle COD$ are:
(a) 60^0 (b) 30^0 c) 45^0 (d) 90^0

9. In fig, the sum of $\angle a$ and $\angle b$ is:
(a) $\angle c + \angle d$ (b) $\angle d + \angle e$
(c) $\angle b + \angle c$ (d) $\angle a + \angle c$

10. In triangle interior opposite angle is always less than:
(a) any angle of the triangle (b) opposite angle
(c) right angle (d) exterior angle

11. In a triangle sum of two interior opposite angles is always equal to:
(a) third angle (b) opposite angle
(c) right angle (d) none of these

12. In a triangle exterior angle is always greater than:
(a) third angle (b) interior opposite angles
(c) right angle (d) none of these

MCQ WORKSHEET-IV
CLASS IX: CHAPTER - 6
LINES AND ANGLES

1. What is the common between the three angles of a triangle and a linear pair
(a) angles are equal (b) in both cases sum of angle is 180^0.
(c) In triangle there are three angles and in linear pair there are two angles (d) none of these.

2.

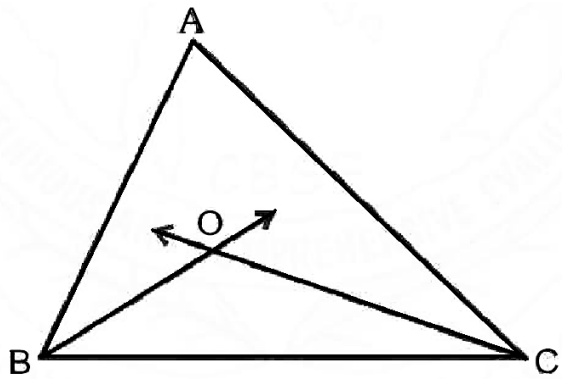

In the given below left figure, the bisectors of ∠ABC and ∠BCA, intersect each other at point O. If ∠BOC = 100^0, the ∠A is
(a) 30^0 (b) 20^0 c) 40^0 (d) 50^0

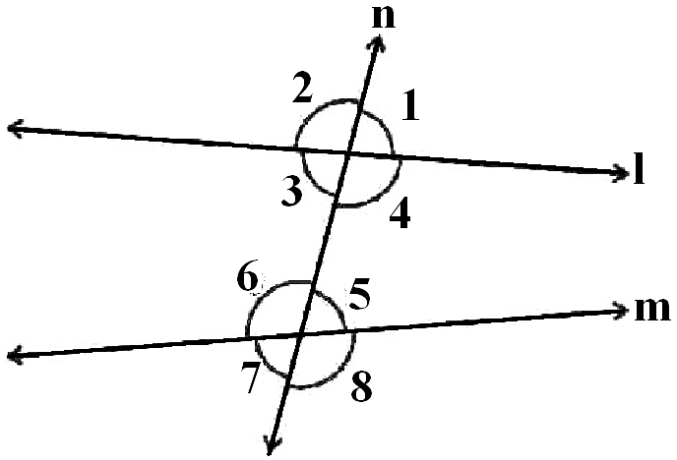

3. In the given above right sided figure, ∠2 and ∠8 are known as
(a) exterior angles (b) exterior angles on the same side of transversal.
(c) alternate angles (d) alternate exterior angles.

4.

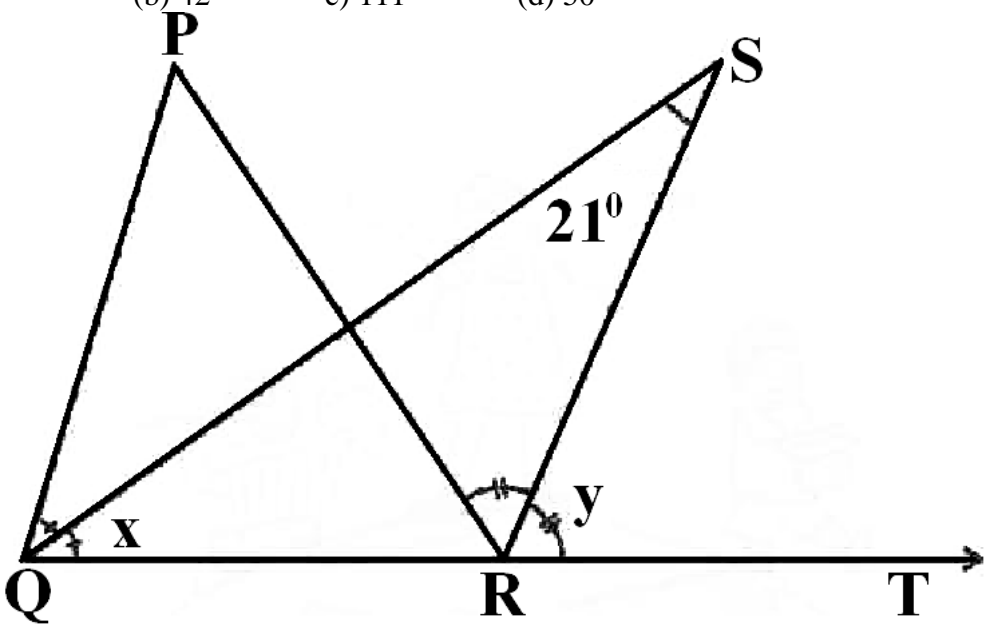

In the given figure, measure of ∠QPR is
(a) 10.5^0 (b) 42^0 c) 111^0 (d) 50^0

5. An angle is 200 more than three times the given angle. If the two angles are supplementary the angles are
(a) 20^0 and 160^0 (b) 40^0 and 140^0 c) 60^0 and 120^0 (d) 70^0 and 110^0

6.

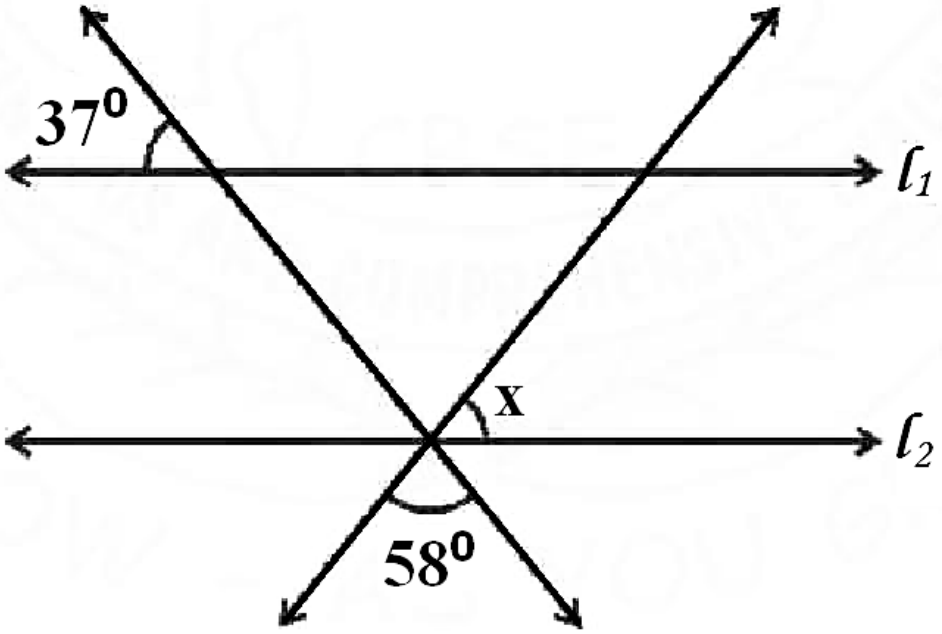

In figure, if $l_1 \parallel l_2$, what is the value of x
(a) 90^0 (b) 85^0 c) 75^0 (d) 70^0

7. If a wheel has six spokes equally spaced, then the measure of the angle between two adjacent spokes is
(a) 90^0 (b) 30^0 c) 60^0 (d) 180^0

8.

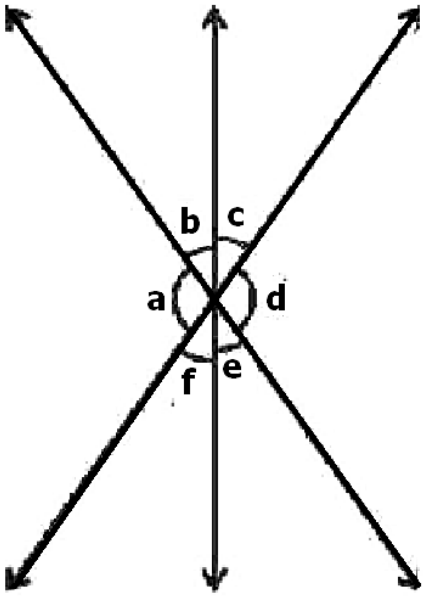

In figure, which of the following statements must be true?
(i) a + b = d + c (ii) a + c + e = 180^0 (iii) b + f = c + e
(a) (i) only (b) (ii) only c) (iii) only (d) (ii) and (iii) both

9. The angle which is two times its complement is
(a) 60^0 (b) 30^0 c) 45^0 (d) 72^0

10. The angle which is two times its supplement is
(a) 150^0 (b) 60^0 c) 90^0 (d) 120^0

PRACTICE QUESTIONS

CLASS IX: CHAPTER - 6

LINES AND ANGLES

1.

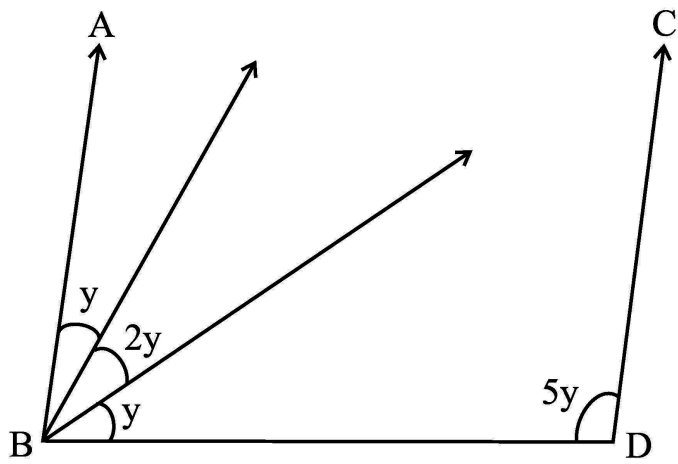

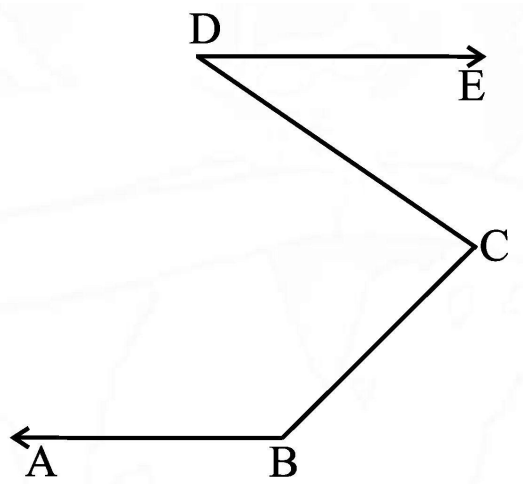

In the figure, if AB || CD, then what is the value of y.

2. In the given above right sided figure, BA || DE. Prove that $\angle ABC + \angle BCD = 180^0 + \angle CDE$

3.

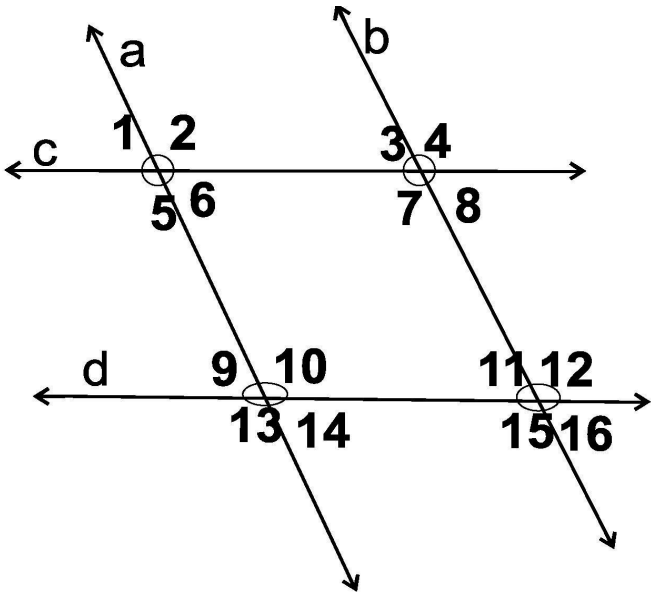

In the given figure a || b and c || d.

(i) Name all the angles equal to $\angle 5$. Justify the your answer

(ii) Name all angles supplementary to $\angle 8$. Justify the your answer

(iii) If $\angle 4 = 110^0$, then find all other angles. What all properties of parallel lines you have used here?

4.

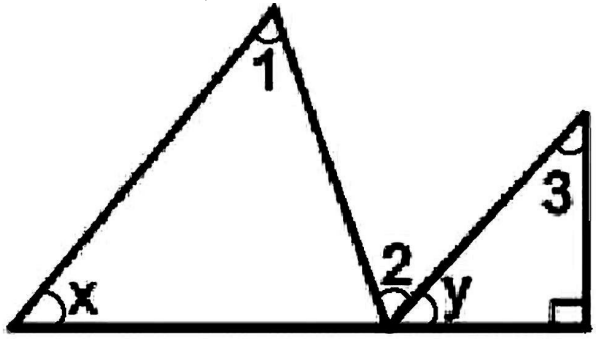

If $m\angle 1=53^0$, $m\angle 2 = 65^0$ and $m\angle 3 = 43^0$, find the measures of $\angle x$ and $\angle y$. Justify your answer.

5.

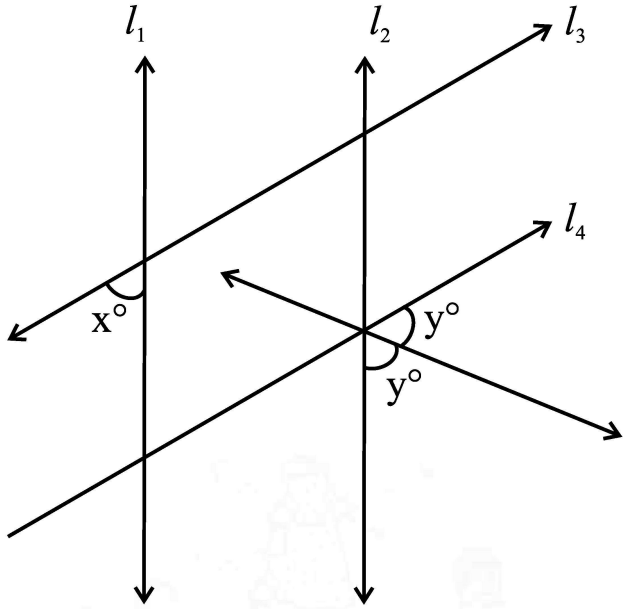

In figure, if $l_1 \parallel l_2$ and $l_3 \parallel l_4$. What is y in terms of x?

6.

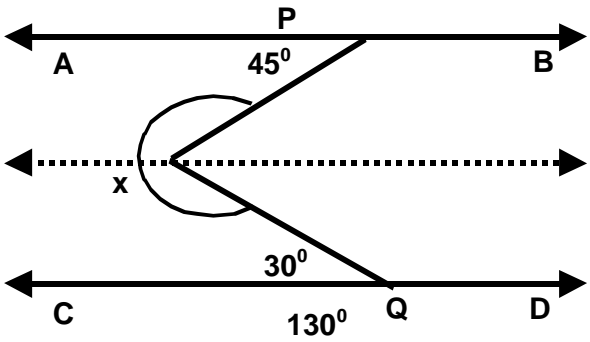

In fig, find the value of x

7.

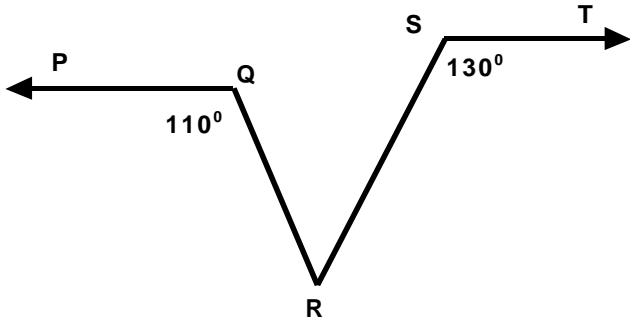

In fig, if PQ || ST, $\angle PQR = 110^0$ and $\angle RST = 130^0$ then find the value of $\angle QRS$.

8. An angle is greater than 45º. Is its complementary angle greater than 45º or equal to 45º or less than 45º?

9. Prove that "The sum of all interior angles of a triangle is 180^0".

10. One of the angles of a triangle is 80º and the other two angles are equal. Find the measure of each of the equal angles.

11. The three angles of a triangle are in the ratio 1:2:1. Find all the angles of the triangle.

12.

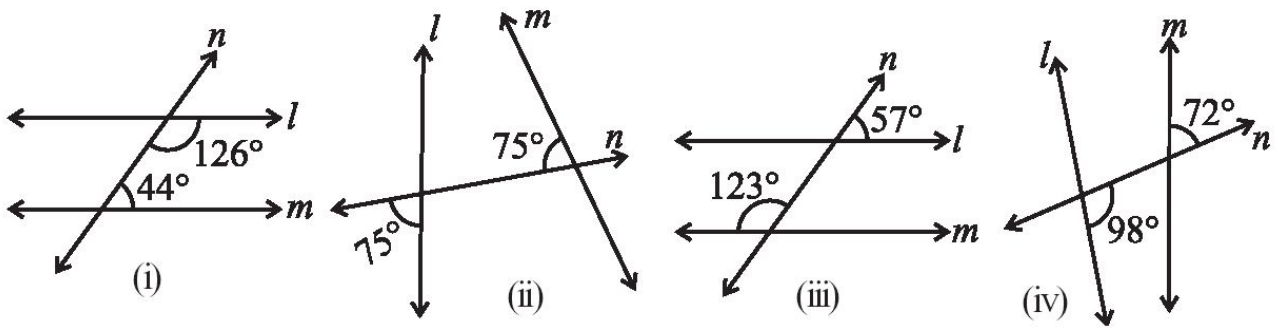

In the given figures below, decide whether l is parallel to m.

13.

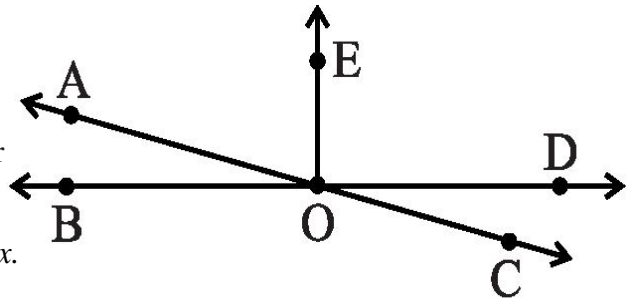

In the adjoining figure, name the following pairs of angles.

(i) Obtuse vertically opposite angles
(ii) Adjacent complementary angles
(iii) Equal supplementary angles
(iv) Unequal supplementary angles
(v) Adjacent angles that do not form a linear pair

14.

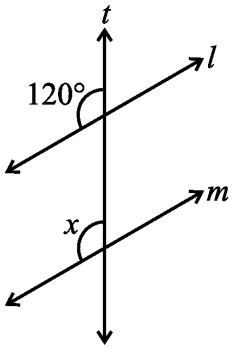

Lines $l \parallel m$; t is a transversal Find the value of $\angle x$.

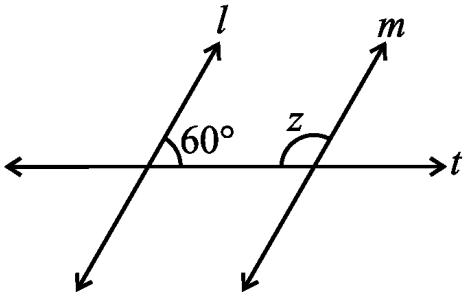

15. Lines $l \parallel m$; t is a transversal in the above right sided figure. Find the value of $\angle z$

16.

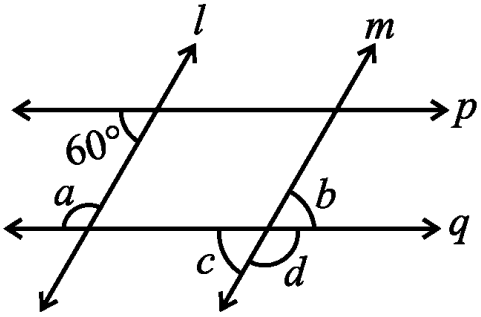

Lines $l \parallel m$, $p \parallel q$; Find a, b, c, d

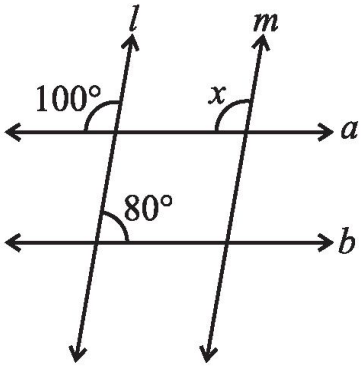

17. Find the value of x in the above right sided figure if $l \parallel m$.

18.

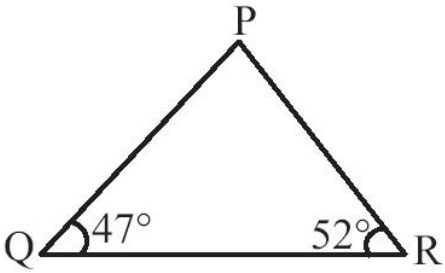

In the given figure, find m∠P.

19.

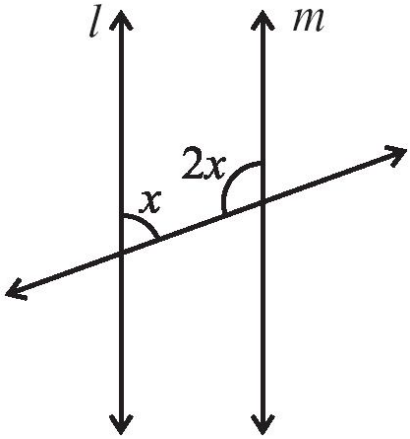

Find the value of x in below figure if $l \parallel m$.

20.

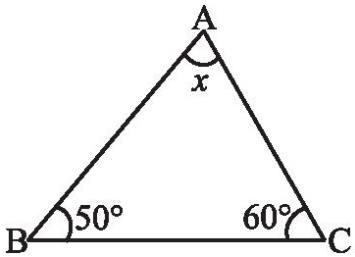

Find the value of the unknown x in the below figure.

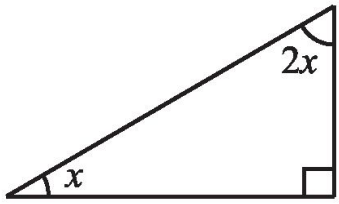

21. Find the value of the unknown x in the above right sided figure.

22.

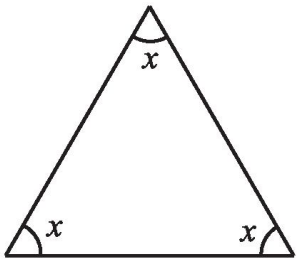

Find the value of the unknown x in the below figure.

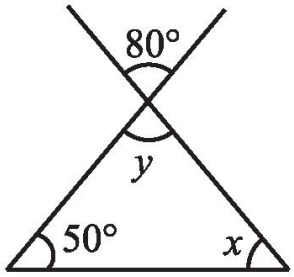

23. Find the value of x and y in the above right sided figure.

24.

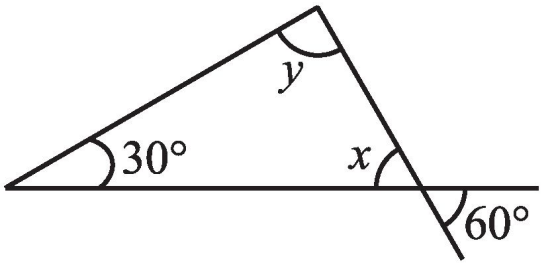

Find the value of x and y in the below figure.

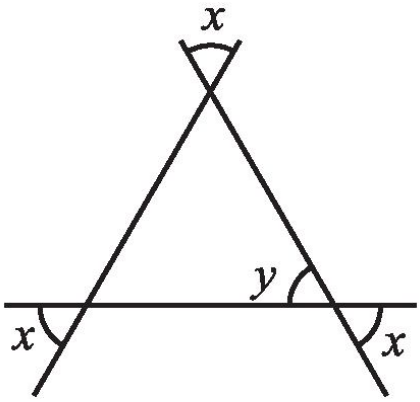

25. Find the value of x and y in the above right sided figure.

26.

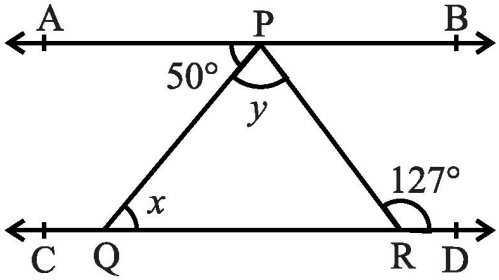

In the below figure, if AB || CD, ∠APQ = 50° and ∠PRD = 127°, find x and y.

27.

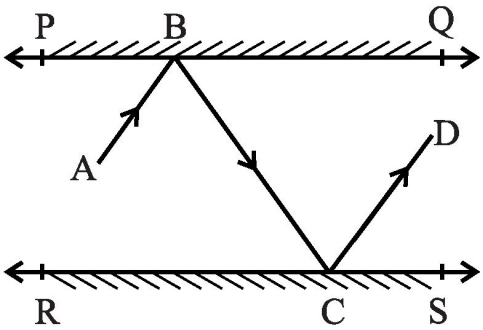

In the adjoining figure, PQ and RS are two mirrors placed parallel to each other. An incident ray AB strikes the mirror PQ at B, the reflected ray moves along the path BC and strikes the mirror RS at C and again reflects back along CD. Prove that AB || CD.

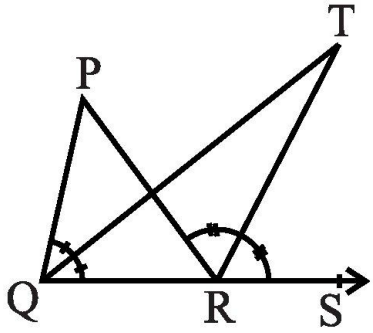

28. In the above right sided figure, the side QR of . PQR is produced to a point S. If the bisectors of ∠PQR and ∠PRS meet at point T, then prove that ∠QTR = $\frac{1}{2}$∠QPR.

29.

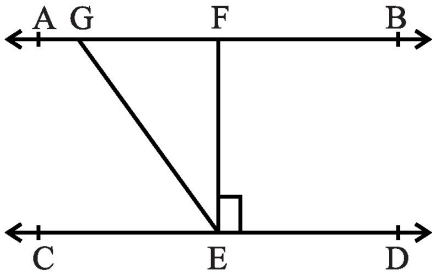

In below figure, if AB || CD, EF ⊥ CD and ∠GED = 126°, find ∠AGE, ∠GEF and ∠FGE.

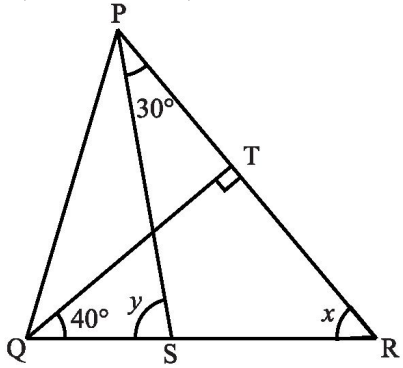

30. In the above right sided figure, if QT ⊥ PR, ∠TQR = 40° and ∠SPR = 30°, find x and y.

31.

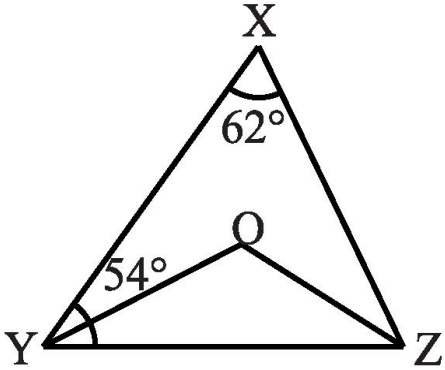

In below figure, ∠X = 62°, ∠XYZ = 54°. If YO and ZO are the bisectors of ∠XYZ and ∠XZY respectively of triangle XYZ, find ∠OZY and ∠YOZ.

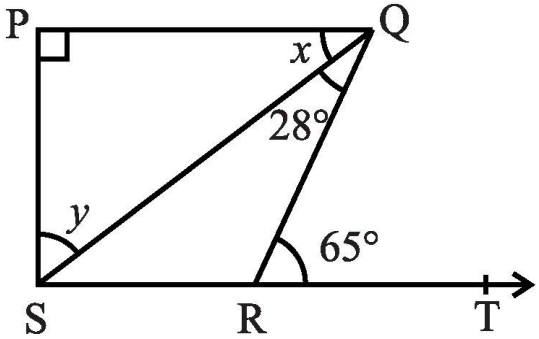

32. In the above right sided figure, if PQ ⊥ PS, PQ || SR, ∠ SQR = 28° and ∠QRT = 65°, then find the values of x and y.

33. An exterior angle of a triangle is 105° and its two interior opposite angles are equal. Find the angles

34.

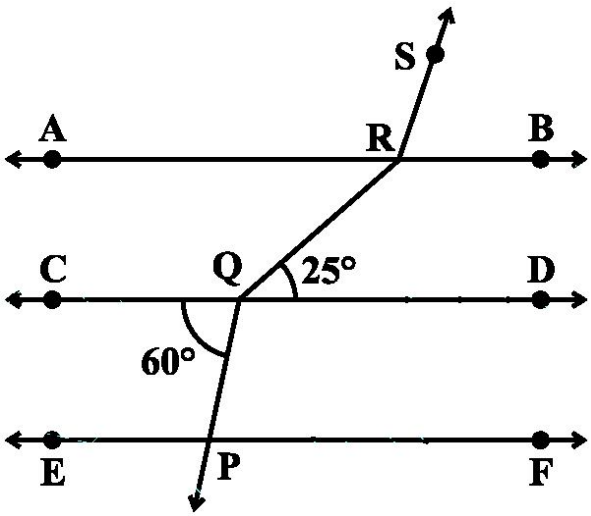

In the below Figure, if AB || CD || EF, PQ || RS, ∠RQD = 25° and ∠CQP = 60°, then find ∠QRS and ∠RQP

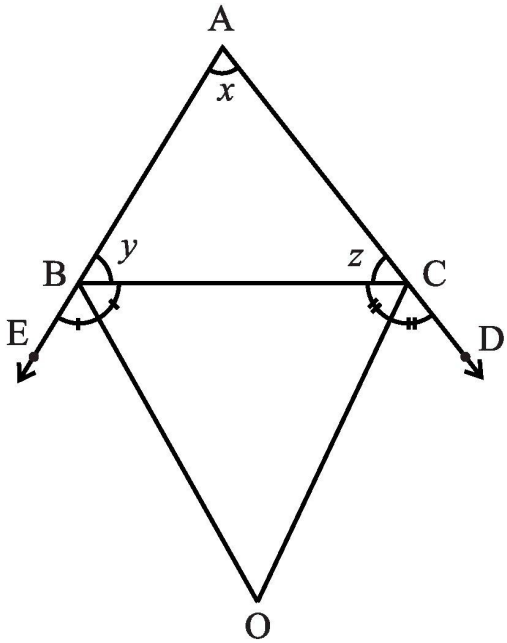

35. In the above right sided figure, the sides AB and AC of a triangle ABC are produced to points E and D respectively. If bisectors BO and CO of ∠CBE and ∠BCD respectively meet at point O, then prove that $\angle BOC = 90^0 - \frac{1}{2}\angle BAC$.

36.

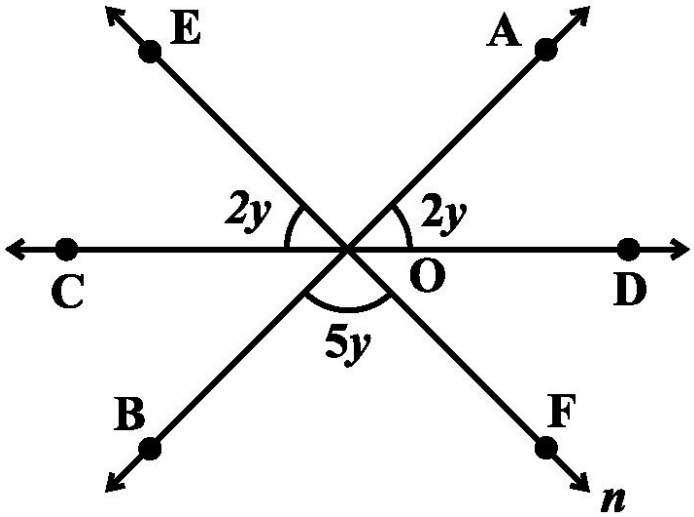

In the below Figure, AB, CD and EF are three lines concurrent at O. Find the value of *y*.

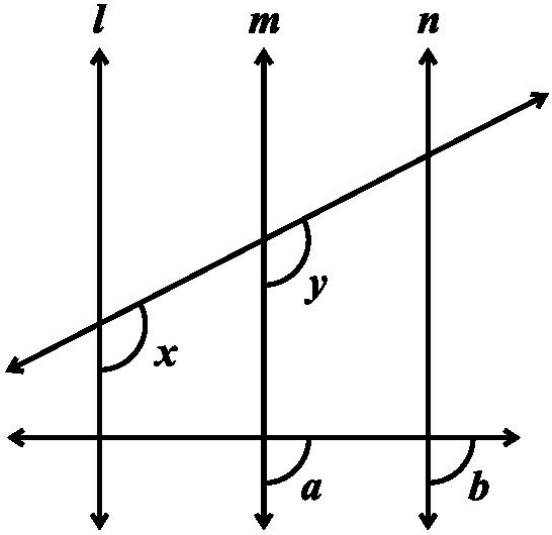

37. In the above right sided Figure, $x = y$ and $a = b$. Prove that $l \parallel n$.

38.

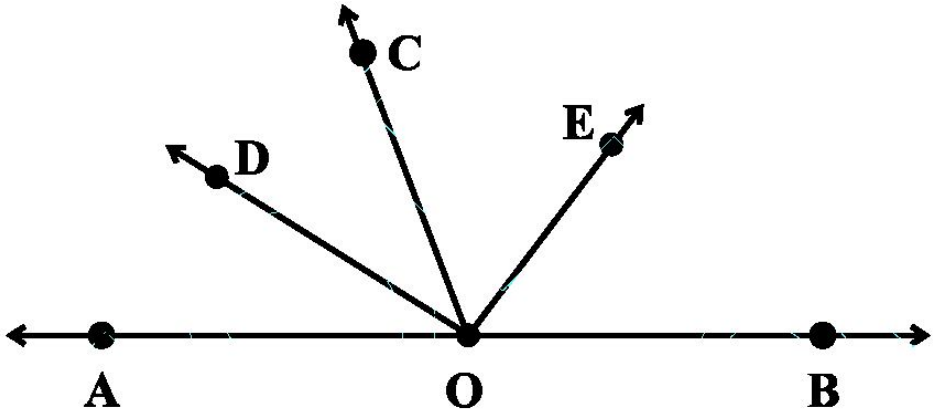

In the below Figure, OD is the bisector of $\angle AOC$, OE is the bisector of $\angle BOC$ and OD $\perp$ OE. Show that the points A, O and B are collinear.

39.

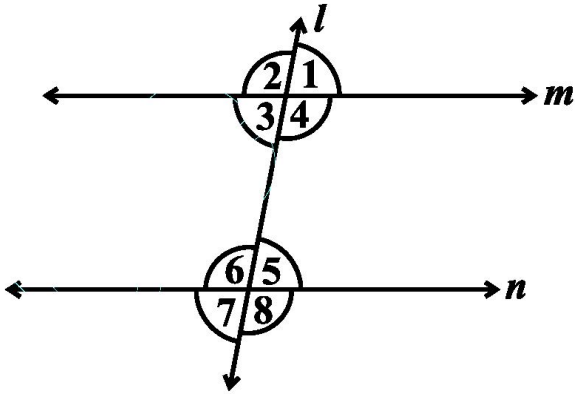

In the below Figure, $\angle 1 = 60°$ and $\angle 6 = 120°$. Show that the lines *m* and *n* are parallel.

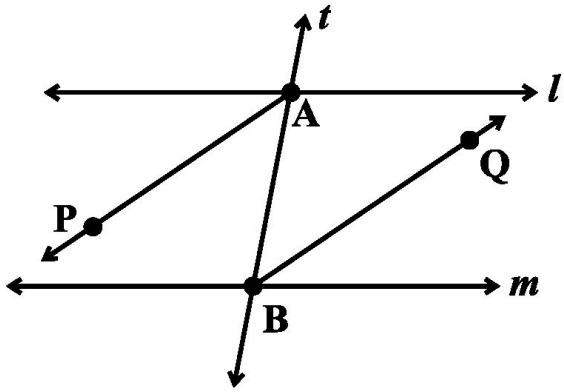

40. AP and BQ are the bisectors of the two alternate interior angles formed by the intersection of a transversal *t* with parallel lines *l* and *m* (see above right sided Figure). Show that AP || BQ.

41. If in the above right sided Figure for Q40, bisectors AP and BQ of the alternate interior angles are parallel, then show that *l* || *m*.

42.

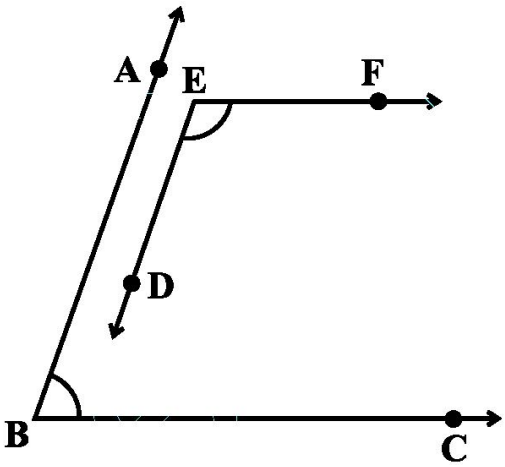

In the below Figure, BA || ED and BC || EF. Show that $\angle ABC = \angle DEF$

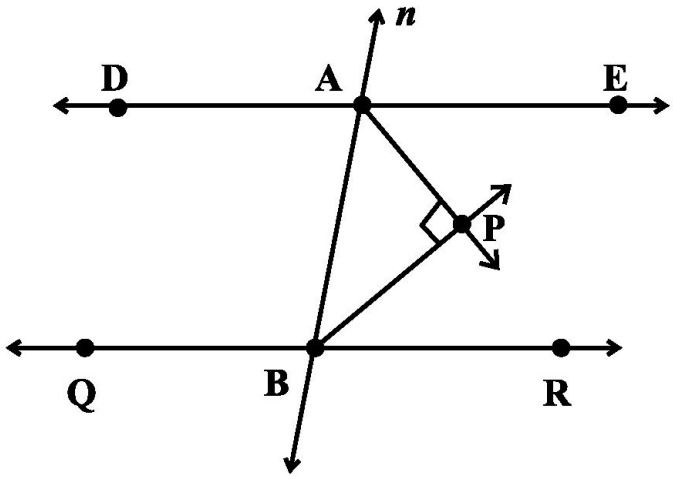

43. In the above right sided Figure, DE || QR and AP and BP are bisectors of $\angle EAB$ and $\angle RBA$, respectively. Find $\angle APB$.

44. The angles of a triangle are in the ratio 2 : 3 : 4. Find the angles of the triangle.

45. A triangle ABC is right angled at A. L is a point on BC such that AL ⊥ BC. Prove that ∠BAL = ∠ACB.

46. Two lines are respectively perpendicular to two parallel lines. Show that they are parallel to each other.

47.

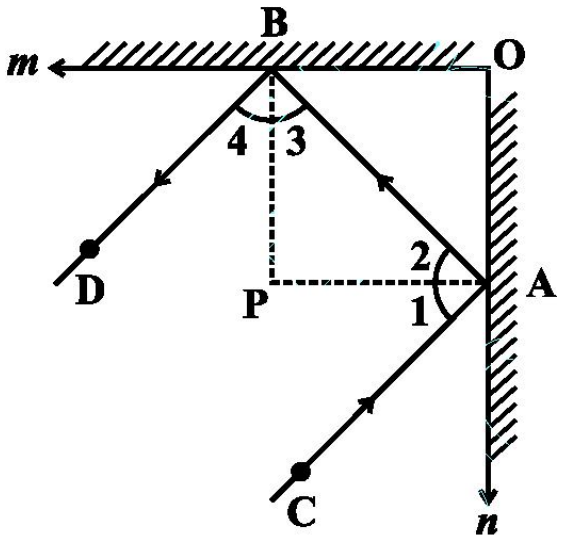

In the below Figure, *m* and *n* are two plane mirrors perpendicular to each other. Show that incident ray CA is parallel to reflected ray BD.

48.

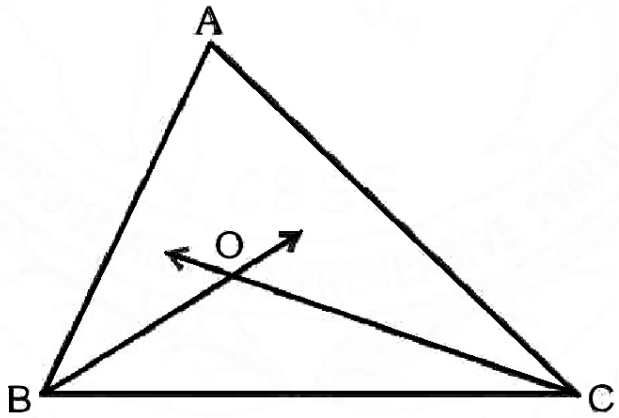

Bisectors of angles B and C of a triangle ABC intersect each other at the point O(see above right sided figure). Prove that $\angle BOC = 90° + \frac{1}{2}\angle A$.

49. Bisectors of interior ∠B and exterior ∠ACD of a ΔABC intersect at the point T. Prove that $\angle BTC = \frac{1}{2}\angle BAC$.

50. A transversal intersects two parallel lines. Prove that the bisectors of any pair of corresponding angles so formed are parallel.

51. Prove that through a given point, we can draw only one perpendicular to a given line.

52. Prove that two lines that are respectively perpendicular to two intersecting lines intersect each other.

53. Prove that a triangle must have at least two acute angles.

54.

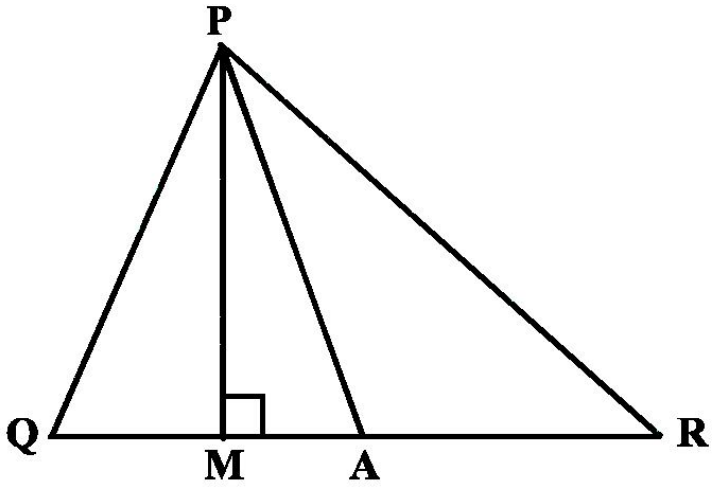

In the below Figure, $\angle Q > \angle R$, PA is the bisector of $\angle QPR$ and $PM \perp QR$. Prove that $\angle APM = \frac{1}{2}(\angle Q - \angle R)$.

55. If one of the angles of a triangle is 130°, then find the angle between the bisectors of the other two angles .

56. The angles of a triangle are in the ratio 5 : 3 : 7. Find the largest angle of the triangle.

57. Two adjacent angles are equal. Is it necessary that each of these angles will be a right angle? Justify your answer.

58. If one of the angles formed by two intersecting lines is a right angle, what can you say about the other three angles? Give reason for your answer.

59. Two lines *l* and *m* are perpendicular to the same line *n*. Are *l* and *m* perpendicular to each other? Give reason for your answer.

60. Angles of a triangle are in the ratio 2 : 4 : 3. find the smallest angle of the triangle.

MCQ WORKSHEET-I
CLASS IX: CHAPTER - 7
TRIANGLES

1. Line segment joining the mid point of any side with the opposite vertex is
(a) altitude (b) median c) perpendicular bisector (d) angle bisector

2. The length of perpendicular drawn from the opposite vertex to any side is
(a) altitude (b) median c) perpendicular bisector (d) angle bisector

3. The point of intersection of all the altitudes of a triangle is
(a) orthocentre (b) incentre c) circumcentre (d) centroid

4. The point of intersection of the perpendicular bisector of all sides of a triangle is
(a) orthocentre (b) incentre c) circumcentre (d) centroid

5. In a triangle, the angle opposite to the longest side is:
(a) greater than 60^0 (b) measure of 50^0
(c) greater than 90^0 (d) none of these

6. The point of intersection of all the medians of a triangle is
(a) orthocentre (b) incentre c) circumcentre (d) centroid

7. In a triangle ABC, if $2\angle A = 3\angle B = 6\angle C$, then the measure of $\angle A$ is
(a) 30^0 (b) 75^0 c) 90^0 (d) 60^0

8. In a triangle ABC, if $2\angle A = 3\angle B = 6\angle C$, then the measure of $\angle B$ is
(a) 30^0 (b) 75^0 c) 90^0 (d) 60^0

9. In a triangle ABC, if $2\angle A = 3\angle B = 6\angle C$, then the measure of $\angle C$ is
(a) 30^0 (b) 75^0 c) 90^0 (d) 60^0

10. In a triangle ABC, if $\angle A - \angle B = 33^0$ and $\angle B - \angle C = 18^0$, then the measure of $\angle A$ is
(a) 88^0 (b) 55^0 c) 37^0 (d) 60^0

11. In a triangle ABC, if $\angle A - \angle B = 33^0$ and $\angle B - \angle C = 18^0$, then the measure of $\angle B$ is
(a) 88^0 (b) 55^0 c) 37^0 (d) 60^0

12. In a triangle ABC, if $\angle A - \angle B = 33^0$ and $\angle B - \angle C = 18^0$, then the measure of $\angle C$ is
(a) 88^0 (b) 55^0 c) 37^0 (d) 60^0

13. In a triangle ABC, if $\angle A + \angle B = 65^0$ and $\angle B + \angle C = 140^0$, then the measure of $\angle A$ is
(a) 40^0 (b) 25^0 c) 115^0 (d) 60^0

14. In a triangle ABC, if $\angle A + \angle B = 65^0$ and $\angle B + \angle C = 140^0$, then the measure of $\angle B$ is
(a) 40^0 (b) 25^0 c) 115^0 (d) 60^0

15. In a triangle ABC, if $\angle A + \angle B = 65^0$ and $\angle B + \angle C = 140^0$, then the measure of $\angle C$ is
(a) 40^0 (b) 25^0 c) 115^0 (d) 60^0

MCQ WORKSHEET-II
CLASS IX: CHAPTER - 7
TRIANGLES

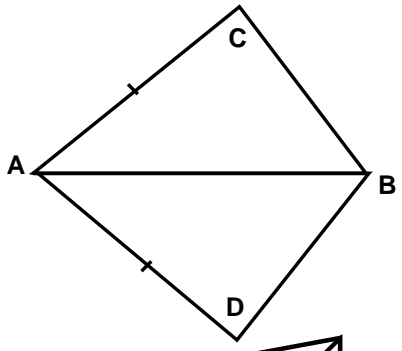

1. In quadrilateral ABCD, AC = AD and AB bisect $\angle A$ and $\Delta ABC \cong \Delta ABD$. The relation between BC and BD is

(a) BC > BD (b) BC < BD
(c) BC = BD (d) BC = (1/2)BD

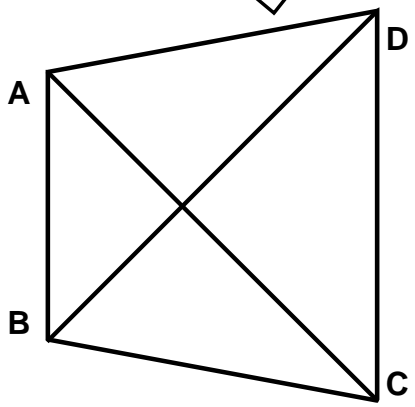

2. In quadrilateral ABCD, AD = BC and $\angle DAB = \angle CBA$. If $\Delta ABD \cong \Delta BAC$. The relation between $\angle ABD$ and $\angle BAC$ is

(a) $\angle ABD > \angle BAC$ (b) $\angle ABD < \angle BAC$
(c) $\angle ABD = \angle BAC$ (d) $\angle ABD = (1/2)\angle BAC$

3. ΔABC is right triangle in which $\angle A = 90^0$ and AB = AC. The values of $\angle B$ and $\angle D$ will be
(a) $\angle B = \angle C = 60^0$ (b) $\angle B = \angle C = 30^0$
(c) $\angle B = \angle C = 45^0$ (d) $\angle B = \angle C = 50^0$

5. The measure of each angle of an equilateral triangle is:
(a) 60^0 (b) 30^0 c) 45^0 (d) 40^0

6.

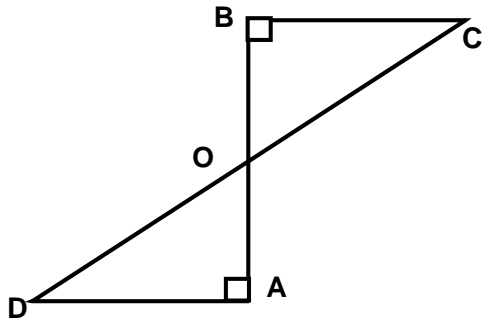

If the vertical angle of a isosceles triangle is 400 then measure of other two angles will be
(a) 60^0, 60^0 (b) 70^0 , 70^0
(c) 50^0, 50^0 (d) 75^0, 75^0

7. If $\angle A$, $\angle B$ and $\angle C$ of ΔABC are equal then triangle is:
(a) Equilateral (b) Isosceles
(c) Scalene (d) none of these.

8. AC and BD are equal perpendicular to line segment AB. If $\Delta BOC \cong \Delta AOD$, then the relation between OC and OD is
(a) OD > OC (b) OD < OC
(c) OD = OC (d) OD = (1/2)OC

9. If M is the midpoint of hypotenuse Ac of right triangle ABC then BM = $\frac{1}{2}$ ____

(a) AC (b) BC (c) AB (d) none of these

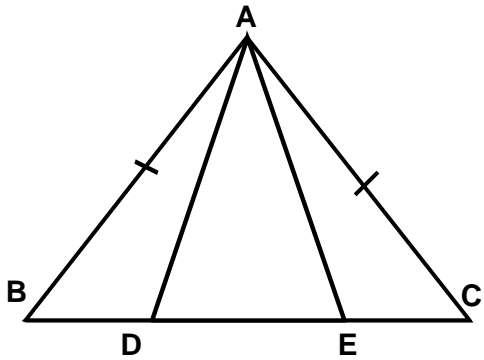

10. In fig. AB = AC and BF = CD. If $\Delta ACD \cong \Delta ABE$ then AD =

(a) AC (b) AE (c) AB
(d) none of these

MCQ WORKSHEET-III
CLASS IX: CHAPTER - 7
TRIANGLES

1. In a triangle, the angle opposite to the longer side is:
(a) larger (b) 90^0 (c) smaller (d) none of these

2. In a triangle side opposite to larger angle is
(a) longer (b) shorter (c) equal (d) none of these

3. In a triangle, the sum of its two sides is _____ third side.
(a) equal to (b) less than (c) greater than (d) none of these

4. The point of intersection of the angle bisector of all internal angles of a triangle is
(a) orthocentre (b) incentre c) circumcentre (d) centroid

5.

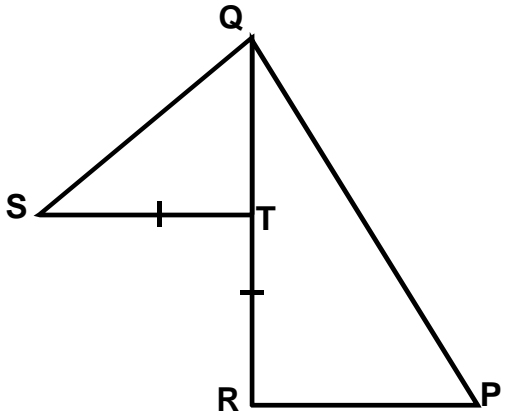

In fig, PQR is a triangle in which T is a point on QR and if S is a point such that RT = ST: then PQ + PR ___ QS
(a) PQ + PR > QS (b) PQ + PR < QS
(c) PQ + PR = QS (d) PQ + PR = $\frac{1}{2}$QS

6. The sum of three altitudes of triangle is _____ the sum of its three sides.
(a) equal to (b) less than
(c) greater than (d) none of these

7. In a right angled triangle, _____ is the longest side.
(a) perpendicular (b) hypotenuse (c) base (d) none of these

8.

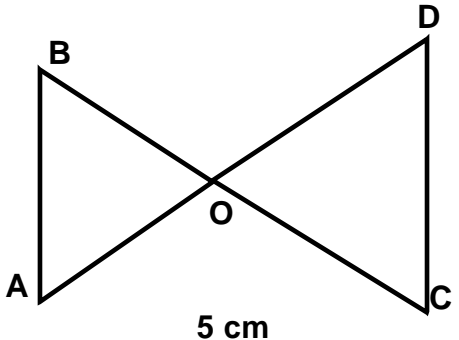

In fig, $\angle B < \angle A$ and $\angle C < \angle D$ then relation between AD and BC is
(a) AD > BC (b) AD < BC
(c) AD = BC (d) none of these

9. In a triangle ABC, $\angle A = \angle B = 62\frac{1}{2}^0$ then the longest side is
(a) AC (b) BC (c) AB (d) none of these

10.

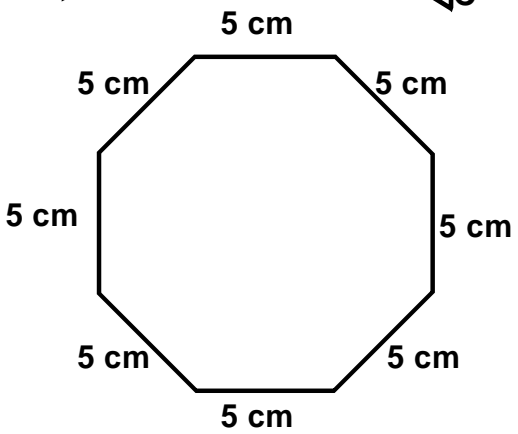

How many equilateral triangles each of 1 cm and fill the given hexagonal rangoli?
(a) 200 (b) 300 (c) 150 (d) 250

MCQ WORKSHEET-IV
CLASS IX: CHAPTER - 7
TRIANGLES

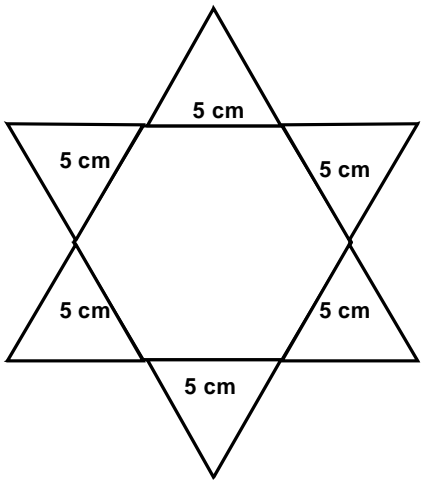

1. How many equilateral triangles each of 1 cm and fill the given star rangoli?
(a) 200 (b) 300 (c) 150 (d) 350

2. In a triangle ABC, AC > AB and bisector of ∠A meets BC at D then ∠ADB is:
(a) acute angle (b) right angle
(c) obtuse angle (d) linear angle

3. The difference between any two sides of a triangle is _____ the third side.
(a) equal to (b) less than (c) greater than (d) half

4. If two angles of a triangle are unequal then the side opposite side to the smaller angle is:
(a) greater (b) 90^0 (c) smaller (d) none of these

5. The sides opposite to two equal angles of a triangle are:
(a) not equal (b) congruent (c) may be congruent (d) not congruent

6. Which one of the following is the value of congruency?
(a) SAS (b) ASS (c) SSA (d) none of these

7.

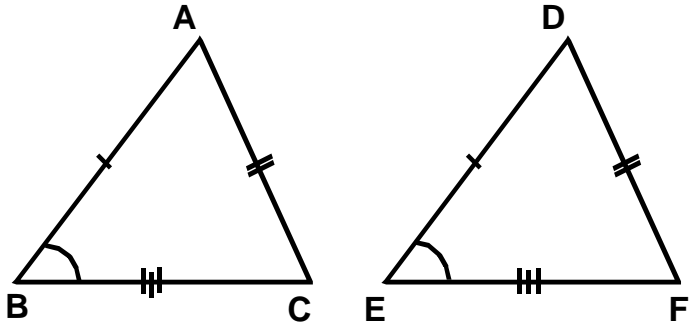

By which congruence rule following triangles are congruent ?
(a) SAS (b) ASS (c) AAS (d) SSS

8. In a right triangle, if acute angle is double of other angle then hypotenuse is:
(a) equal to the smallest side (b) three times the smallest side
(c) twice the smallest side (d) smaller than any of the two sides

9. In a triangle ABC, if median BE = median CF then triangle is:
(a) Equilateral (b) Isosceles (c) Scalene (d) none of these.

10. The perimeter of a triangle is _____ the sum of its medians.
(a) equal to (b) less than (c) greater than (d) half of

MCQ WORKSHEET-V
CLASS IX: CHAPTER - 7
TRIANGLES

1. If one angle of a triangle is equal to the sum of other two angles, then the triangle is
(a) an Equilateral triangle (b) an Isosceles triangle
(c) an obtuse triangle (d) a right triangle .

2.

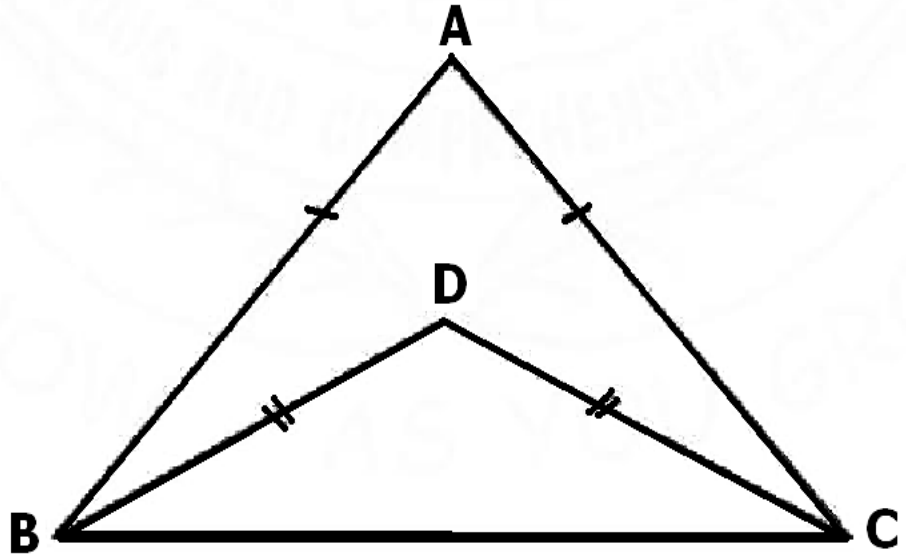

In the given figure, the ratio ∠ABD : ∠ACD is
(a) 1 : 1 (b) 2 : 1 (c) 1 : 2 (d) 2 : 3

3. ∠x and ∠y are exterior angles of a ΔABC, at the points B and C respectively. Also ∠B > ∠C, then relation between ∠x and ∠y is
(a) ∠x > ∠y (b) ∠x < ∠y (c) ∠x = ∠y (d) none of these

4.

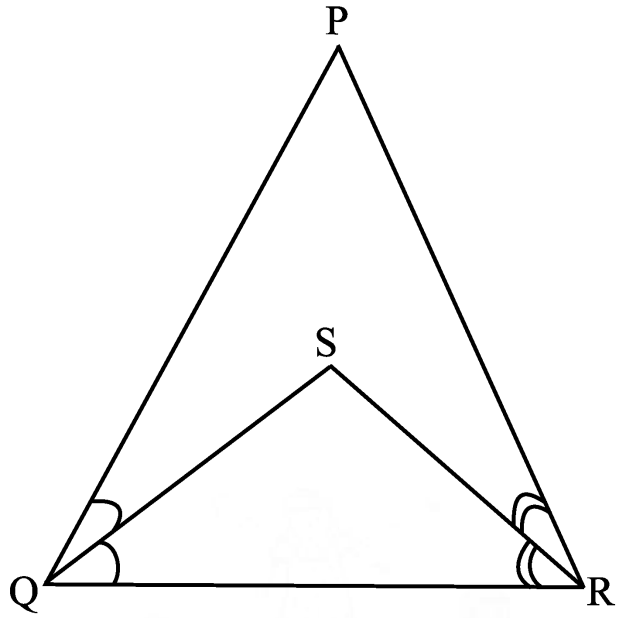

In the given figure, PQ > PR, QS and RS are the bisectors of ∠Q and ∠R respectively, then
(a) SQ > SR (b) SQ < SR (c) SQ = SR (d) none of these

5. If the bisector of vertical angle of a triangle is perpendicular to the base of triangle is
(a) an Equilateral triangle (b) a scalene triangle
(c) an obtuse angled triangle (d) an acute angled triangle .

6. In a ΔABC and ΔPQR, three equality relations between same parts are as follows:
$AB = QP$, $\angle B = \angle P$ and $BC = PR$
State which of the congruence conditions applies:
(a) SAS (b) ASA (c) SSS (d) RHS

7. D, E , F are the midpoints of the sides BC, CA and AB respectively of ΔABC, then ΔDEF is congruent to triangle
(a) ABC (b) AEF
(c) BFD, CDE (d) AFE, BFD, CDE

8.

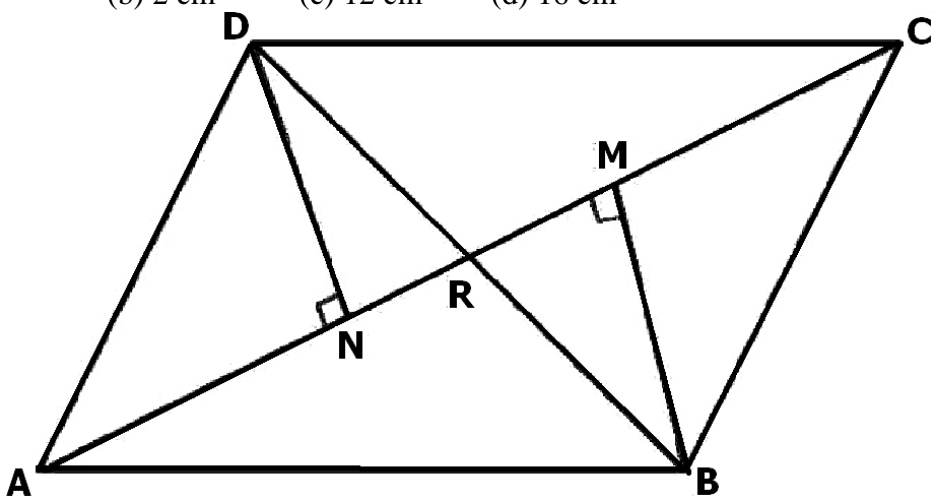

In quadrilateral ABCD, BM and DN are drawn perpendicular to AC such that BM = DN. If BR = 8 cm, then BD is
(a) 4 cm (b) 2 cm (c) 12 cm (d) 16 cm

9. If $\Delta ABC \cong \Delta PQR$ and ΔABC is not congruent to ΔRPQ, then which of the following is not true:
(a) BC = PQ (b) AC = PR (c) QR = BC (d) AB = PQ

10. D is a point on the side BC of a $\angle ABC$ such that AD bisects ΔBAC. Then
(a) BD = CD (b) BA > BD (c) BD > BA (d) CD > CA

PRACTICE QUESTIONS
CLASS IX: CHAPTER - 7
TRIANGLES

1.

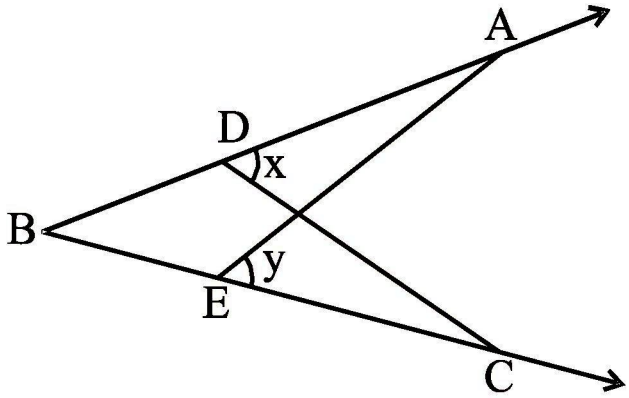

In the figure if $\angle x = \angle y$ and AB = CB. Prove that AE = CD.

2.

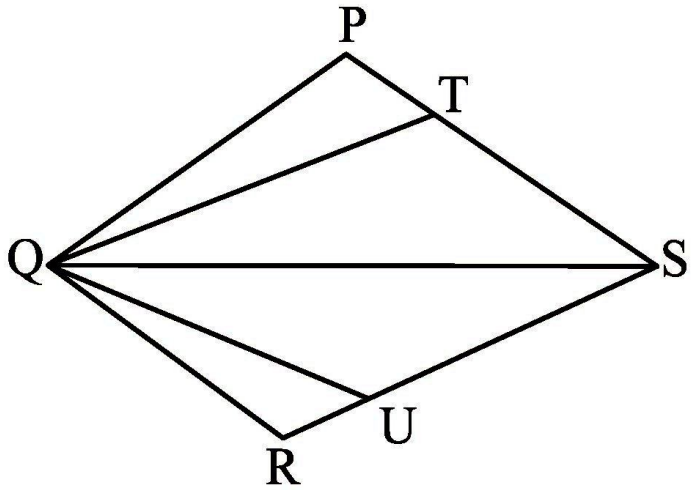

In the figure PQRS is a quadrilateral and T and U are respectively points on PS and RS such that PQ = RQ, $\angle PQT = \angle RQU$ and $\angle TQS = \angle UQS$. Prove that QT = QU.

3. ABC is a triangle in which $\angle B = 2\angle C$. D is a point on BC such that AD bisects $\angle BAC$ and AB = CD. Prove that $\angle BAC = 72^0$.

4.

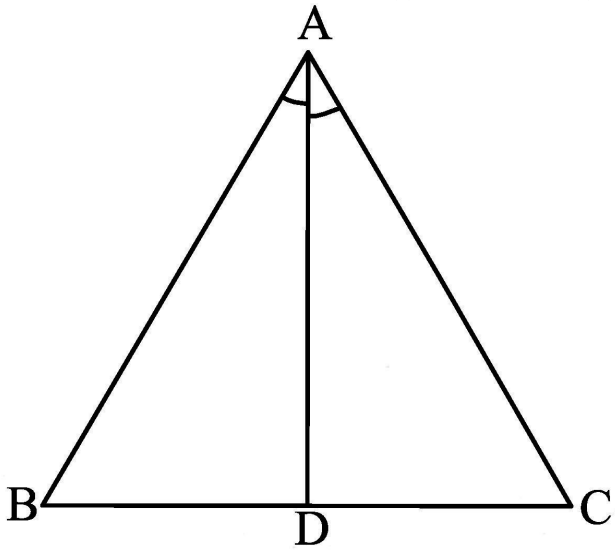

In figure if AD is the bisector of $\angle A$, show that: (i) AB > BD (ii) AC > CD.

5. If two isosceles triangles have a common base, prove that the line joining the vertices bisects the base at right angle.

6.

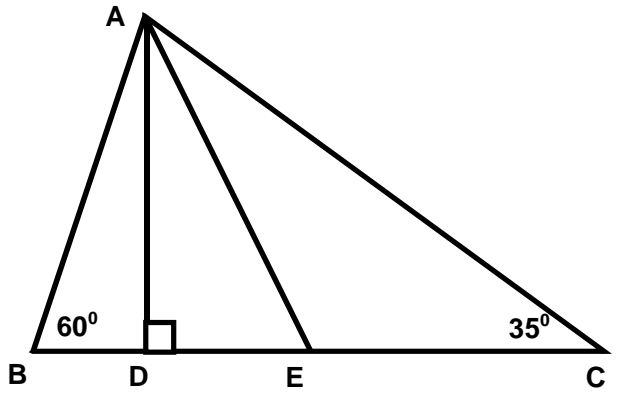

In given figure AD ⊥ BC, AE is the angle bisector of ∠BAC. Find ∠DAE

7.

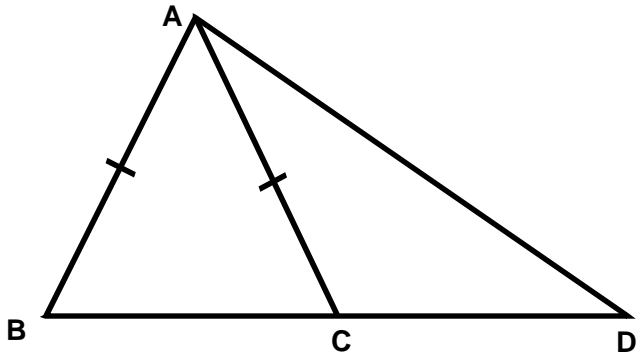

In given figure, ABC is a triangle in which AB = AC. If D be a point on BC produced, prove that AD > AC.

13. If two sides of a triangle are unequal, prove that the longer side has the greater angle opposite to it.

14. In a triangle, prove that the greater angle has the longer side opposite to it.

15. Prove that the sum of any two sides of a triangle is greater than its third side.

16. If in two right triangles, hypotenuse and one side of a triangle are equal to the hypotenuse and one side of other triangle, prove that the two triangles are congruent

17. Prove that "Angles opposite to equal sides of a triangle are equal".

18. Prove that "If two angles and the included side of one triangle are equal to two angles and the included side of the other triangle, then the two triangles are congruent".

19. Prove that "If two angles and one side of one triangle are equal to two angles and the corresponding side of the other triangle, then the two triangles are congruent"

20. Prove that "If three sides of one triangle are equal to three sides of the other triangle, then the two triangles are congruent".

21. Show that of all line segments drawn from a given point not on it, the perpendicular line segment is the shortest.

22. Show that in a right angled triangle, the hypotenuse is the longest side.

23. Prove that the difference between any two sides of a triangle is less than its third side.

24. In an isosceles triangle, prove that the altitude from the vertex bisects the base.

25. Prove that the perpendiculars drawn from the vertices of equal angles of an isosceles triangle to the opposite sides are equal.

26. Prove that the medians of an equilateral triangle are equal.

27. If D is the midpoint of the hypotenuse AC of a right angled triangle ABC, prove that BD = $\frac{1}{2}$AC.

28. If the bisector of vertical angle of a triangle bisects the base, prove that the triangle is isosceles.

29. In a right angled triangle, one acute angle is doubled the other. Prove that the hypotenuse is double the smallest side.

30. Show that the sum of three altitudes of a triangle is less than the sum of the three sides of the triangle.

31. Prove that the sum of any two sides of a triangle is greater than twice the median drawn to the third side.

32. Prove that the perimeter of a triangle is greater than the sum of three medians.

33. If O is a point within ΔABC, show that
(i) AB + AC > OB + OC
(ii) AB + BC + CA > OA + OB + OC.
(iii) OA + OB + OC > $\frac{1}{2}$ (AB + BC + CA)

34.

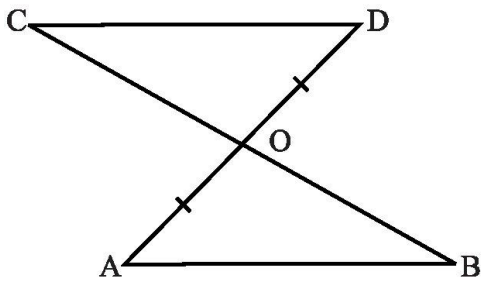

Line-segment AB is parallel to another line-segment CD. O is the mid-point of AD (see the adjoining figure). Show that (i) ΔAOB ≅ ΔDOC (ii) O is also the mid-point of BC.

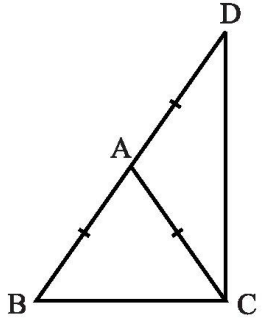

35. ΔABC is an isosceles triangle in which AB = AC. Side BA is produced to D such that AD = AB (see the above right sided figure). Show that ∠BCD is a right angle.

36. D is a point on side BC of ΔABC such that AD = AC. Show that AB > AD.

37. AD is an altitude of an isosceles triangle ABC in which AB = AC. Show that (i) AD bisects BC (ii) AD bisects ∠A.

38. AB is a line segment and line *l* is its perpendicular bisector. If a point P lies on *l*, show that P is equidistant from A and B.

39. ABC is a right angled triangle in which ∠A = 90° and AB = AC. Find ∠B and ∠C.

40.

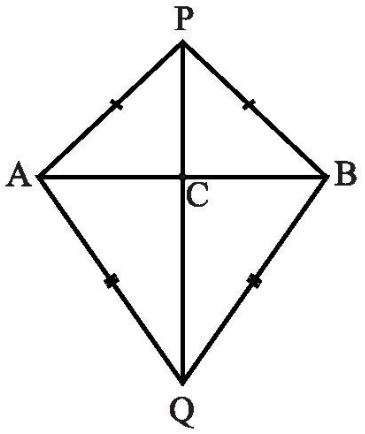

AB is a line-segment. P and Q are points on opposite sides of AB such that each of them is equidistant from the points A and B(see in the below left figure). Show that the line PQ is the perpendicular bisector of AB.

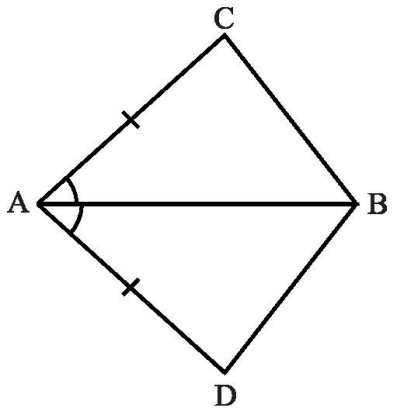

41. In quadrilateral ACBD, AC = AD and AB bisects ∠A (see the above right sided Fig.). Show that Δ ABC≅Δ ABD. What can you say about BC and BD?

42. In an isosceles triangle ABC, with AB = AC, the bisectors of ∠ B and ∠C intersect each other at O. Join A to O. Show that : (i) OB = OC (ii) AO bisects ∠A

43.

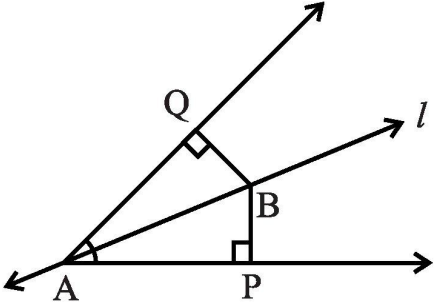

Line *l* is the bisector of an angle ∠A and B is any point on *l*. BP and BQ are perpendiculars from B to the arms of ∠A (see the above side figure). Show that:
(i) Δ APB ≅ ΔAQB (ii) BP = BQ or B is equidistant from the arms of ∠A.

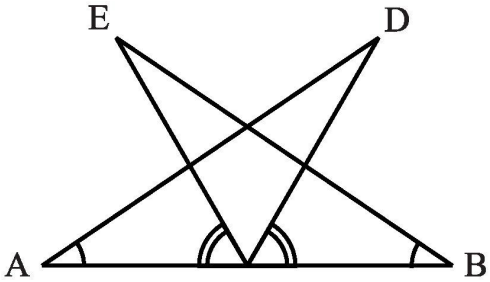

44. AB is a line segment and P is its mid-point. D and E are points on the same side of AB such that ∠BAD = ∠ABE and ∠EPA = ∠DPB (see the above right sided figure). Show that (i) ΔDAP ≅ ΔEBP (ii) AD = BE

45. BE and CF are two equal altitudes of a triangle ABC. Using RHS congruence rule, prove that the triangle ABC is isosceles.

46. ABC is an isosceles triangle with AB = AC. Draw AP □⇔ BC to show that ∠B = ∠C.

47.

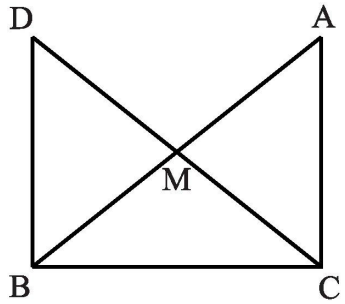

In right triangle ABC, right angled at C, M is the mid-point of hypotenuse AB. C is joined to M and produced to a point D such that DM = CM. Point D is joined to point B (see the above side figure). Show that:

(i) $\Delta AMC \cong \Delta BMD$ (ii) $\angle DBC$ is a right angle. (iii) $\Delta DBC \cong \Delta ACB$ (iv) $CM = \frac{1}{2} AB$

48.

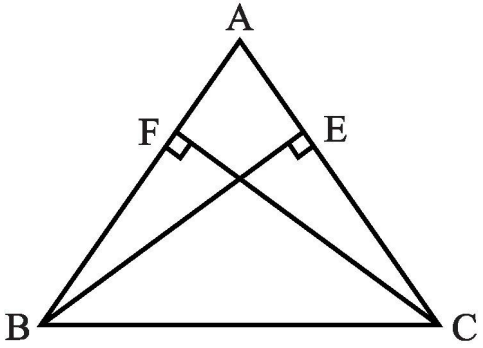

ABC is a triangle in which altitudes BE and CF to sides AC and AB are equal (see the below Fig.). Show that (i) $\Delta ABE \cong \Delta ACF$ (ii) AB = AC, i.e., ABC is an isosceles triangle.

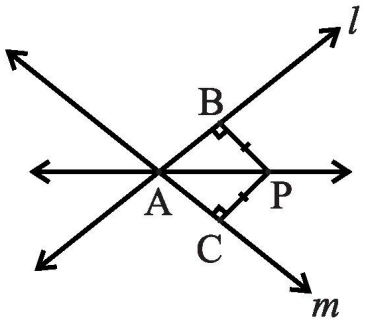

49. P is a point equidistant from two lines *l* and *m* intersecting at point A (see the above right side figure). Show that the line AP bisects the angle between them.

50. The angles of triangle are $(x + 10^0)$, $(2x - 30^0)$ and x^0. Find the value of x.

51.

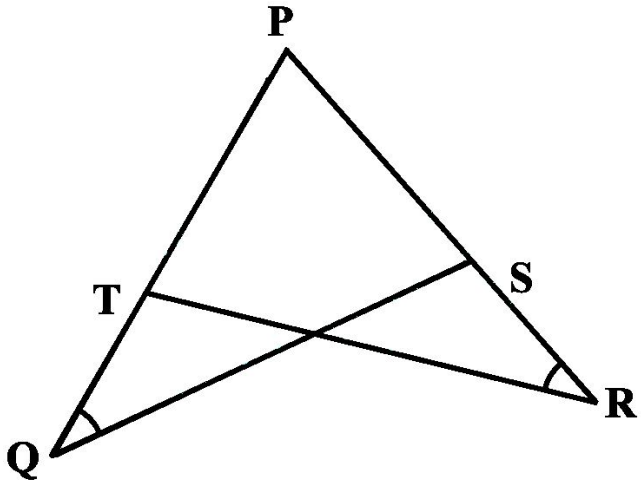

In the below Fig, PQ = PR and $\angle Q = \angle R$. Prove that $\Delta PQS \cong \Delta PRT$.

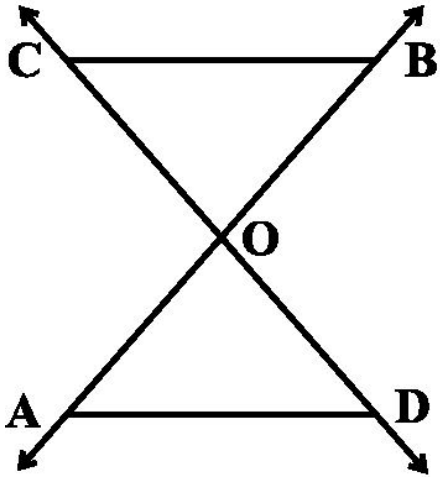

52. In the above right sided Figure, two lines AB and CD intersect each other at the point O such that BC || DA and BC = DA. Show that O is the midpoint of both the line-segments AB and CD.

53. ABC is an isosceles triangle with AB = AC and BD and CE are its two medians. Show that BD = CE.

54.

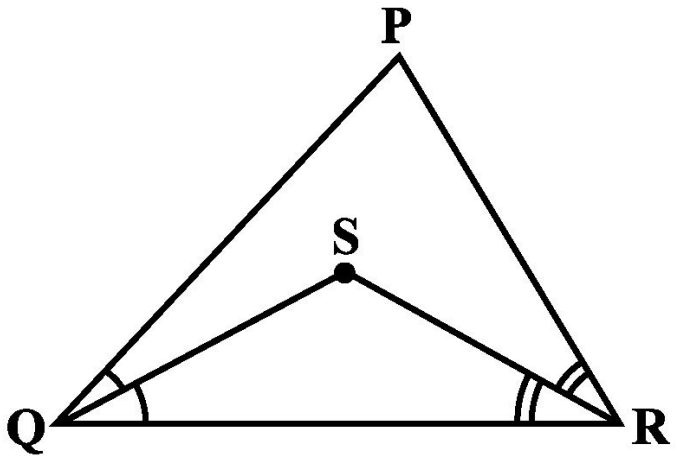

In the below Figure, PQ > PR and QS and RS are the bisectors of ∠Q and ∠R, respectively. Show that SQ > SR.

55. ABCD is quadrilateral such that AB = AD and CB = CD. Prove that AC is the perpendicular bisector of BD.

56. Two lines *l* and *m* intersect at the point O and P is a point on a line *n* passing through the point O such that P is equidistant from *l* and *m*. Prove that *n* is the bisector of the angle formed by *l* and *m*.

57. Line segment joining the mid-points M and N of parallel sides AB and DC, respectively of a trapezium ABCD is perpendicular to both the sides AB and DC. Prove that AD = BC.

58. ABCD is a quadrilateral such that diagonal AC bisects the angles A and C. Prove that AB = AD and CB = CD.

59. ABC is a right triangle such that AB = AC and bisector of angle C intersects the side AB at D. Prove that AC + AD = BC.

60. P is a point on the bisector of ∠ABC. If the line through P, parallel to BA meet BC at Q, prove that BPQ is an isosceles triangle.

61. ABCD is a quadrilateral in which AB = BC and AD = CD. Show that BD bisects both the angles ABC and ADC.

62. ABC is a right triangle with AB = AC. Bisector of □∨A meets BC at D. Prove that BC = 2 AD.

63. O is a point in the interior of a square ABCD such that OAB is an equilateral triangle. Show that ΔOCD is an isosceles triangle.

64. ABC and DBC are two triangles on the same base BC such that A and D lie on the opposite sides of BC, AB = AC and DB = DC. Show that AD is the perpendicular bisector of BC.

65. ABC is an isosceles triangle in which AC = BC. AD and BE are respectively two altitudes to sides BC and AC. Prove that AE = BD.

66. Prove that sum of any two sides of a triangle is greater than twice the median with respect to the third side.

67. Show that in a quadrilateral ABCD, AB + BC + CD + DA < 2 (BD + AC).

68. In a right triangle, prove that the line-segment joining the mid-point of the hypotenuse to the opposite vertex is half the hypotenuse.

69.

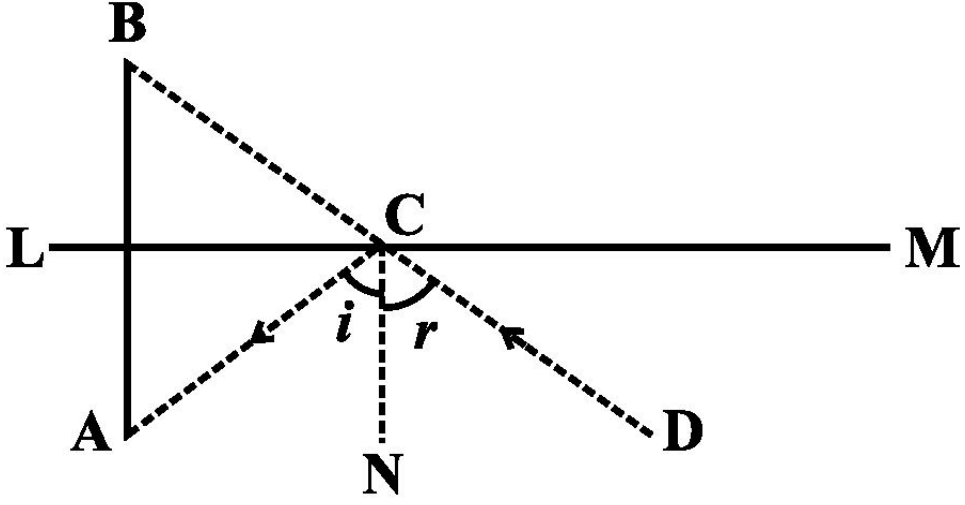

The image of an object placed at a point A before a plane mirror LM is seen at the point B by an observer at D as shown in below Fig.. Prove that the image is as far behind the mirror as the object is in front of the mirror.

70.

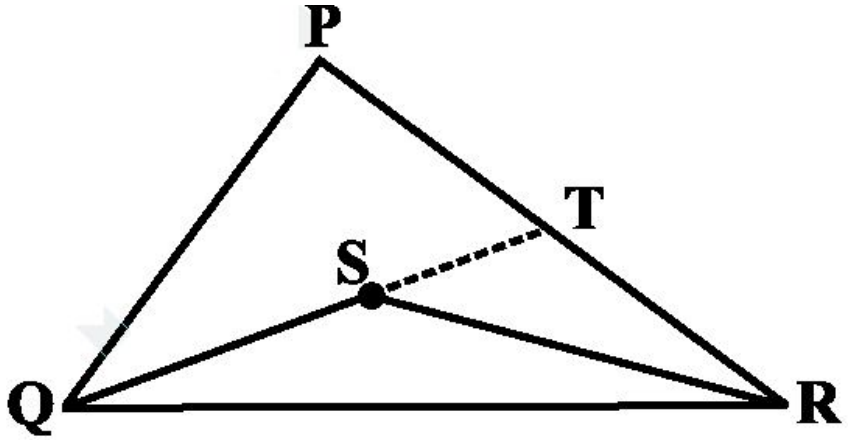

S is any point in the interior of ΔPQR. Show that SQ + SR < PQ + PR.

MCQ WORKSHEET-I
CLASS IX: CHAPTER – 8
QUADRILATERALS

1. The bisectors of angles of a parallelogram form a :
(a) trapezium (b) rectangle (c) rhombus (d) kite

2. The angles of a quadrilaterals are in the ratio 3 : 4 : 5 : 6. The respective angles of the quadrilaterals are
(a) 60^0, 80^0, 100^0, 120^0 (b) 120^0, 100^0, 80^0, 60^0
(c) 120^0, 60^0, 80^0, 100^0 (d) 80^0, 100^0, 120^0, 60^0.

3. If diagonals of a quadrilateral are equal and bisect each other at right angles, then it is a:
(a) parallelogram (b) square (c) rhombus (d) trapezium

4. If in rectangle ABCD, diagonal AC bisects $\angle A$ as well $\angle C$, then ABCD is a:
(a) parallelogram (b) square (c) rhombus (d) trapezium

5. The line segment joining the midpoints of two sides of a triangle is parallel to the third side and _____ of it.
(a) half (b) one third (c) one fourth (d) equal

6. Line segment joining the mid points of the opposite sides of a quadrilateral _____ each other.
(a) trisect (b) bisect (c) coincide (d) none of these.

7. Three angles of a quadrilateral are 75^0, 90^0 and 75^0. The fourth angle is
(a) 90^0 (b) 95^0 (c) 105^0 (d) 120^0

8. A diagonal of a rectangle is inclined to one side of the rectangle at 25^0. The acute angle between the diagonals is
(a) 55^0 (b) 50^0 (c) 40^0 (d) 25^0

9. ABCD is a rhombus such that $\angle ACB = 40^0$, then $\angle ADB =$
(a) 45^0 (b) 50^0 (c) 40^0 (d) 60^0

10. The quadrilateral formed by joining the midpoints of the sides of a quadrilateral PQRS, taken in order, is a rectangle, if
(a) PQRS is a rectangle (b) PQRS is an parallelogram
(c) diagonals of PQRS are perpendicular (d) diagonals of PQRS are equal.

11. The quadrilateral formed by joining the midpoints of the sides of a quadrilateral PQRS, taken in order, is a rhombus, if
(a) PQRS is a rhombus (b) PQRS is an parallelogram
(c) diagonals of PQRS are perpendicular (d) diagonals of PQRS are equal.

12. If angles A, B, C and D of the quadrilateral ABCD, taken in order are in the ratio 3:7:6:4, then ABCD is a
(a) parallelogram (b) kite (c) rhombus (d) trapezium

MCQ WORKSHEET-II
CLASS IX: CHAPTER – 8
QUADRILATERALS

1. If bisectors of $\angle A$ and $\angle B$ of a quadrilateral ABCD intersect each other at P, of $\angle B$ and $\angle C$ at Q, of $\angle C$ and $\angle D$ at R and of $\angle D$ and $\angle A$ at S, then PQRS is a
(a) parallelogram (b) rectangle (c) rhombus
(d) quadrilateral whose opposite angles are supplementary.

2. If APB and CQD are two parallel lines then bisectors of the angles APQ. BPQ, CQP and PQD form a
(a) parallelogram (b) square (c) rhombus (d) rectangle

3. The figure obtained the midpoints of the sides of the sides of a rhombus, taken in order is a
(a) parallelogram (b) square (c) rhombus (d) rectangle

4. D and E are the midpoints of the sides AB and AC of ΔABC and O is any point on side BC. O is joined to A. If P and Q are the midpoints of OB and OC respectively, then DEQP is a
(a) parallelogram (b) square (c) rhombus (d) rectangle

5. The quadrilateral formed by joining the midpoints of the sides of a quadrilateral PQRS, taken in order, is a square only if
(a) PQRS is a rhombus (b) diagonals of PQRS are equal and perpendicular
(c) diagonals of PQRS are perpendicular (d) diagonals of PQRS are equal.

6. The diagonals AC and BD of a parallelogram ABCD intersect each other at the point O. If $\angle DAC = 32^0$ and $\angle AOB = 70^0$, then $\angle DBC$ is equal to
(a) 24^0 (b) 86^0 (c) 38^0 (d) 32^0

7. Which of the following is not true for a parallelogram?
(a) opposite sides are equal (b) opposite angles are bisected by the diagonals
(c) opposite angles are equal (d) diagonals bisect each other.

8. D and E are the midpoints of the sides AB and AC of ΔABC. DE is produced to F. To prove that CF is equal and parallel to DA, we need an additional information which is
(a) $\angle DAE = \angle EFC$ (b) AE = EF (c) DE = EF (d) $\angle ADE = \angle ECF$

9. The bisectors of any two adjacent angles of a parallelogram intersect at
(a) 45^0 (b) 30^0 (c) 90^0 (d) 60^0

10. The bisectors of the angles of a parallelogram enclose a
(a) parallelogram (b) square (c) rhombus (d) rectangle

11. ABCD is a parallelogram and E and F are the centroid of triangle ABD and BCD respectively, then EF =
(a) AE (b) BE (c) CE (d) DE

12. ABCD is a parallelogram, M is the midpoint of BD and BM bisects $\angle B$, then $\angle AMB$ =
(a) 45^0 (b) 75^0 (c) 90^0 (d) 60^0

MCQ WORKSHEET-III
CLASS IX: CHAPTER – 8
QUADRILATERALS

1. Given four points A, B, C, D such that three points A, B, C are collinear. By joining these points in order, we get
(a) a straight line (b) a triangle (c) quadrilateral (d) none of these

2. In quadrilateral ABCD, AB = BC and CD = DA, then the quadrilateral is a
(a) parallelogram (b) rhombus (c) kite (d) trapezium

3. Given a triangular prism, then what can we conclude about the lateral faces.
(a)faces are rectangular (b) faces are parallelogram
(c) faces are trapeziums (d) square

4. The bisectors of the angles of parallelogram enclose a
(a) parallelogram (b) rhombus (c) rectangle (d) square

5. Which if the following quadrilateral a rhombus?

(a) diagonals bisect each other (b) all the four sides are equal
(c) diagonals bisect opposite angles (d) one angle between the diagonals is 60^0.

6. Consecutive angles of parallelogram are
(a) equal (b) supplementary (c) complementary (d) none of these

7. Given a rectangle ABCD and P, Q, R, S midpoints of AB, BC, CD and DA respectively. Length of diagonal of rectangle is 8 cm, the quadrilateral PQRS is

(a) parallelogram with adjacent sides 4 cm (b) rectangle with adjacent sides 4 cm
(c) rhombus with side 4 cm (d) square with side 4 cm

8.

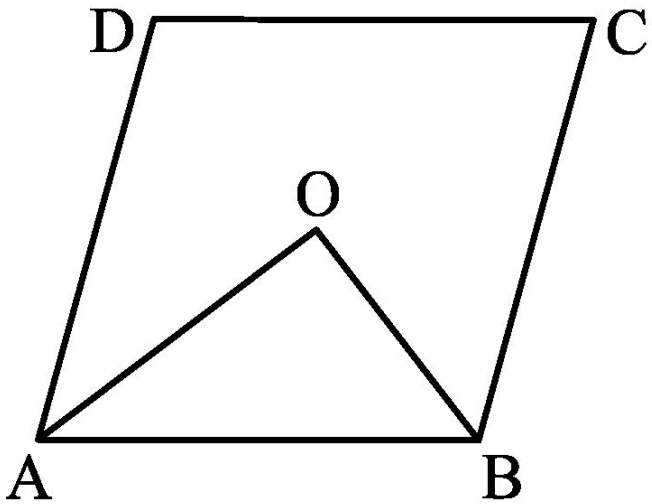

In parallelogram ABCD, bisectors of angles and B intersect each other at O. The value of AOB is:
(a) 30^0 (b) 60^0 (c) 90^0 (d) 120^0

9. If an angle of a parallelogram is two-third of its adjacent angle, the smallest angle of the parallelogram is
(a) 108^0 (b) 54^0 (c) 72^0 (d) 81^0

10. If the degree measures of the angles of quadrilateral are 4x, 7x, 9x and 10x, what is the sum of the measures of the smallest angle and largest angle?

(a) 140^0 (b) 150^0 (c) 168^0 (d) 180^0

11.

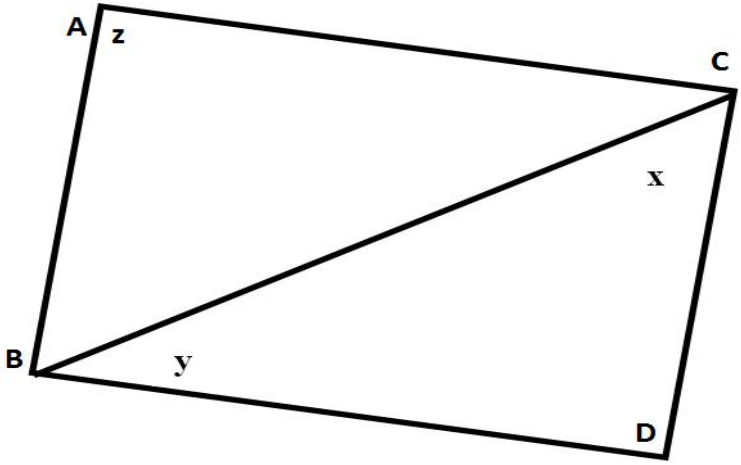

In the given figure ABCD is a parallelogram, what is the sum of the angle x, y and z?

(a) 140^0 (b) 150^0 (c) 168^0 (d) 180^0

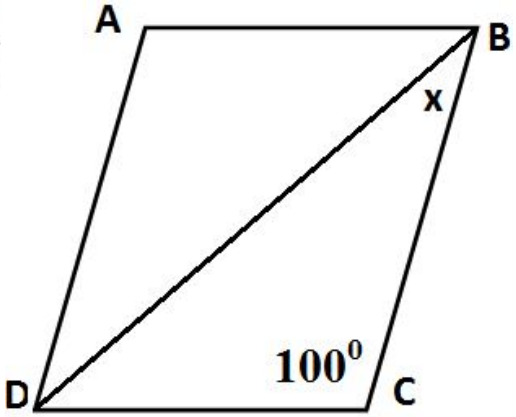

12. In the above figure ABCD is a rhombus, then the value of x is

(a) 40^0 (b) 50^0 (c) 60^0 (d) 80^0

13.

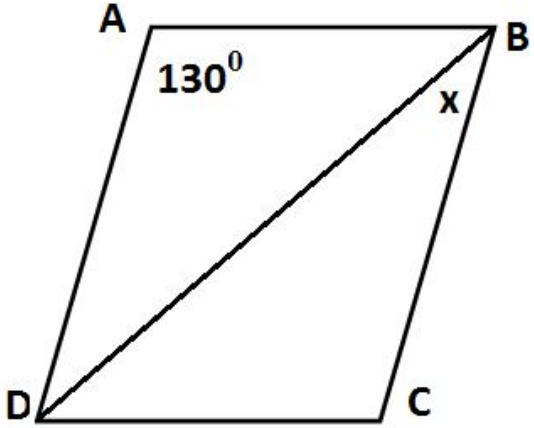

In the below figure ABCD is a rhombus, then the value of x is

(a) 20^0 (b) 25^0 (c) 30^0 (d) 50^0

14. ABCD is a parallelogram and AB = 12cm, AD = 8 cm then perimeter of parallelogram ABCD is

(a) 20 cm (b) 40 cm (c) 60 cm (d) 80 cm

15. In parallelogram *CARS*, $m\angle C = 5x - 20$ and $m\angle A = 3x + 40$. Find the value of x.

(a) 15 (b) 20 (c) 30 (d) 130

MCQ WORKSHEET-IV
CLASS IX: CHAPTER – 8
QUADRILATERALS

1. If two consecutive sides of a rhombus are represented by $3x - 6$ and $x + 14$, then the perimeter of the rhombus is
(a) 10 (b) 24 (c) 70 (d) 96

2.

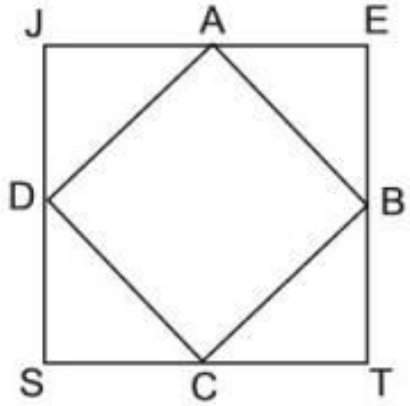

Points *A, B, C,* and *D* are midpoints of the sides of square *JETS*. If the area of *JETS* is 36, the area of *ABCD* is
(a) $9\sqrt{2}$ (b) $18\sqrt{2}$ (c) 9 (d) 18

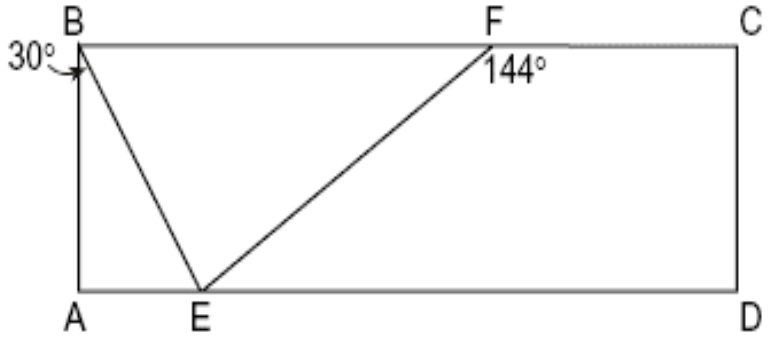

3. In the accompanying above diagram of rectangle *ABCD*, $m\angle ABE = 30$ and $m\angle CFE = 144$. Find $m\angle BEF$.
(a) 36° (b) 60° (c) 84° (d) 90°

4. A quadrilateral must be a parallelogram if one pair of opposite sides is
(a) congruent, only. (b) parallel and the other pair of opposite sides is congruent.
(c) congruent and parallel. (d) parallel only

5. The perimeter of a rhombus is 60. If the length of its longer diagonal measures 24, the length of the shorter diagonal is
(a) 20 (b) 18 (c) 15 (d) 9

6. Find the perimeter of a rhombus whose diagonals measure 12 and 16.
(a) 10 (b) 20 (c) 40 (d) 80

7. Which statement is true about all parallelograms?
(a) The diagonals are congruent.
(b) The area is the product of two adjacent sides.
(c) The opposite angles are congruent.
(d) The diagonals are perpendicular to each other.

8. Which property is true for all trapezoids?
(a) Only two opposite sides are parallel.
(b) Consecutive angles are supplementary.
(c) The base angles are congruent.
(d) All angles are equal.

9.

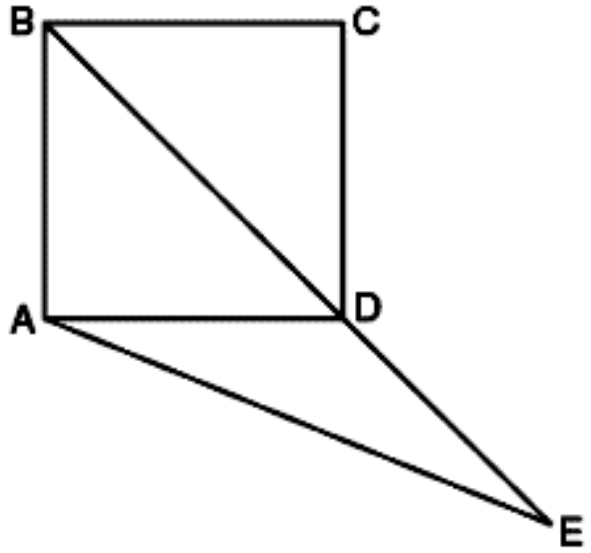

In the diagram at the right, *ABCD* is a square, diagonal BD is extended through D to E. AD = DE and AE is drawn as given in figure. What is $m\angle DAE$?

(a) 22.5 (b) 45.0 (c) 112.5 (d) 135.0

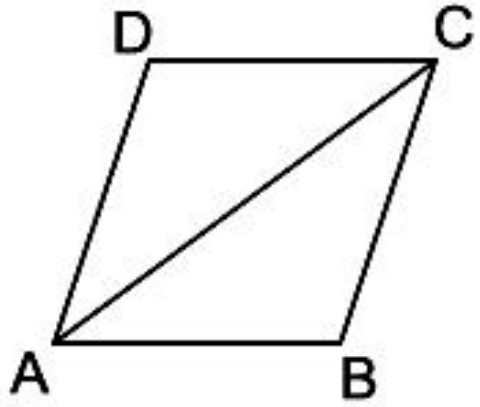

10. In the above right sided diagram of rhombus *ABCD*, $m\angle CAB = 35^0$. Find $m\angle CDA$.

(a) 35° (b) 70° (c) 110° (d) 140°

11. In rectangle *DATE*, diagonals DT and AE intersect at *S*. If $AE = 40$ and $ST = x + 5$, find the value of x.

(a) 10 (b) 18 (c) 15 (d) 20

12. A parallelogram must be a rectangle if its diagonals

(a) bisect each other.

(b) bisect the angles to which they are drawn.

(c) are perpendicular to each other.

(d) are congruent.

MCQ WORKSHEET-V
CLASS IX: CHAPTER – 8
QUADRILATERALS

1. Three angles of a quadrilateral are 75^0 , 90^0 and 75^0. The fourth angle is
(A) 90^0 (B) 95^0 (C) 105^0 (D) 120^0

2. A diagonal of a rectangle is inclined to one side of the rectangle at 25⁰. The acute angle between the diagonals is
(A) 55^0 (B) 50^0 (C) 40^0 (D) 25^0

3. ABCD is a rhombus such that $\angle ACB = 40^0$. Then $\angle ADB$ is
(A) 40^0 (B) 45^0 (C) 50^0 (D) 60^0

4. The quadrilateral formed by joining the mid-points of the sides of a quadrilateral PQRS, taken in order, is a rectangle, if
(A) PQRS is a rectangle
(B) PQRS is a parallelogram
(C) diagonals of PQRS are perpendicular
(D) diagonals of PQRS are equal.

5. The quadrilateral formed by joining the mid-points of the sides of a quadrilateral PQRS, taken in order, is a rhombus, if
(A) PQRS is a rhombus
(B) PQRS is a parallelogram
(C) diagonals of PQRS are perpendicular
(D) diagonals of PQRS are equal.

6. If angles A, B, C and D of the quadrilateral ABCD, taken in order, are in the ratio 3:7:6:4, then ABCD is a
(A) rhombus (B) parallelogram
(C) trapezium (D) kite

7. If bisectors of $\angle A$ and $\angle B$ of a quadrilateral ABCD intersect each other at P, of $\angle B$ and $\angle C$ at Q, of $\angle C$ and $\angle D$ at R and of $\angle D$ and $\angle A$ at S, then PQRS is a
(A) rectangle (B) rhombus (C) parallelogram
(D) quadrilateral whose opposite angles are supplementary

8. If APB and CQD are two parallel lines, then the bisectors of the angles APQ, BPQ, CQP and PQD form
(A) a square (B) a rhombus
(C) a rectangle (D) any other parallelogram

9. The figure obtained by joining the mid-points of the sides of a rhombus, taken in order, is
(A) a rhombus (B) a rectangle
(C) a square (D) any parallelogram

10. D and E are the mid-points of the sides AB and AC of ΔABC and O is any point on side BC. O is joined to A. If P and Q are the mid-points of OB and OC respectively, then DEQP is
(A) a square (B) a rectangle
(C) a rhombus (D) a parallelogram

11. The figure formed by joining the mid-points of the sides of a quadrilateral ABCD, taken in order, is a square only if,
(A) ABCD is a rhombus
(B) diagonals of ABCD are equal
(C) diagonals of ABCD are equal and perpendicular
(D) diagonals of ABCD are perpendicular.

12. The diagonals AC and BD of a parallelogram ABCD intersect each other at the point O. If $\angle DAC = 32^0$ and $\angle AOB = 70^0$, then $\angle DBC$ is equal to
(A) 24^0 (B) 86^0 (C) 38^0 (D) 32^0

13. D and E are the mid-points of the sides AB and AC respectively of ΔABC. DE is produced to F. To prove that CF is equal and parallel to DA, we need an additional information which is
(A) $\angle DAE = \angle EFC$
(B) AE = EF
(C) DE = EF
(D) $\angle ADE = \angle ECF$.

14. Which of the following is not true for a parallelogram?
(A) opposite sides are equal
(B) opposite angles are equal
(C) opposite angles are bisected by the diagonals
(D) diagonals bisect each other.

PRACTICE QUESTIONS
CLASS IX: CHAPTER – 8
QUADRILATERALS

1.

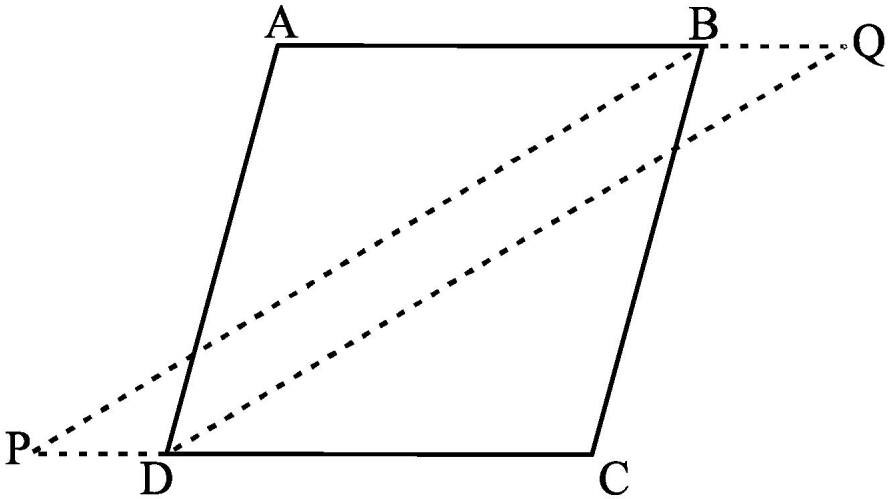

In the below figure, bisectors of $\angle B$ and $\angle D$ of quadrilateral ABCD meets CD and AB, produced at P and Q respectively. Prove that $\angle P + \angle Q = \frac{1}{2}(\angle ABC + \angle ADC)$

2. In ΔABC, AD is the median through A and E is the midpoint of AD. BE produced meets AC in F such that BF || DK. Prove that $AF = \frac{1}{3}AC$

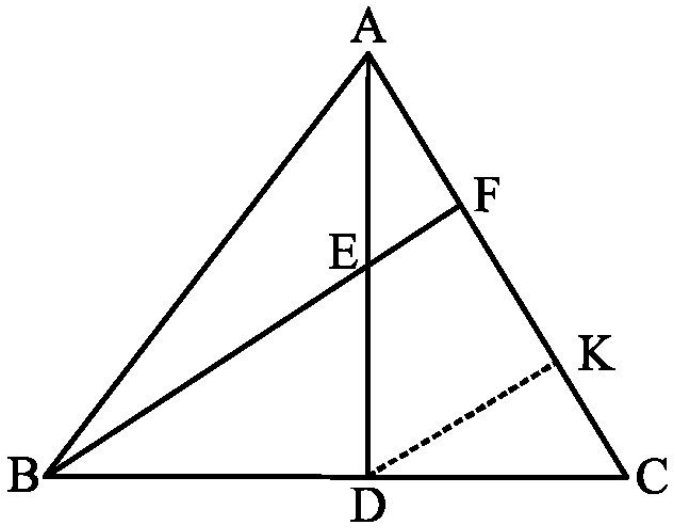

3. In a parallelogram, the bisectors of any two consecutive angles intersects at right angle. Prove it.

4. In a quadrilateral ABCD, AO and BO are the bisectors of $\angle A$ and $\angle B$ respectively. Prove that $\angle AOB = \frac{1}{2}(\angle C + \angle D)$

5. ABCD is a square E, F, G, H are points on AB, BC, CD and DA respectively such that AE = BF = CG = DH. Prove that EFGH is a square.

6. ABCD is a parallelogram. If its diagonals are equal, then find the value of $\angle ABC$.

7.

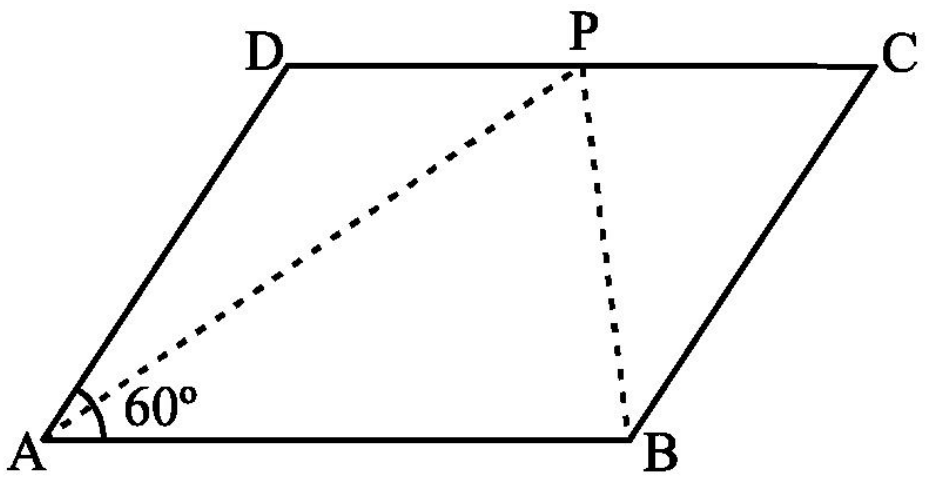

In the below figure, ABCD is a parallelogram and $\angle DAB = 60^0$. If the bisector AP and BP of angles A and B respectively meet P on CD. Prove that P is the midpoint of CD.

8.

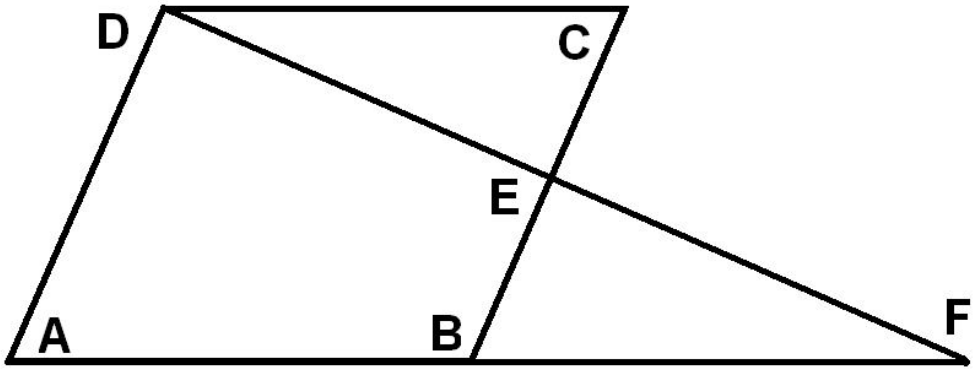

In the below given figure, ABCD is a parallelogram and E is the midpoint of side BC, DE and AB when produced meet at F. Prove that AF = 2AB.

9. ΔABC is right angle at B and P is the midpoint of AC and Q is any point on AB. Prove that (i) $PQ \perp AB$ (ii) Q is the midpoint of AB (iii) $PA = \frac{1}{2} AC$

10. The diagonals of a parallelogram ABCD intersect at O. A line through O intersects AB at X and DC at Y. Prove that OX = OY.

11. ABCD is a parallelogram. AB is produced to E so that BE = AB. Prove that ED bisects BC.

12. If ABCD is a quadrilateral in which AB || CD and AD = BC, prove that $\angle A = \angle B$.

13. Diagonals AC and BD of a parallelogram ABCD intersect each other at O. If OA = 3 cm and OD = 2 cm, determine the lengths of AC and BD.

14. In quadrilateral ABCD, $\angle A + \angle D = 180^0$. What special name can be given to this quadrilateral?

15. All the angles of a quadrilateral are equal. What special name is given to this quadrilateral?

16. In ΔABC, AB = 5 cm, BC = 8 cm and CA = 7 cm. If D and E are respectively the mid-points of AB and BC, determine the length of DE.

17. Diagonals of a quadrilateral ABCD bisect each other. If $\angle A = 35^0$, determine $\angle B$.

18. Opposite angles of a quadrilateral ABCD are equal. If AB = 4 cm, determine CD.

19.

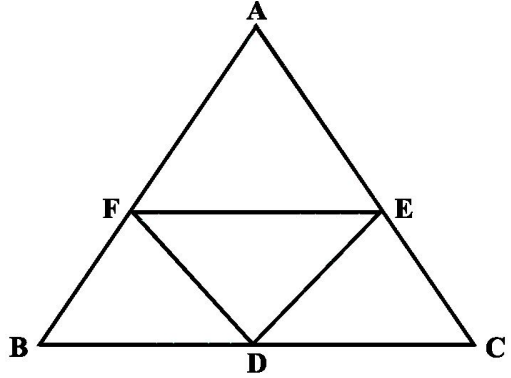

In the below figure, it is given that BDEF and FDCE are parallelograms. Can you say that BD = CD? Why or why not?

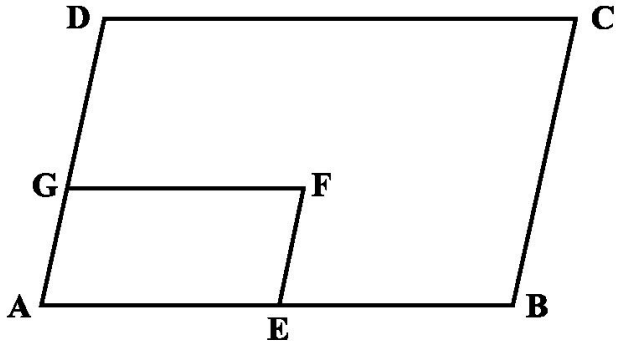

20. In the above right sided figure, ABCD and AEFG are two parallelograms. If $\angle C = 55^0$, determine $\angle F$.

21. Angles of a quadrilateral are in the ratio 3 : 4 : 4 : 7. Find all the angles of the quadrilateral.

22.

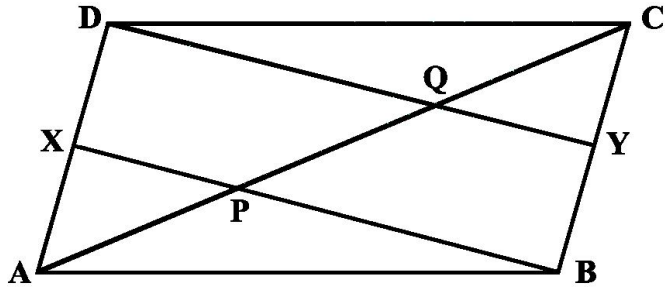

In the below figure, X and Y are respectively the mid-points of the opposite sides AD and BC of a parallelogram ABCD. Also, BX and DY intersect AC at P and Q, respectively. Show that AP = PQ = QC.

23. One angle of a quadrilateral is of 108° and the remaining three angles are equal. Find each of the three equal angles.

24. ABCD is a trapezium in which AB || DC and $\angle A = \angle B = 45^0$. Find angles C and D of the trapezium.

25. The angle between two altitudes of a parallelogram through the vertex of an obtuse angle of the parallelogram is 60°. Find the angles of the parallelogram.

26. ABCD is a rhombus in which altitude from D to side AB bisects AB. Find the angles of the rhombus.

27. E and F are points on diagonal AC of a parallelogram ABCD such that AE = CF. Show that BFDE is a parallelogram.

28. ABCD is a parallelogram and $\angle DAB = 60^0$. If the bisectors AP and BP of angles A and B respectively, meet at P on CD, prove that P is the midpoint of CD.

29. ABCD is a parallelogram. AM and BN are respectively, the perpendiculars from A and B to DC and CD produced. Prove that AM = BN.

30. ABCD is a parallelogram. L and M are points on AB and DC respectively and AL = CM. Prove that LM and BD bisect each other.

31.

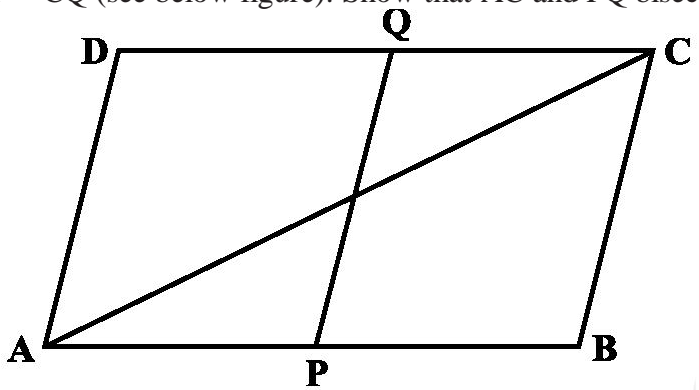

Points P and Q have been taken on opposite sides AB and CD, respectively of a parallelogram ABCD such that AP = CQ (see below figure). Show that AC and PQ bisect each other.

32.

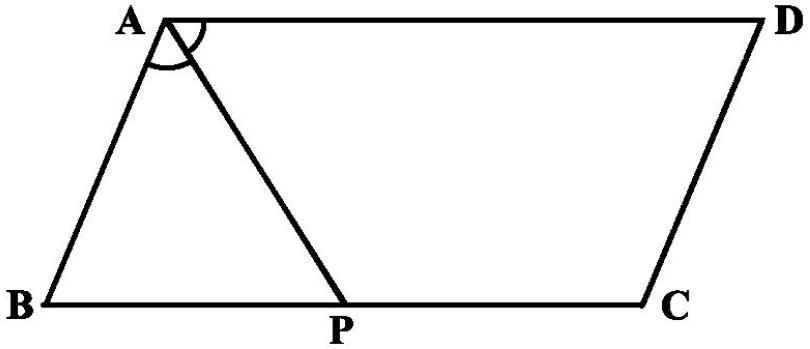

In the below figure, P is the mid-point of side BC of a parallelogram ABCD such that ∠BAP = ∠DAP. Prove that AD = 2CD.

33. D, E and F are the mid-points of the sides BC, CA and AB, respectively of an equilateral triangle ABC. Show that ΔDEF is also an equilateral triangle.

34. E is the mid-point of the side AD of the trapezium ABCD with AB || DC. A line through E drawn parallel to AB intersect BC at F. Show that F is the mid-point of BC.

35. PQ and RS are two equal and parallel line-segments. Any point M not lying on PQ or RS is joined to Q and S and lines through P parallel to QM and through R parallel to SM meet at N. Prove that line segments MN and PQ are equal and parallel to each other.

36. Prove that *"If the diagonals of a quadrilateral bisect each other, then it is a parallelogram"*.

37. Prove that *"A quadrilateral is a parallelogram if a pair of opposite sides is equal and parallel"*.

38. Prove that *"A quadrilateral is a parallelogram if its opposite angles are equal"*.

39. Show that the diagonals of a rhombus are perpendicular to each other.

40. Two parallel lines *l* and *m* are intersected by a transversal *p*. Show that the quadrilateral formed by the bisectors of interior angles is a rectangle.

41. Show that the bisectors of angles of a parallelogram form a rectangle.

42. If the diagonals of a parallelogram are equal, then show that it is a rectangle.

43. Show that if the diagonals of a quadrilateral bisect each other at right angles, then it is a rhombus.

44. Show that the diagonals of a square are equal and bisect each other at right angles.

45. Show that if the diagonals of a quadrilateral are equal and bisect each other at right angles, then it is a square.

46.

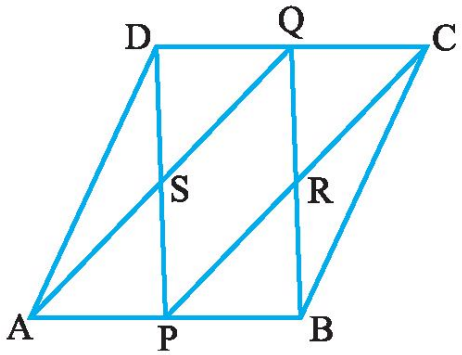

In the adjoining figure, ABCD is a parallelogram in which P and Q are mid-points of opposite sides AB and CD. If AQ intersects DP at S and BQ intersects CP at R, show that:

(i) APCQ is a parallelogram.

(ii) DPBQ is a parallelogram.

(iii) PSQR is a parallelogram.

47. The angles of quadrilateral are in the ratio 3 : 5 : 9 : 13. Find all the angles of the quadrilateral.

48. Prove that "*The line segment joining the mid-points of two sides of a triangle is parallel to the third side and half of it*".

49. Prove that *"The line drawn through the mid-point of one side of a triangle, parallel to another side bisects the third side"*.

50. Show that if the diagonals of a quadrilateral are equal and bisect each other at right angles, then it is a square.

51. ABCD is a rhombus and P, Q, R and S are the mid-points of the sides AB, BC, CD and DA respectively. Show that the quadrilateral PQRS is a rectangle.

52. ABC is a triangle right angled at C. A line through the mid-point M of hypotenuse AB and parallel to BC intersects AC at D. Show that

(i) D is the mid-point of AC (ii) MD $\perp$ AC

(iii) $CM = MA = \frac{1}{2}AB$

53.

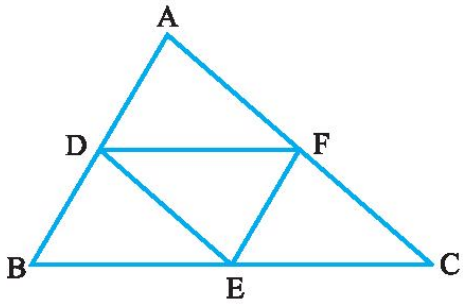

In ΔABC, D, E and F are respectively the mid-points of sides AB, BC and CA. Show that ΔABC is divided into four congruent triangles by joining D, E and F.

54. Prove that the quadrilateral formed by joining the mid-points of the sides of a quadrilateral, in order, is a parallelogram.

55. l, m and n are three parallel lines intersected by transversals p and q such that l, m and n cut off equal intercepts AB and BC on p. Show that l, m and n cut off equal intercepts DE and EF on q.

56.

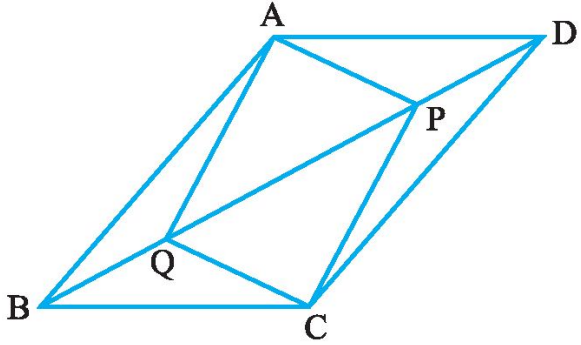

In parallelogram ABCD, two points P and Q are taken on diagonal BD such that DP = BQ. Show that: APCQ is a parallelogram

57.

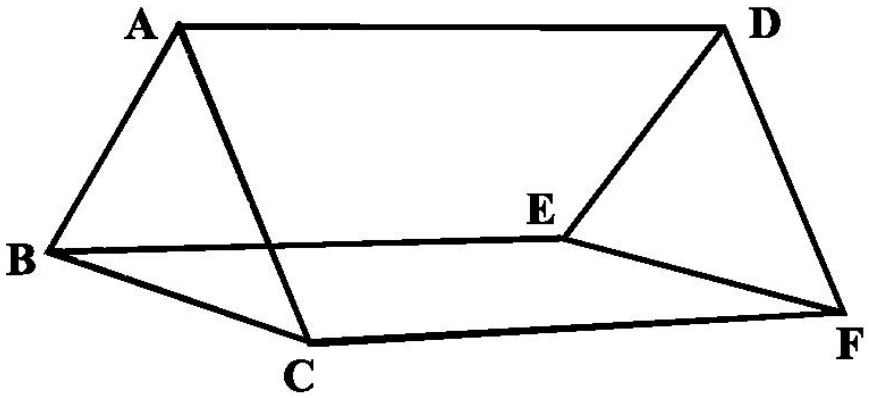

In the below figure, AB || DE, AB = DE, AC || DF and AC = DF. Prove that BC || EF and BC = EF.

58. A square is inscribed in an isosceles right triangle so that the square and the triangle have one angle common. Show that the vertex of the square opposite the vertex of the common angle bisects the hypotenuse.

59. ABCD is a rectangle and P, Q, R and S are mid-points of the sides AB, BC, CD and DA respectively. Show that the quadrilateral PQRS is a rhombus.

60. Show that the line segments joining the mid-points of the opposite sides of a quadrilateral bisect each other.

61. E and F are respectively the mid-points of the non-parallel sides AD and BC of a trapezium ABCD. Prove that EF || AB and $EF = \frac{1}{2}(AB + CD)$

62. Prove that the quadrilateral formed by the bisectors of the angles of a parallelogram is a rectangle.

63. P and Q are points on opposite sides AD and BC of a parallelogram ABCD such that PQ passes through the point of intersection O of its diagonals AC and BD. Show that PQ is bisected at O.

64. ABCD is a rectangle in which diagonal BD bisects ∠B. Show that ABCD is a square.

65. D, E and F are respectively the mid-points of the sides AB, BC and CA of a triangle ABC. Prove that by joining these mid-points D, E and F, the triangles ABC is divided into four congruent triangles.

66. Prove that the line joining the mid-points of the diagonals of a trapezium is parallel to the parallel sides of the trapezium.

67. P is the mid-point of the side CD of a parallelogram ABCD. A line through C parallel to PA intersects AB at Q and DA produced at R. Prove that DA = AR and CQ = QR.

68. E is the mid-point of a median AD of ⊗ABC and BE is produced to meet AC at F. Show that $AF = \frac{1}{3}$ AC

69. Show that the quadrilateral formed by joining the mid-points of the consecutive sides of a square is also a square.

70. In a parallelogram ABCD, AB = 10 cm and AD = 6 cm. The bisector of ∠A meets DC in E. AE and BC produced meet at F. Find the length of CF.

71. P, Q, R and S are respectively the mid-points of the sides AB, BC, CD and DA of a quadrilateral ABCD in which AC = BD. Prove that PQRS is a rhombus.

72. P, Q, R and S are respectively the mid-points of the sides AB, BC, CD and DA of a quadrilateral ABCD such that AC ⊥ BD. Prove that PQRS is a rectangle.

73. P, Q, R and S are respectively the mid-points of sides AB, BC, CD and DA of quadrilateral ABCD in which AC = BD and AC ⊥ BD. Prove that PQRS is a square.

74. A diagonal of a parallelogram bisects one of its angles. Show that it is a rhombus. P and Q are the mid-points of the opposite sides AB and CD of a parallelogram

75. In quadrilateral ABCD. AQ intersects DP at S and BQ intersects CP at R. Show that PRQS is a parallelogram.

76. ABCD is a quadrilateral in which AB || DC and AD = BC. Prove that ∠A = ∠B and ∠C = ∠D.

77. ABC is a triangle. D is a point on AB such $AD = \frac{1}{4}$ AB and E is a point on AC such that $AE = \frac{1}{4}$ AC. Prove that $DE = \frac{1}{4}$ BC.

78. Let ABC be an isosceles triangle in which AB = AC. If D, E, F be the midpoints of the sides BC, CA and AB respectively, show that the segment AD and EF bisect each other at right angles.

79. Prove that the line segment joining the mid-points of the diagonals of a trapezium is parallel to each of the parallel sides and is equal to half the difference of these sides.

80. P is the midpoint of side AB of a parallelogram ABCD. A line through B parallel to PD meets DC at Q and AD produced at R. Prove that (i) AR = 2BC (ii) BR = 2BQ.

MCQ WORKSHEET-I
CLASS IX: CHAPTER – 9
AREAS OF ||^{gms} AND TRIANGLES

1. *Parallelograms on the same base and between the same parallels are _____ in area.*
(a) half (b) one third (c) one fourth (d) equal

2. If a triangle and a parallelogram are on the same base and between the same parallels, then prove that the area of the triangle is _____ of the area of the parallelogram.
(a) half (b) one third (c) one fourth (d) equal

3.

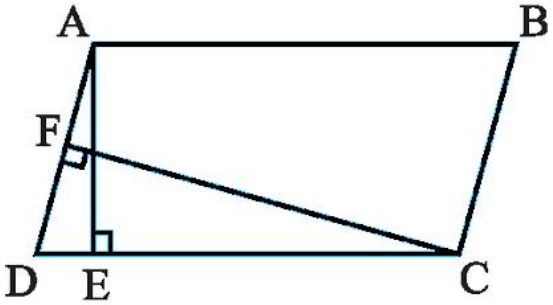

In the below Fig., ABCD is a parallelogram, AE ⊥ DC and CF ⊥ AD. If AB = 16 cm, AE = 8 cm and CF = 10 cm, find AD.
(a) 10.8 (b) 11.8 (c) 12.8 (d) 13.8

4. In the above Fig., ABCD is a parallelogram, AE ⊥ DC and CF ⊥ AD. If AD = 9 cm, CF = 4 cm and DC = 12 cm, find AE.
(a) 3 cm (b) 6 cm (c) 9 cm (d) 2 cm

5. In the above Fig., ABCD is a parallelogram, AE ⊥ DC and CF ⊥ AD. If AD = 5 cm, CF = 8 cm and AE = 4 cm, find AB.
(a) 10 cm (b) 20 cm (c) 9 cm (d) 12 cm

6. If E,F,G and H are respectively the mid-points of the sides of a parallelogram ABCD, then ar (EFGH) =
(a) ar(ABCD) (b) $\frac{1}{2}$ ar(ABCD) (c) $\frac{1}{3}$ ar(ABCD) (d) $\frac{1}{4}$ ar(ABCD)

7.

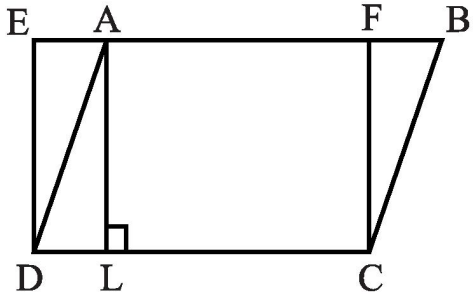

In the below Fig., ABCD is a parallelogram and EFCD is a rectangle, then ar (EFGH) =
(a) ar(ABCD) (b) $\frac{1}{2}$ ar(ABCD) (c) $\frac{1}{3}$ ar(ABCD) (d) $\frac{1}{4}$ ar(ABCD)

8. *Two triangles on the same base (or equal bases) and between the same parallels are _____ in area.*
(a) half (b) one third (c) one fourth (d) equal

9. A median of a triangle divides it into two triangles of _____ areas.
(a) half (b) one third (c) one fourth (d) equal

10. Area of a triangle is _____ the product of its base and the corresponding altitude.
(a) half (b) one third (c) one fourth (d) equal

11. Area of a parallelogram is _____ the product of its base and the corresponding altitude.
(a) half (b) one third (c) one fourth (d) equal

12. The area of a rhombus, the lengths of whose diagonals are 16 cm and 24 cm respectively, is
(a) 192 cm^2 (b) 120 cm^2 (c) 384 cm^2 (d) none of these

13. The area of a trapezium whose parallel sides are 9 cm and 6 cm and the distance between these sides is 8 cm is
(a) 92 cm^2 (b) 120 cm^2 (c) 60 cm^2 (d) none of these

14.

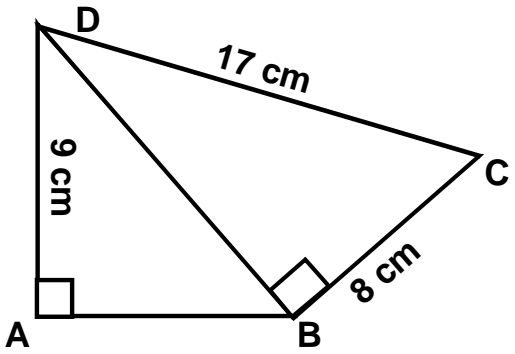

The area of a below quadrilateral is
(a) 112 cm^2 (b) 120 cm^2 (c) 114 cm^2 (d) none of these

15.

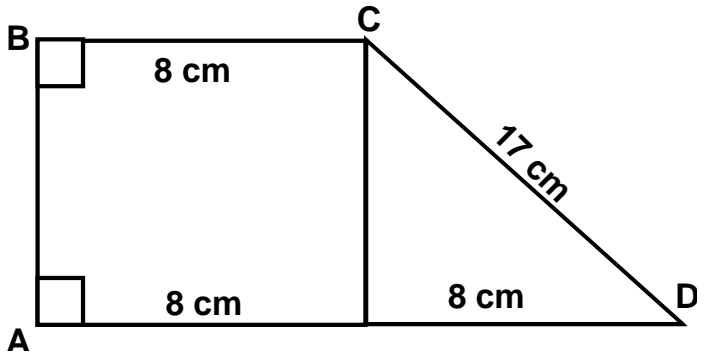

The area of a below quadrilateral is
(a) 150 cm^2 (b) 180 cm^2 (c) 100 cm^2 (d) none of these

MCQ WORKSHEET-II
CLASS IX: CHAPTER – 9
AREAS OF ||^{gms} AND TRIANGLES

1. D, E and F are respectively the mid-points of the sides BC, CA and AB of a ΔABC, then ar (DEF)

(a) ar(ABC) (b) $\frac{1}{2}$ ar(ABC) (c) $\frac{1}{3}$ ar(ABC) (d) $\frac{1}{4}$ ar(ABC)

2. D, E and F are respectively the mid-points of the sides BC, CA and AB of a ΔABC, then ar (BDEF)

(a) ar(ABC) (b) $\frac{1}{2}$ ar(ABC) (c) $\frac{1}{3}$ ar(ABC) (d) $\frac{1}{4}$ ar(ABC)

3. In a triangle ABC, E is the mid-point of median AD, then ar (BED) =

(a) ar(ABC) (b) $\frac{1}{2}$ ar(ABC) (c) $\frac{1}{3}$ ar(ABC) (d) $\frac{1}{4}$ ar(ABC)

4. In ΔABC, E is any point on median AD then ar (ABE) =

(a) ar(ACE) (b) $\frac{1}{2}$ ar(ACE) (c) $\frac{1}{3}$ ar(ACE) (d) $\frac{1}{4}$ ar(ACE)

5. ABC and ABD are two triangles on the same base AB. If line- segment CD is bisected by AB at O then ar(ABC) =

(a) ar(ABD) (b) $\frac{1}{2}$ ar(ABD) (c) $\frac{1}{3}$ ar(ABD) (d) $\frac{1}{4}$ ar(ABD)

6.

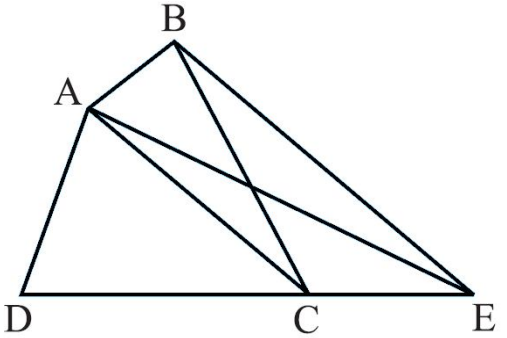

In Fig. ABCD is a quadrilateral and BE || AC and also BE meets DC produced at E then the area of ΔADE is _____ to the area of the quadrilateral ABCD.

(a) half (b) one third (c) one fourth (d) equal

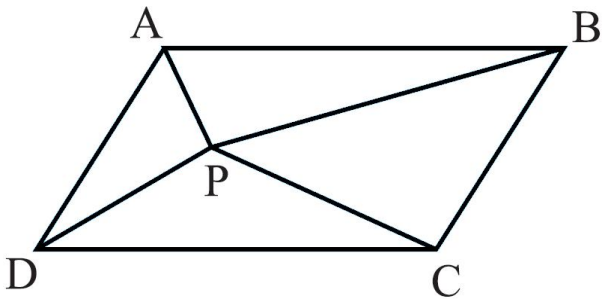

7. In the above sided Fig, P is a point in the interior of a parallelogram ABCD then ar (APB) + ar (PCD) =

(a) ar(ABCD) (b) $\frac{1}{2}$ ar(ABCD) (c) $\frac{1}{3}$ ar(ABCD) (d) $\frac{1}{4}$ ar(ABCD)

8. In Fig, PQRS and ABRS are parallelograms and X is any point on side BR then ar (AX S) =

(a) ar(PQRS) (b) $\frac{1}{2}$ ar(PQRS) (c) $\frac{1}{3}$ ar(PQRS) (d) $\frac{1}{4}$ ar(PQRS)

9. In Fig, PQRS and ABRS are parallelograms and X is any point on side BR then ar (ABRS) =

(a) ar(PQRS) (b) $\frac{1}{2}$ ar(PQRS) (c) $\frac{1}{3}$ ar(PQRS) (d) $\frac{1}{4}$ ar(PQRS)

10. P and Q are any two points lying on the sides DC and AD respectively of a parallelogram ABCD then ar (APB) =

(a) ar(BQC) (b) $\frac{1}{2}$ ar(BQC) (c) $\frac{1}{3}$ ar(BQC) (d) $\frac{1}{4}$ ar(BQC)

11.

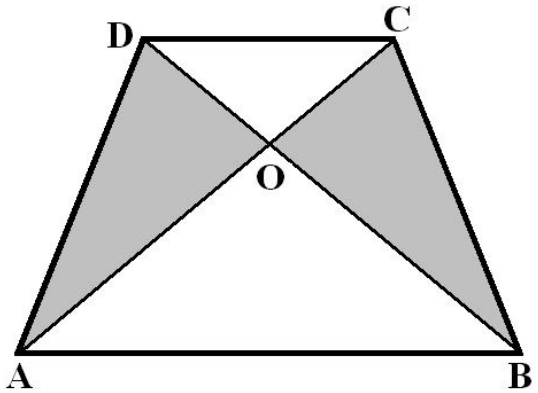

In the below figure, ABCD is trapezium in which AB || DC and its diagonals AC and BD intersect at O then ar(AOD) =

(a) ar(BOC) (b) $\frac{1}{2}$ ar(BOC) (c) $\frac{1}{3}$ ar(BOC) (d) $\frac{1}{4}$ ar(BOC)

12.

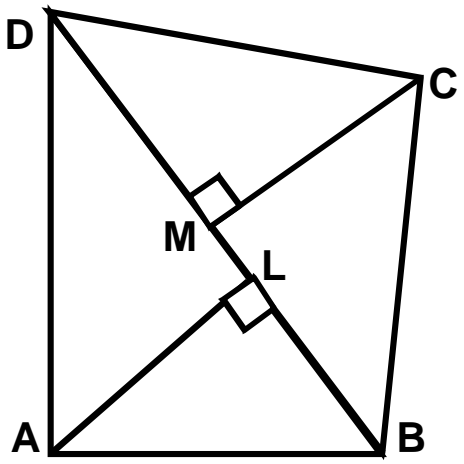

In the adjoining figure, ABCD is a quadrilateral in which diagonal BC = 14 cm. If AL ⊥ BD and CM ⊥ BD such that AL = 8cm and CM = 6 cm, then the area of quadrilateral is

(a) 90 cm^2 (b) 95 cm^2 (c) 98 cm^2 (d) none of these

MCQ WORKSHEET-III
CLASS IX: CHAPTER – 9
AREAS OF ||^{gms} AND TRIANGLES

1. Given figure A and figure B such that area(A) = 20 sq. units and area(B) = 20 sq. units. The
(a) figure A and B are congruent (b) figure A and B are all not congruent.
(c) figure A and B may or may not be congruent (d) none of these.

2. Out of the given figures, mark which are not on the same base but between same parallels

(a)
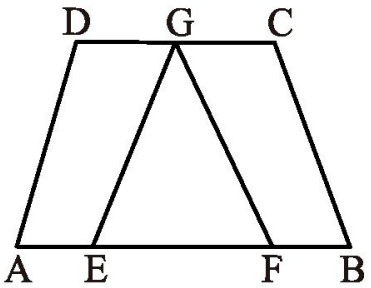

(b)
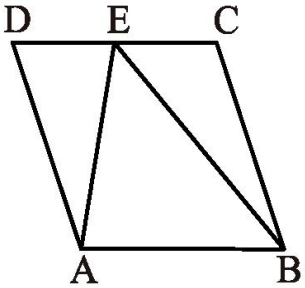

(c)
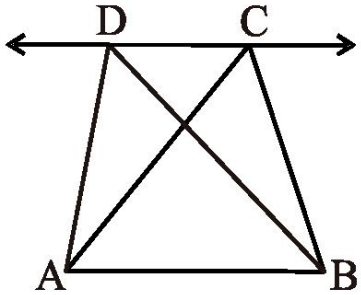

(d) none of these

3.

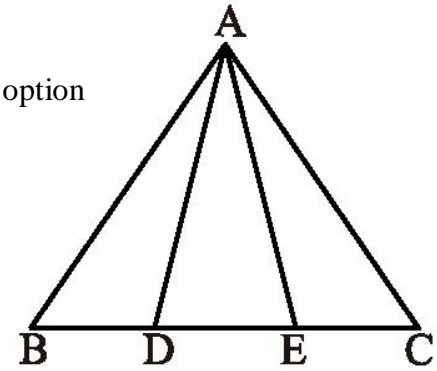

In the given figure, BD = DE = EC. Mark the correct option
(a) ar(ΔABD) = ar(ΔAEC)
(b) ar(ΔDBA) = ar(ΔADC)
(c) ar(ΔADE) = $\frac{1}{3}$ ar(ΔABC)
(d) ar(ΔABE) = $\frac{2}{3}$ ar(ΔABC)

4. ABCDE is a pentagon. A line through B line parallel to AC meet DC produced at F.
(a) ar(ΔACB) = ar(ΔAEC)
(b) ar(ΔABF) = ar(ΔCABF)
(c) ar(ΔACF) = ar(ΔCBF)
(d) ar(ΔABF) = ar(ΔABC)

5.

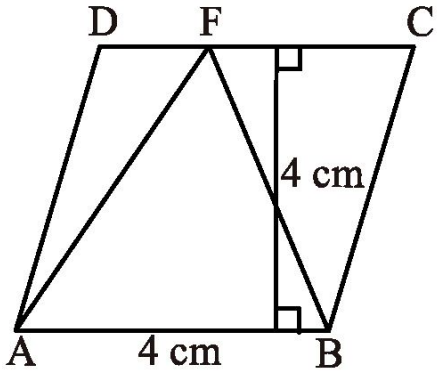

In the below figure, ABCD is a parallelogram, then ar(ΔAFB) is
(a) 16 cm^2 (b) 8 cm^2 (c) 4 cm^2 (d) 2 cm^2

6.

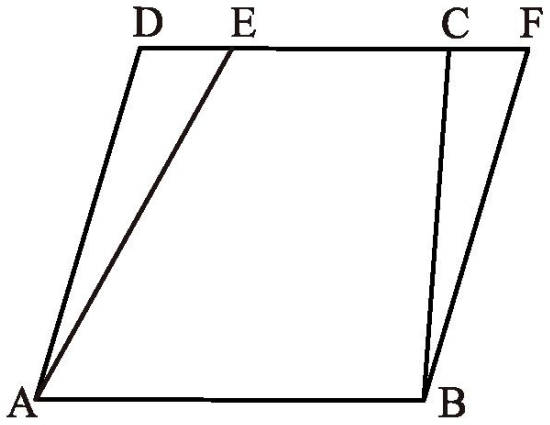

In the given figure, ABCD and ABFE are parallelograms and ar(quad. EABC) = 17 cm^2, ar($||^{gm}$ ABCD) = 25 cm^2 then ar(ΔBCF) is

(a) 4 cm^2 (b) 8 cm^2 (c) 4.8 cm^2 (d) 6 cm^2

7. Given ar(ΔABC) = 32cm^2, AD is median of ΔABC, and BE is median of ΔABD. IF BO is median of ΔABE, the ar(ΔBOE) is

(a) 16 cm^2 (b) 4 cm^2 (c) 2 cm^2 (d) 1 cm^2

8.

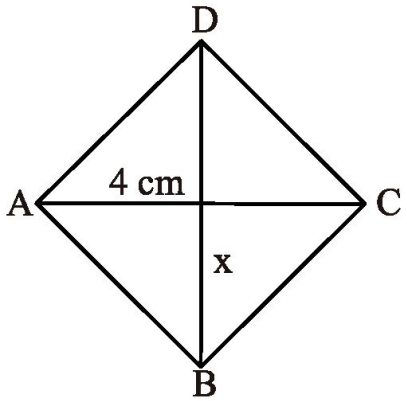

In the given figure, find x, if ABCD is a rhombus and AC = 4cm, ar(ABCD) = 20cm^2.

(a) 4 cm (b) 5 cm (c) 10 cm (d) 2.5 cm

9.

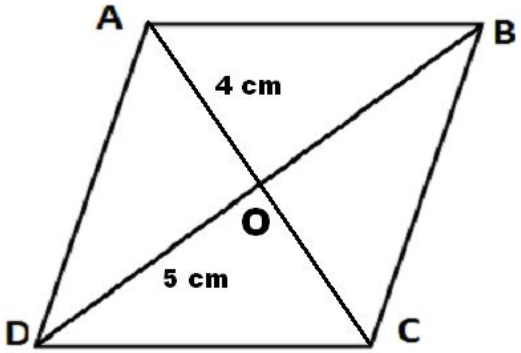

In the given figure, find the area of rhombus ABCD if AO = 4 cm and OD = 5 cm.

A. 40 cm^2 B. 80 cm^2 C. 20 cm^2 D. 10 cm^2

10. The area of rhombus is 120 cm^2 and one of its diagonals is 12 cm then the other diagonal is

A. 5 cm B. 10 cm C. 20 cm D. 12 cm

11. Given in triangle ABC, BE is the median of ΔABC and ar(ΔABE) = 20 cm^2, then ar(ΔABC) =

A. 40 cm^2 B. 80 cm^2 C. 20 cm^2 D. 10 cm^2

12.

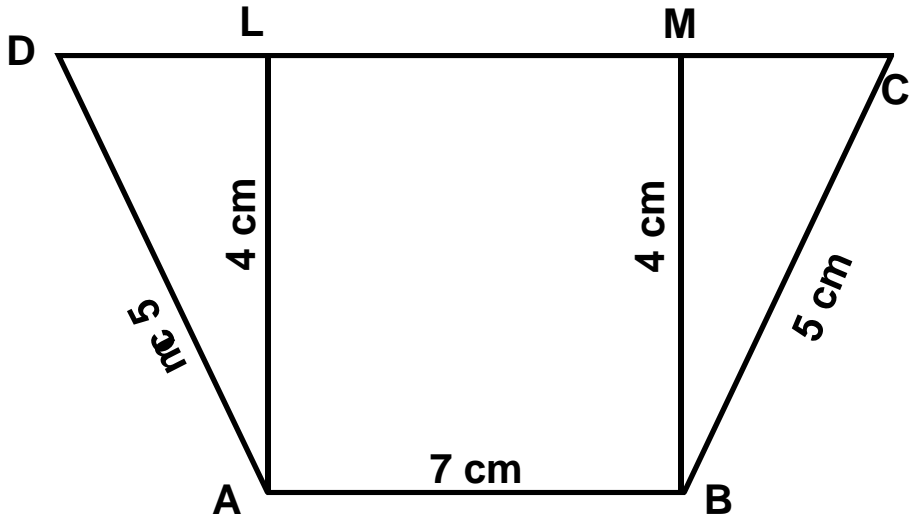

In the adjoining figure, ABCD is a trapezium in which AB || DC; AB = 7 cm; AD = BC = 5 cm and the distance between the parallel lines is 4 cm, then length DC =

A. 15 cm B. 13 cm C. 11 cm D. 12 cm

13. In the above figure, ABCD is a trapezium in which AB || DC; AB = 7 cm; AD = BC = 5 cm and the distance between the parallel lines is 4 cm, then the area of trap.ABCD =

A. 40 cm^2 B. 80 cm^2 C. 20 cm^2 D. 10 cm^2

14.

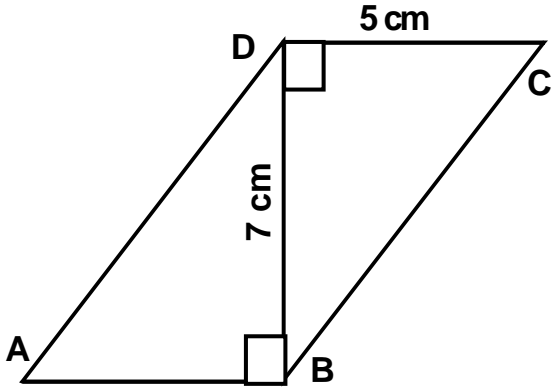

In the below figure, ABCD is a parallelogram; DC = 5 cm; BD = 7 cm, then the area of parallelogram ABCD is

A. 45 cm^2 B. 35 cm^2 C. 25 cm^2 D. 10 cm^2

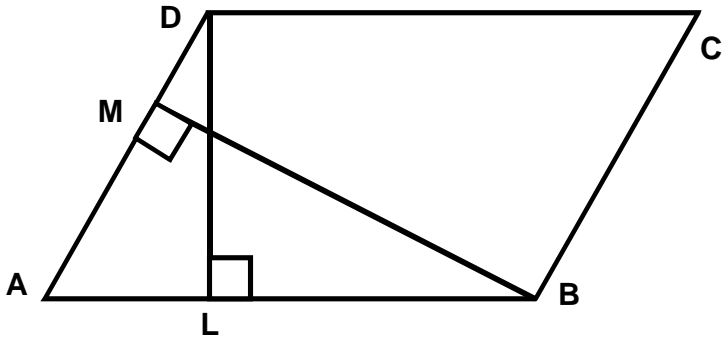

15. In the above figure, ABCD is a parallelogram; AB = 10 cm; BM = 8 cm and DL = 6 cm, then AD =

A. 15 cm B. 13 cm C. 11 cm D. none of these

PRACTICE QUESTIONS
CLASS IX: CHAPTER – 9
AREAS OF $||^{gms}$ AND TRIANGLES

1. ABCD is a parallelogram x and y are midpoints of BC and CD respectively. Prove that ar(ΔAXY) = $\frac{3}{8}$ ($||^{gm}$ABCD)

2. The medians BE and CF of a triangle ABC intersect at G. Prove that ar(ΔGBC) = area of quadrilateral AFGE.

3.

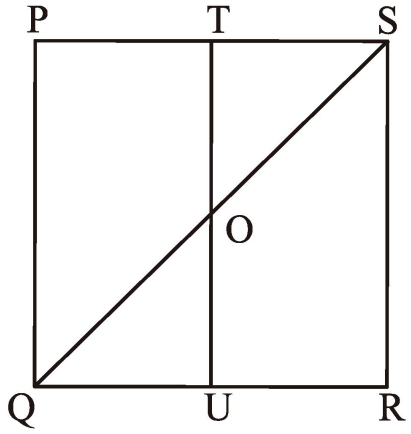

In fig. PQRS is a square and T and U are respectively, the midpoints of PS and QR. Find the area of ΔOTS if PQ = 8cm.

4.

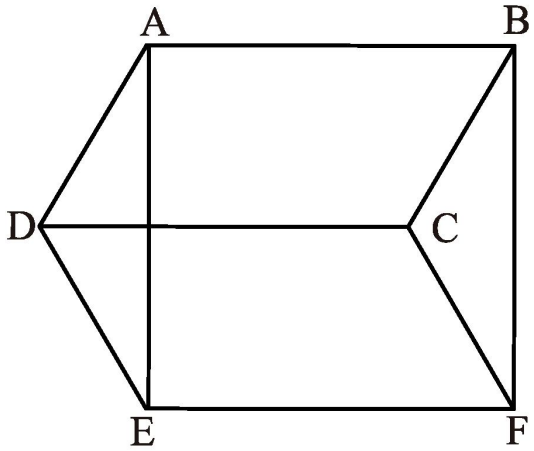

In fig. ABCD, ABFE and CDEF are parallelograms. Prove that ar(ΔADE) = ar(ΔBCF).

5.

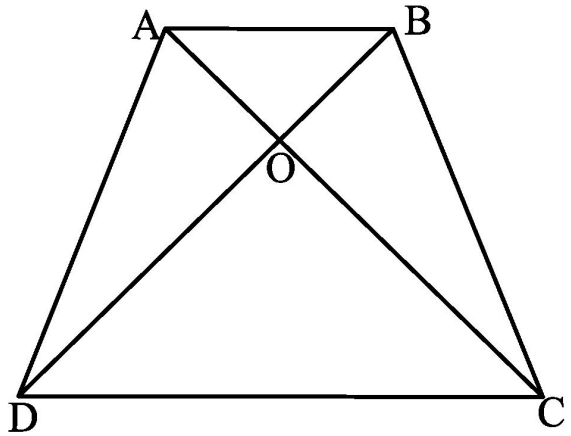

In fig. ABCD is a trapezium in which AB || CD. Prove that area of ΔAOD = area of ΔBOC.

6. The diagonals of parallelogram ABCD intersect at a point O. Through O, a line is drawn to intersect AD at P and BC at Q. Show PQ divides the parallelogram into two parts of equal area.

7.

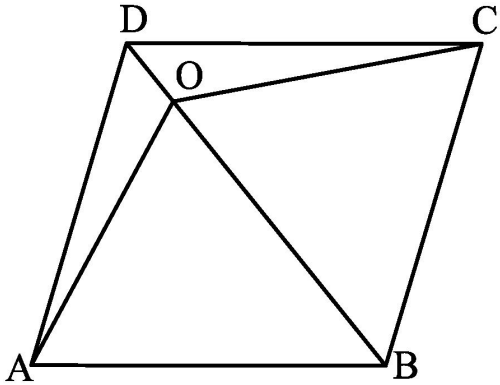

In the fig. O is any point on the diagonal BD of the parallelogram ABCD. Prove that ar(ΔOAB) = ar(ΔOBC).

8. Show that the diagonals of a parallelogram divide it into four triangles of equal area.

9.

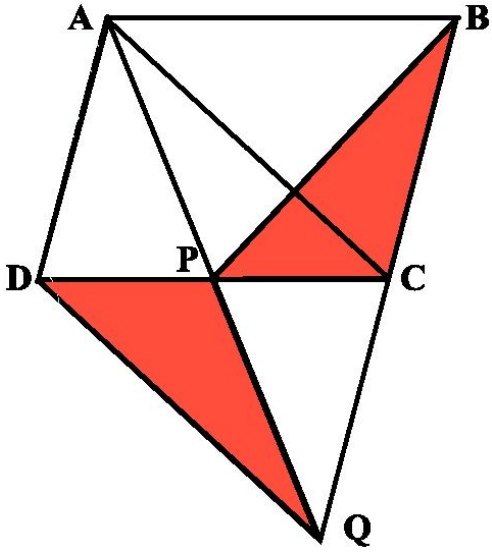

In fig. ABCD is a parallelogram and BC is produced to a point Q such that AD = CQ. If AQ intersects DC at P, show that ar(ΔBPC) = ar(ΔDPQ)

10. Prove that "*Two parallelograms on the same base and between the same parallels are equal in area*".

11. Prove that "*Two triangles on the same base and between the same parallels are equal in area*".

12. Prove that a median of a triangle divides it into two equal parts

13. If a triangle and a parallelogram are on the same base and between the same parallels, then prove that the area of the triangle is equal to half the area of the parallelogram.

14. If E,F,G and H are respectively the mid-points of the sides of a parallelogram ABCD, show that ar (EFGH) = $\frac{1}{2}$ ar (ABCD)

15. Show that the diagonals of a parallelogram divide it into four triangles of equal area.

16. D and E are points on sides AB and AC respectively of ΔABC such that ar (DBC) = ar (EBC). Prove that DE || BC.

17. XY is a line parallel to side BC of a triangle ABC. If BE || AC and CF || AB meet XY at E and F respectively, show that ar (ABE) = ar (ACF)

18.

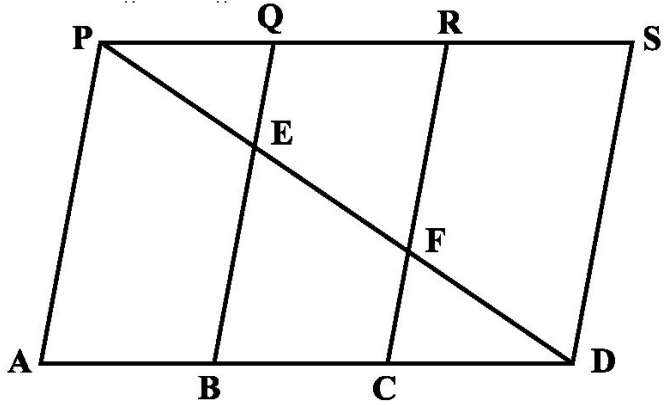

In the below figure PSDA is a parallelogram. Points Q and R are taken on PS such that PQ = QR = RS and PA || QB || RC. Prove that ar (PQE) = ar (CFD).

19.

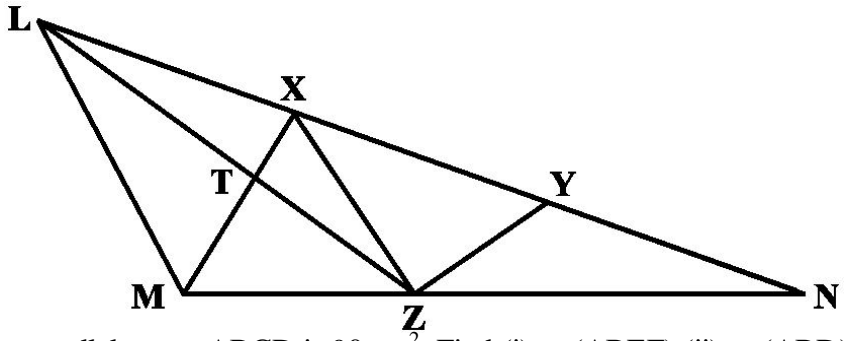

X and Y are points on the side LN of the triangle LMN such that LX = XY = YN. Through X, a line is drawn parallel to LM to meet MN at Z (See Fig. 9.12). Prove that ar (LZY) = ar (MZYX)

20.

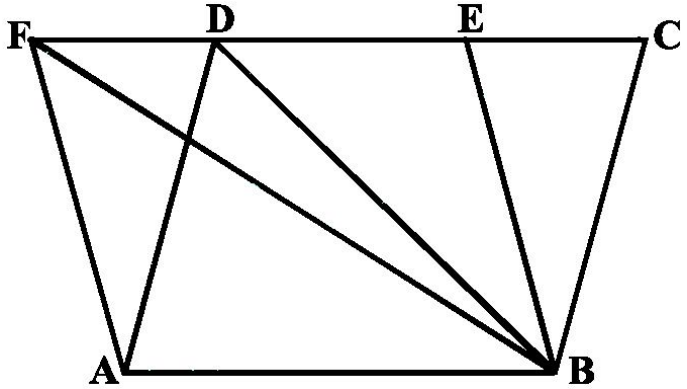

The area of the parallelogram ABCD is 90 cm^2. Find (i) ar (ABEF) (ii) ar (ABD) (iii) ar (BEF).

21.

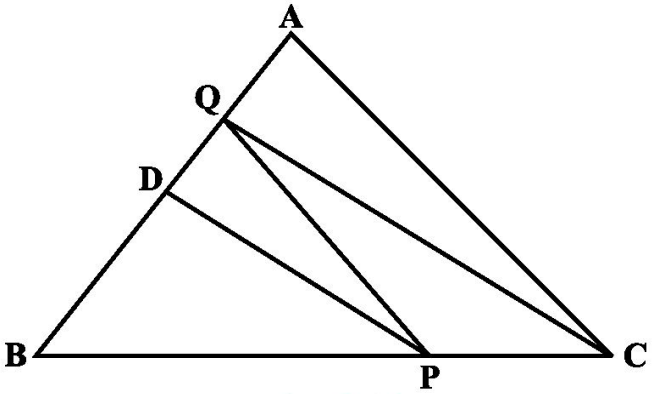

In ΔABC, D is the mid-point of AB and P is any point on BC. If CQ || PD meets AB in Q, then prove that ar (BPQ) = $\frac{1}{2}$ ar (ABC).

22.

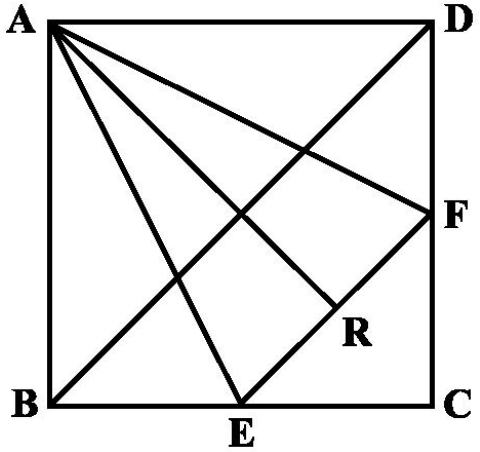

ABCD is a square. E and F are respectively the midpoints of BC and CD. If R is the mid-point of EF, prove that ar (AER) = ar (AFR)

23.

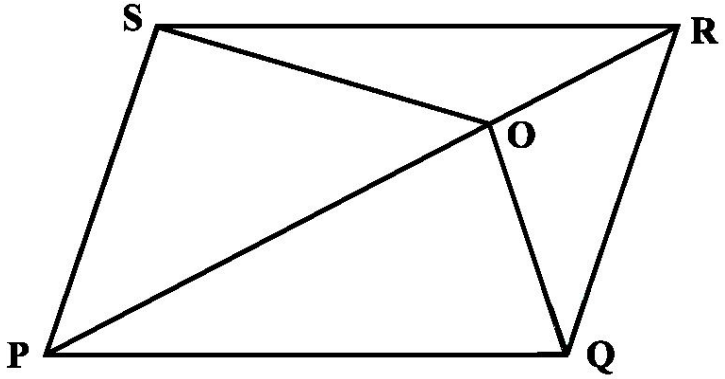

O is any point on the diagonal PR of a parallelogram PQRS. Prove that ar (PSO) = ar (PQO).

24.

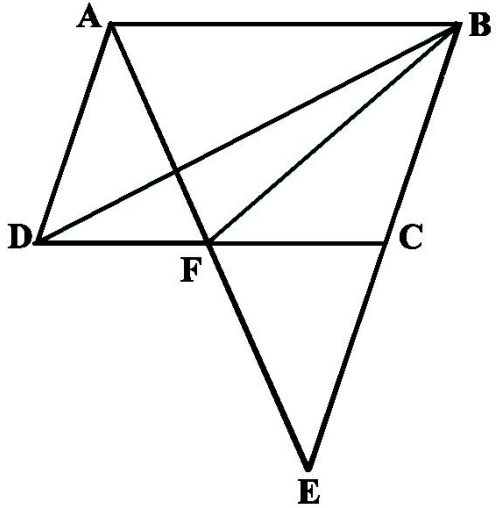

ABCD is a parallelogram in which BC is produced to E such that CE = BC. AE intersects CD at F. If ar (DFB) = 3 cm^2, find the area of the parallelogram ABCD.

25.

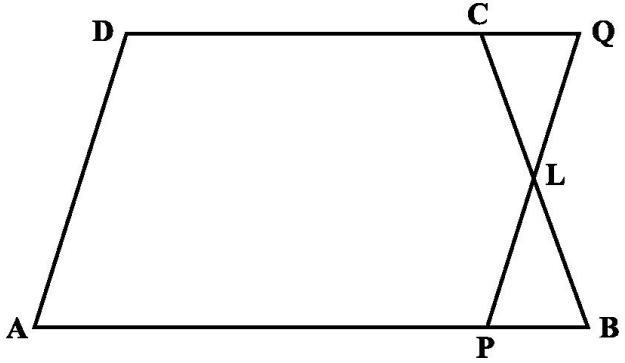

In trapezium ABCD, AB || DC and L is the mid-point of BC. Through L, a line PQ || AD has been drawn which meets AB in P and DC produced in Q. Prove that ar (ABCD) = ar (APQD).

26. If the mid-points of the sides of a quadrilateral are joined in order, prove that the area of the parallelogram so formed will be half of the area of the given quadrilateral.

27.

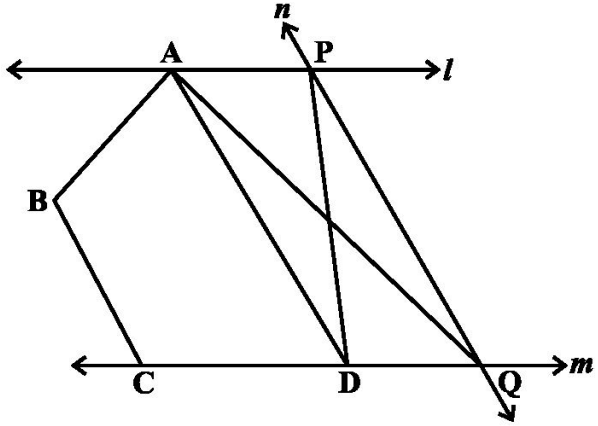

In the below figure, l, m, n, are straight lines such that $l \parallel m$ and n intersects l at P and m at Q. ABCD is a quadrilateral such that its vertex A is on l. The vertices C and D are on m and AD $\parallel n$. Show that ar (ABCQ) = ar (ABCDP)

28.

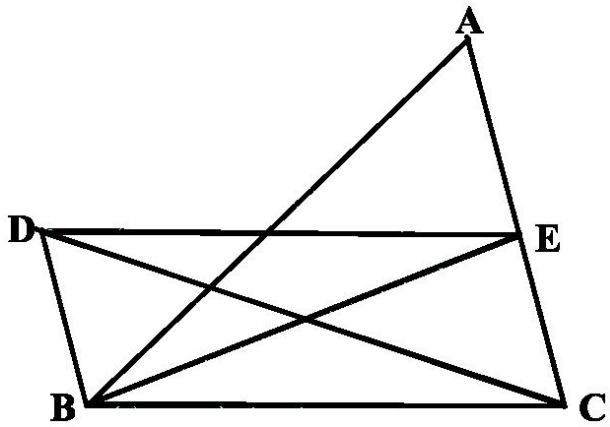

In the below figure, BD || CA E is mid-point of CA and BD = $\frac{1}{2}$ CA.

Prove that ar(ABC) = 2ar(DBC)

29.

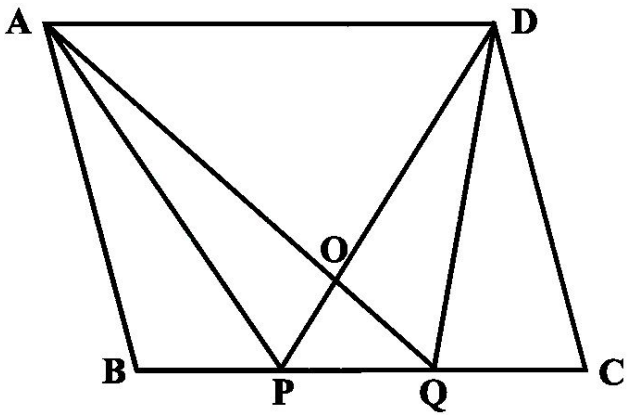

In the below figure, ABCD is a parallelogram. Points P and Q on BC trisects BC in three equal parts. Prove that ar (APQ) = ar (DPQ) = $\frac{1}{6}$ ar(ABCD)

30. A point E is taken on the side BC of a parallelogram ABCD. AE and DC are produced to meet at F. Prove that ar (ADF) = ar (ABFC)

31. The diagonals of a parallelogram ABCD intersect at a point O. Through O, a line is drawn to intersect AD at P and BC at Q. Show that PQ divides the parallelogram into two parts of equal area.

32.

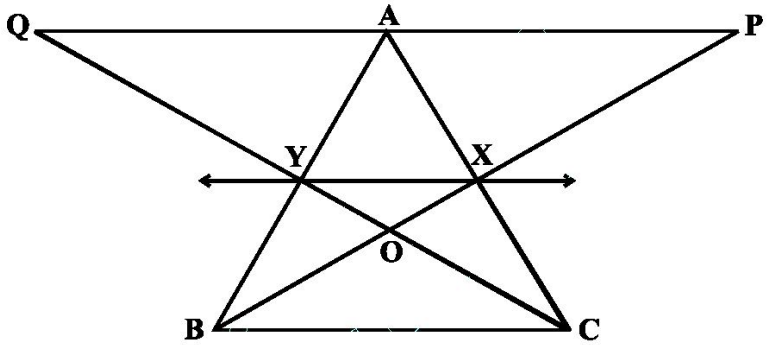

In the below figure, X and Y are the mid-points of AC and AB respectively, QP || BC and CYQ and BXP are straight lines. Prove that ar (ABP) = ar (ACQ).

33. Parallelogram ABCD and rectangle ABEF are on the same base AB and have equal areas. Show that the perimeter of the parallelogram is greater than that of the rectangle.

34.

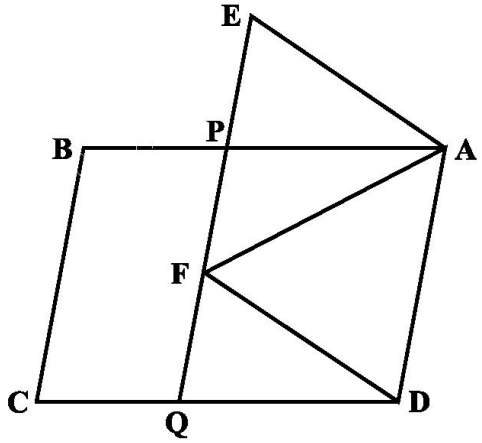

In the below figure, ABCD and AEFD are two parallelograms. Prove that ar (PEA) = ar (QFD)

35.

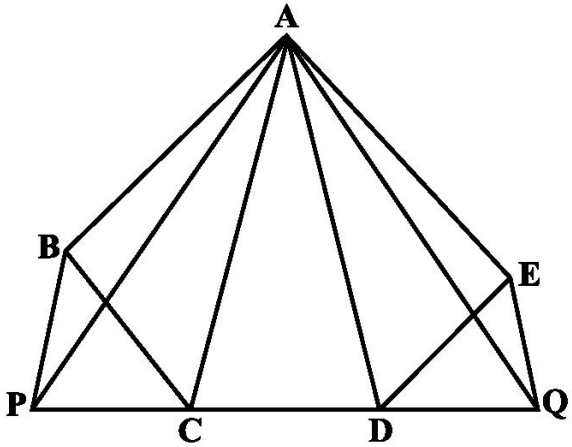

In the below figure, ABCDE is any pentagon. BP drawn parallel to AC meets DC produced at P and EQ drawn parallel to AD meets CD produced at Q. Prove that ar (ABCDE) = ar (APQ)

36.

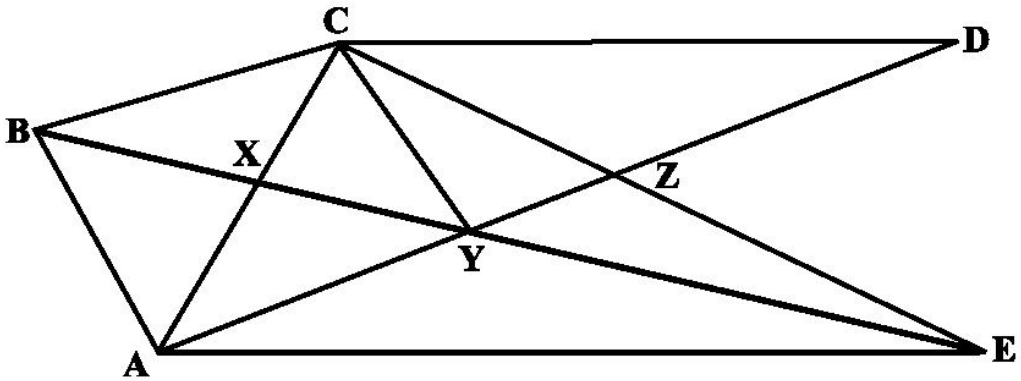

In the below figure, CD || AE and CY || BA. Prove that ar (CBX) = ar (AXY)

37.

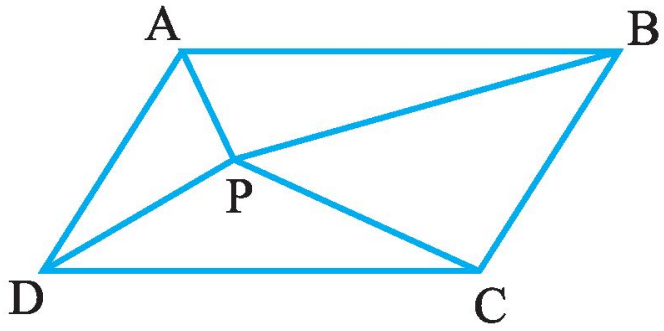

In fig. P is a point in the interior of a parallelogram ABCD. Show that

(i) ar (APB) + ar (PCD) = $\frac{1}{2}$ ar (ABCD)

(ii) ar (APD) + ar (PBC) = ar (APB) + ar (PCD)

38.

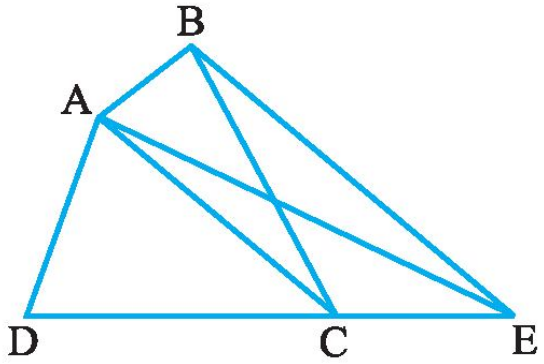

In Fig. ABCD is a quadrilateral and BE || AC and also BE meets DC produced at E. Show that area of ΔADE is equal to the area of the quadrilateral ABCD.

39. Diagonals AC and BD of a trapezium ABCD with AB || DC intersect each other at O. Prove that ar (AOD) = ar (BOC).

40. Diagonals AC and BD of a quadrilateral ABCD intersect each other at O such that ar (AOD) = ar (BOC). Prove that ABCD is a trapezium.

41. ABCD is a trapezium with AB || DC. A line parallel to AC intersects AB at X and BC at Y. Prove that ar (ADX) = ar (ACY).

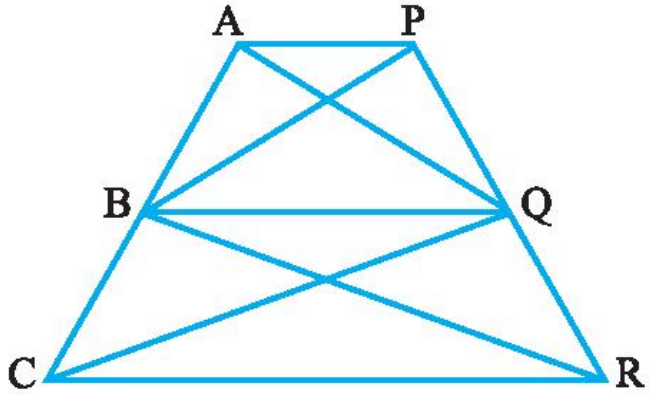

42. In the above Fig. AP || BQ || CR. Prove that ar (AQC) = ar (PBR).

43. Diagonals AC and BD of a quadrilateral ABCD intersect at O in such a way that ar (AOD) = ar (BOC). Prove that ABCD is a trapezium.

44. The medians BE and CF of a triangle ABC intersect at G. Prove that the area of ΔGBC = area of the quadrilateral AFGE.

45. Diagonals AC and BD of a quadrilateral ABCD intersect each other at P. Show that ar (APB) × ar (CPD) = ar (APD) × ar (BPC).

46. ABCD is a trapezium in which AB || DC, DC = 30 cm and AB = 50 cm. If X and Y are, respectively the mid-points of AD and BC, prove that ar (DCYX) = $\frac{7}{9}$ ar (XYBA)

47. In ΔABC, if L and M are the points on AB and AC, respectively such that LM || BC. Prove that ar (LOB) = ar (MOC)

48. If the medians of a ΔABC intersect at G, show that

ar (AGB) = ar (AGC) = ar (BGC) = $\frac{1}{3}$ ar (ABC)

49. Prove that the area of rhombus is equal to half the rectangle contained by its diagonals.

50. A point O inside a rectangle ABCD is joined to the vertices. Prove that the sum of the areas of a pair of opposite triangles so formed is equal to the sum of the other pair of triangles.

51. The medians BE and CF of a triangle ABC intersect at G. Prove that area of ΔGBC = area of quadrilateral AFGE.

52. A villager Itwaari has a plot of land of the shape of a quadrilateral. The Gram Panchayat of the village decided to take over some portion of his plot from one of the corners to construct a Health Centre. Itwaari agrees to the above proposal with the condition that he should be given equal amount of land in lieu of his land adjoining his plot so as to form a triangular plot. Explain how this proposal will be implemented.

53. P and Q are respectively the mid-points of sides AB and BC of a triangle ABC and R is the mid-point of AP, show that

(i) ar (PRQ) = $\frac{1}{2}$ ar (ARC) (ii) ar (RQC) = $\frac{3}{8}$ ar (ABC) (iii) ar (PBQ) = ar (ARC)

54. A quadrilateral ABCD is such that the diagonal BD divides its area in two equal parts. Prove that BD bisects AC.

55. D, E and F are respectively the mid-points of the sides BC, CA and AB of a . ABC. Show that

(i) BDEF is a parallelogram. (ii) ar (DEF) = $\frac{1}{4}$ ar (ABC) (iii) ar (BDEF) = $\frac{1}{2}$ ar (ABC).

MCQ WORKSHEET-I
CLASS IX: CHAPTER – 10
CIRCLES

1. The centre of a circle lies in _____ of the circle.
(a)exterior (b) interior (c) boundary (d) none of these

2. A point, whose distance from the centre of a circle is greater than its radius lies in of the circle.
(a)exterior (b) interior (c) boundary (d) none of these

3. The longest chord of a circle is a _____ of the circle.
(a) diameter (b) semicircle (c) chord (d) sector

4. Segment of a circle is the region between an arc and _____ of the circle.
(a) diameter (b) semicircle (c) chord (d) sector

5. A circle divides the plane, on which it lies, in parts.
(a) two (b) three (c) four (d) five

6. *Equal chords of a circle subtend _____angles at the centre.*
(a) half (b) one third (c) one fourth (d) equal

7. *If the angles subtended by the chords of a circle at the centre are equal, then the chords are _____.*
(a) half (b) one third (c) one fourth (d) equal

8. *The perpendicular from the centre of a circle to a chord _____ the chord.*
(a) trisect (b) bisect (c) coincide (d) none of these.

9. *The line drawn through the centre of a circle to _____ a chord is perpendicular to the chord.*
(a) trisect (b) bisect (c) coincide (d) none of these.

10. *There is one and only one circle passing through _____ given non-collinear points.*
(a) two (b) three (c) four (d) five

11. *Chords equidistant from the centre of a circle are _____ in length.*
(a) half (b) one third (c) one fourth (d) equal

12. *The angle subtended by an arc at the centre is _____ the angle subtended by it at any point on the remaining part of the circle.*
(a) half (b) double (c) triple (d) equal

13. *Angles in the same segment of a circle are equal.*
(a) half (b) double (c) triple (d) equal

14. *The sum of either pair of opposite angles of a cyclic quadrilateral is _____.*
(a) 180º. (b) 360º (c) 90º (d) none of these

15. *If the sum of a pair of opposite angles of a quadrilateral is _____, the quadrilateral is cyclic.*
(a) 180º. (b) 360º (c) 90º (d) none of these

MCQ WORKSHEET-II
CLASS IX: CHAPTER – 10
CIRCLES

1. The length of a chord of circle of radius 10 cm is 12 cm. Determine the distance of the chord from the centre
(a) 8 cm (b) 7 cm (c) 6 cm (d) 5 cm

2. The length of a chord of circle is 4 cm. If its perpendicular distance from the centre is 1.5 cm, determine the radius of the circle.
(a) 2.5 cm (b) 1.5 cm (c) 6 cm (d) 5 cm

3. The radius of the circle is 5 cm and distance of the chord from the centre of the circle is 4 cm. Find the length of the chord.
(a) 8 cm (b) 7 cm (c) 6 cm (d) 5 cm

4. Find the length of a chord, which is at a distance of 24 cm from the centre of a circle whose diameter is 50 cm.
(a) 12 cm (b) 14 cm (c) 16 cm (d) 15 cm

5. Two points A and B are 16 cm apart. A circle with radius 17 cm is drawn to pass through these points. Find the distance of AB from the centre of the circle.
(a) 12 cm (b) 14 cm (c) 16 cm (d) 15 cm

6. If the length of a chord of a circle at a distance of 5 cm from the centre of the circle is 24 cm, find the radius of the circle.
(a) 13 cm (b) 14 cm (c) 16 cm (d) 15 cm

7. A chord 6 cm long is drawn in a circle with a diameter equal to 10 cm. Find its perpendicular distance from the centre.
(a) 4 cm (b) 7 cm (c) 6 cm (d) 5 cm

8. If the length of a chord of a circle at a distance of 24 cm from the centre of the circle is 36 cm, find the length of the greatest chord of the circle.
(a) 80 cm (b) 70 cm (c) 60 cm (d) 50 cm

9. AB is a chord of the circle with centre O and radius 13 cm. If OM $\perp$ AB and OM =5 cm, find th length of the chord AB.
(a) 24 cm (b) 27 cm (c) 26 cm (d) 25 cm

10. A chord of a circle of radius 7.5 cm with centre O is of length 9 cm. Find the its distance from the centre.
(a) 4 cm (b) 7 cm (c) 6 cm (d) 5 cm

11. Two circles of radii 5 cm and 3 cm intersect at two points and the distance between their centres is 4 cm. Find the length of the common chord.
(a) 4 cm (b) 7 cm (c) 6 cm (d) 5 cm

12. In a circle of radius 25 cm, AB and AC are two chords, such that AB = AC = 30 cm . Find the length of the chord.
(a) 40 cm (b) 48 cm (c) 60 cm (d) 50 cm

MCQ WORKSHEET-III
CLASS IX: CHAPTER – 10
CIRCLES

1.

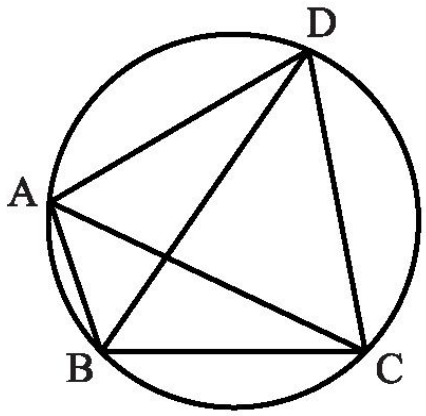

In below Fig, ABCD is a cyclic quadrilateral in which AC and BD are its diagonals. If ∠ DBC = 55° and ∠BAC = 45°, find ∠BCD.

(a) 80º (b) 60º (c) 90º (d) none of these

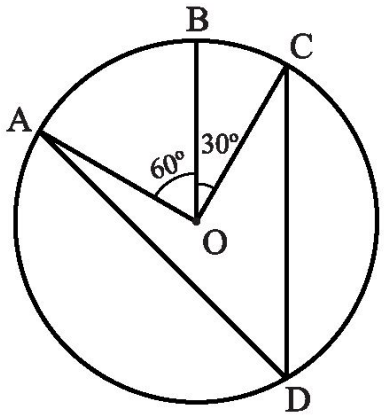

2. In above sided Fig, A,B and C are three points on a circle with centre O such that ∠BOC = 30° and ∠AOB = 60°. If D is a point on the circle other than the arc ABC, find ∠ADC.

(a) 45º (b) 60º (c) 90º (d) none of these

3. A chord of a circle is equal to the radius of the circle. Find the angle subtended by the chord at a point on the minor arc

(a) 150^0 (b) 30º (c) 60º (d) none of these

4. A chord of a circle is equal to the radius of the circle. Find the angle subtended by the chord at a point on the major arc.

(a) 150^0 (b) 30º (c) 60º (d) none of these

5.

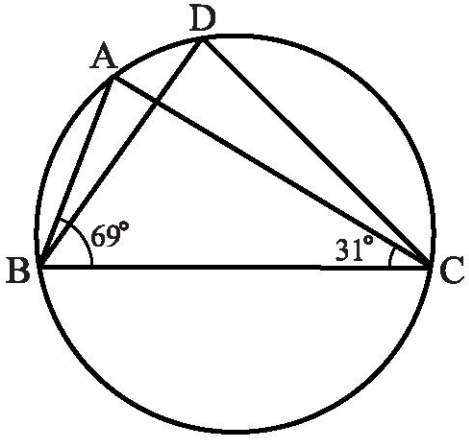

In the below Fig., ∠ABC = 69°, ∠ACB = 31°, find ∠BDC.

(a) 80º (b) 60º (c) 90º (d) 100^0

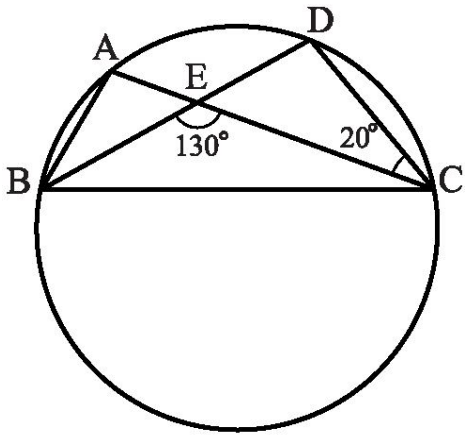

6. In the above sided Fig., A, B, C and D are four points on a circle. AC and BD intersect at a point E such that ∠BEC = 130° and ∠ECD = 20°. Find ∠BAC.

(a) 110º (b) 150º (c) 90º (d) 100^0

7. ABCD is a cyclic quadrilateral whose diagonals intersect at a point E. If ∠DBC = 70°, ∠BAC is 30°, find ∠BCD.

(a) 80º (b) 60º (c) 90º (d) 100^0

8. ABCD is a cyclic quadrilateral. If ∠BCD = 100°, ∠ABD is 30°, find ∠ABD.
(a) 80º (b) 60º (c) 90º (d) 70^0

9. ABCD is a cyclic quadrilateral. If ∠DBC= 80°, ∠BAC is 40°, find ∠BCD.
(a) 80º (b) 60º (c) 90º (d) 70^0

10. ABCD is a cyclic quadrilateral in which BC is parallel to AD, ∠ADC = 110^0 and ∠BAC = 50^0. Find ∠DAC
(a) 80º (b) 60º (c) 90º (d) 170^0

11.

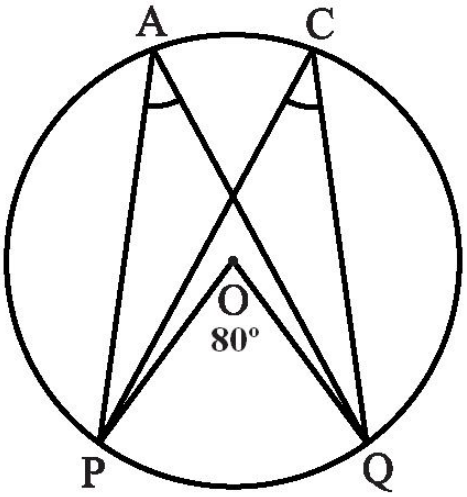

In the below figure, ∠POQ= 80^0, find ∠PAQ
(a) 80º (b) 40º (c) 100º (d) none of these

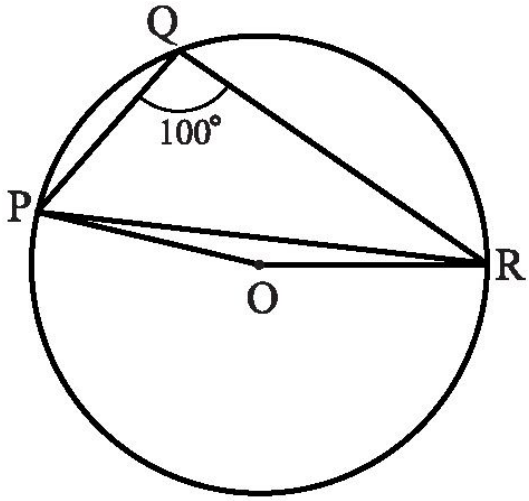

12. In the above figure, ∠PQR = 100°, where P, Q and R are points on a circle with centre O. Find ∠OPR.
(a) 80º (b) 40º (c) 10º (d) none of these

MCQ WORKSHEET-IV
CLASS IX: CHAPTER – 10
CIRCLES

1. Distance of chord AB from the centre is 12 cm and length of the chord is 10 cm. Then diameter of the circle is

A. 26 cm B. 13 cm C. $\sqrt{244}$ cm D. 20 cm

2. Two circles are drawn with side AB and AC of a triangle ABC as diameters. Circles intersect at a point D, Then

A. $\angle ADB$ and $\angle ADC$ are equal B. $\angle ADB$ and $\angle ADC$ are compementary

C. Points B, D, C are collinear D. none of these

3. The region between a chord and either of the arcs is called

A. an arc B. a sector C. a segment D. a semicircle

4. A circle divides the plane in which it lies, including circle in

A. 2 parts B. 3 parts C. 4 parts D. 5 parts

5. If diagonals of a cyclic quadrilateral are the diameters of a circle through the vertices of a quadrilateral, then quadrilateral is a

A. parallelogram B. square C. rectangle D. trapezium

6. Given three non collinear points, then the number of circles which can be drawn through these three points are

A. one B. zero C. two D. infinite

Distance of chord AB from the centre is 12 cm and length of the chord is 10cm. Then diameter of the circle is

7. In a circle with centre O, AB and CD are two diameters perpendicular to each other. The length of chord AC is

A. 2 AB B. $\sqrt{2}$ AB C. $\frac{1}{2}$AB D. $\frac{1}{\sqrt{2}}$AB

8. If AB is a chord of a circle, P and Q are the two points on the circle different from A and B, then

A. $\angle APB = \angle AQB$

B. $\angle APB + \angle AQB = 180^\circ$

C. $\angle APB + \angle AQB = 90^\circ$

D. $\angle APB + \angle AQB = 180^\circ$

9.

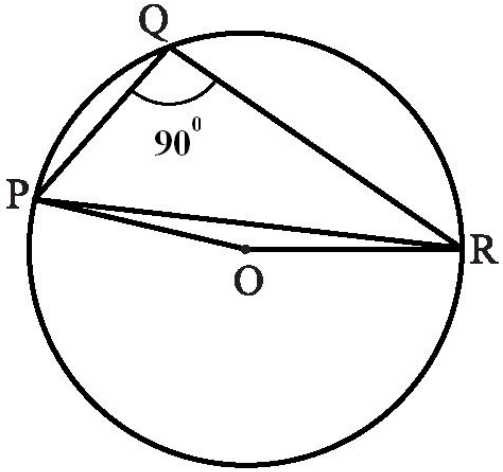

In the above figure, $\angle PQR = 90°$, where P, Q and R are points on a circle with centre O. Find reflex$\angle POR$.

(a) 180º (b) 140º (c) 45º (d) none of these

10.

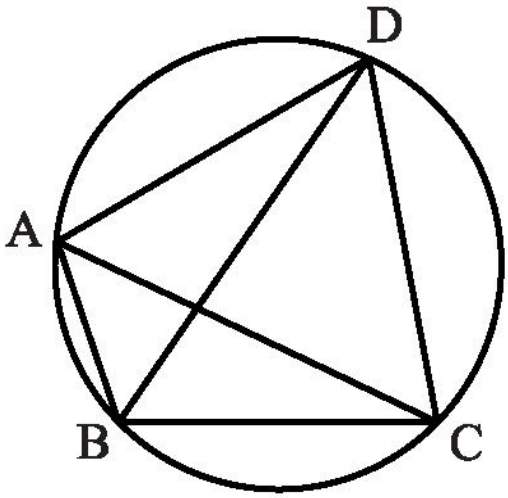

In below Fig, ABCD is a cyclic quadrilateral in which AC and BD are its diagonals. If $\angle DBC = 60°$ and $\angle BAC = 30°$, find $\angle BCD$.

(a) 80º (b) 60º (c) 90º (d) none of these

PRACTICE QUESTIONS
CHAPTER – 10: CIRCLES

1. Prove that *"Equal chords of a circle subtend equal angles at the centre".*

2. Prove that "C*hords of a circle which subtends equal angles at the centre are equal".*

3. Prove that "*The perpendicular from the centre of a circle to a chord bisects the chord."*

4. Prove that "*The line drawn through the centre of a circle to bisect a chord is perpendicular to the chord".*

5. Prove that "*Chords equidistant from the centre of a circle are equal in length"*

6. Prove that "*Chords of a circle which are equidistant from the centre are equal"*

7. Prove that *"Of any two chords of a circle then the one which is larger is nearer to the centre."*

8. Prove that *"Of any two chords of a circle then the one which is nearer to the centre is larger."*

9. Prove that *"line joining the midpoints of two equal chords of circle subtends equal angles with the chord."*

10. *Prove that "if two chords of a circle bisect each other they must be diameters.*

11. If two chords of a circle are equally inclined to the diameter through their point of intersection, prove that the chords are equal.

12. Prove that "*The angle subtended by an arc at the centre is double the angle subtended by it at any point on the remaining part of the circle."*

13. Prove that *"Angles in the same segment of a circle are equal."*

14. Prove that *"Angle in a semicircle is a right angle."*

15. Prove that *"Arc of a circle subtending a right angle at any point of the circle in its alternate segment is a semicircle."*

16. Prove that *"Any angle subtended by a minor arc in the alternate segment is acute and any angle subtended by a major arc in the alternate segment is obtuse."*

17. Prove that *"If a line segment joining two points subtends equal angles at two other points lying on the same side of the line segment, the four points are concyclic."*

18. Prove that *"Circle drawn on any one side of the equal sides of an isosceles trainlge as diameter bisects the side."*

19. Prove that "*The sum of either pair of opposite angles of a cyclic quadrilateral is* 180º."

20. Prove that "*If the sum of a pair of opposite angles of a quadrilateral is* 180º, *the quadrilateral is cyclic."*

21. Prove that *"If one side of the cyclic quadrilateral is produced then the exterior angle is equal to the interior opposite angle."*

22. Prove that *"If two sides of a cyclic quadrilateral are parallel, then the remaining two sides are equal and the diagonals are also equal."*

23. Prove that *"If two opposite sides of cyclic quadrilateral are equal, then the other two sides are parallel."*

24. Prove that *"If two non parallel sides of a trapezium are equal, it is cyclic."*

25. Prove that *"The sum of the angles in the four segments exterior to a cyclic quadrilateral is equal to 6 right angles."*

26. Two circles with centres A and B intersect at C and D. Prove that $\angle ACB = \angle ADB$.

27. Bisector AD of AC of ΔABC passes through the centre of the circumcircle of ΔABC. Prove that AB = AC.

28.

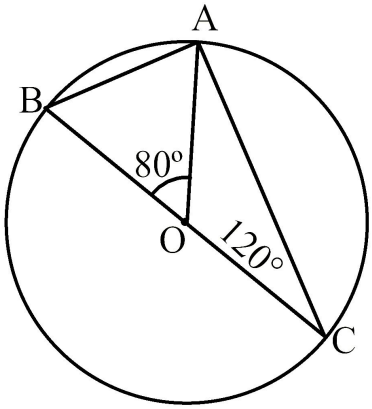

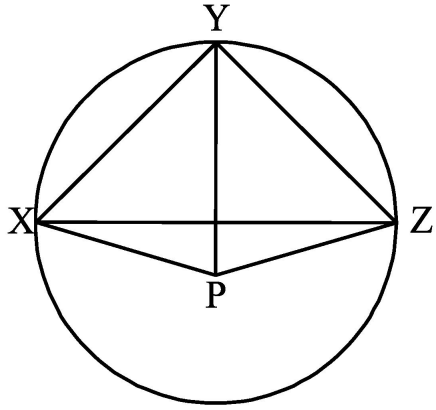

In the below figure A, B and C are three points on a circle such that angles subtended by the chords AB and AC at the centre O are 80^0 and 120^0 respectively. Determine $\angle BAC$.

29. In the above right-sided figure, P is the centre of the circle. Prove that $\angle XPZ = 2\,(\angle XZY + \angle YXZ)$.

30. Prove that the midpoint of the hypotenuse of a right triangle is equidistant from its vertices.

31.

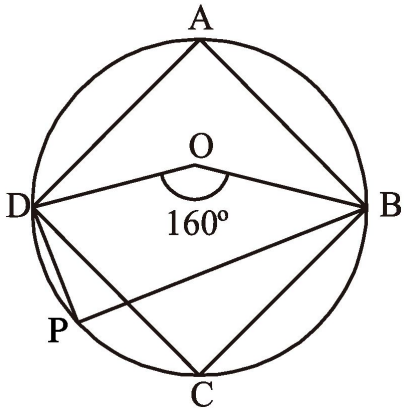

In the below figure ABCD is a cyclic quadrilateral, O is the centre of the circle. If $\angle BOD = 160^0$, find $\angle BPD$.

32. Prove that in a triangle if the bisector of any angle and the perpendicular bisector of its opposite side intersect, they will intersect on the circumcircle of the triangle.

33. The diagonals of a cyclic quadrilateral are at right angles. Prove that perpendiculars from the point of their intersection on any side when produced backward bisect the opposite side.

34. If two circles intersect at two points, prove that their centres lie on the perpendicular bisector of the common chord.

35. If two intersecting chords of a circle make equal angles with the diameter passing through their point of intersection, prove that the chords are equal.

36. Two circles of radii 5 cm and 3 cm intersect at two points and the distance between their centres is 4 cm. Find the length of the common chord.

37. If two equal chords of a circle intersect within the circle, prove that the segments of one chord are equal to corresponding segments of the other chord.

38. If two equal chords of a circle intersect within the circle, prove that the line joining the point of intersection to the centre makes equal angles with the chords.

39.

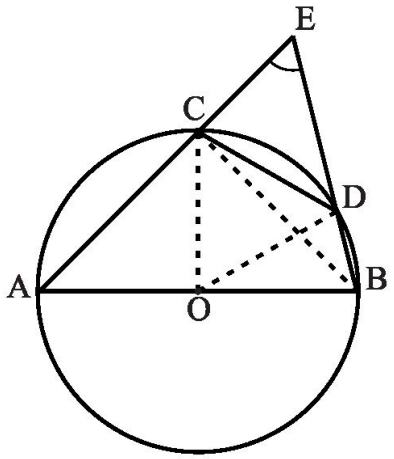

In the below figure, AB is a diameter of the circle, CD is a chord equal to the radius of the circle. AC and BD when extended intersect at a point E. Prove that $\angle AEB = 60°$.

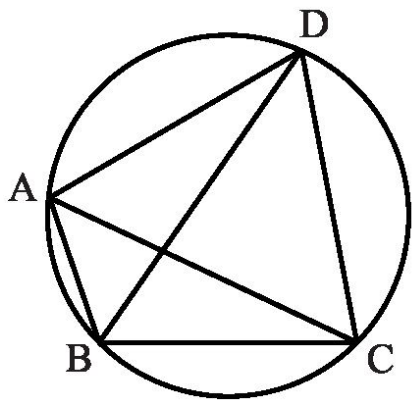

40. In the above right-sided figure, ABCD is a cyclic quadrilateral in which AC and BD are its diagonals. If $\angle DBC = 55°$ and $\angle BAC = 45°$, find $\angle BCD$.

41. Prove that the quadrilateral formed (if possible) by the internal angle bisectors of any quadrilateral is cyclic.

42. ABCD is a cyclic quadrilateral whose diagonals intersect at a point E. If $\angle DBC = 70°$, $\angle BAC$ is 30°, find $\angle BCD$. Further, if AB = BC, find $\angle ECD$.

43. If diagonals of a cyclic quadrilateral are diameters of the circle through the vertices of the quadrilateral, prove that it is a rectangle.

44. Two circles intersect at two points A and B. AD and AC are diameters to the two circles. Prove that B lies on the line segment DC.

45. Prove that the quadrilateral formed (if possible) by the internal angle bisectors of any quadrilateral is cyclic.

46. If the non-parallel sides of a trapezium are equal, prove that it is cyclic.

47.

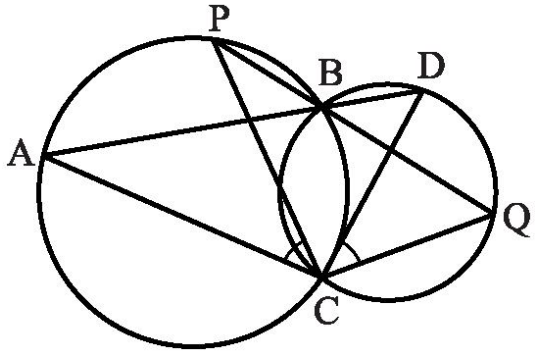

Two circles intersect at two points B and C. Through B, two line segments ABD and PBQ are drawn to intersect the circles at A, D and P, Q respectively. Prove that ∠ACP = ∠QCD.

48. If circles are drawn taking two sides of a triangle as diameters, prove that the point of intersection of these circles lie on the third side.

49. Prove that the circle drawn with any side of a rhombus as diameter, passes through the point of intersection of its diagonals.

50. In the adjoining figure, A, B, C and D are four points on a circle. AC and BD intersect at a point E such that ∠BEC = 130° and ∠ECD = 20°. Find ∠BAC.

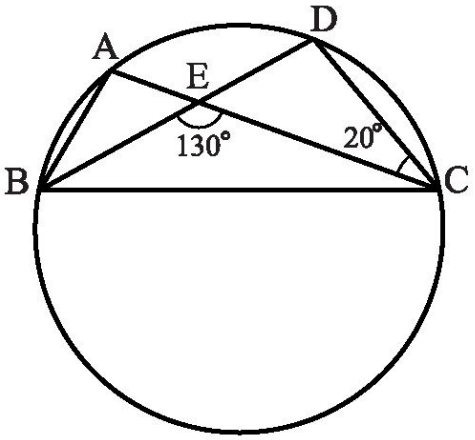

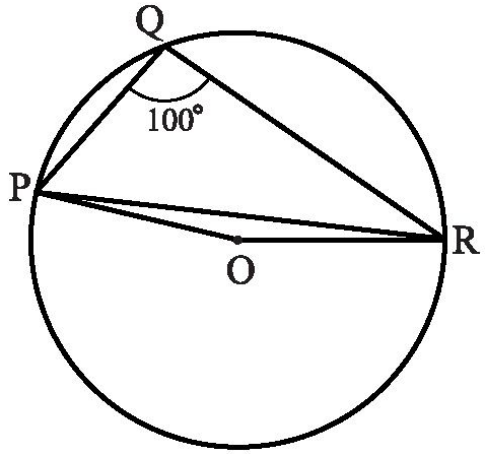

51. In the above right-sided figure, ∠PQR = 100°, where P, Q and R are points on a circle with centre O. Find ∠OPR.

52. ABCD is a parallelogram. The circle through A, B and C intersect CD (produced if necessary) at E. Prove that AE = AD.

53. AC and BD are chords of a circle which bisect each other. Prove that (i) AC and BD are diameters, (ii) ABCD is a rectangle.

54. A chord of a circle is equal to the radius of the circle. Find the angle subtended by the chord at a point on the minor arc and also at a point on the major arc.

55. Prove that the circle drawn with any side of a rhombus as a diameter, passes through the point of its diagonals.

56. Bisectors of angles A, B and C of a triangles ABC intersect its circumcircle at D, E and F respectively. Prove that the angles of DDEF are $90^0 - \frac{A}{2}$, $90^0 - \frac{B}{2}$ and $90^0 - \frac{C}{2}$

57. Prove that the line of centres of two intersecting circles subtends equal angles at the two points of intersection.

58.

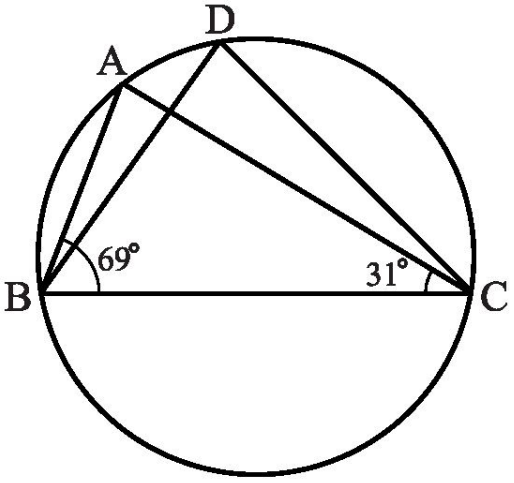

In the adjoining Fig., ∠ABC = 69°, ∠ACB = 31°, find ∠BDC.

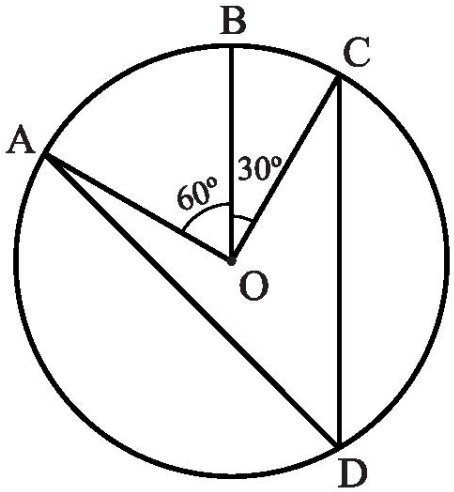

59. In the above right-sided figure, A,B and C are three points on a circle with centre O such that ∠BOC = 30° and ∠AOB = 60°. If D is a point on the circle other than the arc ABC, find ∠ADC.

60.

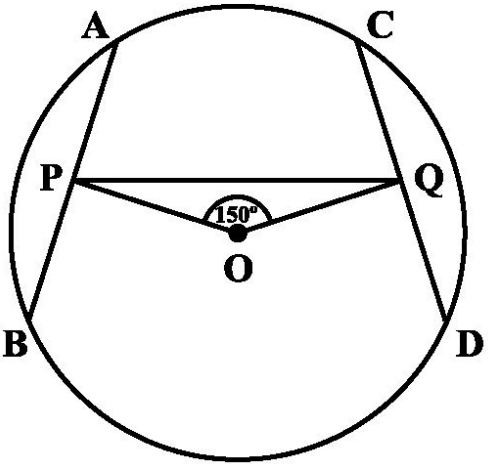

In the below figure, AB and CD are two equal chords of a circle with centre O. OP and OQ are perpendiculars on chords AB and CD, respectively. If ∠POQ = 150°, then find ∠APQ.

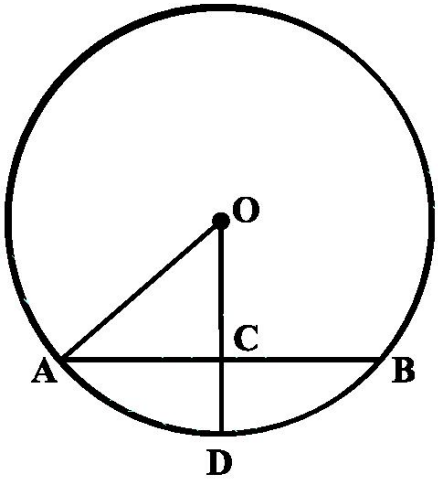

61. In the above right sided figure, if OA = 5 cm, AB = 8 cm and OD is perpendicular to AB, then find CD.

62. Two chords AB and CD of lengths 5 cm and 11 cm respectively of a circle are parallel to each other and are on opposite sides of its centre. If the distance between AB and CD is 6 cm, find the radius of the circle.

63. Two congruent circles intersect each other at points A and B. Through A any line segment PAQ is drawn so that P, Q lie on the two circles. Prove that BP = BQ.

64. In any triangle ABC, if the angle bisector of ∠A and perpendicular bisector of BC intersect, prove that they intersect on the circumcircle of the triangle ABC.

65. If arcs AXB and CYD of a circle are congruent, find the ratio of AB and CD.

66. If the perpendicular bisector of a chord AB of a circle PXAQBY intersects the circle at P and Q, prove that arc PXA ≅ Arc PYB.

67. A, B and C are three points on a circle. Prove that the perpendicular bisectors of AB, BC and CA are concurrent.

68. AB and AC are two equal chords of a circle. Prove that the bisector of the angle BAC passes through the centre of the circle.

69.

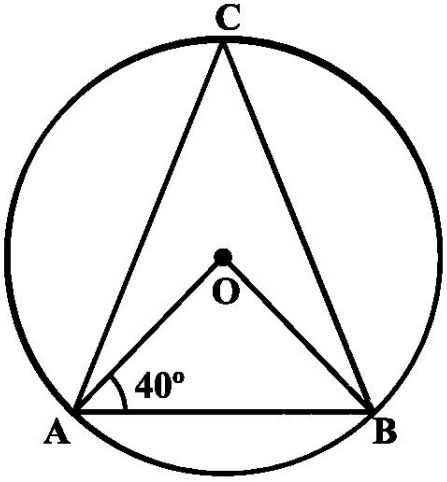

In the below figure, if $\angle OAB = 40^0$, then find $\angle ACB$

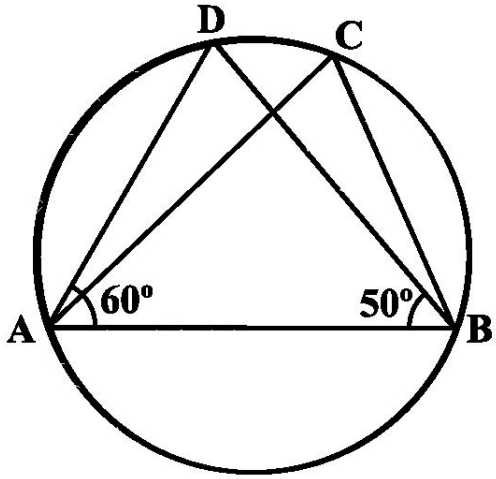

70. In the above right sided figure, if $\angle DAB = 60^0$, $\angle ABD = 50^0$ then find $\angle ACB$.

71.

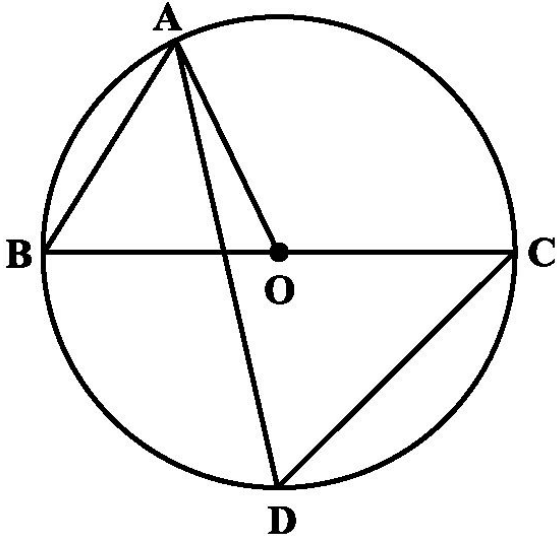

In the below figure, BC is a diameter of the circle and $\angle BAO = 60^0$ then find $\angle ADC$

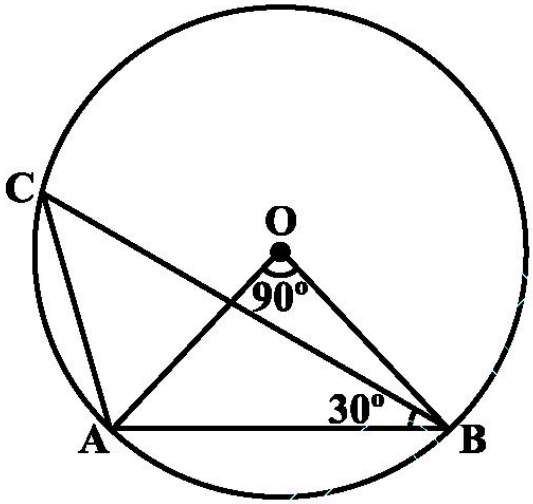

72. In above right sided figure, $\angle AOB = 90^0$ and $\angle ABC = 30^0$, then find $\angle CAO$

73. The lengths of two parallel chords of a circle are 6 cm and 8 cm. If the smaller chord is at distance 4 cm from the centre, what is the distance of the other chord from the centre?

74. A, B, C D are four consecutive points on a circle such that AB = CD. Prove that AC = BD.

75. If a line segment joining mid-points of two chords of a circle passes through the centre of the circle, prove that the two chords are parallel.

76. ABCD is such a quadrilateral that A is the centre of the circle passing through B, C and D. Prove that $\angle CBD + \angle CDB = \frac{1}{2}\angle BAD$

77. O is the circumcentre of the triangle ABC and D is the mid-point of the base BC. Prove that $\angle BOD = \angle A$.

78. On a common hypotenuse AB, two right triangles ACB and ADB are situated on opposite sides. Prove that $\angle BAC = \angle BDC$.

79.

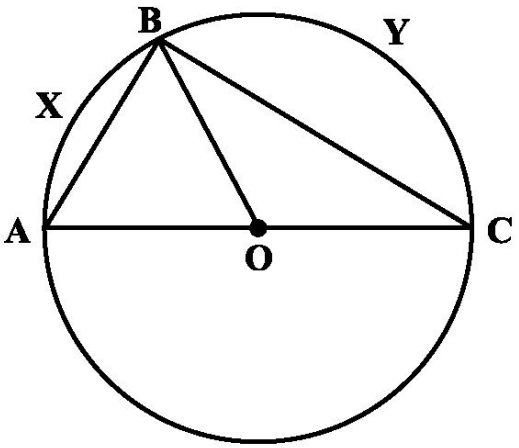

In the below figure, AOC is a diameter of the circle and arc(AXB) = $\frac{1}{2}$ arc(BYC). Find ∠BOC.

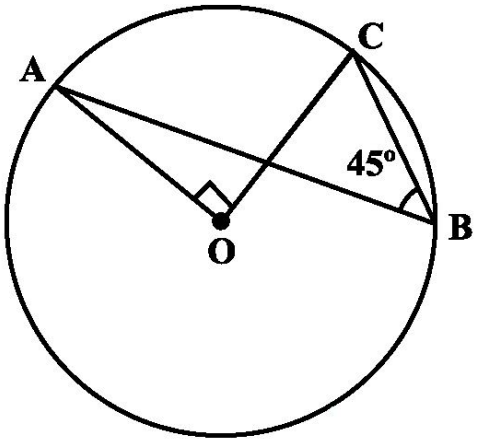

80. In the above right sided figure, ∠ABC = 45^0, prove that OA ⊥ OC.

81. Two chords AB and AC of a circle subtends angles equal to 90° and 150°, respectively at the centre. Find ∠BAC, if AB and AC lie on the opposite sides of the centre.

82. If BM and CN are the perpendiculars drawn on the sides AC and AB of the triangle ABC, prove that the points B, C, M and N are concyclic.

83. If a line is drawn parallel to the base of an isosceles triangle to intersect its equal sides, prove that the quadrilateral so formed is cyclic.

84. If a pair of opposite sides of a cyclic quadrilateral are equal, prove that its diagonals are also equal.

85. The circumcentre of the triangle ABC is O. Prove that ∠OBC + ∠BAC = 90^0.

86. A chord of a circle is equal to its radius. Find the angle subtended by this chord at a point in major segment.

87.

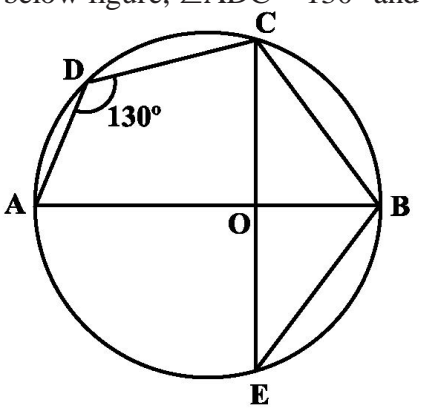

In the below figure, ∠ADC = 130° and chord BC = chord BE. Find ∠CBE.

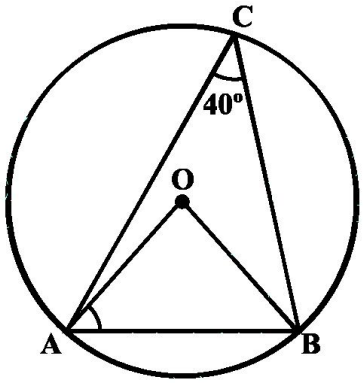

88. In the above right sided figure, ∠ACB = 40^0. Find ∠OAB.

89. A quadrilateral ABCD is inscribed in a circle such that AB is a diameter and ∠ADC = 130^0. Find ∠BAC.

90. Two circles with centres O and O' intersect at two points A and B. A line PQ is drawn parallel to OO' through A(or B) intersecting the circles at P and Q. Prove that PQ = 2 OO'

91.

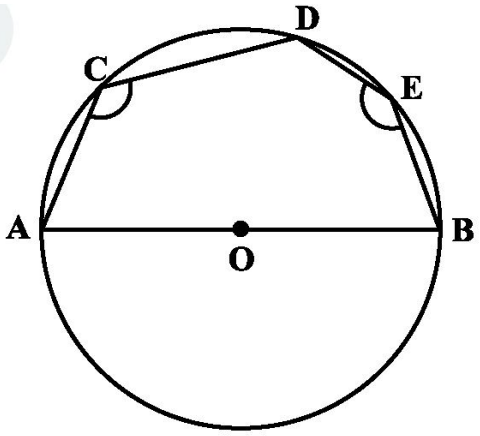

In the below figure, AOB is a diameter of the circle and C, D, E are any three points on the semi-circle. Find the value of ∠ACD + ∠BED.

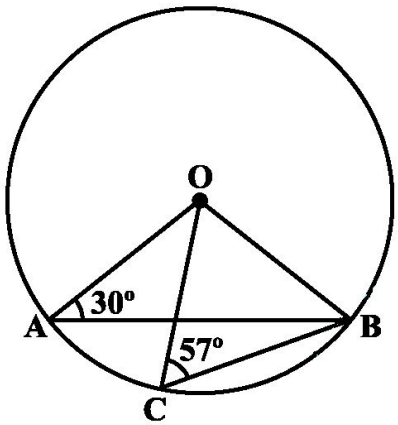

92. In the above right sided figure, ∠OAB = 30^0 and ∠OCB = 57^0. Find ∠BOC and ∠AOC.

93.

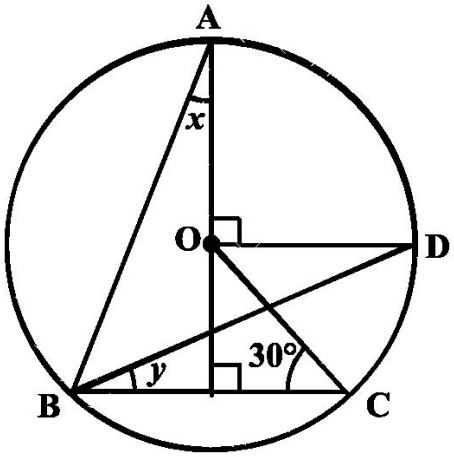

In the below figure, O is the centre of the circle, ∠BCO = 30^0, find x and y.

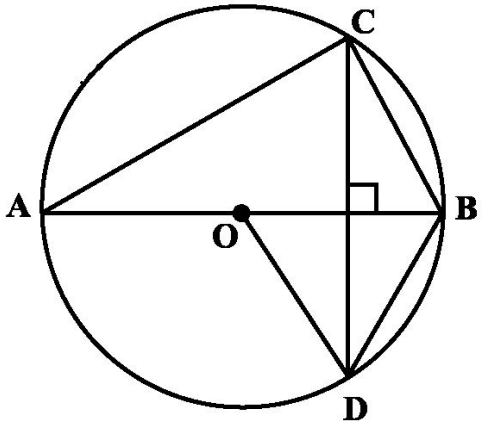

94. In the above right sided figure, O is the centre of the circle, BD = OD and CD ⊥ AB. Find ∠CAB.

95. Let the vertex of an angle ABC be located outside a circle and let the sides of the angle intersect equal chords AD and CE with the circle. Prove that ∠ABC is equal to half the difference of the angles subtended by the chords AC and DE at the centre.

MCQ WORKSHEET-I

CLASS IX: CHAPTER – 11

CONSTRUCTIONS

1. In a pair of set, squares, one if with angles are
(a) $30^0, 60^0, 90^0$ (b) $30^0, 30^0, 45^0$ (c) $75^0, 25^0, 80^0$ (d) $65^0, 15^0, 100^0$

2. In a pair of set, squares, the other is with angles
(a) $45^0, 45^0, 90^0$ (b) $30^0, 50^0, 100^0$ (c) $60^0, 60^0, 60^0$ (d) none of these

3. To draw the perpendicular bisector of line segment AB, we open the compass
(a) more than $\frac{1}{2}$AB (b) less than $\frac{1}{2}$AB (c) equal to $\frac{1}{2}$AB (d) none of these

4. To construct an angle of $22\frac{1}{2}^0$, we
(a) bisect an angle of 60^0 (b) bisect an angle of 30^0
(c) bisect an angle of 45^0 (d) none of these

5. To construct a triangle we must know at least its _____ parts.
(a) two (b) three (c) one (d) five

6. For which of the following condition the construction of a triangle is not possible:
(a) If two sides and angle included between them is not given
(b) If two sides and angle included between them is not given
(c) If its three sides are given
(d) If two angles and side included between them is given

7. Construction of a triangle is not possible if:
(a) AB + BC < AC (b) AB + BC = AC (c) both (a) and (b) (d) AB + BC > AC

8. With the help of ruler and compass it is not possible to construct an angle of
(a) 37.5^0 (b) 40.5^0 (c) 22.5^0 (d) 67.5^0

9. The construction of a triangle ABC given that BC = 3 cm, $\angle C = 60^0$ is possible when difference of AB and AC is equal to
(a) 3.2 cm (b) 3.1 cm (c) 3 cm (d) 2.8 cm

10. The construction of a triangle ABC, given that BC = 6cm, $\angle = 45^0$ is not possible when the difference of AB and AC is equal to
(a) 6.9 cm (b) 5.2 cm (c) 5.0 cm (d) 4.0 cm.

11. Construction of a triangle is not possible if:
(a) AB – BC < AC (b) AB – BC = AC (c) both (a) and (b) (d) AB – BC > AC

12. To construct an angle of 15^0, we
(a) bisect an angle of 60^0 (b) bisect an angle of 30^0
(c) bisect an angle of 45^0 (d) none of these

PRACTICE QUESTIONS
CLASS IX: CHAPTER – 11
CONSTRUCTIONS

1. Construct the following angles with the help of ruler and compass, if possible – 35^0, 40^0, 57^0, 75^0, 15^0, 135^0.

2. Draw a ΔABC, in which AB = 4cm, $\angle A = 60^0$ and BC – AC = 115 cm.

3. Draw a ΔABC, in which BC = 5cm, $\angle B = 60^0$ and AC + AB = 7.5 cm.

4. Draw a equilateral triangle whose altitude is 6 cm.

5. Draw a triangle ABC whose perimeter is 10.4 cm and the base angle are 45^0 and 60^0.

6. Construct a triangle ABC, in which $\angle B = 60°$, $\angle C = 45°$ and AB + BC + CA = 11 cm.

7. Construct a triangle ABC in which BC = 7cm, $\angle B = 75°$ and AB + AC = 13 cm.

8. Construct a triangle ABC in which BC = 8cm, $\angle B = 45°$ and AB – AC = 3.5 cm.

9. Construct a triangle PQR in which QR = 6cm, $\angle Q = 60°$ and PR – PQ = 2cm.

10. Construct a triangle XYZ in which $\angle Y = 30°$, $\angle Z = 90°$ and XY + YZ + ZX = 11 cm.

11. Construct a right triangle whose base is 12cm and sum of its hypotenuse and other side is 18 cm.

12. Construct a triangle ABC in which BC = 3cm, $\angle B = 30°$ and AB + AC = 5.2 cm.

13. Construct a triangle ABC in which BC = 6cm, $\angle B = 60°$ and the sum of other two sides is 9cm.

14. Construct a triangle ABC in which BC = 5.6cm, $\angle B = 30°$ and the difference between the other two sides is 3 cm.

15. Construct a triangle ABC whose perimeter is 14 cm and the sides are in ratio 2 : 3 : 4.

16. Construct a triangle ABC in which BC = 7.5 cm, $\angle B = 45°$ and AB – AC = 4 cm.

17. Construct a square of side 3 cm.

18. Construct a rectangle whose adjacent sides are of lengths 5 cm and 3.5 cm.

19. Construct a rhombus whose side is of length 3.4 cm and one of its angles is 45°.

20. Construct a triangle if its perimeter is 10.4 cm and two angles are 45° and 120°.

21. Construct a triangle PQR given that QR = 3cm, $\angle PQR = 45°$ and QP – PR = 2 cm.

22. Construct a right triangle when one side is 3.5 cm and sum of other sides and the hypotenuse is 5.5 cm.

23. Construct an equilateral triangle if its altitude is 3.2 cm.

24. Construct a rhombus whose diagonals are 4 cm and 6 cm in lengths.

MCQ WORKSHEET-I
CLASS IX: CHAPTER - 12
HERON'S FORMULA

1. The sides of a triangular plot are in the ratio of 3 : 5 : 7 and its perimeter is 300 m. Find its area.
(a) $4\sqrt{30}$ (b) $8\sqrt{30}$ (c) $12\sqrt{30}$ (d) $16\sqrt{30}$

2. Find the area of a triangle, two sides of which are 8 cm and 11 cm and the perimeter is 32 cm
(a) $1500\sqrt{3}$ (b) $3000\sqrt{3}$ (c) $4500\sqrt{3}$ (d) $6000\sqrt{3}$

3. Find the area of a triangle two sides of which are 18cm and 10cm and the perimeter is 42cm.
(a) $14\sqrt{11}$ (b) $21\sqrt{11}$ (c) $35\sqrt{11}$ (d) $21\sqrt{11}$

4. Sides of a triangle are in the ratio of 12 : 17 : 25 and its perimeter is 540cm. Find its area.
(a) 6000 (b) 9000 (c) 12000 (d) none of these

5. The height corresponding to the longest side of the triangle whose sides are 42 cm, 34 cm and 20 cm in length is
(a) 15 cm (b) 36 cm (c) 16 cm (d) none of these

6. A park, in the shape of a quadrilateral ABCD, has $\angle C = 90^\circ$, AB = 9 m, BC = 12 m, CD = 5 m and AD = 8 m. How much area does it occupy?
(a) 56.4 m^2 (b) 55.4 m^2 (c) 65.4 m^2 (d) none of these

7. Find the area of a quadrilateral ABCD in which AB = 3 cm, BC = 4 cm, CD = 4 cm, DA = 5 cm and AC = 5 cm.
(a) 15 cm^2 (b) 15.4 cm^2 (c) 15.2 cm^2 (d) none of these

8. If the area of an equilateral triangle is $81\sqrt{3}$ cm^2, then its height is
(a) $9\sqrt{3}$ (b) $3\sqrt{3}$ (c) $12\sqrt{3}$ (d) none of these

9. A rhombus shaped field has green grass for 18 cows to graze. If each side of the rhombus is 30 m and its longer diagonal is 48 m, how much area of grass field will each cow be getting?
(a) 45 m^2 (b) 48 m^2 (c) 51 m^2 (d) none of these

10. The altitude of a triangular field is one-third of its base. If the cost of sowing the field at Rs 58 per hectare is Rs. 783 then its altitude is
(a) 900 m (b) 600 m (c) 300 m (d) none of these

11. A triangle and a parallelogram have the same base and the same area. If the sides of the triangle are 26 cm, 28 cm and 30 cm, and the parallelogram stands on the base 28 cm, find the height of the parallelogram.
(a) 12 cm (b) 15 cm (c) 18 cm (d) none of these

12. Area of equilateral triangle of side a unit is
(a) $\frac{\sqrt{3}}{2}a^2$ (b) $\frac{\sqrt{3}}{4}a^2$ (c) $\frac{\sqrt{3}}{2}a$ (d) none of these

MCQ WORKSHEET-II
CLASS IX: CHAPTER - 12
HERON'S FORMULA

1. The height of an equilateral triangle is 6 cm, then the area of the triangle is
(a) $15\sqrt{3}$ (b) $3\sqrt{3}$ (c) $12\sqrt{3}$ (d) none of these

2. The area of an isosceles triangle each of whose equal sides is 13 m and whose base is 24 m =
(a) 45 m^2 (b) 48 m^2 (c) 60 m^2 (d) none of these

3. The base of an isosceles triangle is 24 cm and its area is 192 cm^2, then its perimeter is
(a) 64 cm (b) 65 cm (c) 68 cm (d) none of these

4. The difference between the sides at right angles in a right angled triangle is 14 cm. If the area of the triangle is 120 cm^2, then the perimeter of the triangle is
(a) 64 cm (b) 60 cm (c) 68 cm (d) none of these

5. The base of a triangular field is three times its altitudes. If the cost of sowing the field at Rs 58 per hectare is Rs. 783 then its base is
(a) 900 m (b) 600 m (c) 1200 m (d) none of these

6. The length of altitude of a equilateral triangle of side a unit is
(a) $\frac{\sqrt{3}}{2}a^2$ (b) $\frac{\sqrt{3}}{4}a^2$ (c) $\frac{\sqrt{3}}{2}a$ (d) none of these

7. The area of the triangle whose sides are 42 cm, 34 cm and 20 cm in length is
(a) 150 cm^2 (b) 336 cm^2 (c) 300 cm^2 (d) none of these

8. An isosceles triangle has perimeter 30 cm and each of the equal sides is 12 cm. Find the area of the triangle in cm^2 is.
(a) $9\sqrt{15}$ (b) $12\sqrt{15}$ (c) $6\sqrt{15}$ (d) none of these

9. The height corresponding to the longest side of the triangle whose sides are 91 cm, 98 cm and 105 cm in length is
(a) 76.4 cm (b) 78.4 cm (c) 65.4 cm (d) none of these

10. If the area of an equilateral triangle is $36\sqrt{3}$ cm^2, then its perimeter is
(a) 64 cm (b) 60 cm (c) 36 cm (d) none of these

11. The base of a right angled triangle is 48 cm and its hypotenuse is 50 cm then its area is
(a) 150 cm^2 (b) 336 cm^2 (c) 300 cm^2 (d) none of these

12. A field is in the shape of a trapezium whose parallel sides are 25 m and 10 m. The non-parallel sides are 14 m and 13 m. Find the area of the field.
(a) 89.4 m^2 (b) 89.075 m^2 (c) 89.75 m^2 (d) none of these

MCQ WORKSHEET-III
CLASS IX: CHAPTER - 12
HERON'S FORMULA

1.

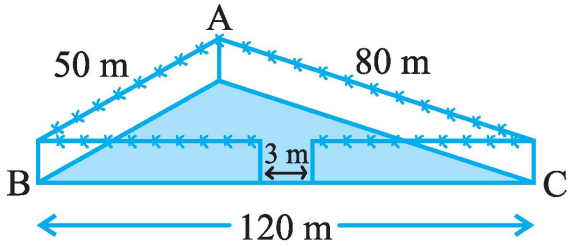

A triangular park ABC has sides 120m, 80m and 50m . A gardener *Dhania* has to put a fence all around it and also plant grass inside. How much area in m^2 does she need to plant?

(a) $9\sqrt{15}$ (b) $12\sqrt{15}$ (c) $6\sqrt{15}$ (d) none of these

2. The sides of a triangle are 35 cm, 54 cm and 61 cm, respectively. The length of its longest altitude:
(a) $16\sqrt{5}$ cm (b) $10\sqrt{5}$ cm (c) $24\sqrt{5}$ cm (d) 28 cm

3. If the area of an equilateral triangle is $16\sqrt{3}$ cm^2, then the perimeter of the triangle is:
(a) 64 cm (b) 60 cm (c) 36 cm (d) none of these

4. The length of each side of an equilateral triangle having an area of $9\sqrt{3}$ cm^2 is:
(a) 8 cm (b) 6 cm (c) 36 cm (d) 4 cm

5. The area of an equilateral triangle with side is:
(a) 5.196 cm^2 (b) 0.866 cm^2 (c) 3.4896 cm^2 (d) 1.732 cm^2

6. The sides of a triangle are 56 cm, 60 cm and 52 cm, then the area of the triangle is:
(a) 1322 cm^2 (b) 1311 cm^2 (c) 1344 cm^2 (d) 1392 cm^2

7. The perimeter of an equilateral triangle is 60 m. The area is:
(a) $15\sqrt{3}$ m^2 (b) $3\sqrt{3}$ m^2 (c) $12\sqrt{3}$ m^2 (d) none of these

8. An isosceles right triangle has area 8 cm^2, then length of its hypotenuse is
(a) $\sqrt{32}cm$ (b) $\sqrt{16}cm$ (c) $\sqrt{48}cm$ (d) $\sqrt{24}cm$

9. A traffic signal board indicating 'SCHOOL AHEAD' is an equilateral triangle with side a, then area of the traffic signal is:
(a) $\frac{\sqrt{3}}{2}a^2$ (b) $\frac{\sqrt{3}}{4}a^2$ (c) $\frac{\sqrt{3}}{2}a$ (d) none of these

10. The base of a triangle is 12 cm and height is 8 cm, then the area of a triangle is:
(a) 24 cm^2 (b) 96 cm^2 (c) 48 cm^2 (d) 56 cm^2

MCQ WORKSHEET-IV
CLASS IX: CHAPTER - 12
HERON'S FORMULA

1. The sides of a triangle are 3 cm , 4 cm and 5 cm. Its area is
(a) 12 cm^2 (b) 15 cm^2 (c) 6 cm^2 (d) 9 cm^2

2. The area of isosceles triangle whose equal sides are equal to 3 cm and other side is 4 cm. Its area is
(a) 20 cm^2 (b) $4\sqrt{5}$ cm^2 (c) $2\sqrt{5}$ cm^2 (d) 10 cm^2

3. The area of a triangular sign board of sides 5 cm , 12 cm and 13 cm is
(a) $\frac{65}{2}$ cm^2 (b) 30 cm^2 (c) 60 cm^2 (d) 12 cm^2

4. The side of a triangle are in the ratio of 25 : 14 : 12 and its perimeter is 510m. The greatest side of the triangle is
(a) 120 m (b) 170 m (c) 250 m (d) 270 m

5. The perimeter of a right triangle is 60 cm and its hypotenuse is 26 cm. The other two sides of the triangle are
(a) 24 cm. 10 cm (b) 25 cm. 9 cm (c) 20 cm. 14 cm (d) 26 cm. 8 cm

6. The area of quadrilateral ABCD in which AB = 3 cm, BC = 4 cm, CD = 4 cm, DA = 5 cm and AC = 5 cm is
(a) 15.2 cm^2 (b) 14.8 cm^2 (c) 15 cm^2 (d) 16.4 cm^2

7. The area of trapezium in which the parallel sides are 28 m and 40 m, non parallel sides are 9 m and 15 m is
(a) 286 m^2 (b) 316 m^2 (c) 306 m^2 (d) 296 m^2

8.

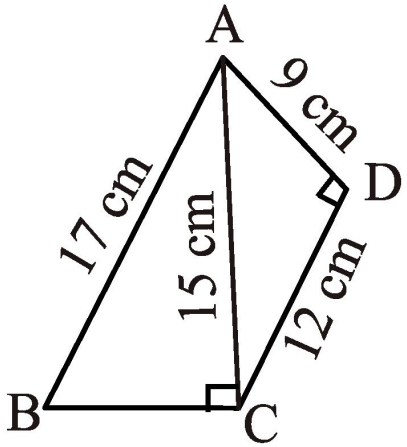

The area of quadrilateral ABCD in the below figure is
(a) 57 cm^2 (b) 95 cm^2 (c) 102 cm^2 (d) 114 cm^2

9. A traffic signal board indicating 'SCHOOL AHEAD' is an equilateral triangle with side a, then height of the traffic signal is:
(a) $\frac{\sqrt{3}}{2}a^2$ (b) $\frac{\sqrt{3}}{4}a^2$ (c) $\frac{\sqrt{3}}{2}a$ (d) none of these

10.

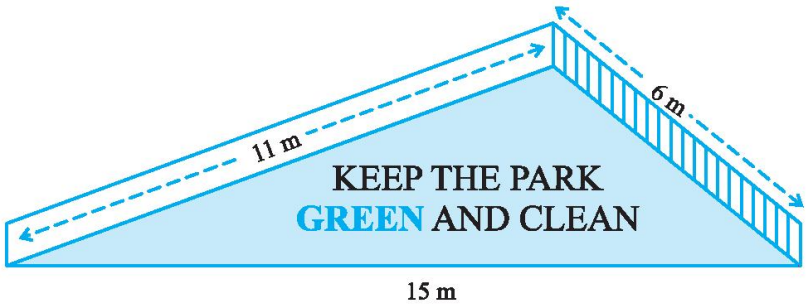

There is a slide in a park. One of its side walls has been painted in some colour with a message "KEEP THE PARK GREEN AND CLEAN". If the sides of the wall are 15 m, 11 m and 6 m, The area painted in colour is:

(a) $10\sqrt{2}$ m^2 (b) $20\sqrt{2}$ m^2 (c) $30\sqrt{2}$ m^2 (d) none of these

11. An isosceles right triangle has area 8 cm2. The length of its hypotenuse is
(a) $\sqrt{32}$ cm (b) $\sqrt{16}$ cm (c) $\sqrt{48}$ cm (d) $\sqrt{24}$ cm

12. The edges of a triangular board are 6 cm, 8 cm and 10 cm. The cost of painting it at the rate of 9 paise per cm2 is
(a) Rs 2.00 (b) Rs 2.16 (c) Rs 2.48 (d) Rs 3.00

13. The area of an isosceles triangle having base 2 cm and the length of one of the equal sides 4 cm, is
(a) $\sqrt{15}$ cm^2 (b) $\sqrt{\frac{15}{2}}$ cm^2 (c) $2\sqrt{15}$ cm^2 (d) $4\sqrt{15}$ cm^2

14. The sides of a triangle are 35 cm, 54 cm and 61 cm, respectively. The length of its longest altitude
(a) $16\sqrt{5}$ cm (b) $10\sqrt{5}$ cm (c) $24\sqrt{5}$ cm (d) 28 cm

15. If the area of an equilateral triangle is $16\sqrt{3}$ cm2, then the perimeter of the triangle is
(a) 48 cm (b) 24 cm (c) 12 cm (d) 36 cm

PRACTICE QUESTIONS
CLASS IX: CHAPTER - 12
HERON'S FORMULA

1. Find the area of a triangle whose sides are 35 cm, 45 cm and 50 cm.

2. An isosceles triangle has perimeter 30 cm and each of its equal sides is 12 cm. Find its area. (use $\sqrt{15} = 3.88$)

3. The measure of one side of a right triangular field is 4.2 m. If the difference of the lengths of hypotenuse and the other is 14m, find the sides of the triangle and its area.

4.

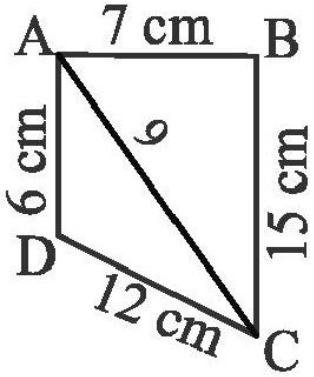

Find the area of the quadrilateral ABCD given in the below figure

5. The perimeter of a rhombus is 40cm. If one of its diagonal is 16cm, find the area of the rhombus.

6. Two parallel sides of a trapezium are 60cm and 77cm and the other sides are 25cm and 26cm. Find the area of the trapezium.

7. Find the area of quadrilateral ABCD in which AD = 24cm, ∠BAD = 900 and B, C and D form an equilateral triangle of side 26cm. (use $\sqrt{3} = 1.73$)

8. The height of an equilateral triangle measures 9cm. Find its area, correct to two places of decimals (use $\sqrt{3} = 1.73$)

9.

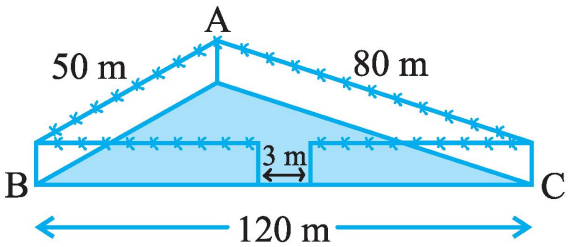

A triangular park ABC has sides 120m, 80m and. A gardener *Dhania* has to put a fence all around it and also plant grass inside. How much area does she need to plant? Find the cost of fencing it with barbed wire at the rate of Rs 20 per metre leaving a space 3m wide for a gate on one side.

10. A traffic signal board, indicating 'SCHOOL AHEAD', is an equilateral triangle with side '*a*'. Find the area of the signal board, using Heron's formula. If its perimeter is 180 cm, what will be the area of the signal board?

11. A park, in the shape of a quadrilateral ABCD, has ∠C = 90º, AB = 9 m, BC = 12 m, CD = 5 m and AD = 8 m. How much area does it occupy?

12. Find the area of a quadrilateral ABCD in which AB = 3 cm, BC = 4 cm, CD = 4 cm, DA = 5 cm and AC = 5 cm.

13.

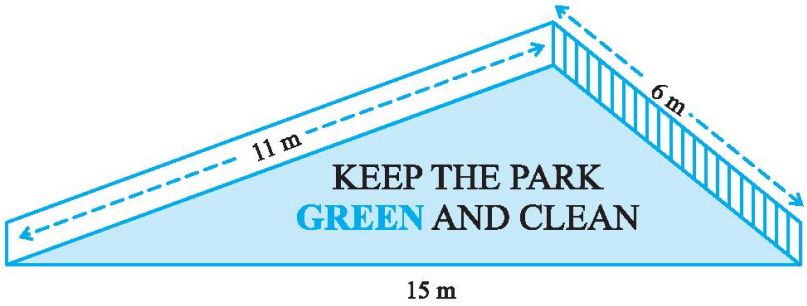

There is a slide in a park. One of its side walls has been painted in some colour with a message "KEEP THE PARK GREEN AND CLEAN". If the sides of the wall are 15 m, 11 m and 6 m, find the area painted in colour.

14.

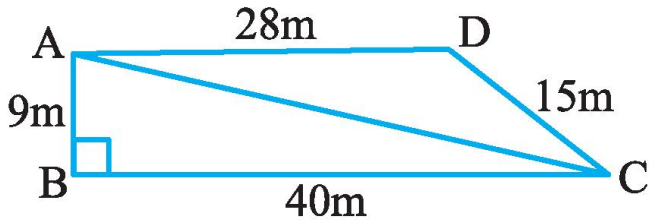

Students of a school staged a rally for cleanliness campaign. They walked through the lanes in two groups. One group walked through the lanes AB, BC and CA; while the other through AC, CD and DA. Then they cleaned the area enclosed within their lanes. If AB = 9 m, BC = 40 m, CD = 15 m, DA = 28 m and $\angle B = 90^\circ$, which group cleaned more area and by how much? Find the total area cleaned by the students (neglecting the width of the lanes).

15. Sanya has a piece of land which is in the shape of a rhombus. She wants her one daughter and one son to work on the land and produce different crops. She divided the land in two equal parts. If the perimeter of the land is 400 m and one of the diagonals is 160 m, how much area each of them will get for their crops?

16. Find the area of a triangle, two sides of which are 8 cm and 11 cm and the perimeter is 32 cm.

17. A triangle has sides 35 cm, 54 cm and 61 cm long. Find its area. Also find smallest of its altitudes.

18. The sides of a triangular plot are in the ratio 3 : 5 : 7 and its perimeter is 300 m. Find its area.

19. A triangle and a parallelogram have the same base and the same area. If the sides of the triangle are 26 cm, 28 cm and 30 cm, and the parallelogram stands on the base 28 cm, find the height of the parallelogram.

20. A rhombus shaped field has green grass for 18 cows to graze. If each side of the rhombus is 30 m and its longer diagonal is 48 m, how much area of grass field will each cow be getting?

21. Sides of a triangle are in the ratio of 12 : 17 : 25 and its perimeter is 540cm. Find its area.

22. The base of an isosceles triangle is 10 cm and one of its equal sides is 13 cm. Find its area.

23. Find the area of a right triangle in which the sides containing the right angle measure 20 cm and 15 cm.

24.

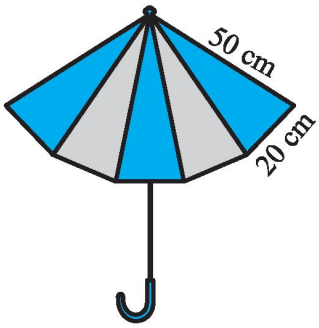

An umbrella is made by stitching 10 triangular pieces of cloth of two different colours each piece measuring 20 cm, 50 cm and 50 cm. How much cloth of each colour is required for the umbrella?

25.

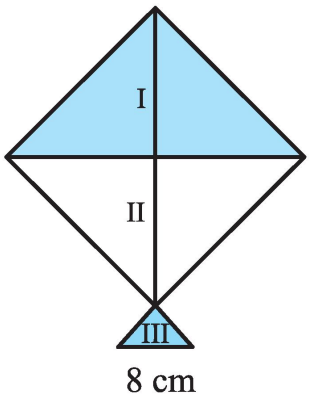

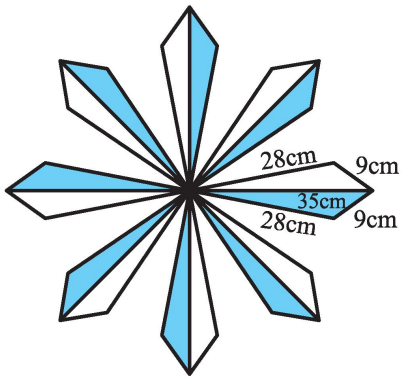

A kite in the shape of a square with a diagonal 32 cm and an isosceles triangle of base 8 cm and sides 6 cm each is to be made of three different shades as shown in Fig.. How much paper of each shade has been used in it?

26. A floral design on a floor is made up of 16 tiles which are triangular, the sides of the triangle being 9 cm, 28 cm and 35 cm. Find the cost of polishing the tiles at the rate of 50p per cm^2.

27.

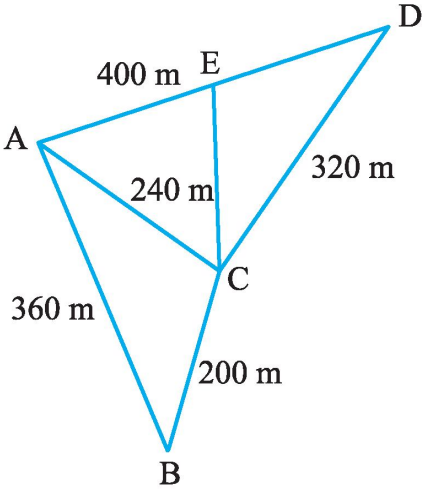

Kamla has a triangular field with sides 240 m, 200 m, 360 m, where she grew wheat. In another triangular field with sides 240 m, 320 m, 400 m adjacent to the previous field, she wanted to grow potatoes and onions. She divided the field in two parts by joining the mid-point of the longest side to the opposite vertex and grew patatoes in one part and onions in the other part. How much area (in hectares) has been used for wheat, potatoes and onions? (1 hectare = 10000 m^2).

28. A field is in the shape of a trapezium whose parallel sides are 25 m and 10 m. The non-parallel sides are 14 m and 13 m. Find the area of the field.

29. An isosceles triangle has perimeter 30 cm and each of the equal sides is 12 cm. Find the area of the triangle.

30. Find the area of a triangle two sides of which are 18cm and 10cm and the perimeter is 42cm.

31. The sides of a triangular field are 41 m, 40 m and 9 m. Find the number of rose beds that can be prepared in the field, if each rose bed, on an average needs 900 cm^2 space.

32.

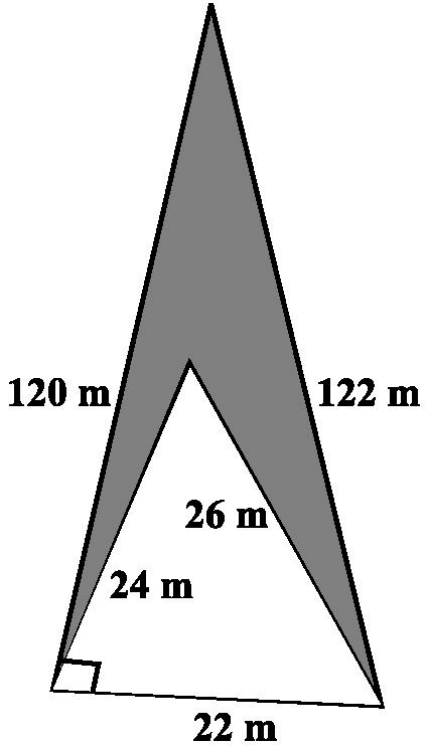

Calculate the area of the shaded region in

33. Find the cost of laying grass in a triangular field of sides 50 m, 65 m and 65 m at the rate of Rs 7 per m^2.

34. The triangular side walls of a flyover have been used for advertisements. The sides of the walls are 13 m, 14 m and 15 m. The advertisements yield an earning of Rs 2000 per m^2 a year. A company hired one of its walls for 6 months. How much rent did it pay?

35. From a point in the interior of an equilateral triangle, perpendiculars are drawn on the three sides. The lengths of the perpendiculars are 14 cm, 10 cm and 6 cm. Find the area of the triangle.

36. The perimeter of an isosceles triangle is 32 cm. The ratio of the equal side to its base is 3 : 2. Find the area of the triangle.

37. A field in the form of a parallelogram has sides 60 m and 40 m and one of its diagonals is 80 m long. Find the area of the parallelogram.

38. The perimeter of a triangular field is 420 m and its sides are in the ratio 6 : 7 : 8. Find the area of the triangular field.

39. The sides of a quadrilateral ABCD are 6 cm, 8 cm, 12 cm and 14 cm (taken in order) respectively, and the angle between the first two sides is a right angle. Find its area.

40. A rhombus shaped sheet with perimeter 40 cm and one diagonal 12 cm, is painted on both sides at the rate of Rs 5 per m^2. Find the cost of painting.

41.

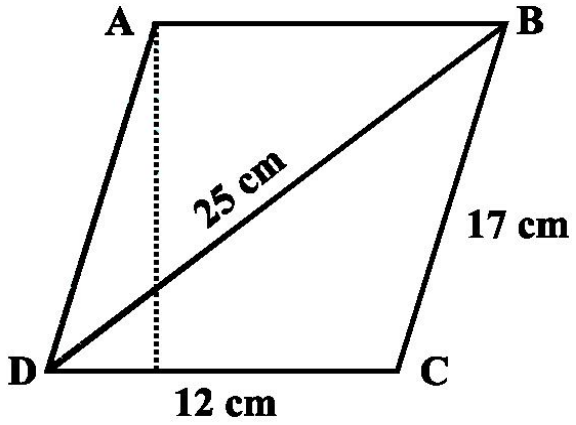

Find the area of a parallelogram given in the below Figure. Also find the length of the altitude from vertex A on the side DC.

42.

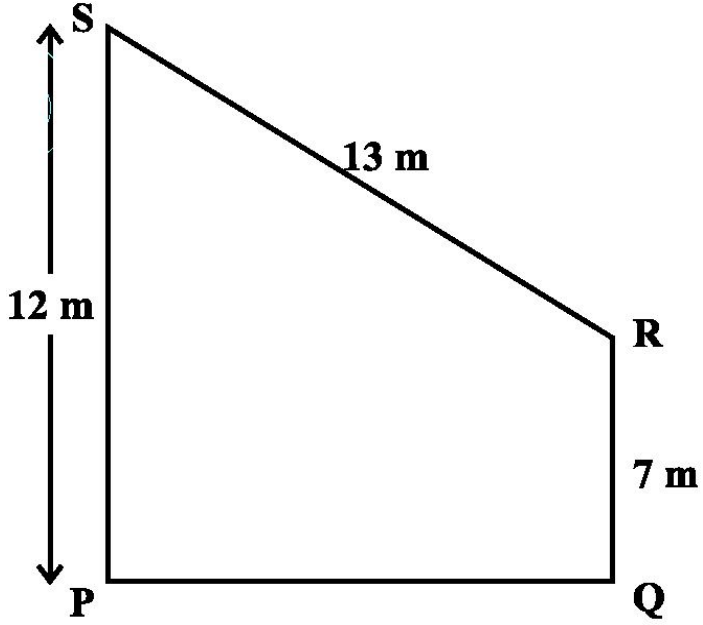

Find the area of the trapezium PQRS with height PQ given in the below Figure

43. If each side of a triangle is doubled, then find the ratio of area of the new triangle thus formed and the given triangle.

44. The perimeter of a triangle is 50 cm. One side of a triangle is 4 cm longer than the smaller side and the third side is 6 cm less than twice the smaller side. Find the area of the triangle.

45. The area of a trapezium is 475 cm^2 and the height is 19 cm. Find the lengths of its two parallel sides if one side is 4 cm greater than the other.

46. A rectangular plot is given for constructing a house, having a measurement of 40 m long and 15 m in the front. According to the laws, a minimum of 3 m, wide space should be left in the front and back each and 2 m wide space on each of other sides. Find the largest area where house can be constructed.

47. A field is in the shape of a trapezium having parallel sides 90 m and 30 m. These sides meet the third side at right angles. The length of the fourth side is 100 m. If it costs Rs 4 to plough $1m^2$ of the field, find the total cost of ploughing the field.

48. The sides of a triangle are 35 cm, 54 cm and 61 cm, respectively. Find the length of its longest altitude.

49.

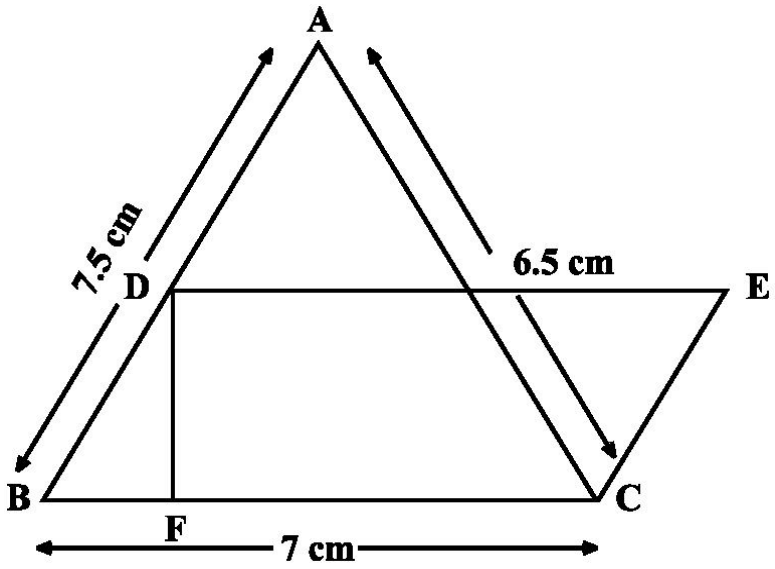

In the below Fig, ΔABC has sides AB = 7.5 cm, AC = 6.5 cm and BC = 7 cm. On base BC a parallelogram DBCE of same area as that of ΔABC is constructed. Find the height DF of the parallelogram.

50.

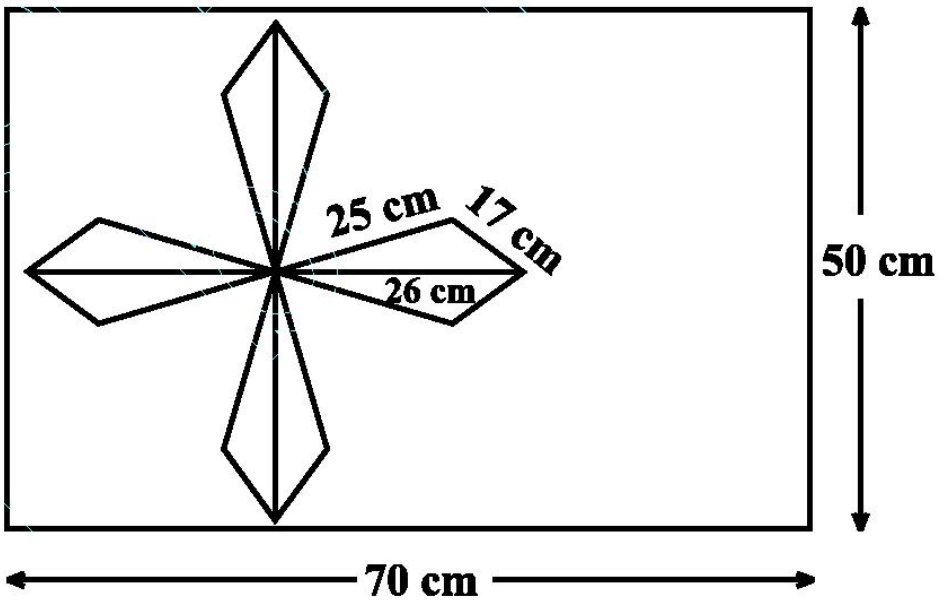

A design is made on a rectangular tile of dimensions 50 cm × 70 cm as shown in below Figure. The design shows 8 triangles, each of sides 26 cm, 17 cm and 25 cm. Find the total area of the design and the remaining area of the tile.

MCQ WORKSHEET-I
CLASS IX: CHAPTER – 13
SURFACE AREAS AND VOLUMES

1. The surface area of a cuboid is
(a) 2(lb + bh + lh) (b) 3(lb + bh + lh) (c) 2(lb – bh – lh) (d) 3(lb – bh – lh)

2. The surface area of a cube if edge 'a' is
(a) $7a^2$ (b) $6a^2$ (c) $5a^3$ (d) $5a^2$

3. The length, breadth and height of a room is 5m, 4m and 3m. The cost of white washing its four walls at the rate of Rs. 7.50 per m^2 is
(a) Rs. 110 (b) Rs. 109 (c) Rs. 220 (d) Rs. 105

4. The perimeter of floor of rectangular hall is 250m. The cost of the white washing its four walls is Rs. 15000. The height of the room is
(a) 5m (b) 4m (c) 6m (d) 8m

5. The breadth of a room is twice its height and is half of its length. The volume of room is $512dm^3$. Its dimensions are
(a) 16 dm, 8 dm, 4 dm (b) 12 dm, 8 dm, 2 dm
(c) 8 dm, 4 dm, 2 dm (d) 10 dm, 15 dm, 20 dm

6. The area of three adjacent faces of a cube is x, y and z. Its volume V is
(a) V = xyz (b) $V^3 = xyz$ (c) $V^2 = xyz$ (d) none of these

7. Two cubes each of edge 12 cm are joined. The surface area of new cuboid is
(a) 140 cm^2 (b) 1440 cm^2 (c) 144 cm^2 (d) 72 cm^2

8. The curved surface area of cylinder of height 'h' and base radius 'r' is
(a) $2\pi rh$ (b) πrh (c) $\frac{1}{2}\pi rh$ (d) none of these

9. The total surface area of cylinder of base radius 'r' and height 'h' is
(a) $2\pi(r + h)$ (b) $2\pi r(r + h)$ (c) $3\pi r(r + h)$ (d) $4\pi r(r + h)$

10. The curved surface area of a cylinder of height 14 cm is 88 cm^2. The diameter of its circular base is
(a) 5cm (b) 4cm (c) 3cm (d) 2cm

11. It is required to make a closed cylindrical tank of height 1 m and base diameter 140cm from a metal sheet. How many square meters a sheet are required for the same?
(a) $6.45m^2$ (b) $6.48m^2$ (c) $7.48m^2$ (d) $5.48m^2$.

12. A metal pipe is 77 cm long. Inner diameter of cross section is 4 cm and outer diameter is 4.4 cm. Its inner curved surface area is:
(a) 864 cm^2 (b) 968 cm^2 (c) 768 cm^2 (d) none of these

MCQ WORKSHEET-II
CLASS IX: CHAPTER – 13
SURFACE AREAS AND VOLUMES

1. The diameter of a roller is 84 cm and its length is 120 cm. It takes 500 complete revolutions to move once over to level a playground. The area of the playground in m^2 is:
(a) 1584 (b) 1284 (c) 1384 (d) 1184

2. A cylindrical pillar is 50 cm in diameter and 3.5 m in height. The cost of painting its curved surface at the rate of Rs. 12.50 per m^2 is:
(a) Rs. 68.75 (b) Rs. 58.75 (c) Rs. 48.75 (d) Rs. 38.75

3. The inner diameter of circular well is 3.5m. It is 10m deep. Its inner curved surface area in m^2 is:
(a) 120 (b) 110 (c) 130 (d) 140

4. In a hot water heating system there is a cylindrical pipe of length 28 m and diameter 5 cm. The total radiating surface area in the system in m^2 is:
(a) 6.6 (b) 5.5 (c) 4.4 (d) 3.4

5. The curved surface area of a right circular cone of slant height 10 cm and base radius 7 cm is
(a) 120 cm^2 (b) 220 cm^2 (c) 240 cm^2 (d) 140 cm^2

6. The height of a cone is 16 cm and base radius is 12 cm. Its slant height is
(a) 10 cm (b) 15 cm (c) 20 cm (d) 8 cm

7. The curved surface area of a right circular cone of height 16 cm and base radius 12 cm is
(a) 753.6 cm^2 (b) 1205.76 cm^2 (c) 863.8 cm^2 (d) 907.6 cm^2

8. The curved surface area of a right circular cone of slant height 10 cm and base radius 10.5 cm is
(a) 185 cm^2 (b) 160 cm^2 (c) 165 cm^2 (d) 195 cm^2

9. The slant height of a cone is 26 cm and base diameter is 20 cm. Its height is
(a) 24 cm (b) 25 cm (c) 23 cm (d) 35 cm

10. The curved surface area of a cone is 308 cm^2 and its slant height is 14 cm. The radius of its base is
(a) 8 cm (b) 7 cm (c) 9 cm (d) 12 cm

11. A conical tent is 10 m high and the radius of its base is 24 m. The slant height of tent is
(a) 26 m (b) 28 m (c) 25 m (d) 27 m

12. The slant height and base diameter of a conical tomb are 25 m and 14 m respectively. The cost of white washing its curved surface at the rate of Rs. 210 per 100 m^2 is
(a) Rs. 1233 (b) Rs. 1155 (c) Rs. 1388 (d) Rs. 1432

MCQ WORKSHEET-III
CLASS IX: CHAPTER – 13
SURFACE AREAS AND VOLUMES

1. A joker's cap is in the form of cone of base radius 7 cm and height 24 cm. The area of sheet to make 10 such caps is
(a) 5500 cm^2 (b) 6500 cm^2 (c) 8500 cm^2 (d) 3500 cm^2

2. The curved surface area of a hemisphere of radius 'r' is
(a) $2\pi r^2$ (b) $4\pi r^2$ (c) $3\pi r^2$ (d) $5\pi r^2$

3. The total surface area of a hemisphere of radius 'r' is
(a) $2\pi r^2$ (b) $4\pi r^2$ (c) $3\pi r^2$ (d) $5\pi r^2$

4. The curved surface area of a sphere of radius 7 cm is:
(a) 516 cm^2 (b) 616 cm^2 (c) 716 cm^2 (d) 880 cm^2

5. The curved surface area of a hemisphere of radius 21 cm is:
(a) 2772 cm^2 (b) 2564 cm^2 (c) 3772 cm^2 (d) 4772 cm^2

6. The curved surface area of a sphere of radius 14 cm is:
(a) 2464 cm^2 (b) 2428 cm^2 (c) 2464 cm^2 (d) none of these.

7. The curved surface area of a sphere of diameter 14 cm is:
(a) 516 cm^2 (b) 616 cm^2 (c) 716 cm^2 (d) 880 cm^2

8. Total surface area of hemisphere of radius 10 cm is
(a) 942 cm^2 (b) 940 cm^2 (c) 842 cm^2 (d) 840 cm^2

9. The radius of a spherical balloon increases from 7 cm to 14 cm s air is being pumped into it. The ratio of surface area of the balloon in the two cases is:
(a) 4 : 1 (b) 1 : 4 (c) 3 : 1 (d) 1 : 3

10. A matchbox measures 4 cm x 2.5 cm x 1.5 cm. The volume of packet containing 12 such boxes is:
(a) 160 cm^3 (b) 180 cm^3 (c) 160 cm^2 (d) 180 cm^2

11. A cuboidal water tank is 6 m long, 5 m wide and 4.5 m deep. How many litre of water can it hold?
(a) 1350 liters (b) 13500 liters (c) 135000 liters (d) 135 liters

12. A cuboidal vessel is 10 m long and 8 m wide. How high must it be made to hold 380 cubic metres of a liquid?
(a) 4.75 m (b) 7.85 m (c) 4.75 cm (d) none of these

13. The capacity of a cuboidal tank is 50000 litres. The length and depth are respectively 2.5 m and 10 m. Its breadth is
(a) 4 m (b) 3 m (c) 2 m (d) 5 m

14. A godown measures 40 m × 25 m × 10 m. Find the maximum number of wooden crates each measuring 1.5 m × 1.25 m × 0.5 m that can be stored in the godown.
(a) 18000 (b) 16000 (c) 15000 (d) 14000

MCQ WORKSHEET-IV
CLASS IX: CHAPTER – 13
SURFACE AREAS AND VOLUMES

1. A river 3 m deep and 40 m wide is flowing at the rate of 2 km per hour. How much water will fall into the sea in a minute?
(a) 4000 m^3 (b) 40 m^3 (c) 400 m^3 (d) 40000 m^3

2. The circumference of the base of a cylindrical vessel is 132 cm and its height is 25 cm. How many litres of water can it hold?
(a) 33.75 litre (b) 34.65 litre (c) 35.75 litre (d) 38.75 litre

3. If the lateral surface of a cylinder is 94.2 cm^2 and its height is 5 cm, then find radius of its base
(a) 5cm (b) 4cm (c) 3cm (d) 6cm

4. It costs Rs 2200 to paint the inner curved surface of a cylindrical vessel 10 m deep. If the cost of painting is at the rate of Rs 20 per m^2, find radius of the base,
(a) 1.75 m (b) 1.85 m (c) 1.95 m (d) 1.65 m

5. The height and the slant height of a cone are 21 cm and 28 cm respectively. Find the volume of the cone.
(a) 5546 cm^3 (b) 7546 cm^3 (c) 5564 m^3 (d) 8546 cm^3

6. Find the volume of the right circular cone with radius 6 cm, height 7 cm
(a) 254 cm^3 (b) 264 cm^3 (c) 274 cm^2 (d) 284 cm^3

7. The radius and height of a conical vessel are 7 cm and 25 cm respectively. Its capacity in litres is
(a) 1.232 litre (b) 1.5 litre (c) 1.35 litre (d) 1.6 litre

8. The height of a cone is 15 cm. If its volume is 1570 cm^3, find the radius of the base.
(a) 12 cm (b) 10 cm (c) 15 cm (d) 18 cm

9. If the volume of a right circular cone of height 9 cm is 48π cm^3, find the diameter of its base.
(a) 12 cm (b) 10 cm (c) 6 cm (d) 8 cm

10. A conical pit of top diameter 3.5 m is 12 m deep. What is its capacity in kilolitres?
(a) 38.5 kl (b) 48.5 kl (c) 39.5 kl (d) 47.5 kl

11. Find the capacity in litres of a conical vessel with radius 7 cm, slant height 25 cm
(a) 1.232 litre (b) 1.5 litre (c) 1.35 litre (d) none of these

12. The diameter of the moon is approximately one-fourth of the diameter of the earth. What fraction of the volume of the earth is the volume of the moon?
(a) $\frac{1}{64}$ (b) $\frac{1}{32}$ (c) $\frac{1}{16}$ (d) $\frac{1}{48}$

13. The dimensions of a cuboid are 50 cm x 40 cm x 10 cm. Its volume in litres is:
(a) 10 litres (b) 12 litres (c) 20 litres (d) 25 litres

14. The volume of a cuboidal tank is 250 m^3. If its base area is 50 m^2 then depth of the tank is
(a) 5 m (b) 200 m (c) 300 m (d) 12500 m

MCQ WORKSHEET-V
CLASS IX: CHAPTER – 13
SURFACE AREAS AND VOLUMES

1. The length, breadth and height of a cuboidal solid is 4 cm, 3 cm and 2 cm respectively. Its volume is
(a) (4 + 3 +2) cm^3 (b) 2(4 + 3 +2) cm^3 (c) (4 x 3 x 2) cm^3 (d) 2(4 + 3) x 2 cm^3

2. The volume of a cuboidal solid of length 8 m and breadth 5 m is 200 m^3. Find its height.
(a) 5 m (b) 6 m (c) 15 m (d) 18 m

3. The curved surface area of a sphere is 616 cm^2. Its radius is
(a) 7 cm (b) 5 cm (c) 6 cm (d) 8 cm

4. If radius of a sphere is $\frac{2d}{3}$ then its volume is
(a) $\frac{32}{81}\pi d^3$ (b) $\frac{23}{4}\pi d^3$ (c) $\frac{32}{3}\pi d^3$ (d) $\frac{34}{3}\pi d^3$

5. The capacity of a cylindrical tank is 6160 cm^3. Its base diameter is 28 m. The depth of this tank is
(a) 5 m (b) 10 m (c) 15 m (d) 8 m

6. The volume of a cylinder of radius r and length h is:
(a) $2\pi rh$ (b) $\frac{4}{3}\pi r^2h$ (c) πr^2h (d) $2\pi r^2h$

7. Base radius of two cylinder are in the ratio 2 : 3 and their heights are in the ratio 5 : 3. The ratio of their volumes is
(a) 27 : 20 (b) 25 : 24 (c) 20 : 27 (d) 15 : 20

8. If base radius and height of a cylinder are increased by 100% then its volume increased by:
(a) 30% (b) 40% (c) 42% (d) 33.1%

9. The diameter of a sphere is 14 m. The volume of this sphere is
(a) $1437\frac{1}{3}$ m^3 (b) $1357\frac{1}{3}$ m^3 (c) $1437\frac{2}{3}$ m^3 (d) $1337\frac{2}{3}$ m^3

10. The volume of a sphere is 524 cm^3. The diameter of sphere is
(a) 5cm (b) 4cm (c) 3cm (d) 7cm

11. The total surface area of a cylinder is 40π cm^2. If height is 5.5 cm then its base radius is
(a) 5cm (b) 2.5cm (c) 1.5cm (d) 10cm

12. The area of circular base of a right circular cone is 78.5 cm^2. If its height is 12 cm then its volume is
(a) 31.4 cm^3 (b) 3.14 cm^3 (c) 314 cm^3 (d) none of these

13. The base radius of a cone is 11.3 cm and curved surface area is 355 cm^2. Its height is (Take $\pi = \frac{355}{113}$)
(a) 5 cm (b) 10 cm (c) 11 cm (d) 9 cm

MCQ WORKSHEET-VI
CLASS IX: CHAPTER – 13
SURFACE AREAS AND VOLUMES

1. If the dimensions of a cuboid are 3 cm, 4 cm and 10 cm, then its surface area is

A. 82 cm^2 B. 123 cm^2 C. 164 cm^2 D. 216 cm^2

2. The volume of the cuboid in Q.1 is

A. 17 cm^3 B. 164 cm^3 C. 120 cm^3 D. 240 cm^3

3. The surface area of a cuboid is 1372 sq. cm. If its dimensions are in the ratio of 4 : 2 : 1, then its length is

A. 7 cm B. 14 cm C. 21 cm D. 28cm

4. The base radius and height of a right circular cylinder are 7 cm and 13.5 cm. The volume of cylinder is

A. 1579 cm^3 B. 1897 cm^3 C. 2079 cm^3 D. 2197 cm^3

5. The base radius of a cone is 5 cm and its height is 12 cm. Its slant height is

A. 13 cm B. 19.5 cm C. 26 cm D. 52cm

6. The curved surface area of a cylinder of height 14 cm is 88 sq. cm. The diameter of the cylinder is

A. 0.5 cm B. 1.0 cm C. 1.5 cm D. 2.0 cm

7. The lateral surface area of a right circular cone of height 28 cm and base radius 21 cm is

A. 1155 cm^2 B. 1055 cm^2 C. 2110 cm^2 D. 2310 cm^2

8. The circumference of the base of a 8 m high conical tent is $\frac{264}{7}$ m^2. The area of canvas required to make the tent is

A. $\frac{1360}{7}$ cm^2 B. $\frac{1360}{14}$ cm^2 C. 286 cm^2 D. 98 cm^2

9. The area of metal sheet required to make a closed hollow cone of height 24 m and base radius 7 m is

A. 176 m^2 B. 352 m^2 C. 704 m^2 D. 1408 m^2

10. The diameter of a sphere whose surface area is 346.5 cm^2 is

A. 5.25 cm B. 5.75 cm C. 11.5 cm D. 10.5 cm

11. The radius of a spherical baloon increases from 7 cm to 14 cm when air is pumped into it. The ratio of the surface area of original baloon to inflated one is

A. 1 : 2 B. 1 : 3 C. 1 : 4 D. 4 : 3

12. The circumference of the base of a cylinderical vessel is 132 cm and its height is 25 cm. If 1000 cu.cm = 1 liter, the number of litres, of water the vessel can hold is

A. 17.325 B. 34.65 C. 34.5 D. 69.30

13. The number of litres of milk a hemispherical bowl of radius 10.5 cm can hold is

A. 2.47 B. 2.476 C. 2.376 D. 3.476

14. The number of bricks, each measuring 18 cm × 12 cm × 10 cm are required to build a 1 wall 12 m × 0.6 m × 4.5 m if $\frac{1}{10}$ of its volume is taken by mortar, is

A. 15000 B. 13500 C. 12500 D. 13900

15. The radius of a sphere is 10 cm. If its radius is increased by 1 cm, the volume of the sphere is increased by

A. 13.3% B. 21.1% C. 30% D. 33.1%

PRACTICE QUESTIONS
CLASS IX: CHAPTER – 13
SURFACE AREAS AND VOLUMES

11. The dimensions of a prayer Hall are 20m x 15m x 8m. Find the cost of painting its walls at Rs. 10 per m^2.

12. Find the curved surface area of a right circular cylinder whose height is 13.5 cm and radius of tis base is 7 cm. Find also its surface area.

13. The exterior diameter of an iron pipe is 25cm and it is one cm thick. Find the whole surface are of the pipe it is 21cm long.

14. A roller 150 cm long has a diameter of 70 cm. To level a playground it takes 750 complete revolutions. Determine the cost of leveling the playground at the rate of 75 paise per m^2.

15. Find the total surface area of a cone, if its slant height is 21 cm and the diameter of its base is 24 cm.

16. The volume of a sphere is 4851 cm^3. How much should its radius be reduced so that it volume becomes $\frac{4312}{3}$ cm^3.

17. A river, 3 m deep and 40m wide, is flowing at the rate of 2km/hr. How much water will fall into the sea in a minute?

18. Find the capacity in litres of a conical vessel whose diameter is 14 cm and slant height is 25 cm.

19. What is the total surface area of a hemisphere of base radius 7cm?

20. A village having a population of 4000, requires 150 litres of water per head per day. It has a tank measuring 20m x 15m x 6m. For how many days, the water of the tank will be sufficient for the village?

21. Mary wants to decorate her Christmas tree. She wants to place the tree on a wooden box covered with coloured paper with picture of Santa Claus on it. She must know the exact quantity of paper to buy for this purpose. If the box has length, breadth and height as 80 cm, 40 cm and 20 cm respectively how many square sheets of paper of side 40 cm would she require?

22. Hameed has built a cubical water tank with lid for his house, with each outer edge 1.5 m long. He gets the outer surface of the tank excluding the base, covered with square tiles of side 25 cm. Find how much he would spend for the tiles, if the cost of the tiles is Rs 360 per dozen.

23. A small indoor greenhouse (herbarium) is made entirely of glass panes (including base) held together with tape. It is 30 cm long, 25 cm wide and 25 cm high. (i) What is the area of the glass? (ii) How much of tape is needed for all the 12 edges?

24. Shanti Sweets Stall was placing an order for making cardboard boxes for packing their sweets. Two sizes of boxes were required. The bigger of dimensions 25 cm × 20 cm × 5 cm and the smaller of dimensions 15 cm × 12 cm × 5 cm. For all the overlaps, 5% of the total surface area is required extra. If the cost of the cardboard is Rs 4 for 1000 cm2, find the cost of cardboard required for supplying 250 boxes of each kind.

25. Parveen wanted to make a temporary shelter for her car, by making a box-like structure with tarpaulin that covers all the four sides and the top of the car (with the front face as a flap which can be rolled up). Assuming that the stitching margins are very small, and therefore negligible, how much tarpaulin would be required to make the shelter of height 2.5 m, with base dimensions 4 m $\times$ 3 m?

26.

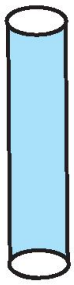

Savitri had to make a model of a cylindrical kaleidoscope for her science project. She wanted to use chart paper to make the curved surface of the kaleidoscope. What would be the area of chart paper required by her, if she wanted to make a kaleidoscope of length 25 cm with a 3.5 cm radius?

27. A metal pipe is 77 cm long. The inner diameter of a cross section is 4 cm, the outer diameter being 4.4 cm. Find its

(i) inner curved surface area,
(ii) outer curved surface area,
(iii) total surface area.

28. Find (i) the lateral or curved surface area of a closed cylindrical petrol storage tank that is 4.2 m in diameter and 4.5 m high. (ii) how much steel was actually used, if $\frac{1}{12}$ of the steel actually used was wasted in making the tank.

29. Find the curved surface area of a right circular cone whose slant height is 10 cm and base radius is 7 cm.

30. The height of a cone is 16 cm and its base radius is 12 cm. Find the curved surface area and the total surface area of the cone (Use $\pi = 3.14$).

31. A corn cob shaped somewhat like a cone, has the radius of its broadest end as 2.1 cm and length (height) as 20 cm. If each 1 cm^2 of the surface of the cob carries an average of four grains, find how many grains you would find on the entire cob.

32.

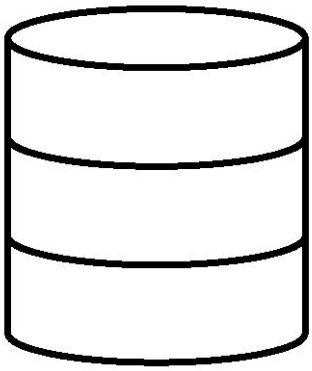

In the adjoining figure you see the frame of a lampshade. It is to be covered with a decorative cloth. The frame has a base diameter of 20 cm and height of 30 cm. A margin of 2.5 cm is to be given for folding it over the top and bottom of the frame. Find how much cloth is required for covering the lampshade.

33. A conical tent is 10 m high and the radius of its base is 24 m. Find (i) slant height of the tent. (ii) cost of the canvas required to make the tent, if the cost of 1 m2 canvas is Rs 70.

34. What length of tarpaulin 3 m wide will be required to make conical tent of height 8 m and base radius 6 m? Assume that the extra length of material that will be required for stitching margins and wastage in cutting is approximately 20 cm (Use $\pi = 3.14$).

35. The slant height and base diameter of a conical tomb are 25 m and 14 m respectively. Find the cost of white-washing its curved surface at the rate of Rs 210 per 100 m^2.

36. A joker's cap is in the form of a right circular cone of base radius 7 cm and height 24 cm. Find the area of the sheet required to make 10 such caps.

37. A hemispherical dome of a building needs to be painted. If the circumference of the base of the dome is 17.6 m, find the cost of painting it, given the cost of painting is Rs 5 per 100 cm^2.

38.

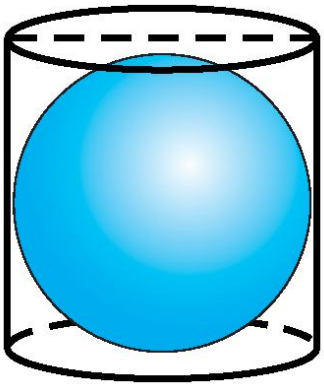

A right circular cylinder just encloses a sphere of radius *r*. Find (i) surface area of the sphere, (ii) curved surface area of the cylinder, (iii) ratio of the areas obtained in (i) and (ii).

39. A hemispherical bowl is made of steel, 0.25 cm thick. The inner radius of the bowl is 5 cm. Find the outer curved surface area of the bowl.

40. A wall of length 10 m was to be built across an open ground. The height of the wall is 4 m and thickness of the wall is 24 cm. If this wall is to be built up with bricks whose dimensions are 24 cm × 12 cm × 8 cm, how many bricks would be required?

41. A village, having a population of 4000, requires 150 litres of water per head per day. It has a tank measuring 20 m × 15 m × 6 m. For how many days will the water of this tank last?

42. A godown measures 40 m × 25 m × 10 m. Find the maximum number of wooden crates each measuring 1.5 m × 1.25 m × 0.5 m that can be stored in the godown.

43. A solid cube of side 12 cm is cut into eight cubes of equal volume. What will be the side of the new cube? Also, find the ratio between their surface areas.

44. A river 3 m deep and 40 m wide is flowing at the rate of 2 km per hour. How much water will fall into the sea in a minute?

45. The capacity of a closed cylindrical vessel of height 1 m is 15.4 litres. How many square metres of metal sheet would be needed to make it?

46. A lead pencil consists of a cylinder of wood with a solid cylinder of graphite filled in the interior. The diameter of the pencil is 7 mm and the diameter of the graphite is 1 mm. If the length of the pencil is 14 cm, find the volume of the wood and that of the graphite.

47. The pillars of a temple are cylindrically shaped. If each pillar has a circular base of radius 20 cm and height 10 m, how much concrete mixture would be required to build 14 such

48. Monica has a piece of canvas whose area is 551 m-. She uses it to have a conical tent made, with a base radius of 7 m. Assuming that all the stitching margins and the wastage incurred while cutting, amounts to approximately 1 m^2, find the volume of the tent that can be made with it.

49. A right triangle ABC with sides 5 cm, 12 cm and 13 cm is revolved about the side 12 cm. Find the volume of the solid so obtained.

50. A heap of wheat is in the form of a cone whose diameter is 10.5 m and height is 3 m. Find its volume. The heap is to be covered by canvas to protect it from rain. Find the area of the canvas required.

51. A dome of a building is in the form of a hemisphere. From inside, it was white-washed at the cost of Rs 498.96. If the cost of white-washing is Rs 2.00 per square metre, find the (i) inside surface area of the dome, (ii) volume of the air inside the dome.

52. Twenty seven solid iron spheres, each of radius *r* and surface area S are melted to form a sphere with surface area S'. Find the (i) radius *r'* of the new sphere, (ii) ratio of S and S'.

53. A capsule of medicine is in the shape of a sphere of diameter 3.5 mm. How much medicine (in mm3) is needed to fill this capsule?

54. The surface area of a sphere of radius 5 cm is five times the area of the curved surface of a cone of radius 4 cm. Find the height and the volume of the cone (taking $\pi = \frac{22}{7}$)

55. The radius of a sphere is increased by 10%. Prove that the volume will be increased by 33.1% approximately.

56. Metal spheres, each of radius 2 cm, are packed into a rectangular box of internal dimensions 16 cm × 8 cm × 8 cm. When 16 spheres are packed the box is filled with preservative liquid. Find the volume of this liquid. Give your answer to the nearest integer. [Use $\pi = 3.14$]

57. A storage tank is in the form of a cube. When it is full of water, the volume of water is 15.625 m^3. If the present depth of water is 1.3 m, find the volume of water already used from the tank.

58. Find the amount of water displaced by a solid spherical ball of diameter 4.2 cm, when it is completely immersed in water.

59. How many square metres of canvas is required for a conical tent whose height is 3.5 m and the radius of the base is 12 m?

60. Two solid spheres made of the same metal have weights 5920 g and 740 g, respectively. Determine the radius of the larger sphere, if the diameter of the smaller one is 5 cm.

61. A school provides milk to the students daily in a cylindrical glasses of diameter 7 cm. If the glass is filled with milk upto an height of 12 cm, find how many litres of milk is needed to serve 1600 students.

62. A cylindrical roller 2.5 m in length, 1.75 m in radius when rolled on a road was found to cover the area of 5500 m2. How many revolutions did it make?

63. A small village, having a population of 5000, requires 75 litres of water per head per day. The village has got an overhead tank of measurement 40 m × 25 m × 15 m. For how many days will the water of this tank last?

64. A shopkeeper has one spherical laddoo of radius 5cm. With the same amount of material, how many laddoos of radius 2.5 cm can be made?

65. A right triangle with sides 6 cm, 8 cm and 10 cm is revolved about the side 8 cm. Find the volume and the curved surface of the solid so formed.

66. Rain water which falls on a flat rectangular surface of length 6 m and breadth 4 m is transferred into a cylindrical vessel of internal radius 20 cm. What will be the height of water in the cylindrical vessel if the rain fall is 1 cm. Give your answer to the nearest integer. (Take π = 3.14)

67. A cylindrical tube opened at both the ends is made of iron sheet which is 2 cm thick. If the outer diameter is 16 cm and its length is 100 cm, find how many cubic centimeters of iron has been used in making the tube ?

68. A semi-circular sheet of metal of diameter 28cm is bent to form an open conical cup. Find the capacity of the cup.

69. A cloth having an area of 165 m2 is shaped into the form of a conical tent of radius 5 m

(i) How many students can sit in the tent if a student, on an average, occupies $\frac{5}{7}$ m^2 on the ground?

(ii) Find the volume of the cone.

70. The water for a factory is stored in a hemispherical tank whose internal diameter is 14 m. The tank contains 50 kilolitres of water. Water is pumped into the tank to fill to its capacity. Calculate the volume of water pumped into the tank.

71. The volumes of the two spheres are in the ratio 64 : 27. Find the ratio of their surface areas.

72. A cube of side 4 cm contains a sphere touching its sides. Find the volume of the gap in between.

73. A sphere and a right circular cylinder of the same radius have equal volumes. By what percentage does the diameter of the cylinder exceed its height ?

74. 30 circular plates, each of radius 14 cm and thickness 3cm are placed one above the another to form a cylindrical solid. Find : (i) the total surface area (ii) volume of the cylinder so formed.

75. A hemispherical tank is made up of an iron sheet 1 cm thick. If the inner radius is 1 m, then find the volume of the iron used to make the tank.

MCQ WORKSHEET-I
CLASS IX: CHAPTER - 14
STATISTICS

1. Class mark and class size of the class interval are 25 and 10 respectively then the class interval is
(a) 20 – 30 (b) 30 – 40 (c) 40 – 50 (d) 50 – 60

2. Class mark of the 1st class interval is 5 and there are five classes. If the class size is 10 then the last class interval is
(a) 20 – 30 (b) 30 – 40 (c) 40 – 50 (d) 50 – 60

3. The median of the following data is

x	5	10	15	25	30
f	4	6	7	3	5

(a) 10 (b) 15 (c) 25 (d) 30

4. The mode in the above frequency distribution table is
(a) 10 (b) 15 (c) 25 (d) 30

5. The mean of the following data is

x	5	10	15	20	25	30
f	4	5	3	2	3	3

(a) 15 (b) 16 (c) 17 (d) none of these

6. The median of first ten prime numbers is
(a) 11 (b) 12 (c) 13 (d) none of these.

7. The mean of first ten multiples of 5 is
(a) 45 (b) 55 (c) 65 (d) none of these.

8. The mean of first ten multiples of 2 is
(a) 11 (b) 12 (c) 13 (d) none of these.

9. The median of first ten multiples of 3 is
(a) 15 (b) 16 (c) 16.5 (d) none of these.

10. The median of the following data is

x	10	20	30	40	50	60
f	4	5	6	7	2	3

(a) 20 (b) 30 (c) 40 (d) none of these

11. The median of the following data is

25	72	28	65	29	60	30	54	32	53
33	52	35	51	42	48	45	47	46	33

(a) 45 (b) 45.5 (c) 46 (d) none of these

12. Calculate the median income from the following data:

Income (in Rs,	10	20	30	40
No. of persons	2	4	10	4

(a) 20 (b) 30 (c) 40 (d) none of these

MCQ WORKSHEET-II
CLASS IX: CHAPTER - 14
STATISTICS

1. Class mark of class 150 – 160 is
(a) 150 (b) 160 (c) 155 (d) none of these.

2. Average of numbers: 10, 8, 9, 7, 8 is
(a) 8.4 (b) 7.4 (c) 4.8 (d) 8.2.

3. Mean of first 10 natural numbers is
(a) 6.5 (b) 5.5 (c) 7.5 (d) 8.5.

4. The heights (in cm) of 9 students of a class are as follows:
155, 160, 145, 149, 150, 147, 152, 144, 148
Find the median of this data.
(a) 150 (b) 147 (c) 149 (d) 148

5. The points scored by a Kabaddi team in a series of matches are as follows
17, 2, 7, 27, 15, 5, 14, 8, 10, 24, 48, 10, 8, 7, 18, 28
Find the median of the points scored by the team.
(a) 12 (b) 15 (c) 24 (d) 28

6. Find the mode of the following marks (out of 10) obtained by 20 students:
4, 6, 5, 9, 3, 2, 7, 7, 6, 5, 4, 9, 10, 10, 3, 4, 7, 6, 9, 9
(a) 4 (b) 7 (c) 10 (d) 9

7. 5 people were asked about the time in a week they spend in doing social work in their community. They said 10, 7, 13, 20 and 15 hours, respectively. Find the mean (or average) time in a week devoted by them for social work.
(a) 12 (b) 13 (c) 14 (d) none of these.

8. The width of each of five continuous classes in a frequency distribution is 5 and the lower class limit of the lowest class limit of the lowest class is 10. The upper class limit of the highest class is:
(a) 35 (b) 15 (c) 25 (d) 40

9. Let m be the midpoint and 'l' the upper class limit of a class in a continuous frequency distribution. The lower class limit of the class is
(a) 2m + l (b) 2m – l (c) m - l (d) m – 2l

10. The class marks of a frequency distribution are given as follows: 15, 20,25, …… The class corresponding to the class mark 20 is
(a) 12.5 – 17.5 (b) 17.5 – 22.5 (c) 22.5 – 27.5 (d) 27.5 – 32.5

11. In the class intervals 10 – 20, 20 – 30, the cumber 20 is included in.
(a) 10 – 20 (b) 20 – 30 (c) both the interval (d) none of these intervals

12. The mean of 5 numbers is 30. If one number is excluded, their mean becomes 28. The excluded number is
(a) 28 (b) 30 (c) 35 (d) 38.

MCQ WORKSHEET-III
CLASS IX: CHAPTER - 14
STATISTICS

1. Class mark of class 150 – 160 is
(a) 150 (b) 160 (c) 155 (d) none of these.

2. A grouped frequency distribution table with class intervals of equal sizes using 250 – 270 as one of the class interval is constructed for the following data:
268, 220, 368, 258, 242, 310, 272, 342, 310, 290, 300, 320, 319, 304, 402, 318, 406, 292, 354, 278, 210, 240, 330, 316, 406, 215, 258, 236
The frequency of the class 310 – 330 is
(a) 4 (b) 5 (c) 6 (d) 7.

3. To draw a histogram to represent the following frequency distribution: the adjusted frequency for the class interval 25 – 45 is

C. I.	5 – 10	10 – 15	15 – 25	25 – 45	45 – 75
f	6	12	10	8	15

(a) 6 (b) 5 (c) 2 (d) 3

4. If the mean of the observations: x, x + 3, x + 5, x + 7, x + 10 is 9, the mean of the last three observations is
(a) $10\frac{1}{3}$ (b) $10\frac{2}{3}$ (c) $11\frac{1}{3}$ (d) $11\frac{2}{3}$

5. If $\bar{x}$ represents the mean of n observations $x_1, x_2, x_3, \ldots\ldots x_n$, then the value of $\sum_{i=1}^{n}\left(x_i - \bar{x}\right)$ is
(a) –1 (b) 0 (c) 1 (d) n – 1 .

6. If each observation of the data is increased by 5 then their mean
(a) remains the same (b) becomes 5 times the original mean
(c) is decreased by 5 (d) is increased by 5.

7. There are 50 numbers. Each number s subtracted from 53 and the mean of the number so obtained is found to be 3.5. The mean of the given number is
(a) 46.5 (b) 49.5 (c) 53.5 (d) 56.5.

8. The mean of 25 observations is 36. Out of these observations if the men of first 13 observations is 32 and that of the last 13 observations is 40, the 13th observation is
(a) 23 (b) 36 (c) 38 (d) 40.

9. The median of the data 78, 56, 22, 34, 45, 54, 39, 68, 54, 84 is
(a) 45 (b) 49.5 (c) 54 (d) 56.

10. For drawing a frequency polygon of a continuous frequency distribution, we plot the points whose ordinates are the frequency of the respective classes and abscissa re respectively
(a) upper limits of the classes (b) lower limits of the classes
(c) class marks of the classes (d) upper limits of preceding classes.

MCQ WORKSHEET-IV
CLASS IX: CHAPTER - 14
STATISTICS

1. The range of the data 14, 27, 29, 61, 45, 15, 9, 18 is

A. 61 B. 52 C. 47 D. 53

2. The class mark of the class 120-150 is

A. 120 B. 130 C. 135 D. 150

3. The class mark of a class is 10 and its class width is 6. The lower limit of the class is

A. 5 B. 7 C. 8 D. 10

4. In a frequency distribution, the class-width is 4 and the lower limit of first class is 10. If there are six classes, the upper limit of last class is

A. 22 B. 26 C. 30 D. 34

5. The class marks of a distribution are 15, 20, 25, ..., 45. The class corresponding to 45 is

A. 12.5 – 17.5 B. 22.5 – 27.5 C. 42.5 – 47.5 D. None of these

6.

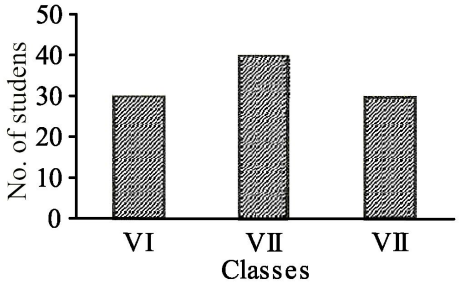

The number of students in which two classes are equal.

A. VI and VIII B. VI and VII C. VII and VIII D. None

7. The mean of first five prime numbers is

A. 5.0 B. 4.5 C. 5.6 D. 6.5

8. The mean of first ten multiples of 7 is

A. 35.0 B. 36.5 C. 38.5 D. 39.2

9. The mean of $x + 3$, $x - 2$, $x + 5$, $x + 7$ and $x + 72$ is

A. $x + 5$ B. $x + 2$ C. $x + 3$ D. $x + 7$

10. If the mean of n observations $x_1, x_2, x_3, \ldots\ldots\ldots, x_n$ is $\bar{x}$ then $\sum_{l-1}^{n} x_i - \bar{x}$ is

A. 1 B. –1 C. zero D. can not be found

11. The mean of 10 observation is 42. If each observation in the data is decreased by 12, the new mean of the data is

A. 12 B. 15 C. 30 D. 54

12. The the mean of 10 numbers is 15 and that of another 20 number is 24 then the mean of all 30 observations is

A. 20 B. 15 C. 21 D. 24

13. The median of 10, 12, 14, 16, 18, 20 is

A. 12 B. 14 C. 15 D. 16

14. If the median of 12, 13, 16, $x + 2$, $x + 4$, 28, 30, 32 is 23, when $x + 2$, $x + 4$ lie between 16 and 30, then the value of x is

A. 18 B. 19 C. 20 D. 22

15. If the mode of 12, 16, 19, 16, x, 12, 16, 19, 12 is 16, then the value of x is

A. 12 B. 16 C. 19 D. 18

16. The mean of the following data is

x_i	5	10	15	20	25
fi	3	5	8	3	1

A. 12 B. 13 C. 13.5 D. 13.6

PRACTICE QUESTIONS
CLASS IX: CHAPTER - 14
STATISTICS

1. Find the true class limits of the first two classes of the distibution 1–9, 10–19, 20–29, ...

2. The following are the marks obtained by 20 students in a class-test :
40, 22, 36, 27, 30, 12, 15, 20, 25, 31, 34, 36, 39, 41, 43, 48, 46, 36, 37, 40
Arrange the above data in frequency distribution with equal classes, one of them being (0–10), 10 not included.

3. The electricity bills of twenty house holds in a locality are as follows :
370, 410, 520, 270, 810, 715, 1080, 712, 802, 775, 310, 375, 412, 420, 370, 218, 240, 250, 610, 570. Construct a frequency distribution table with class size 100.

4. The enrolment in classes VI to X of a school is given below :

Class :	VI	VII	VIII	IX	X
Enrolment :	70	65	60	45	35

Draw a bar chart to depict the data.

5. Draw a histogram and a frequency polygon for the following data :

Marks	10-20	20-30	30-40	40-50	50-60
No. of students	8	12	15	9	6

6. Draw a histogram for the following data :

Classes	10-15	15-20	20-30	30-50	50-80
Frequency	6	10	10	8	18

7. Find the mean of the following data :
153, 140, 148, 150, 154, 142, 146, 147

8. The mean of the following data is 37. Find x
28, 35, 25, 32, x, 40, 45, 50

9. If the mean of n observation $2x_1$, $2x_2$, ..., $2x_n$ is $2\bar{x}$, show that $\sum_{i=1}^{n}(x_i - 2\bar{x}) = 0$

10. The mean of 20 observations is 25. If each observation is multiplied by 2, then find the mean of new observations.

11. The means of two groups of 15 and 20 observations are 20 and 25 respectively. Find the mean of all the 35 observations.

12. If the mode of the following data is 14, find the value of x
10, 12, 14, 15, 16, 14, 15, 14, 15, x, 16, 14, 16

13. The median of the observations, arranged in increasing order is 26. Find the value of x.
10, 17, 22, $x + 2$, $x + 4$, 30, 36, 40

14. Find the mode of 14, 25, 14, 28, 18, 17, 18, 14, 23, 22, 14, 18.

15. Find the mean salary of 60 workers of a factory from the following table:

Salary (Rs)	**Number of workers**
3000	16
4000	12
5000	10
6000	8
7000	6
8000	4
9000	3
10000	1
Total	**60**

16. 100 surnames were randomly picked up from a local telephone directory and frequency distributions of the number of letters in the English alphabet in the surnames was found as follows:

Number of letters	Number of surnames
1 – 4	6
4 – 6	30
6 – 8	44
8 – 12	16
12 – 20	4

(i) Draw a histogram to depict the given information.
(ii) Write the class interval in which the maximum number if surnames lie.

17. In a mathematics test given to 15 students, the following marks (out of 100) are recorded:
41, 39, 48, 52, 46, 62, 54, 40, 96, 52, 98, 40, 42, 52, 60
Find the mean, median and mode of this data.

18. A family with a monthly income of Rs 20,000 had planned the following expenditures per month under various heads: Draw a bar graph for the given below data.

Heads	**Expenditure (in thousand rupees)**
Grocery	4
Rent	5
Education of children	5
Medicine	2
Fuel	2
Entertainment	1
Miscellaneous	1

19. The value of π upto 50 decimal places is given below:
3.14159265358979323846264338327950288419716939937510 (i) Make a frequency distribution of the digits from 0 to 9 after the decimal point. (ii) What are the most and the least frequently occurring digits?

20. The following observations have been arranged in ascending order as 29, 32, 48, 50, x, $x + 2$, 72, 78, 84, 95. If the median of the data is 63, find the value of x.

21. Consider the marks, out of 100, obtained by 51 students of a class in a test, given in below table. Draw a frequency polygon corresponding to this frequency distribution table.

Marks	Number of students
0 - 10	5
10 - 20	10
20 - 30	4
30 - 40	6
40 - 50	7
50 - 60	3
60 - 70	2
70 - 80	2
80 - 90	3
90 - 100	9
Total	51

22. In a city, the weekly observations made in a study on the cost of living index are given below in the following table: Draw a frequency polygon for the data above (without constructing a histogram).

Cost of living index	Number of weeks
140 - 150	5
150 - 160	10
160 - 170	20
170 - 180	9
180 - 190	6
190 - 200	2
Total	52

23. The following table gives the life times of 400 neon lamps: (i) Represent the given information with the help of a histogram. (ii) How many lamps have a life time of more than 700 hours?

Life time (in hours)	Number of lamps
300 – 400	14
400 – 500	56
500 – 600	60
600 – 700	86
700 – 800	74
800 – 900	62
900 – 1000	48

24. The mean of 13 observations is 14. If the mean of the first 7 observations is 12 and that of last 7 observation is 16, find the 7th observation.

25. The average monthly salary of 15 workers in a factory is Rs. 285. If the salary of the manager is included, the average becomes Rs. 355. What is the manager's salary?

26. For what value of x, is the mode of the following data is 17?
15, 16, 17, 14, 17 16, 13, x, 17, 16, 15, 15

27. The runs scored by two teams A and B on the first 60 balls in a cricket match are given below: Represent the data of both the teams on the same graph by frequency polygons.

Number of balls	Team A	Team B
1 - 6	2	5
7 - 12	1	6
13 - 18	8	2
19 - 24	9	10
25 - 30	4	5
31 - 36	5	6
37 - 42	6	3
43 - 48	10	4
49 - 54	6	8
55 - 60	2	10

28. A random survey of the number of children of various age groups playing in a park was found as follows: Draw a histogram to represent the data above.

Age(in years)	Number of children
1 – 2	5
2 – 3	3
3 – 5	6
5 – 7	12
7 – 10	9
10 – 15	10
15 – 17	4

29. Calculate mean (by using assume mean method), median and mode.

Income	50	150	250	350	450	550	650	750
No. of persons	4	8	9	10	7	5	4	3

30. The mean of the following distribution is 107. Find the value of f_1 and f_2.

x	15	45	75	105	135	165	195	Total
f	2	3	f_1	10	3	f_2	2	30

31. Find the median of the distribution obtained in question no.2.

32. Find the median of first sixteen odd numbers.

33. Find the median of first ten prime numbers.

34. A school has two sections. The mean mark of one section of size 40 is 60 and mean mark of other section of size 60 is 80. Find the combined mean of all the students of the school.

35. The median of the following observations arranged in ascending order 8, 9, 12, 18, (x + 2), (x + 4), 30, 31, 34, 39 is 24. Find x.

36. The mean weight of 180 students in a school is 50kg. The mean weight of boys is 60kg while that of the girls is 45kg. Find the number of the boys and girls in the school.

37. Draw histogram and frequency polygon for the following distribution:

C. I.	0 – 50	50 – 100	100 – 150	150 – 200	200 – 250	250 – 300
F	4	8	16	13	6	3

38. Calculate mean by step deviation method:

Marks	5.5	15.5	25.5	35.5	45.5	55.5
No. of Students	3	16	26	31	16	8

39. The mean of the following distribution is 15. Find the value of a.

C. I.	5	10	15	20	25
Freq	6	a	6	10	5

40. Calculate mean by step deviation method:

Marks	15	25	35	45	55
No. of Students	20	24	40	36	20

41. The mean of the following distribution is 50. Find the value of p.

C. I.	10	30	50	70	90
Freq	17	p	32	24	19

42. Find the missing frequencies from the frequency distribution if the mean is 472 for 100 workers

Income	250	350	450	550	650	750	850
No. of workers	5	x	y	16	9	6	4

43. In a school 90 boys and 30 girls appeared in a public examination. The mean marks of boys was found to be 45% whereas the mean marks of girls was 70%. Determine the average marks % of the school.

44. The marks secured by 15 students are 70, 55, 95, 62, 82, 65, 60, 68, 75, 58, 64, 85, 80, 90, 51. Find the median marks.

45. Calculate mean (by using short cut method), median and mode.

Marks	25	35	45	55	65	75	85	95
No. of Students	5	12	6	20	18	10	16	3

46. The mean of the following distribution is 112.2 for the sum of observation 100. Find the value of x and y.

C. I.	60	80	100	120	140	160
Freq	18	X	13	27	Y	22

47. The median of the following observations arranged in ascending order 8, 9, 12, 18, (x + 2), (x + 4), 30, 31, 34, 39 is 24. Find x.

48. If the mean of 2x + 3, 3x + 4, x + 7, x – 3, 4x – 7 is 14. Find the value of x.

49. The mean of 8 numbers is 15. If each number if multiplied by 2, what will be the new mean?

50. Find the mean (by using assume mean method), median and mode of the following distribution:

x	15	25	35	45	55	65
f	90	50	60	80	50	30

51. Find the mean (by using step deviation method) ,median and mode of the given data:

x	6	10	14	18	22	26	30
f	2	4	7	12	8	4	3

52. Draw histogram and frequency polygon for the following data:

Marks	10 – 20	20 – 30	30 – 40	40 – 50	50 – 60
No. of students	10	12	13	11	9

53. The mean of 25 observations is 36. If the mean of the first 13 observations is 32 and that of the last 13 observations is 39, find the 13th observation.

54. Find mean (by using assume mean method), median and mode of the following table:

Salaries (in Rs.)	1500	2000	2500	3000	3500	4000	4500	5000
No. of workers	16	12	10	8	6	4	3	1

55. Find the mean (by using step deviation method), median and mode of the following distribution:

x	24.5	34.5	44.5	54.5	64.5	74.5	84.5	94.5
f	5	12	15	20	18	10	6	4

56. For the following data, draw a histogram and a frequency polygon.

Marks	20-30	30-40	40-50	50-60	60-70	70-80	80-90	90-100
No. of students	5	12	6	20	18	10	16	3

57. Given below are the ages of 25 students of class IX in a school.
Prepare a discrete frequency distribution table.

15 16 16 17 17 16 15 15 16 16 17 15 16
16 14 16 15 14 15 16 16 15 14 14 15

58. Find the median of the following data: 33, 31, 48, 45, 41, 92, 78, 51, and 61. If 92 is replaced by 29, what will be the new median?

59. Following are the marks of a group of students in a test of reading ability test:

Marks:	50 – 52	47 – 49	44 – 46	41 – 43	38 – 40	35 – 37	32 – 34	**Total**
No. of students	4	10	15	18	20	12	13	92

Construct a histogram and frequency polygon for the above data.

60. For the following data, draw a histogram and a frequency polygon

x	0 – 10	10 – 20	20 – 30	30 – 50	50 – 60	60 – 80	80 – 90	90 –100
f	5	12	15	20	18	10	6	4

MCQ WORKSHEET-I
CLASS IX: CHAPTER - 15
PROBABILITY

1. There are 6 marbles in a box with number 1 to6 marked on each of them . What is the probability of drawing a marble with number 2 ?

(a) $\frac{1}{6}$ (b) $\frac{1}{5}$ (c) $\frac{1}{3}$ (d) 1

2. A coin is flipped to decide which team starts the game . What is the probability of your team will start ?

(a) $\frac{1}{4}$ (b) $\frac{1}{2}$ (c) 1 (d) 0

3. A die is thrown once . What will be the probability of getting a prime number ?

(a) $\frac{1}{6}$ (b) $\frac{1}{2}$ (c) 1 (d) 0

Cards are marked with numbers 1 to 25 are placed in the box and mixed thoroughly. One card is drawn at random from the box. Answer the following questions (Q4-Q13)

4. What is the probability of getting a number 5?

(a) 1 (b) 0 (c) $\frac{1}{25}$ (d) $\frac{1}{5}$

5. What is the probability of getting a number less than 11?

(a) 1 (b) 0 (c) $\frac{1}{5}$ (d) $\frac{2}{5}$

6. What is the probability of getting a number greater than 25?

(a) 1 (b) 0 (c) $\frac{1}{5}$ (d) $\frac{2}{5}$

7. What is the probability of getting a multiple of 5?

(a) 1 (b) 0 (c) $\frac{1}{25}$ (d) $\frac{1}{5}$

8. What is the probability of getting an even number?

(a) 1 (b) 0 (c) $\frac{12}{25}$ (d) $\frac{13}{25}$

9. What is the probability of getting an odd number?

(a) 1 (b) 0 (c) $\frac{12}{25}$ (d) $\frac{13}{25}$

10. What is the probability of getting a prime number?

(a) $\frac{8}{25}$ (b) $\frac{9}{25}$ (c) $\frac{12}{25}$ (d) $\frac{13}{25}$

11. What is the probability of getting a number divisible by 3?

(a) $\frac{8}{25}$ (b) $\frac{9}{25}$ (c) $\frac{12}{25}$ (d) $\frac{13}{25}$

12. What is the probability of getting a number divisible by 4?

(a) $\frac{8}{25}$ (b) $\frac{9}{25}$ (c) $\frac{6}{25}$ (d) $\frac{3}{25}$

13. What is the probability of getting a number divisible by 7?

(a) $\frac{8}{25}$ (b) $\frac{9}{25}$ (c) $\frac{6}{25}$ (d) $\frac{3}{25}$

14. A bag has 4 red balls and 2 yellow balls. A ball is drawn from the bag without looking into the bag. What is probability of getting a red ball?

(a) $\frac{1}{6}$ (b) $\frac{2}{3}$ (c) $\frac{1}{3}$ (d) 1

15. A bag has 4 red balls and 2 yellow balls. A ball is drawn from the bag without looking into the bag. What is probability of getting a yellow ball?

(a) $\frac{1}{6}$ (b) $\frac{2}{3}$ (c) $\frac{1}{3}$ (d) 1

MCQ WORKSHEET-II
CLASS IX: CHAPTER - 15
PROBABILITY

A box contains 3 blue, 2 white, and 5 red marbles. If a marble is drawn at *random* from the box, then answer the questions from 1 to 5.

1. What is the probability that the marble will be white?

(a) $\frac{1}{6}$ (b) $\frac{1}{5}$ (c) $\frac{1}{3}$ (d) 1

2. What is the probability that the marble will be red?

(a) $\frac{1}{6}$ (b) $\frac{1}{2}$ (c) 1 (d) 0

3. What is the probability that the marble will be blue?

(a) $\frac{3}{10}$ (b) $\frac{1}{2}$ (c) 1 (d) 0

4. What is the probability that the marble will be any one colour?

(a) $\frac{1}{6}$ (b) $\frac{1}{2}$ (c) 1 (d) 0

5. What is the probability that the marble will be red or blue?

(a) 1 (b) $\frac{4}{5}$ (c) $\frac{1}{5}$ (d) $\frac{2}{5}$

A die is thrown once, then answer the questions from 6 to 10.

6. Find the probability of getting a prime number

(a) $\frac{1}{6}$ (b) $\frac{1}{2}$ (c) 1 (d) 0

7. Find the probability of getting a number lying between 2 and 6

(a) $\frac{1}{6}$ (b) $\frac{1}{2}$ (c) 1 (d) 0

8. Find the probability of getting an odd number.

(a) $\frac{1}{6}$ (b) $\frac{1}{2}$ (c) 1 (d) 0

9. Find the probability of getting an even number.

(a) $\frac{1}{6}$ (b) $\frac{1}{2}$ (c) 1 (d) 0

10. Find the probability of getting a number greater than 4.

(a) $\frac{1}{6}$ (b) $\frac{2}{3}$ (c) $\frac{1}{3}$ (d) 1

MCQ WORKSHEET-III
CLASS IX: CHAPTER - 15
PROBABILITY

A box contains 5 red marbles, 6 white marbles and 4 green marbles. If a marble is drawn at *random* from the box, then answer the questions from 1 to 6.

1. What is the probability that the marble will be white?

(a) $\frac{1}{6}$ (b) $\frac{2}{3}$ (c) $\frac{1}{3}$ (d) 1

2. What is the probability that the marble will be red?

(a) $\frac{1}{6}$ (b) $\frac{2}{3}$ (c) $\frac{1}{3}$ (d) 1

3. What is the probability that the marble will be green?

(a) 0.3 (b) $\frac{1}{2}$ (c) 1 (d) none of these

4. What is the probability that the marble will be any one colour?

(a) $\frac{1}{6}$ (b) $\frac{1}{2}$ (c) 1 (d) 0

5. What is the probability that the marble will be red or green?

(a) $\frac{2}{5}$ (b) $\frac{3}{25}$ (c) $\frac{1}{5}$ (d) none of these

6. What is the probability that the marble will be blue?

(a) $\frac{1}{6}$ (b) $\frac{1}{2}$ (c) 1 (d) 0

Cards are marked with numbers 1 to 50 are placed in the box and mixed thoroughly. One card is drawn at random from the box. Answer the following questions from 7 to 15.

7. What is the probability of getting a number 5?

(a) 1 (b) 0 (c) $\frac{1}{25}$ (d) $\frac{1}{5}$

8. What is the probability of getting a number less than 11?

(a) 1 (b) 0 (c) $\frac{1}{5}$ (d) $\frac{2}{5}$

9. What is the probability of getting a number greater than 50?

(a) 1 (b) 0 (c) $\frac{1}{5}$ (d) $\frac{2}{5}$

10. What is the probability of getting a multiple of 5?

(a) 1 (b) 0 (c) $\frac{1}{25}$ (d) $\frac{1}{5}$

11. What is the probability of getting an even number?

(a) 1 (b) $\frac{1}{2}$ (c) $\frac{12}{25}$ (d) $\frac{13}{25}$

12. What is the probability of getting an odd number?

(a) 1 (b) $\frac{1}{2}$ (c) $\frac{12}{25}$ (d) $\frac{13}{25}$

13. What is the probability of getting a prime number?

(a) 1 (b) $\frac{1}{2}$ (c) $\frac{4}{10}$ (d) $\frac{3}{10}$

14. What is the probability of getting a number divisible by 3?

(a) $\frac{8}{25}$ (b) $\frac{9}{25}$ (c) $\frac{12}{25}$ (d) $\frac{13}{25}$

15. What is the probability of getting a number divisible by 4?

(a) $\frac{8}{25}$ (b) $\frac{9}{25}$ (c) $\frac{6}{25}$ (d) $\frac{3}{25}$

16. What is the probability of getting a number divisible by 7?

(a) $\frac{8}{25}$ (b) $\frac{9}{25}$ (c) $\frac{6}{25}$ (d) $\frac{3}{25}$

MCQ WORKSHEET-IV
CLASS IX: CHAPTER - 15
PROBABILITY

1. A coin is tossed 1000 times and 560 times a "head" occurs. The empirical probability of occurrence of a Head in this case is

A. 0.5 B. 0.56 C. 0.44 D. 0.056

2. Two coins are tossed 200 times and the following out comes are recorded

HH	HT/TH	TT
56	110	34

What is the empirical probability of occurrence of at least one Head in the above case

A. 0.33 B. 0.34 C. 0.66 D. 0.83

A die is thrown 200 times and the following outcomes are noted, with their frequencies:

Outcome	1	2	3	4	5	6
Frequency	56	22	30	42	32	18

3. What is the empirical probability of getting a 1 in the above case.

A. 0.28 B. 0.22 C. 0.15 D. 0.21

4. What is the empirical probability of getting a number less than 4 ?

A. 0.50 B. 0.54 C. 0.46 D. 0.52

5. What is the empirical probability. of getting a number greater than 4.

A. 0.32 B. 0.25 C. 0.18 D. 0.30

6. On a particular day, the number of vehicles passing a crossing is given below :

Vehicle	Two wheeler	Three wheeler	Four wheeler
Frequency	52	71	77

What is the probability of a two wheeler passing the crossing on that day ?

A. 0.26 B. 0.71 C. 0.385 D. 0.615

7. The following table shows the blood-group of 100 students

Blood group	A	B	O	AB	B^+
Number of Students	12	23	35	20	10

One student is taken at random. What is probability that his blood group is B^+

A. 0.12 B. 0.35 C. 0.20 D. 0.10

8. In a bag, there are 100 bulbs out of which 30 are bad ones. A bulb is taken out of the bag at random. The probability of the selected bulb to be good is

A. 0.50 B. 0.70 C. 0.30 D. None of these

9. On a page of telephone directory having 250 telephone numbers, the Frequency of the unit digits of those number are given below :

0	1	2	3	4	5	6	7	8	9
18	22	32	28	40	30	30	22	18	10

A telephone number is selected from the page at random. What is the probability that its unit digit is

(*a*)2

A. 0.16 B. 0.128 C. 0.064 D. 0.04

(*b*) More than 6

A. 0.20 B. 0.25 C. 0.32 D. 0.16

(*c*) less than 2

A. 0.16 B. 0.18 C. 0.22 D. 0.32

10. 10 defective pens are accidentally mixed with 90 good ones. It is not possible to just look at a pen and tell whether or not it is defective. One pen is taken out at random from this lot. Determine the probability that the pen taken out is a good one.

A. 0.10 B. 0.20 C. 0.90 D. 1.0

PRACTICE QUESTIONS
CLASS IX: CHAPTER - 15
PROBABILITY

1. Write all possible outcomes when
(i) one coin is tossed.
(ii) two coins are tossed.
(iii) one die is rolled.

2. Three coins are tossed simultaneously 100 times. The following outcomes are recorded.

Outcome	3 tails	2 tails	1 tail	No tail
Frequency	23	28	23	26

Find the probability of coming up more than one tail.

3. A die is thrown 300 times with the frequencies for the outcomes 1, 2, 3, 4, 5 and 6 as given in the following table :

Outcome	1	2	3	4	5	6
Frequency	42	60	55	53	60	30

Find the probability of getting (i) an even number (ii) a prime number and
(iii) a number more than 4.

4. A box contains 3 blue, 2 white, and 4 red marbles. If a marble is drawn at *random* from the box, what is the probability that it will be (i) white? (ii) blue? (iii) red?

5. A coin is tossed 1000 times with the following frequencies: Head : 455, Tail : 545 Compute the probability for getting head.

6. Two coins are tossed simultaneously 500 times, and we get Two heads : 105 times, One head : 275 times and No head : 120 times. Find the probability of occurrence of two heads.

7. A die is thrown 1000 times with the frequencies for the outcomes 1, 2, 3, 4, 5 and 6 as given in the following table :

Outcome	1	2	3	4	5	6
Frequency	179	150	157	149	175	190

Find the probability of getting (i) an odd number (ii) a prime number and
(iii) a number greater than 4.

8. 12 defective pens are accidentally mixed with 132 good ones. It is not possible to just look at a pen and tell whether or not it is defective. One pen is taken out at random from this lot. Determine the probability that the pen taken out is a good one.

9. On one page of a telephone directory, there were 200 telephone numbers. The frequency distribution of their unit place digit (for example, in the number 25828573, the unit place digit is 3) is given in Table 15.7 :

Digit	0	1	2	3	4	5	6	7	8	9
Frequency	22	26	22	22	20	10	14	28	16	20

Without looking at the page, the pencil is placed on one of these numbers, i.e., the number is chosen at *random*. What is the probability that the digit in its unit place is (i) an odd number (ii) a prime number and (iii) a number greater than 4.?

10. A box contains 90 discs which are numbered from 1 to 90. If one disc is drawn at random from the box, find the probability that it bears (i) a two-digit number (ii) a perfect square number (iii) a number divisible by 5.

11. A lot consists of 144 ball pens of which 20 are defective and the others are good. Nuri will buy a pen if it is good, but will not buy if it is defective. The shopkeeper draws one pen at random and gives it to her. What is the probability that (i) She will buy it ? (ii) She will not buy it ?

12. A bag contains 3 red balls and 5 black balls. A ball is drawn at random from the bag. What is the probability that the ball drawn is (i) red ? (ii) not red?

13. A box contains 5 red marbles, 8 white marbles and 4 green marbles. One marble is taken out of the box at random. What is the probability that the marble taken out will be (i) red ? (ii) white ? (iii) not green?

14. A die is thrown once. Find the probability of getting (i) a prime number; (ii) a number lying between 2 and 6; (iii) an odd number.

15. A bag contains 5 red, 8 green and 7 white balls. One ball is drawn at random from the bag, find the probability of getting (i) a white ball or a green ball and (ii) neither green ball nor red ball.

16. Harpreet tosses two different coins simultaneously. What is the probability that she gets *at least* one head?

17. A company selected 4000 households at random and surveyed them to find out a relationship between income level and the number of television sets in a home. The information so obtained is listed in the following table:

Monthly income (in Rs.)	**Number of Televisions/household**			
	0	**1**	**2**	**Above 2**
< 10000	20	80	10	0
10000 – 14999	10	240	60	0
15000 – 19999	0	380	120	30
20000 – 24999	0	520	370	80
25000 and above	0	1100	760	220

Find the probability:
(i) of a household earning Rs 10000 – Rs 14999 per year and having exactly one television.
(ii) of a household earning Rs 25000 and more per year and owning 2 televisions.
(iii) of a household not having any television.

18. Cards are marked with numbers 4, 5, 6, …….50 are placed in the box and mixed thoroughly. One card is drawn at random from the box. What is the probability of getting (i) an even prime number (ii) a number divisible by 5 and (iii) multiple of 7?

19. The record of a weather station shows that out of the past 250 consecutive days, its weather forecasts were correct 175 times. (i) What is the probability that on a given day it was correct? (ii) What is the probability that it was not correct on a given day?

20. Two dice are thrown simultaneously 500 times. Each time the sum of two numbers appearing on their tops is noted and recorded as given in the following table:

Sum	2	3	4	5	6	7	8	9	10	11	12
Frequency	14	30	42	55	72	75	70	53	46	28	15

If the dice are thrown once more, what is the probability of getting a sum (i) 3? (ii) more than 10? (iii) less than or equal to 5? (iv) between 8 and 12?

21. Bulbs are packed in cartons each containing 40 bulbs. Seven hundred cartons were examined for defective bulbs and the results are given in the following table:

Number of defective bulbs	0	1	2	3	4	5	6	More than 6
Frequency	400	180	48	41	18	8	3	2

One carton was selected at random. What is the probability that it has
(i) no defective bulb?
(ii) defective bulbs from 2 to 6?
(iii) defective bulbs less than 4?

22. Over the past 200 working days, the number of defective parts produced by a machine is given in the following table:

Number of defective parts	0	1	2	3	4	5	6	7	8	9	10	11	12	13
Days	50	32	22	18	12	12	10	10	10	8	6	6	2	2

Determine the probability that tomorrow's output will have
(i) no defective part
(ii) atleast one defective part
(iii) not more than 5 defective parts
(iv) more than 13 defective parts

23. A recent survey found that the ages of workers in a factory is distributed as follows:

Age(in years)	20 – 29	30 – 39	40 – 49	50 – 59	60 and above
Number of workers	38	27	86	46	3

If a person is selected at random, find the probability that the person is:
(i) 40 years or more
(ii) under 40 years

24. Three coins are tossed simultaneously 200 times with the following frequencies of different outcomes:

Outcomes	3 heads	2 heads	1 head	No head
Frequency	23	72	77	28

If the three coins are simultaneously tossed again, compute the probability of getting
(i) 2 heads.
(ii) at least 2 heads
(iii) at most 2 heads