Math Test – No Calculator

25 MINUTES, 20 QUESTIONS

Turn to Section 3 of your answer sheet to answer the questions in this section.

DIRECTIONS

For questions 1-15, solve each problem, choose the best answer from the choices provided, and fill in the corresponding circle on your answer sheet. **For questions 16-20**, solve the problem and enter your answer in the grid on the answer sheet. Please refer to the directions before question 16 on how to enter your answers in the grid. You may use any available space in your test booklet for scratch work.

NOTES

1. The use of a calculator **is not permitted**.
2. All variables and expressions used represent real numbers unless otherwise indicated.
3. Figures provided in this test are drawn to scale unless otherwise indicated.
4. All figures lie in a plane unless otherwise indicated.
5. Unless otherwise indicated, the domain of a given function f is the set of all real numbers x for which $f(x)$ is a real number.

REFERENCE

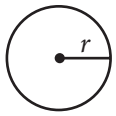

$A = \pi r^2$
$C = 2\pi r$

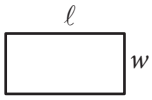

$A = \ell w$

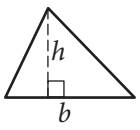

$A = \frac{1}{2}bh$

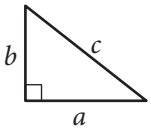

$c^2 = a^2 + b^2$

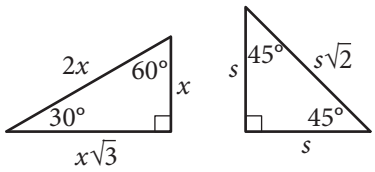

Special Right Triangles

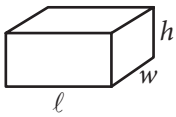

$V = \ell wh$

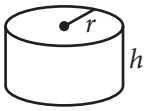

$V = \pi r^2 h$

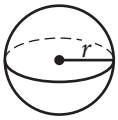

$V = \frac{4}{3}\pi r^3$

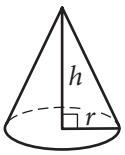

$V = \frac{1}{3}\pi r^2 h$

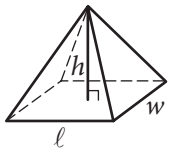

$V = \frac{1}{3}\ell wh$

The number of degrees of arc in a circle is 360.
The number of radians of arc in a circle is 2π.
The sum of the measures in degrees of the angles of a triangle is 180.

Unauthorized copying or reuse of any part of this page is illegal.

CONTINUE

1

Salim wants to purchase tickets from a vendor to watch a tennis match. The vendor charges a one-time service fee for processing the purchase of the tickets. The equation $T = 15n + 12$ represents the total amount T, in dollars, Salim will pay for n tickets. What does 12 represent in the equation?

A) The price of one ticket, in dollars

B) The amount of the service fee, in dollars

C) The total amount, in dollars, Salim will pay for one ticket

D) The total amount, in dollars, Salim will pay for any number of tickets

2

A gardener buys two kinds of fertilizer. Fertilizer A contains 60% filler materials by weight and Fertilizer B contains 40% filler materials by weight. Together, the fertilizers bought by the gardener contain a total of 240 pounds of filler materials. Which equation models this relationship, where x is the number of pounds of Fertilizer A and y is the number of pounds of Fertilizer B?

A) $0.4x + 0.6y = 240$

B) $0.6x + 0.4y = 240$

C) $40x + 60y = 240$

D) $60x + 40y = 240$

3

What is the sum of the complex numbers $2 + 3i$ and $4 + 8i$, where $i = \sqrt{-1}$?

A) 17

B) $17i$

C) $6 + 11i$

D) $8 + 24i$

4

$$4x^2 - 9 = (px + t)(px - t)$$

In the equation above, p and t are constants. Which of the following could be the value of p ?

A) 2

B) 3

C) 4

D) 9

Unauthorized copying or reuse of any part of this page is illegal.

CONTINUE

5

Which of the following is the graph of the equation $y = 2x - 5$ in the xy-plane?

A)

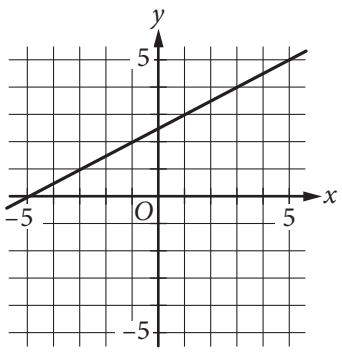

B)

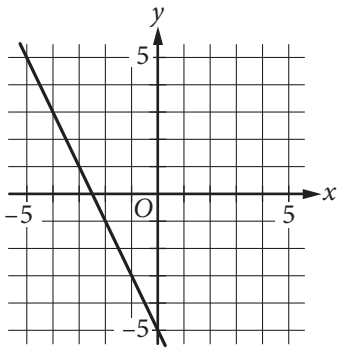

C)

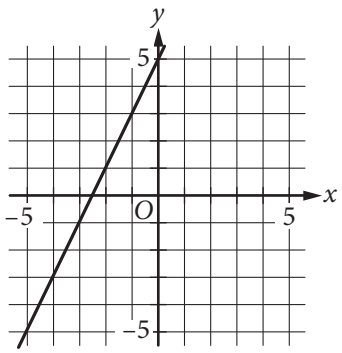

D)

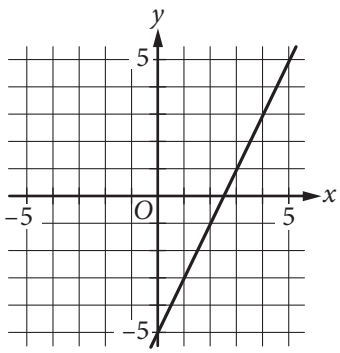

Unauthorized copying or reuse of any part of this page is illegal.

CONTINUE

6

If $x = \frac{2}{3}y$ and $y = 18$, what is the value of $2x - 3$?

A) 21
B) 15
C) 12
D) 10

7

A bricklayer uses the formula $n = 7\ell h$ to estimate the number of bricks, n, needed to build a wall that is ℓ feet long and h feet high. Which of the following correctly expresses ℓ in terms of n and h ?

A) $\ell = \frac{7}{nh}$

B) $\ell = \frac{h}{7n}$

C) $\ell = \frac{n}{7h}$

D) $\ell = \frac{n}{7 + h}$

8

x	$w(x)$	$t(x)$
1	−1	−3
2	3	−1
3	4	1
4	3	3
5	−1	5

The table above shows some values of the functions w and t. For which value of x is $w(x) + t(x) = x$?

A) 1
B) 2
C) 3
D) 4

9

If $\sqrt{x} + \sqrt{9} = \sqrt{64}$, what is the value of x ?

A) $\sqrt{5}$
B) 5
C) 25
D) 55

Unauthorized copying or reuse of any part of this page is illegal.

CONTINUE

10

Jaime is preparing for a bicycle race. His goal is to bicycle an average of at least 280 miles per week for 4 weeks. He bicycled 240 miles the first week, 310 miles the second week, and 320 miles the third week. Which inequality can be used to represent the number of miles, x, Jaime could bicycle on the 4th week to meet his goal?

A) $\frac{240 + 310 + 320}{3} + x \geq 280$

B) $240 + 310 + 320 \geq x(280)$

C) $\frac{240}{4} + \frac{310}{4} + \frac{320}{4} + x \geq 280$

D) $240 + 310 + 320 + x \geq 4(280)$

11

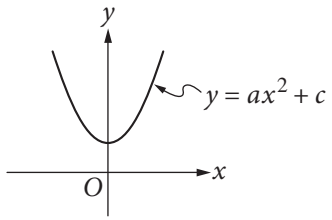

The vertex of the parabola in the xy-plane above is $(0, c)$. Which of the following is true about the parabola with the equation $y = -a(x - b)^2 + c$?

A) The vertex is (b, c) and the graph opens upward.

B) The vertex is (b, c) and the graph opens downward.

C) The vertex is $(-b, c)$ and the graph opens upward.

D) The vertex is $(-b, c)$ and the graph opens downward.

12

Which of the following is equivalent to $\frac{4x^2 + 6x}{4x + 2}$?

A) x

B) $x + 4$

C) $x - \frac{2}{4x + 2}$

D) $x + 1 - \frac{2}{4x + 2}$

13

$$2x^2 - 4x = t$$

In the equation above, t is a constant. If the equation has no real solutions, which of the following could be the value of t ?

A) -3

B) -1

C) 1

D) 3

Unauthorized copying or reuse of any part of this page is illegal.

14

A laundry service is buying detergent and fabric softener from its supplier. The supplier will deliver no more than 300 pounds in a shipment. Each container of detergent weighs 7.35 pounds, and each container of fabric softener weighs 6.2 pounds. The service wants to buy at least twice as many containers of detergent as containers of fabric softener. Let d represent the number of containers of detergent, and let s represent the number of containers of fabric softener, where d and s are nonnegative integers. Which of the following systems of inequalities best represents this situation?

A) $7.35d + 6.2s \leq 300$
$d \geq 2s$

B) $7.35d + 6.2s \leq 300$
$2d \geq s$

C) $14.7d + 6.2s \leq 300$
$d \geq 2s$

D) $14.7d + 6.2s \leq 300$
$2d \geq s$

15

Which of the following is equivalent to $\left(a + \frac{b}{2}\right)^2$?

A) $a^2 + \frac{b^2}{2}$

B) $a^2 + \frac{b^2}{4}$

C) $a^2 + \frac{ab}{2} + \frac{b^2}{2}$

D) $a^2 + ab + \frac{b^2}{4}$

Unauthorized copying or reuse of any part of this page is illegal.

CONTINUE

DIRECTIONS

For questions 16-20, solve the problem and enter your answer in the grid, as described below, on the answer sheet.

1. Although not required, it is suggested that you write your answer in the boxes at the top of the columns to help you fill in the circles accurately. You will receive credit only if the circles are filled in correctly.
2. Mark no more than one circle in any column.
3. No question has a negative answer.
4. Some problems may have more than one correct answer. In such cases, grid only one answer.
5. **Mixed numbers** such as $3\frac{1}{2}$ must be gridded as 3.5 or 7/2. (If 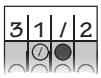 is entered into the grid, it will be interpreted as $\frac{31}{2}$, not $3\frac{1}{2}$.)
6. **Decimal answers:** If you obtain a decimal answer with more digits than the grid can accommodate, it may be either rounded or truncated, but it must fill the entire grid.

Answer: $\frac{7}{12}$

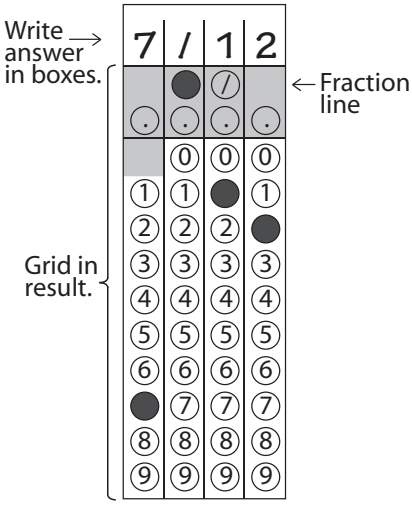

Answer: 2.5

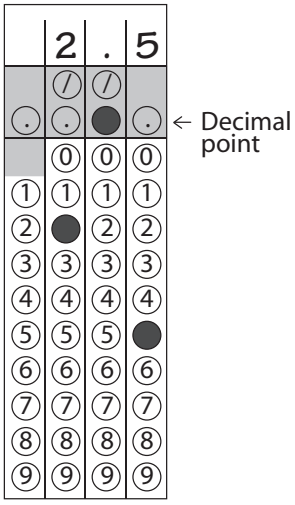

Acceptable ways to grid $\frac{2}{3}$ are:

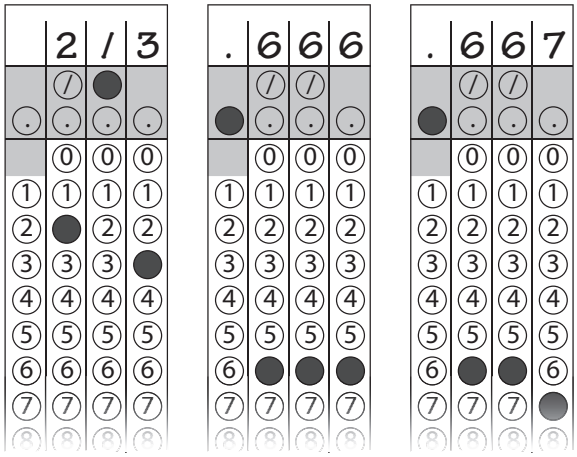

Answer: 201 – either position is correct

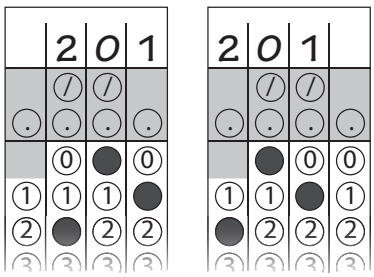

NOTE: You may start your answers in any column, space permitting. Columns you don't need to use should be left blank.

Unauthorized copying or reuse of any part of this page is illegal.

CONTINUE

16

If $a^{\frac{b}{4}} = 16$ for positive integers a and b, what is one possible value of b ?

17

$$\frac{2}{3}t = \frac{5}{2}$$

What value of t is the solution of the equation above?

18

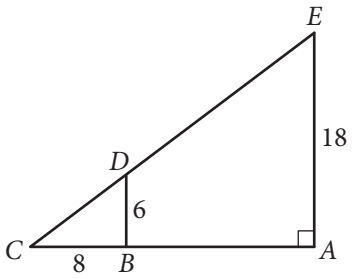

In the figure above, $\overline{BD}$ is parallel to $\overline{AE}$. What is the length of $\overline{CE}$?

Unauthorized copying or reuse of any part of this page is illegal.

CONTINUE

19

How many liters of a 25% saline solution must be added to 3 liters of a 10% saline solution to obtain a 15% saline solution?

20

Points A and B lie on a circle with radius 1, and arc $\widehat{AB}$ has length $\frac{\pi}{3}$. What fraction of the circumference of the circle is the length of arc $\widehat{AB}$?

STOP

If you finish before time is called, you may check your work on this section only. Do not turn to any other section.

Unauthorized copying or reuse of any part of this page is illegal.